Unit 15:

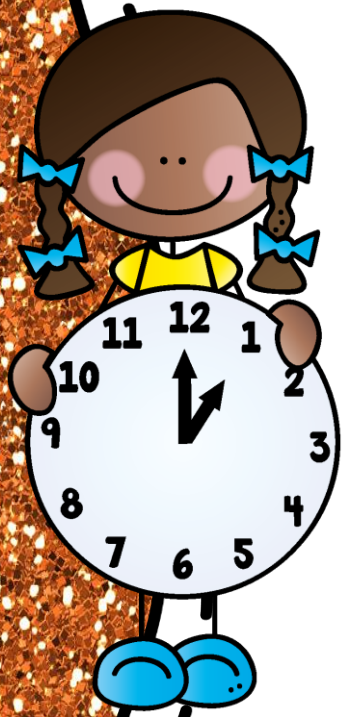

Telling Time

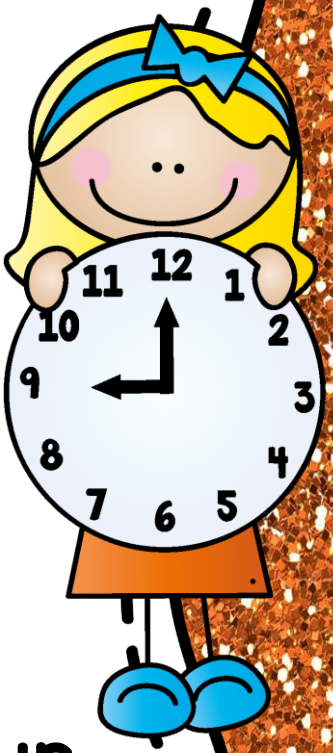

15.1 Time to the Hour
15.2 Time to the Half Hour
15.3 Mixed Review
15.4 Concept of Time

© Miss Giraffe

Welcome!

I am so glad you're here and I hope you LOVE all of the time resources I have stuffed in this unit!

There are a lot of worksheets and activities packed into this file so I wanted to make it easy for you to quickly navigate it.

The following pages are a table of contents that you can click on. Simply click on an activity to take you there.

I hope you love this resource!!

If you do, come visit me again at Miss Giraffe for more of these units!

© Miss Giraffe

Table of Contents

15.1 Time to the Hour

- 23 Differentiated Telling Time to the Hour Worksheets
- Make a Clock Activity
- Roll 'n Spin / Spinnin' Time Stations
- Clock Mat/Station
- Match the Time Station
- 2 I Can Tell Time Cut & Pastes
- 2 Telling Time Cut & Pastes

15.2 Time to the Half-Hour

- 23 Differentiated Telling Time to the Half-Hour Worksheets
- Time Puzzles Stations
- 2 I Can Tell Time Cut & Pastes
- 2 Telling Time Cut & Pastes

15.3 Mixed Review

- 23 Differentiated Telling Time to the Hour and Half-Hour (Mixed) Worksheets
- Clock Kids Stations
- 2 I Can Tell Time Cut & Pastes
- 2 Telling Time Cut & Pastes

© Miss Giraffe

Table of Contents

15.4 Concept of Time

- 4 Differentiated Worksheets
- 5 What Can You Do In... Worksheets
- It Takes A... Station
- A.M. or P.M. Station
- My Day as a Zookeeper Station
- My Day as a Zookeeper Worksheet
- My Day as a Zookeeper Book - Pictures
- My Day as a Zookeeper Book - Blank
- Race to Noon Station
- When Do You... Cut & Paste
- How Long To... Cut & Paste

Unit 15 Assessments (3)

Click anywhere within this table of contents to take you to that part of the unit!

© Miss Giraffe

15.1

Time to the Hour

I can

tell and write the time in hours

Students will be able to

tell and write the time in hours

Name _____

A

telling time

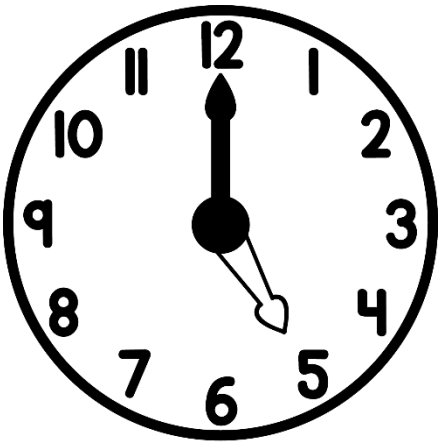

Write the time.

:

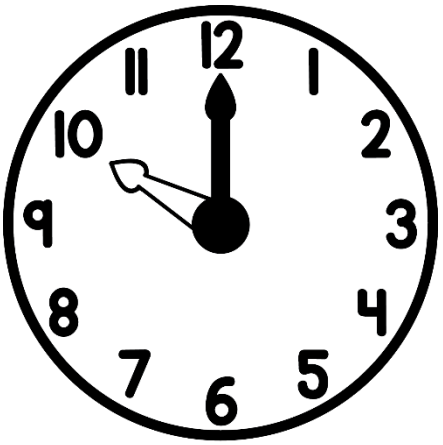

:

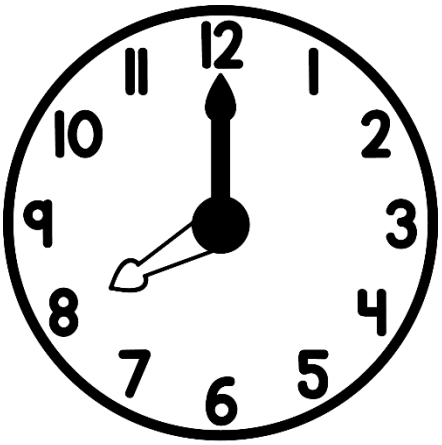

:

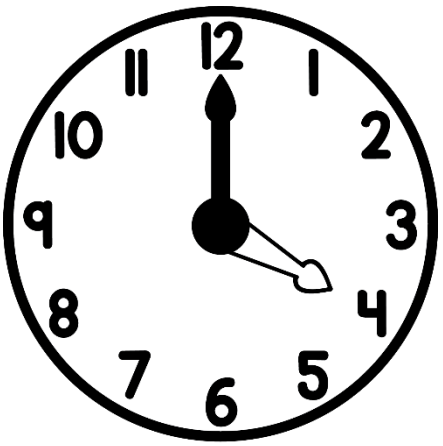

:

This was: Easy Just Right Hard
(Circle one)

© Miss Giraffe

Name _____

A

telling time

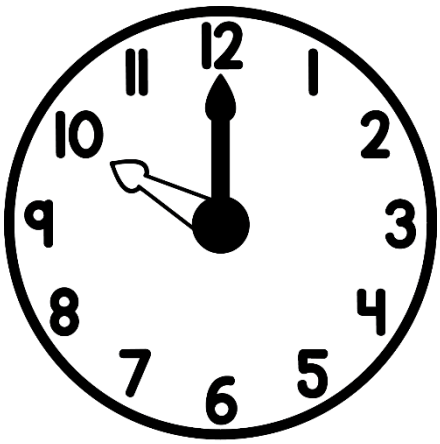

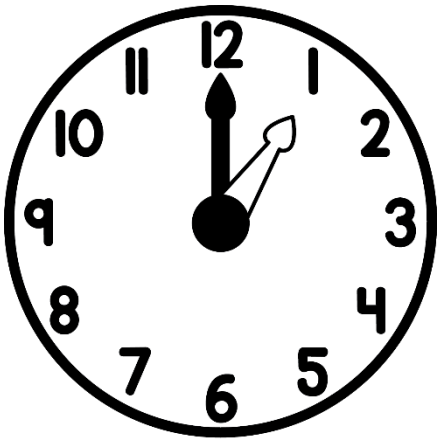

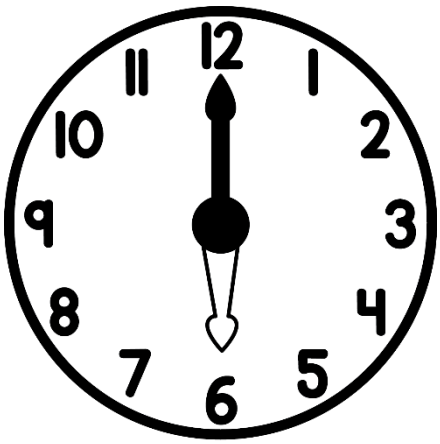

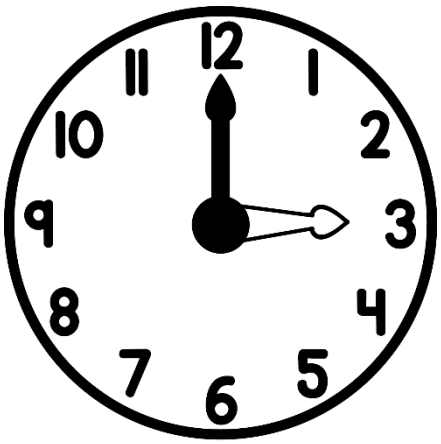

Write the time.

:

:

:

:

This was: Easy Just Right Hard
(Circle one)

© Miss Giraffe

Name _____

A

telling time

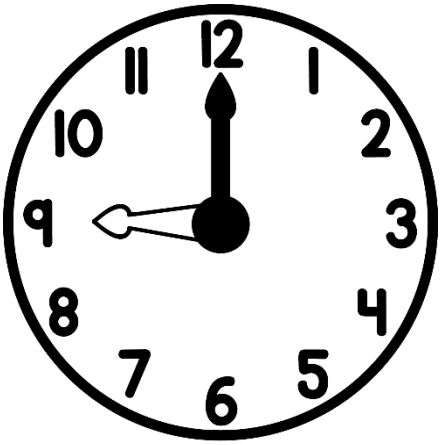

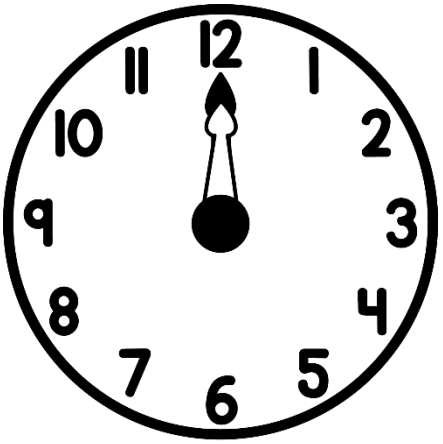

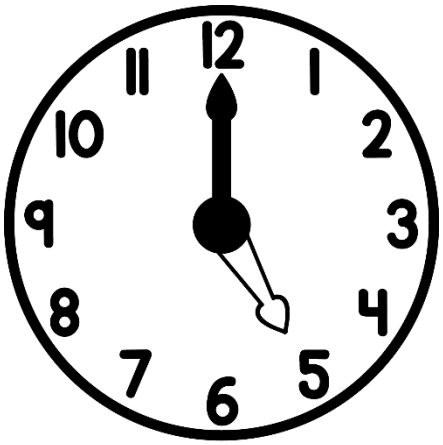

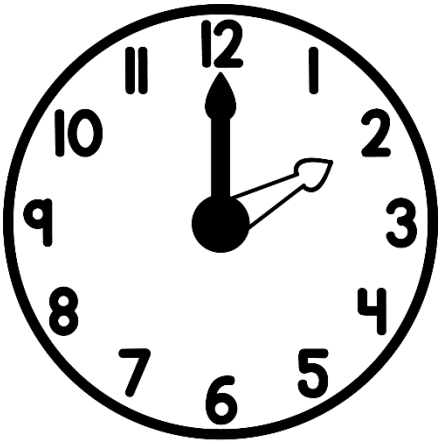

Write the time.

:

:

:

:

This was: Easy Just Right Hard
(Circle one)

© Miss Giraffe

Name _____

B

telling time

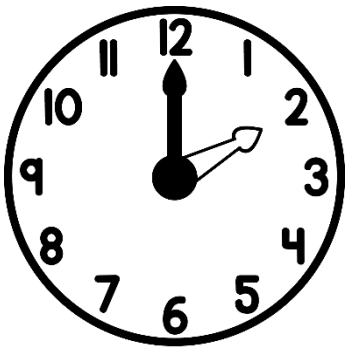

Write the time.

:

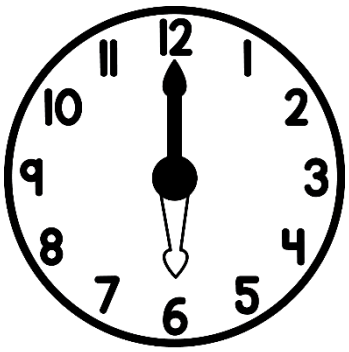

:

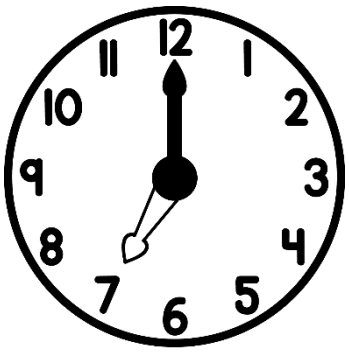

:

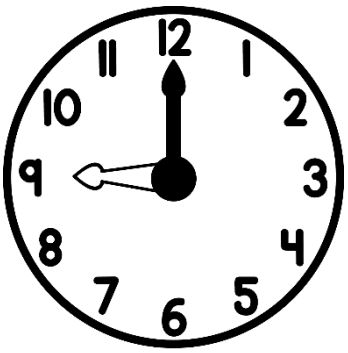

:

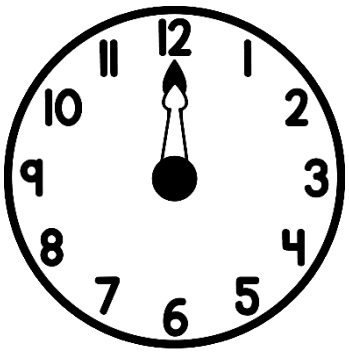

:

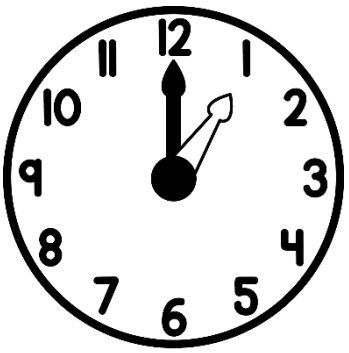

:

This was: Easy Just Right Hard
(Circle one)

© Miss Giraffe

Name _____

B

telling time

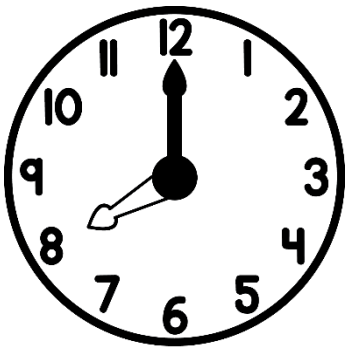

Write the time.

:

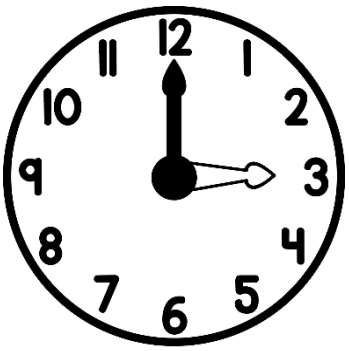

:

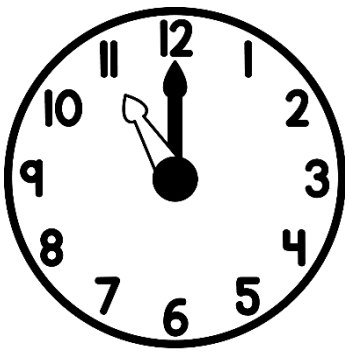

:

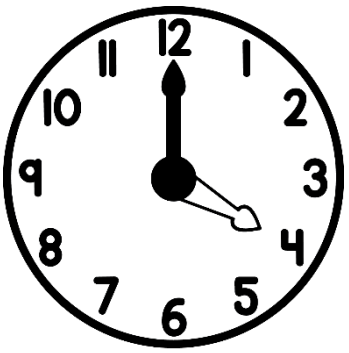

:

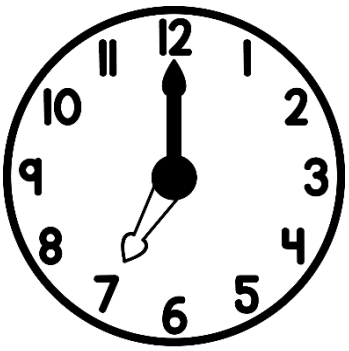

:

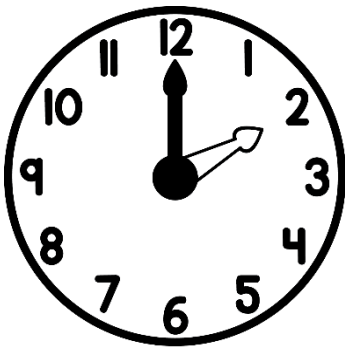

:

This was: Easy Just Right Hard
(Circle one)

© Miss Giraffe

Name _____

B

telling time

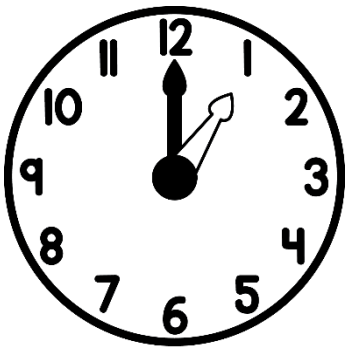

Write the time.

:

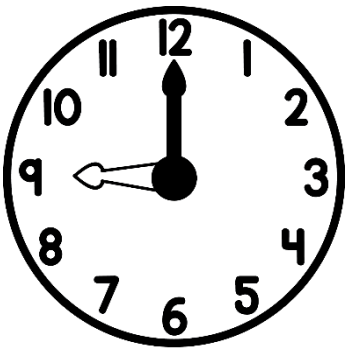

:

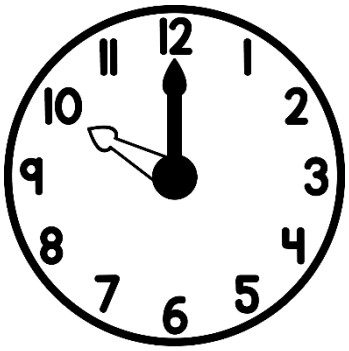

:

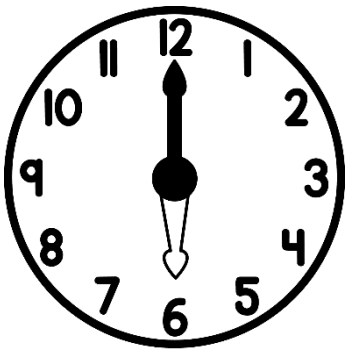

:

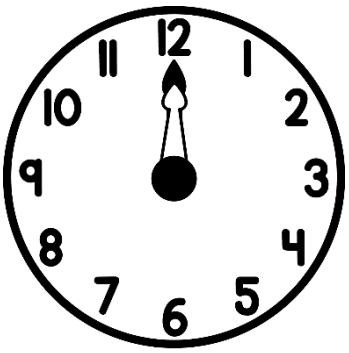

:

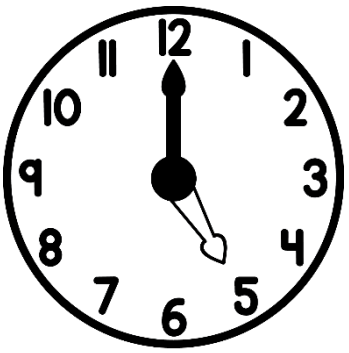

:

This was: Easy Just Right Hard
(Circle one)

© Miss Giraffe

Name _____

B

telling time

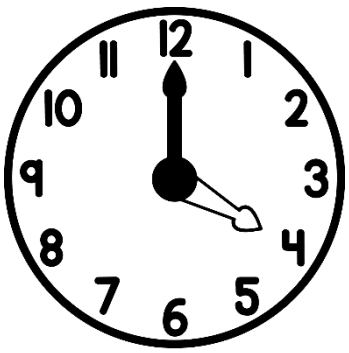

Write the time.

:

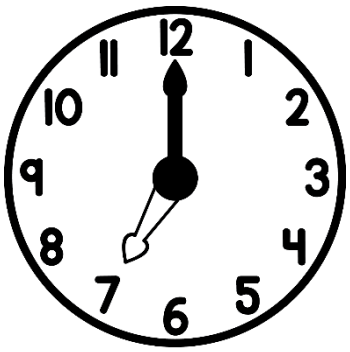

:

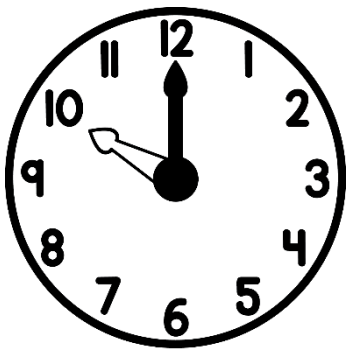

:

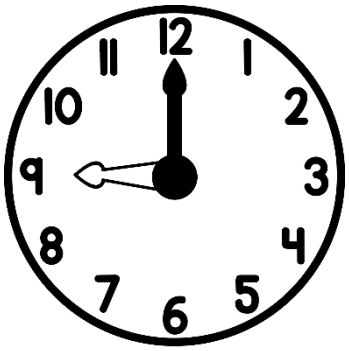

:

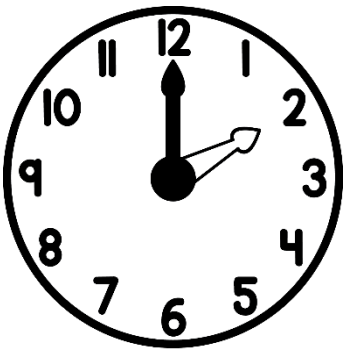

:

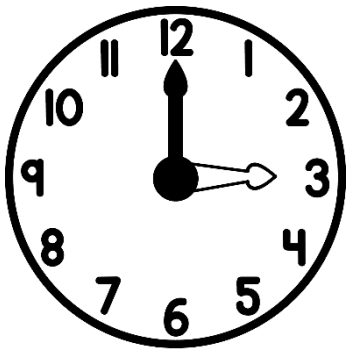

:

This was: Easy Just Right Hard
(Circle one)

© Miss Giraffe

Name _____

C

telling time

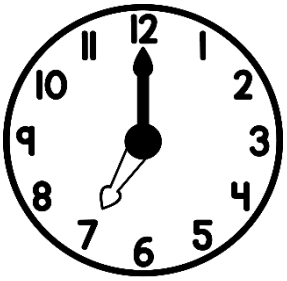

Write the time.

:

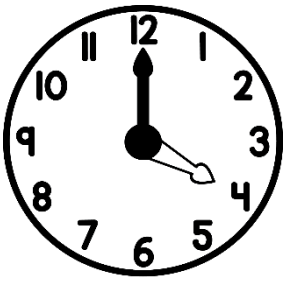

:

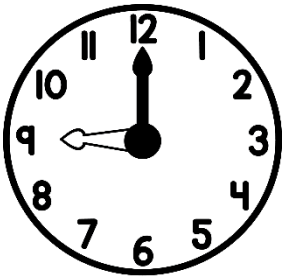

:

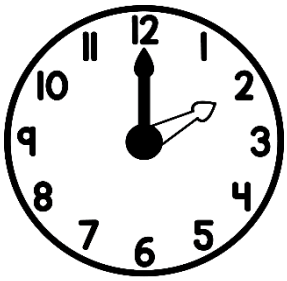

:

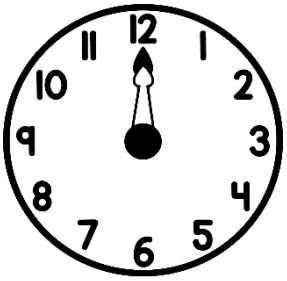

:

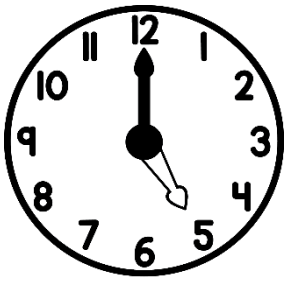

:

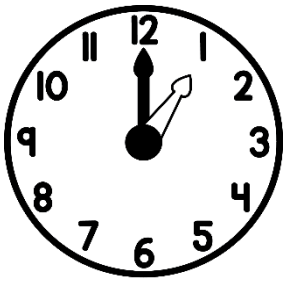

:

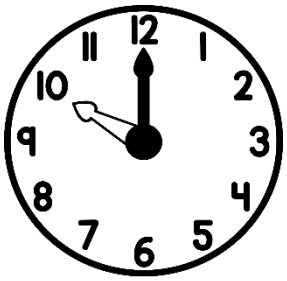

:

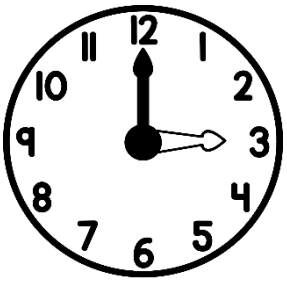

:

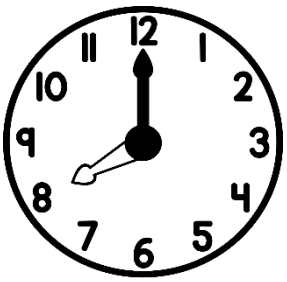

:

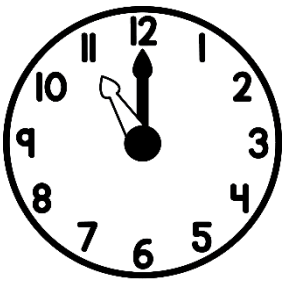

:

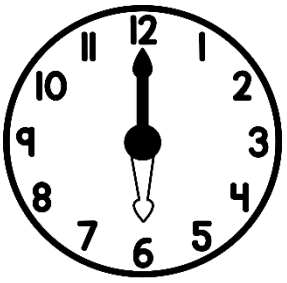

:

This was: Easy Just Right Hard
(Circle one)

© Miss Giraffe

Name _____

C

telling time

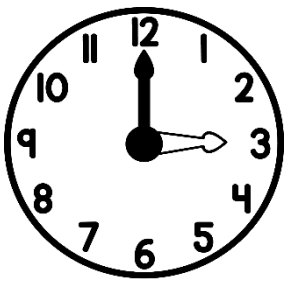

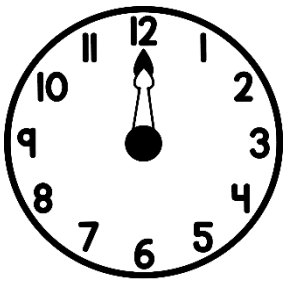

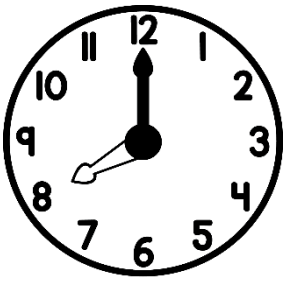

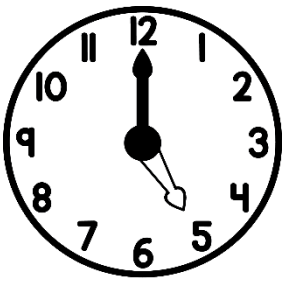

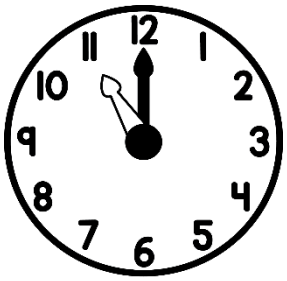

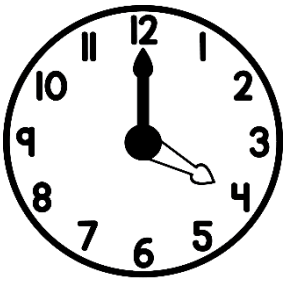

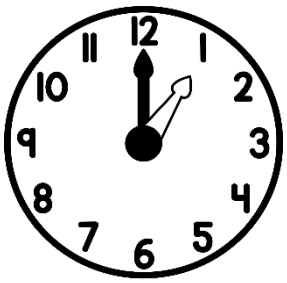

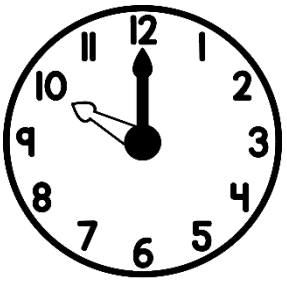

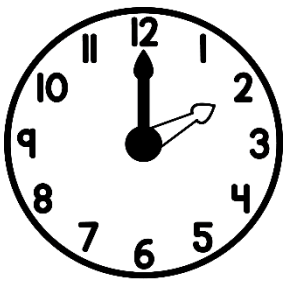

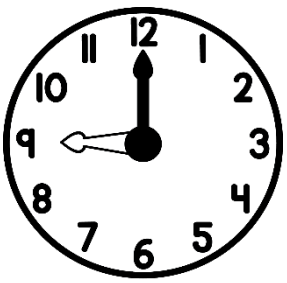

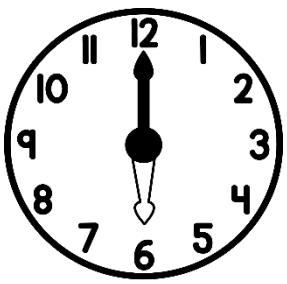

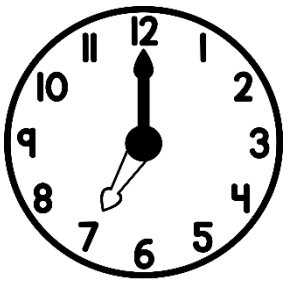

Write the time.

:

:

:

:

:

:

:

:

:

:

:

:

This was: Easy Just Right Hard
(Circle one)

© Miss Giraffe

Name _____

C

telling time

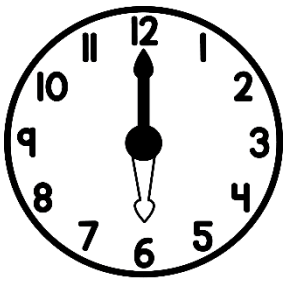

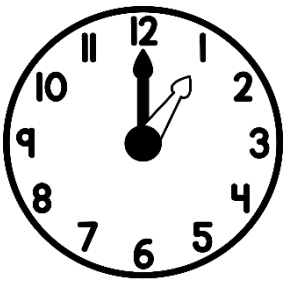

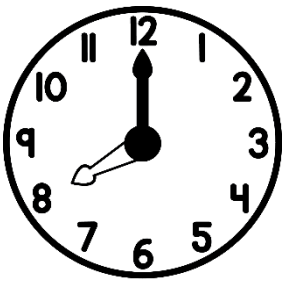

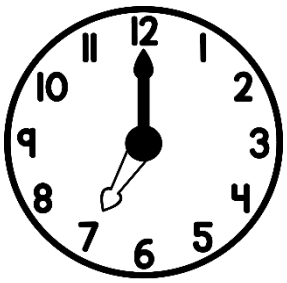

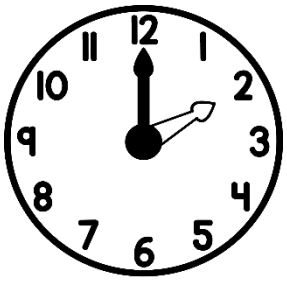

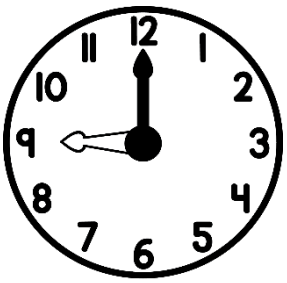

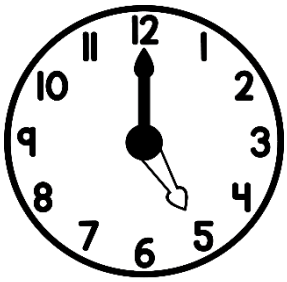

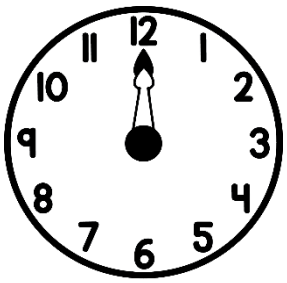

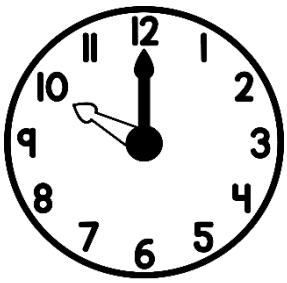

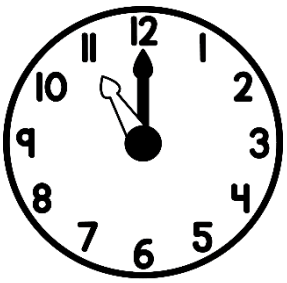

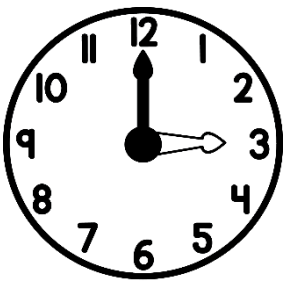

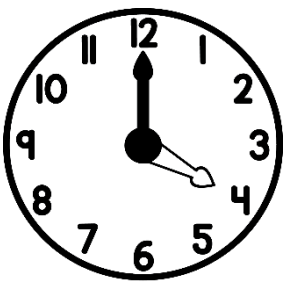

Write the time.

:

:

:

:

:

:

:

:

:

:

:

:

This was: Easy Just Right Hard
(Circle one)

© Miss Giraffe

Name _____

A

telling time

Draw hands on each clock to show the time.

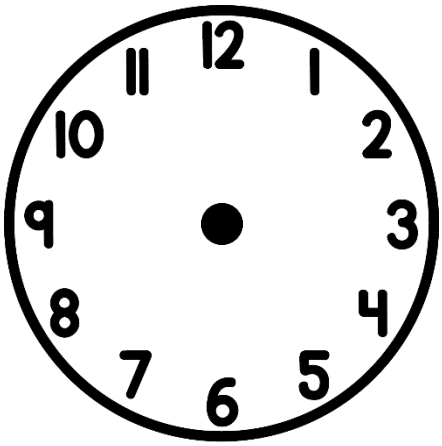

12:00

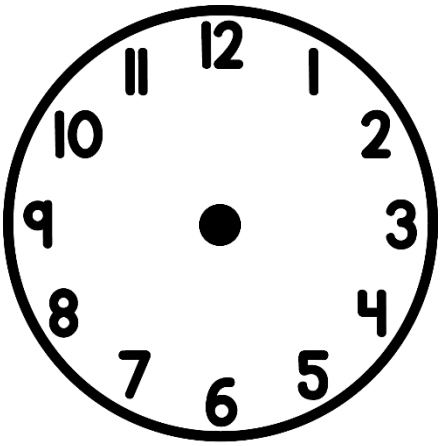

5:00

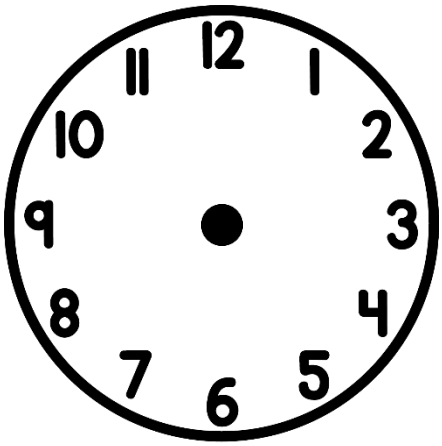

8:00

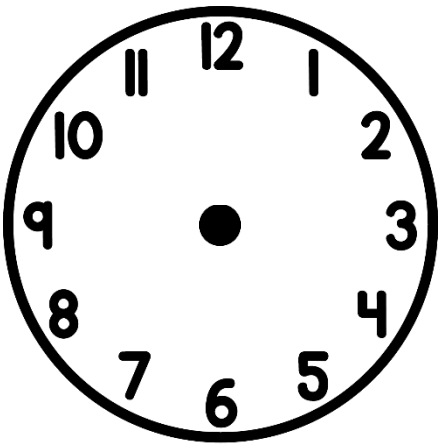

9:00

This was: Easy Just Right Hard
(Circle one)

© Miss Giraffe

Name _____

A

telling time

Draw hands on each clock to show the time.

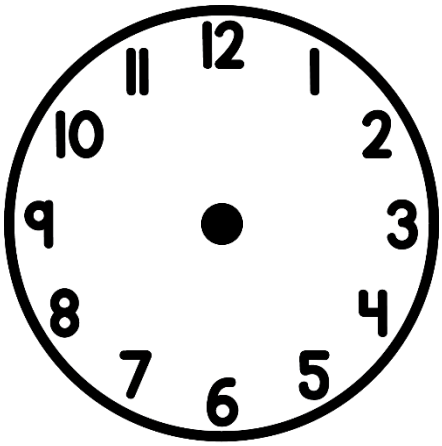

3:00

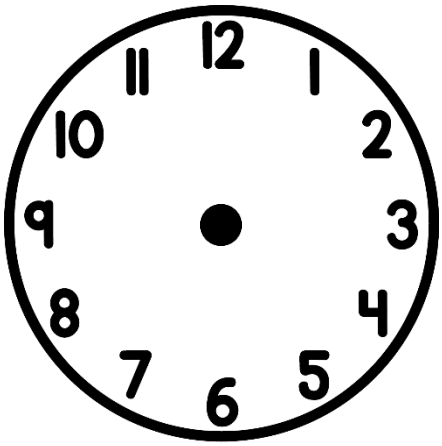

10:00

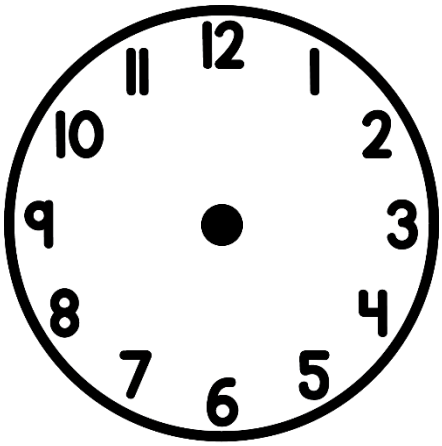

6:00

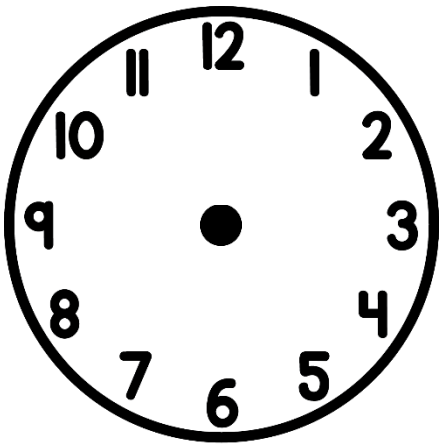

2:00

This was: Easy Just Right Hard
(Circle one)

© Miss Giraffe

Name _____

A

telling time

Draw hands on each clock to show the time.

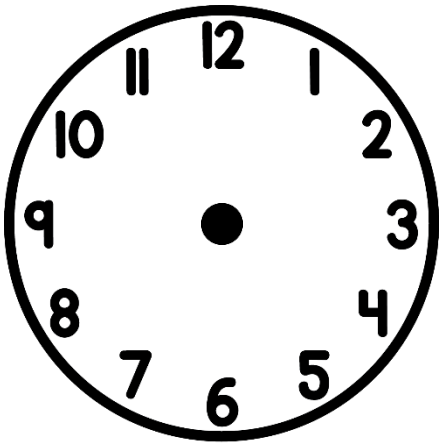

4:00

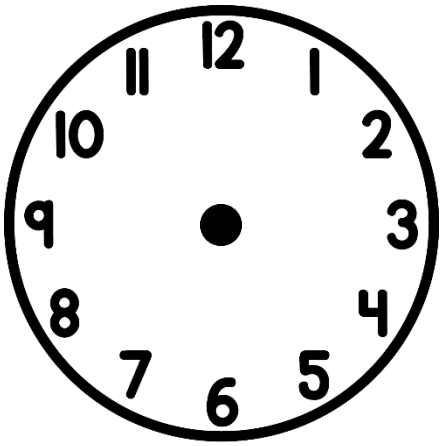

11:00

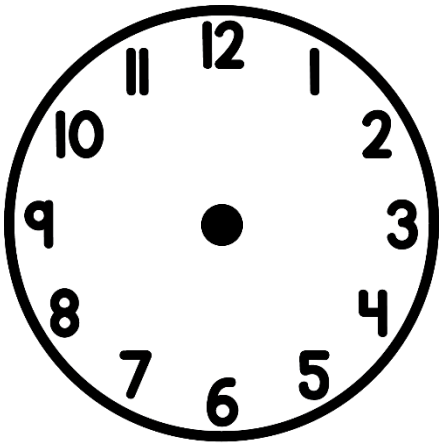

8:00

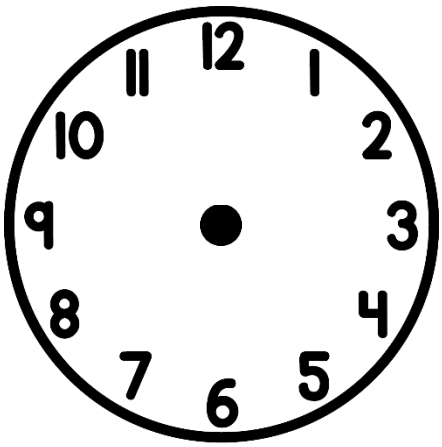

3:00

This was: Easy Just Right Hard
(Circle one)

© Miss Giraffe

Name _____

A

telling time

Draw hands on each clock to show the time.

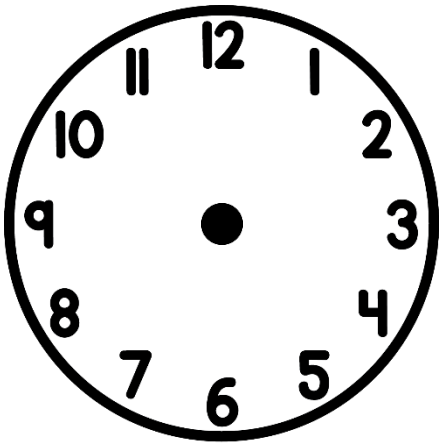

5:00

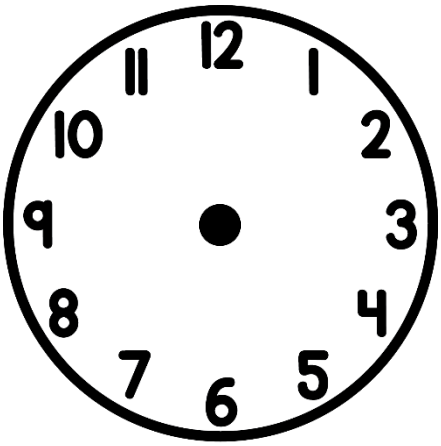

8:00

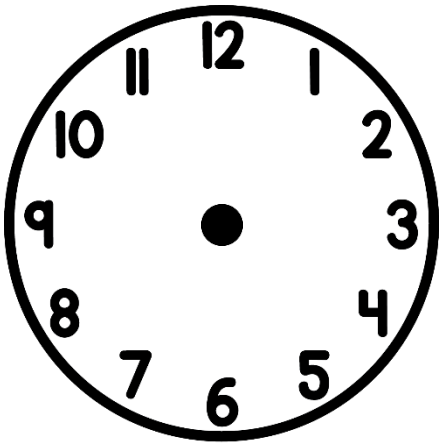

1:00

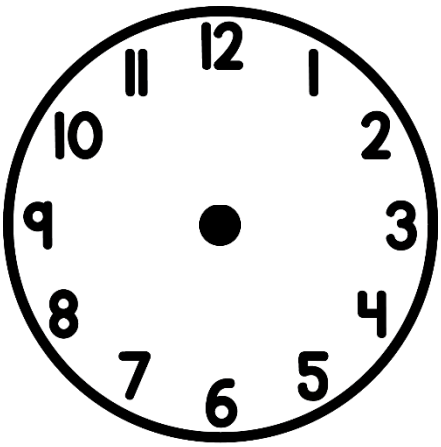

7:00

This was: Easy Just Right Hard
(Circle one)

© Miss Giraffe

Name _____

B

telling time

Draw hands on each clock to show the time.

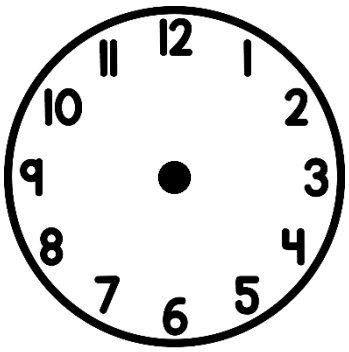

12:00

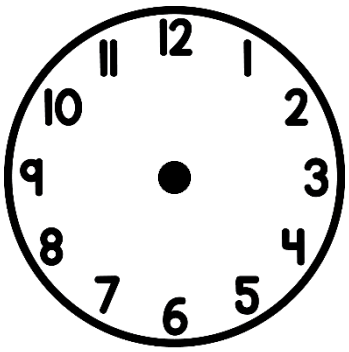

3:00

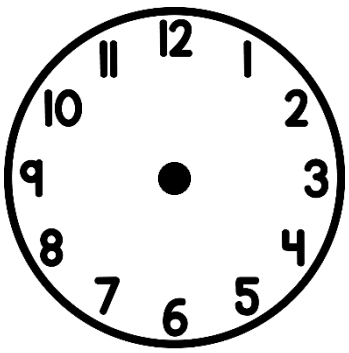

8:00

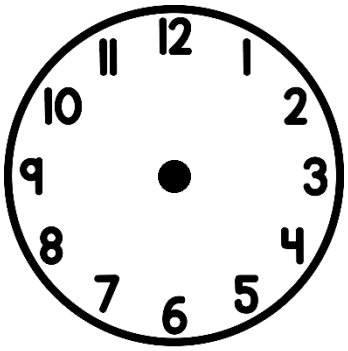

4:00

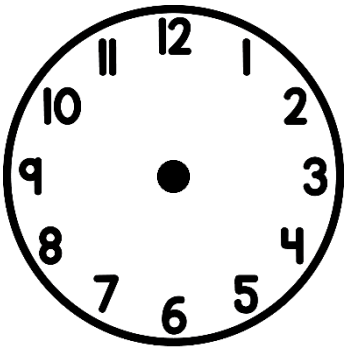

10:00

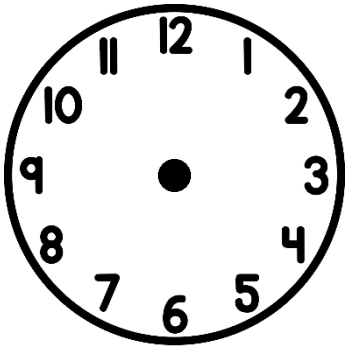

2:00

This was: Easy Just Right Hard
(Circle one)

© Miss Giraffe

Name _____

B

telling time

Draw hands on each clock to show the time.

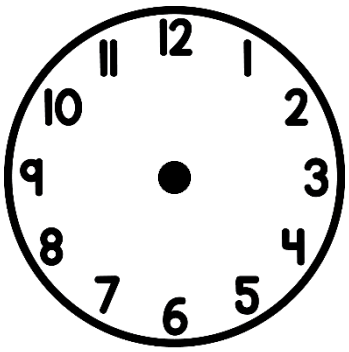

7:00

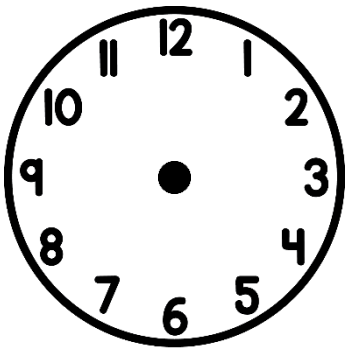

4:00

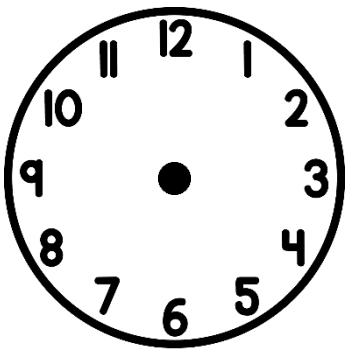

5:00

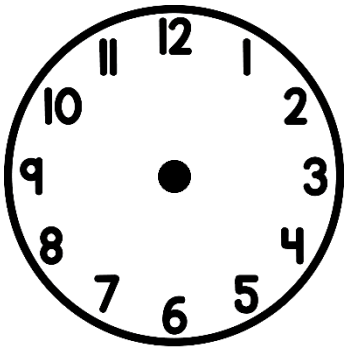

12:00

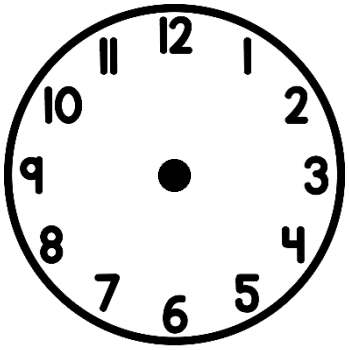

8:00

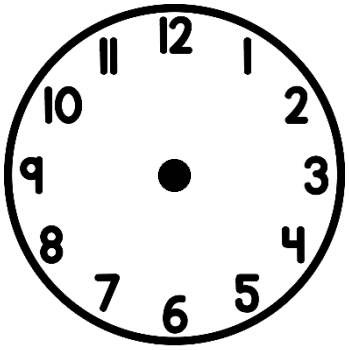

1:00

This was: Easy Just Right Hard
(Circle one)

© Miss Giraffe

Name _____

B

telling time

Draw hands on each clock to show the time.

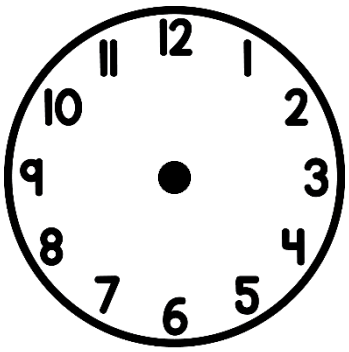

9:00

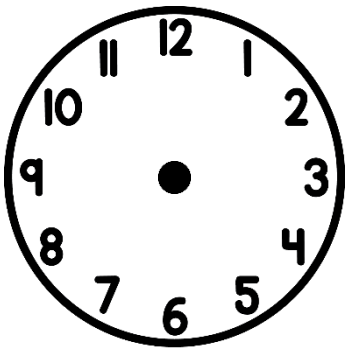

2:00

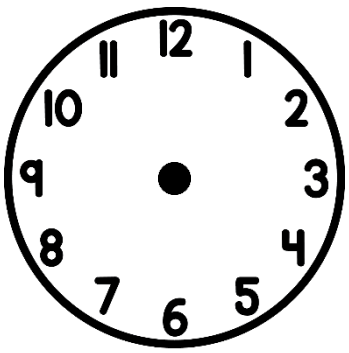

10:00

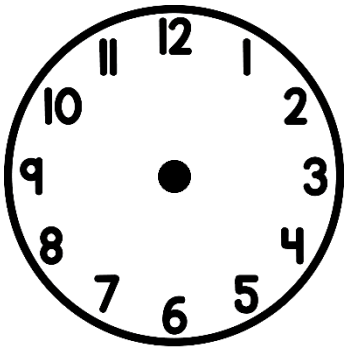

4:00

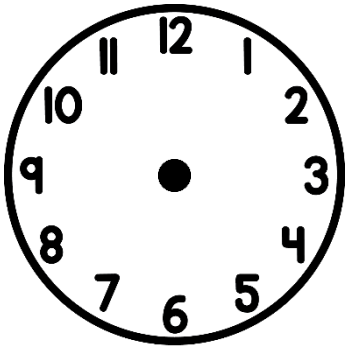

1:00

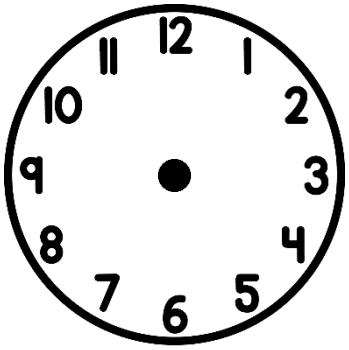

5:00

This was: Easy Just Right Hard
(Circle one)

© Miss Giraffe

Name _____

B

telling time

Draw hands on each clock to show the time.

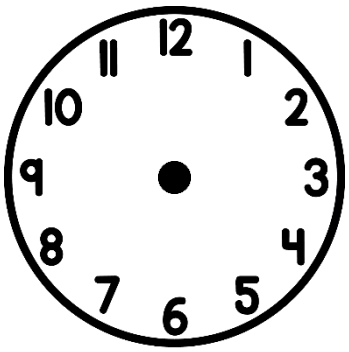

8:00

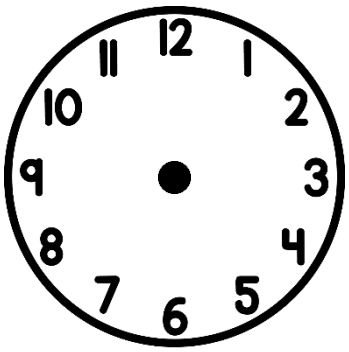

11:00

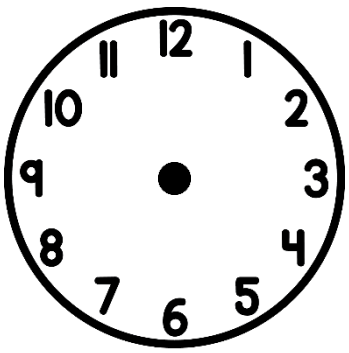

6:00

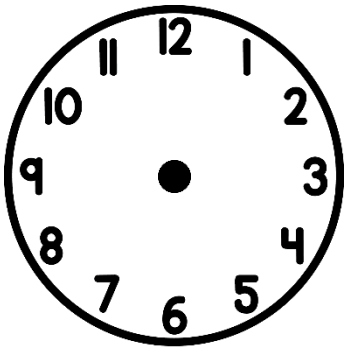

4:00

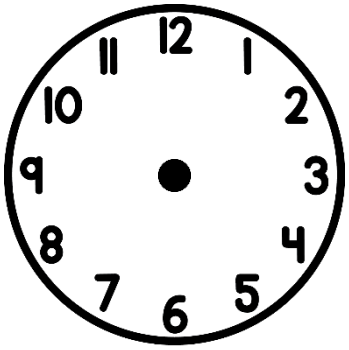

7:00

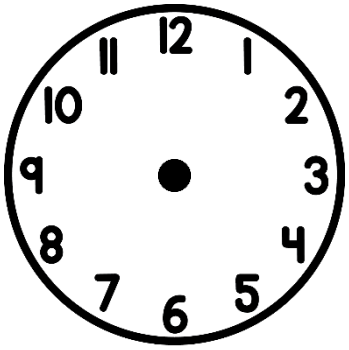

9:00

This was: Easy Just Right Hard
(Circle one)

© Miss Giraffe

Name _____

B

telling time

Draw hands on each clock to show the time.

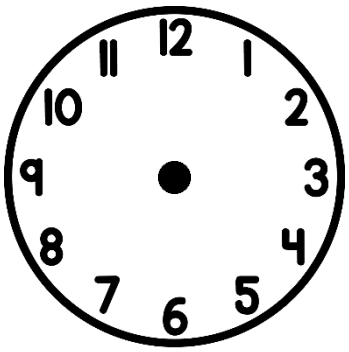

3:00

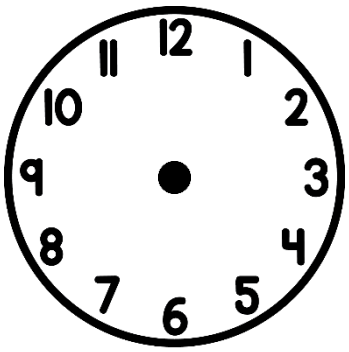

9:00

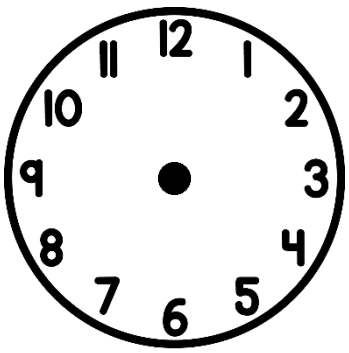

1:00

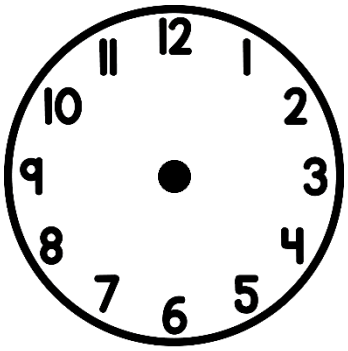

4:00

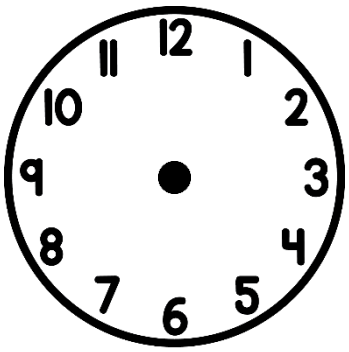

6:00

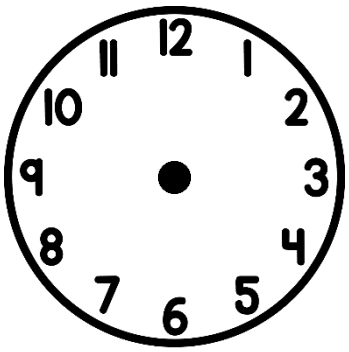

8:00

This was: Easy Just Right Hard
(Circle one)

© Miss Giraffe

Name _____

B

telling time

Draw hands on each clock to show the time.

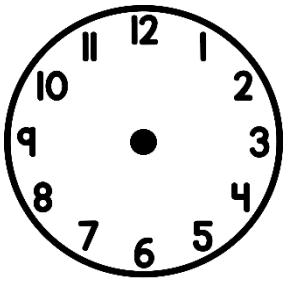

1:00

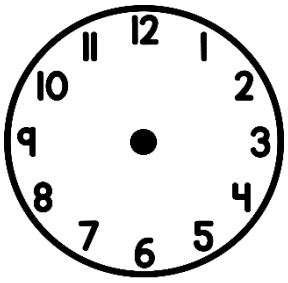

2:00

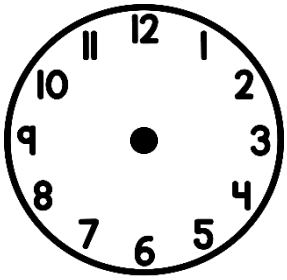

3:00

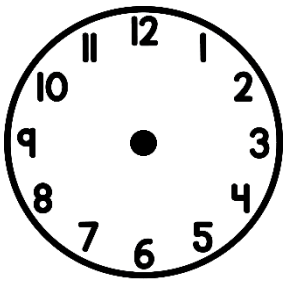

4:00

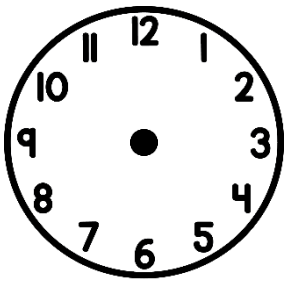

5:00

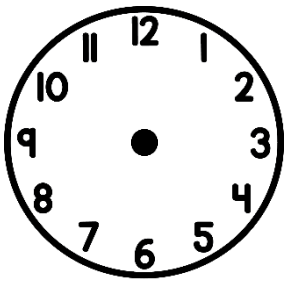

6:00

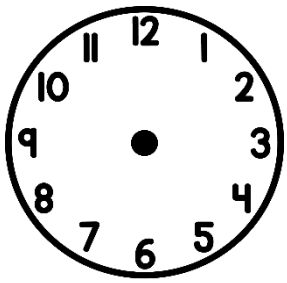

7:00

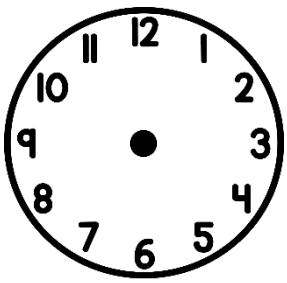

8:00

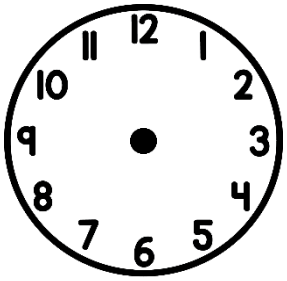

9:00

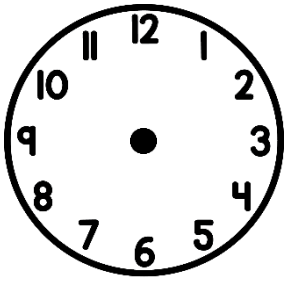

10:00

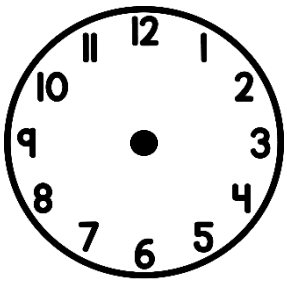

11:00

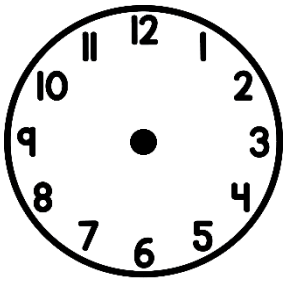

12:00

This was: Easy Just Right Hard
(Circle one)

© Miss Giraffe

Name _____

C

telling time

Draw hands on each clock to show the time.

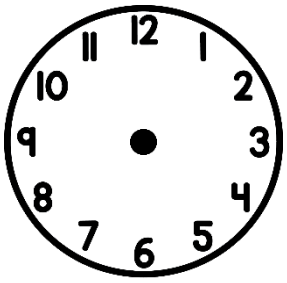

8:00

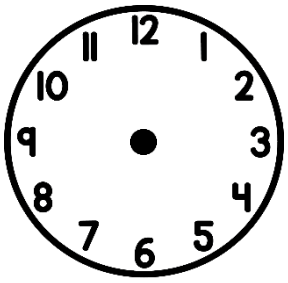

11:00

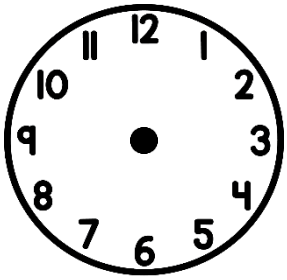

3:00

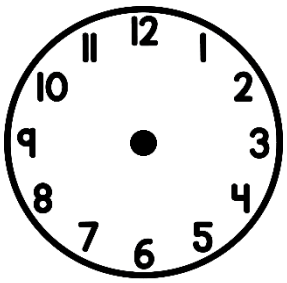

10:00

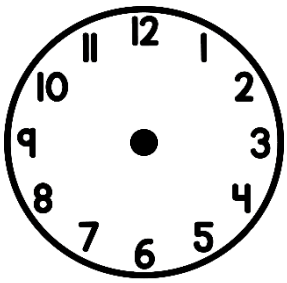

12:00

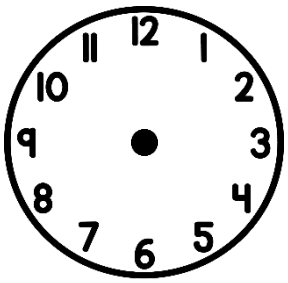

6:00

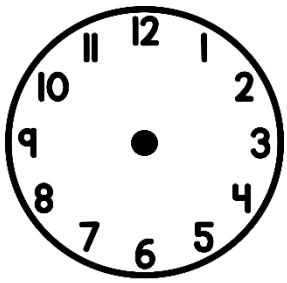

4:00

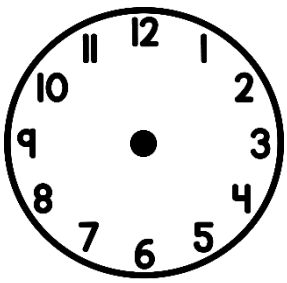

1:00

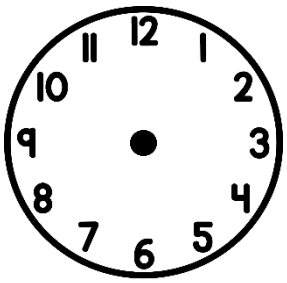

2:00

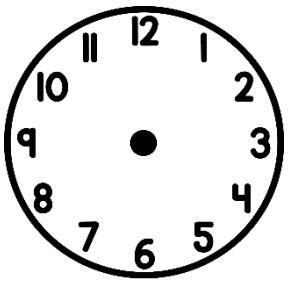

9:00

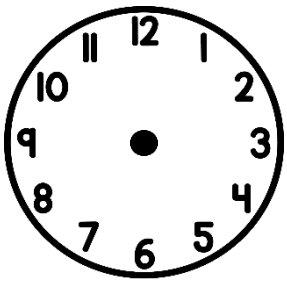

5:00

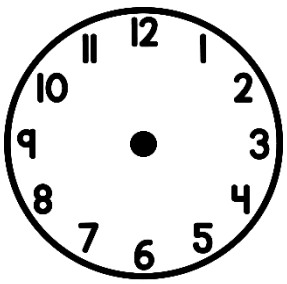

7:00

This was: Easy Just Right Hard
(Circle one)

© Miss Giraffe

Name _____

C

telling time

Draw hands on each clock to show the time.

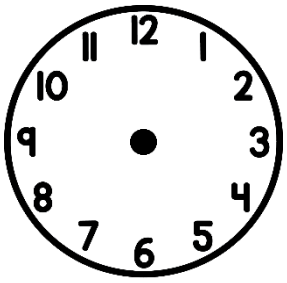

9:00

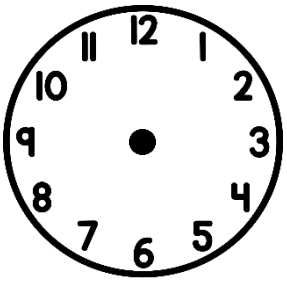

5:00

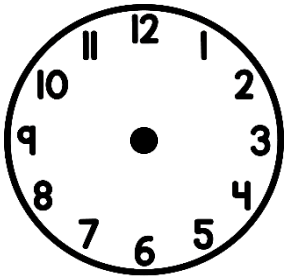

7:00

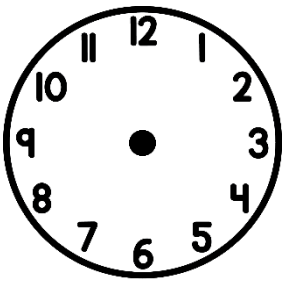

2:00

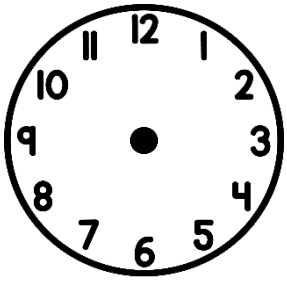

8:00

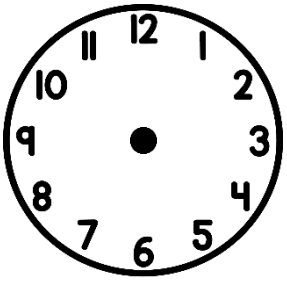

1:00

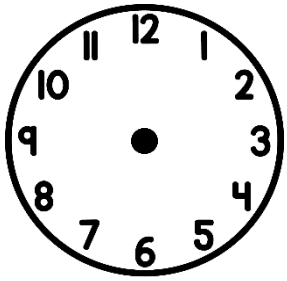

4:00

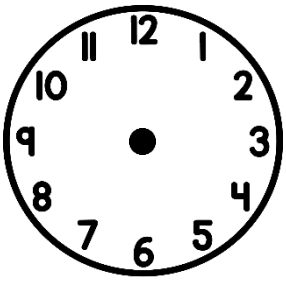

10:00

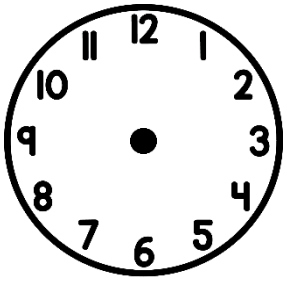

3:00

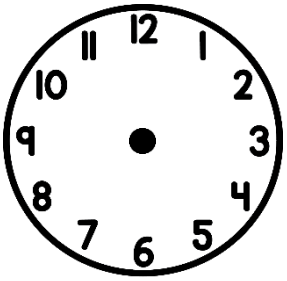

11:00

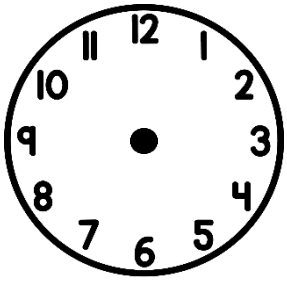

12:00

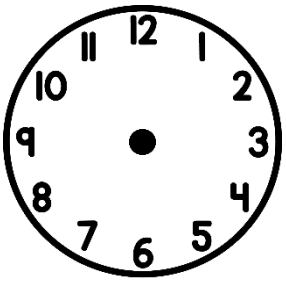

6:00

This was: Easy Just Right Hard
(Circle one)

© Miss Giraffe

Name _____

C

telling time

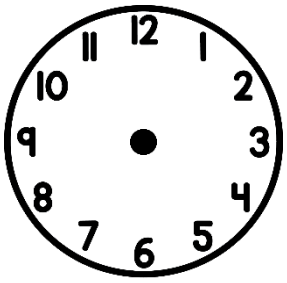

Draw hands on each clock to show the time.

4:00

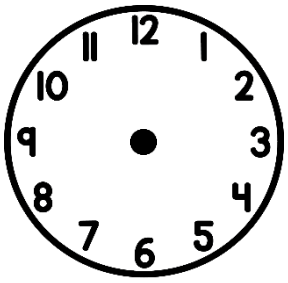

1:00

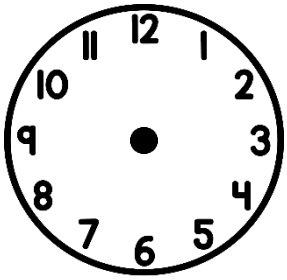

10:00

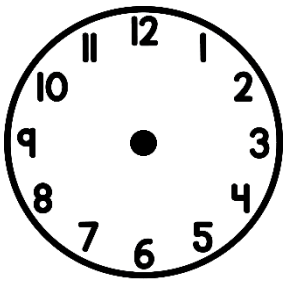

8:00

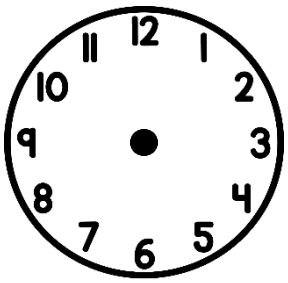

2:00

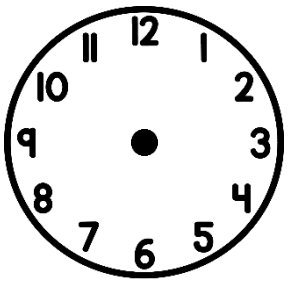

6:00

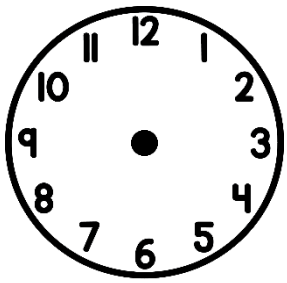

7:00

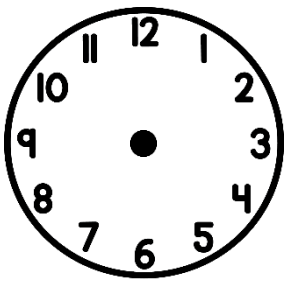

3:00

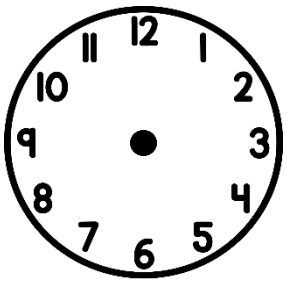

11:00

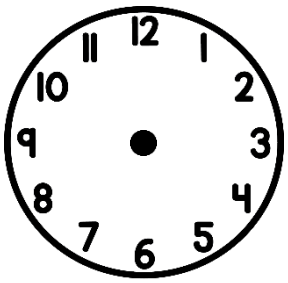

5:00

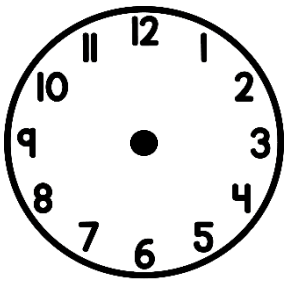

12:00

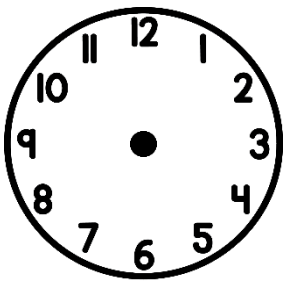

9:00

This was: Easy Just Right Hard
(Circle one)

© Miss Giraffe

Make a Clock

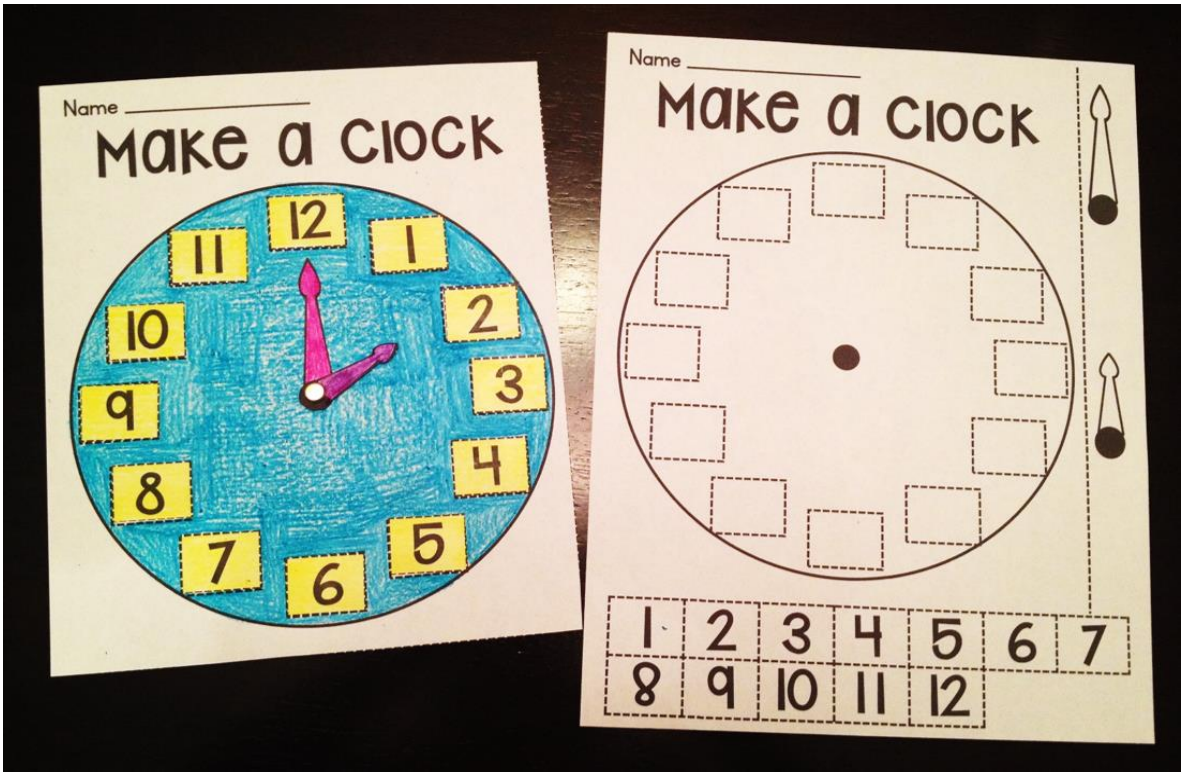

Directions:

- If you're going to allow student to color their clock, I recommend letting them do that first.
- Once they color, have them cut out their clock and pieces.
- Students glue the numbers into the correct spots on the clock.
- Next, have students attach a brass fastener in the black dot on their clock hands and through the black dot in the center of the clock to create moving hands.

Name _____

Make a Clock

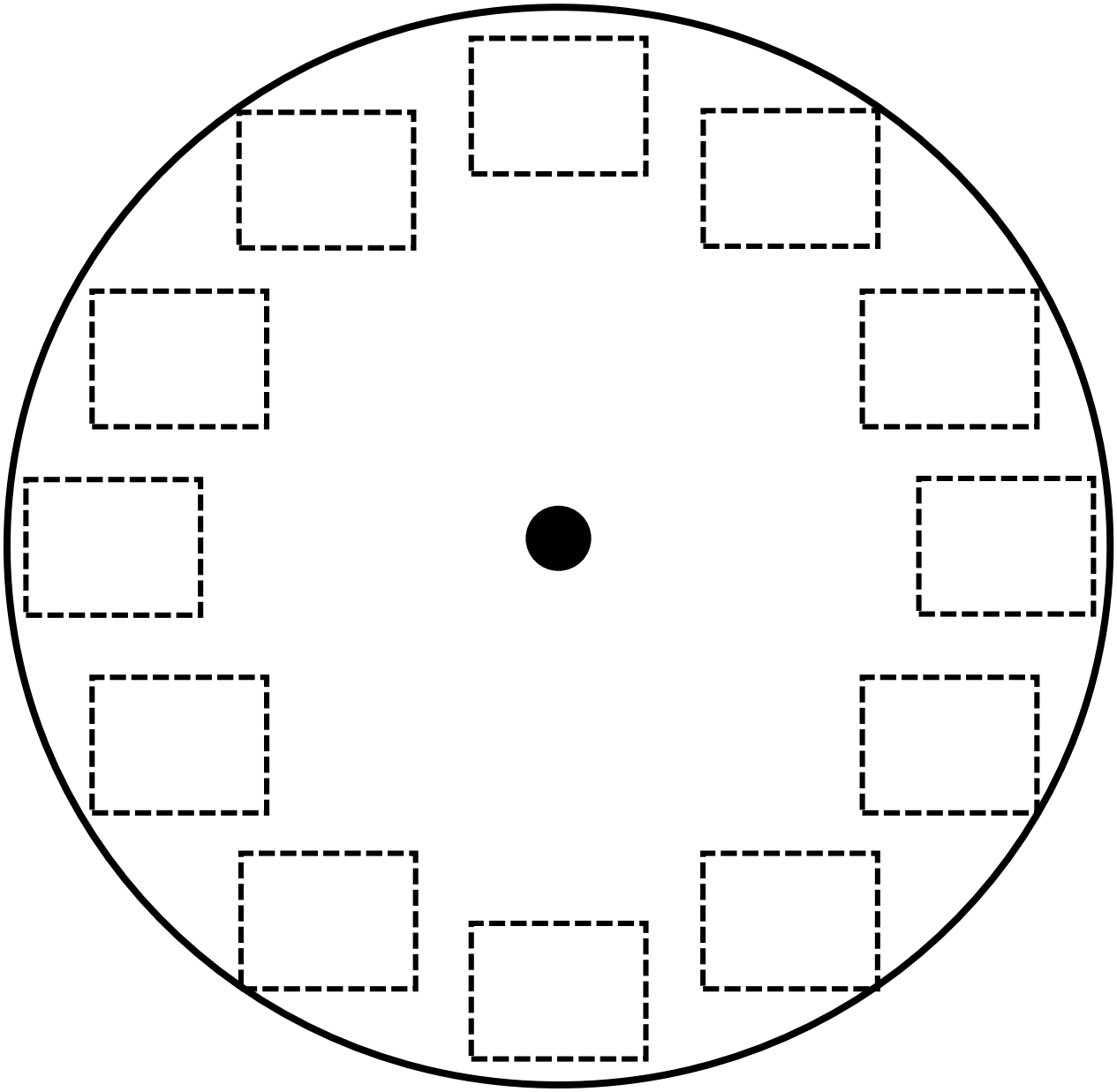

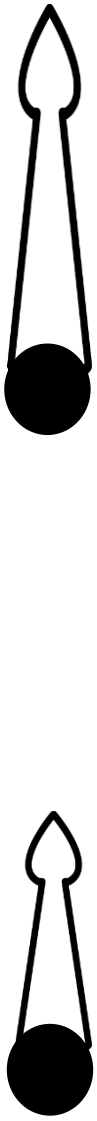

1	2	3	4	5	6	7
8	9	10	11	12		

Extra Pieces

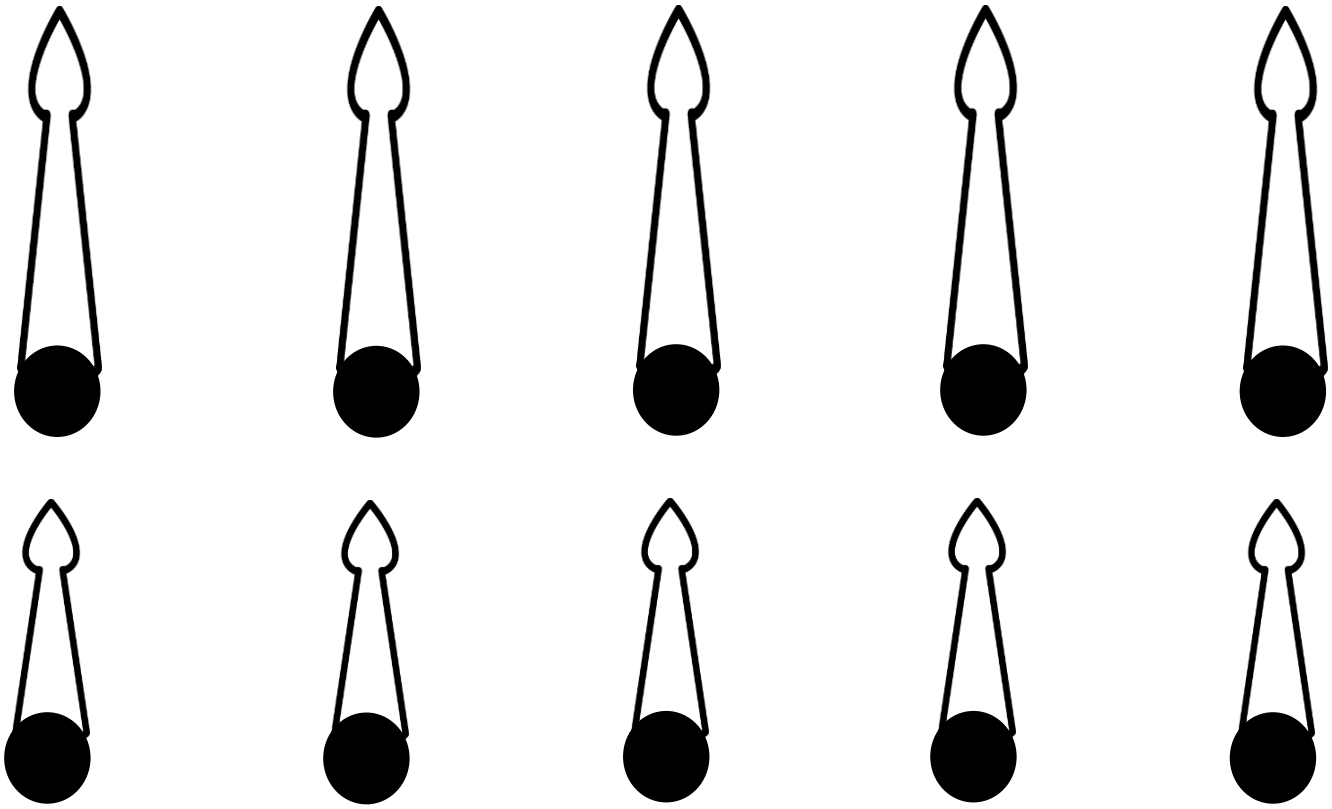

1	2	3	4	5	6	7
8	9	10	11	12		

1	2	3	4	5	6	7
8	9	10	11	12		

Spinnin' Time

Spin the clock spinner to figure out the **hour**.

Example

If the spinner lands on 3, it is 3:00.

Color in the football with that time. If there isn't one left to color, your turn is over.

The first person to color in all of their footballs wins!

Spinnin' Time

Spin the clock spinner to figure out the **hour**.

Example

If the spinner lands on 3, it is 3:00.

Color in the football with that time. If there isn't one left to color, skip it.

Keep spinning until all of your footballs are colored in.

Roll 'n Spin

Spin the clock spinner to figure out the **hour**.

Roll the dice to figure out the **minute**.

Color in the football with the time you made. If it is already colored, your turn is over.

The first person to color in all of their footballs wins!

Roll 'n Spin

Spin the clock spinner to figure out the **hour**.

Roll the dice to figure out the **minute**.

Color in the football with the time you made. If it is already colored, skip it.

Keep rolling until all of your footballs are colored in!

Roll 'n Spin

Teacher Directions:

Give student a paperclip to use as a spinner for the "Spin It" clock sheet. I personally print it on a piece of color paper and laminate it first for durability. You could also attach the paperclip with a brass fastener if you'd like. I recommend printing the dice on thick paper before you cut and assemble.

Have students spin the spinner then roll the dice to figure out the time. The spinner figures out the hour and the dice figures out the minutes (:00 or :30). They find the time they made on their sheet and color in the football with that time. I included 3 different pages so students can have different ones. You could make it a fun game where they roll/spin and color on their recording sheet, racing a partner. If the spot is already colored in, they can't color in anything else – and the first person to color in all of their footballs wins!

Differentiation: I included a very plain digital time version for easily distracted students.

There is also a "Spinnin' Time" version for when you are only practicing time to the hour where students only spin to figure out the time and color in their footballs.

Spin It!

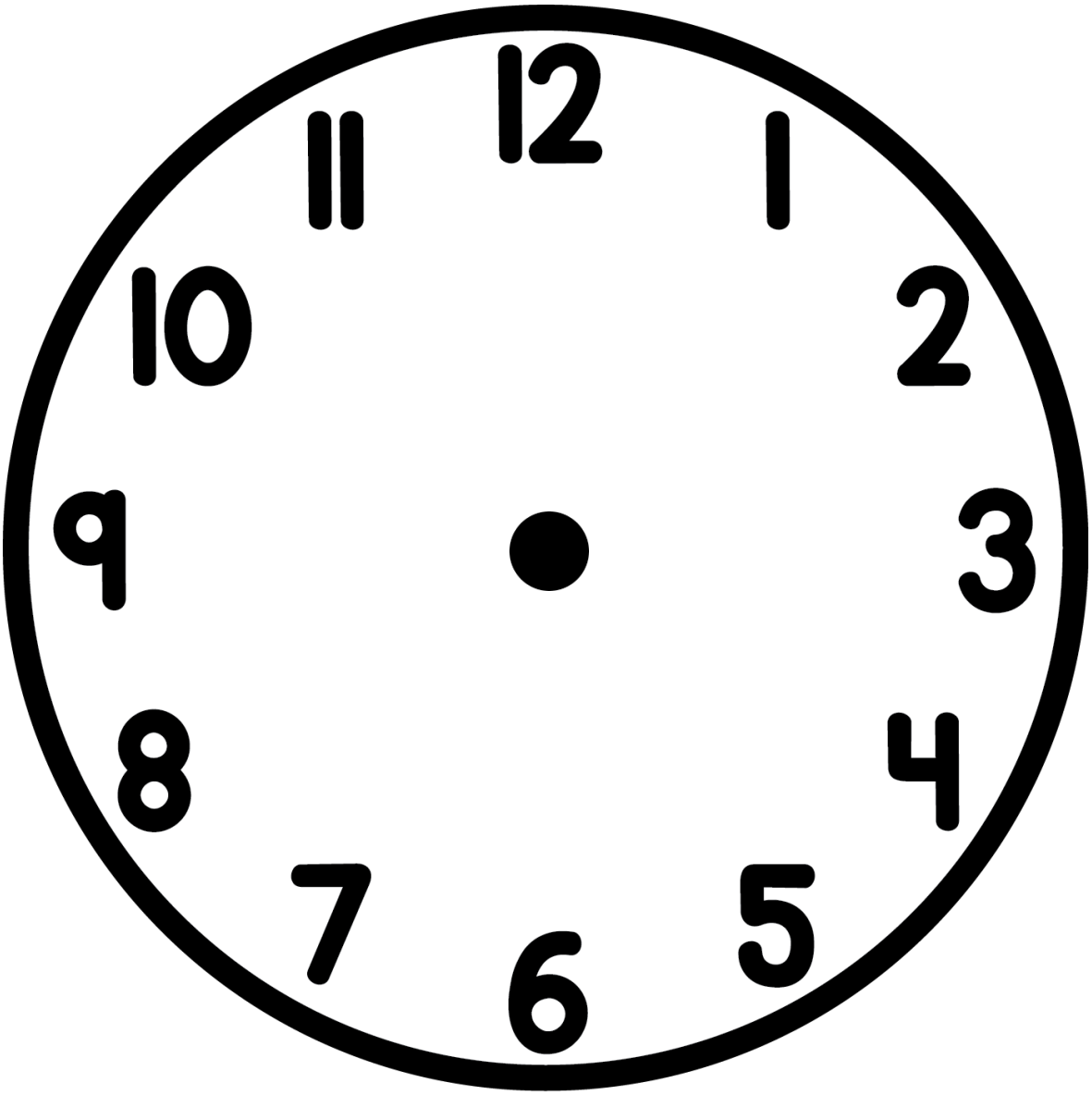

Spin 'n Roll

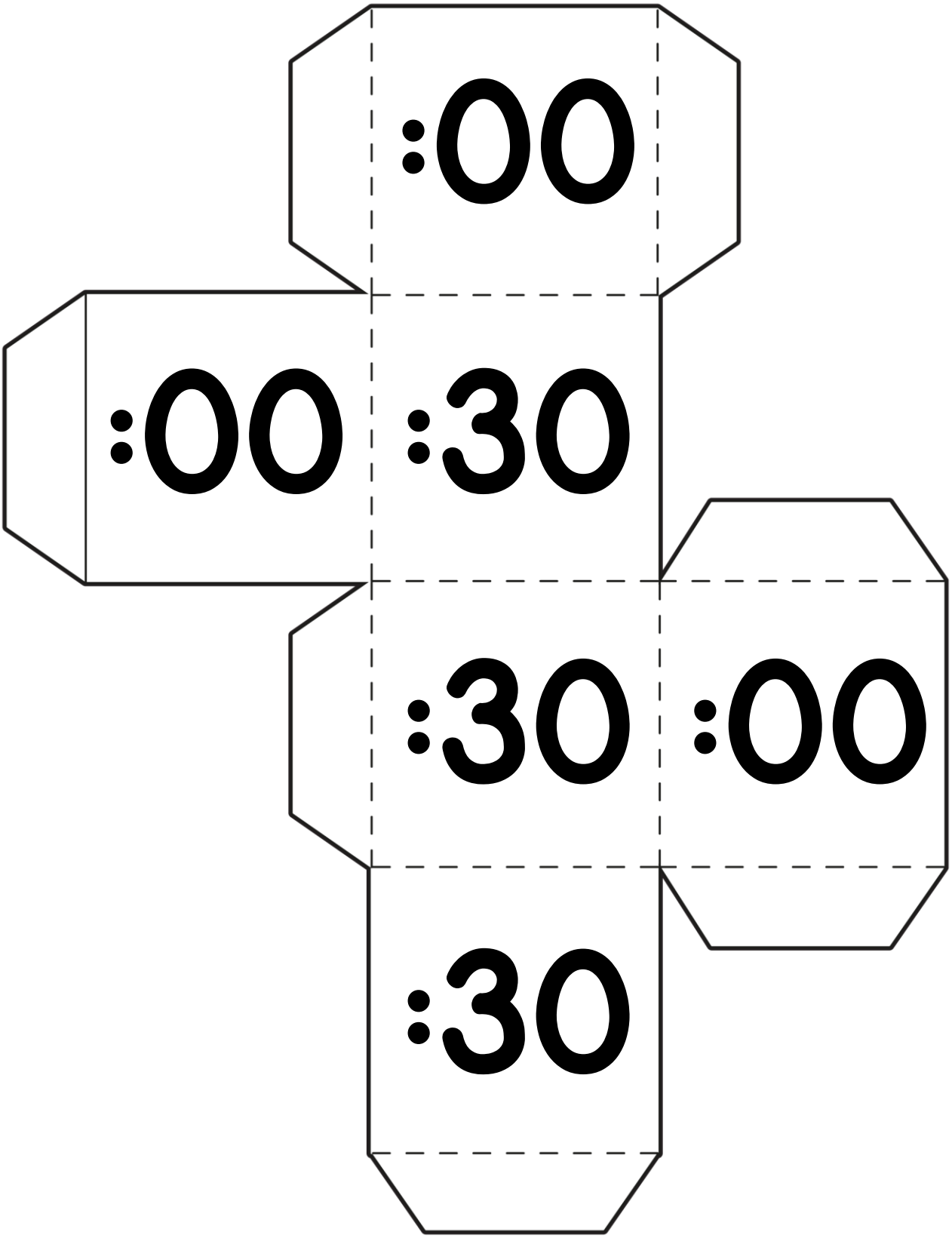

Name _____

Roll 'n Spin

1:00	9:00	5:30
2:00	10:00	6:30
3:00	11:00	7:30
4:00	12:00	8:30
5:00	1:30	9:30
6:00	2:30	10:30
7:00	3:30	11:30
8:00	4:30	12:30

Name _____

Roll 'n Spin

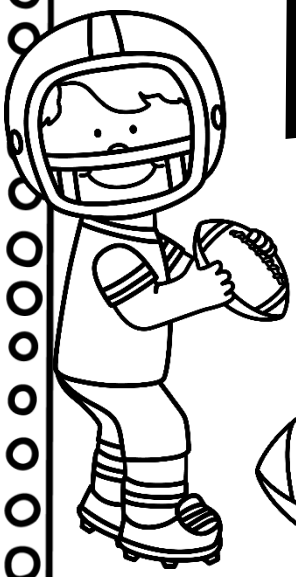

4:00

9:30

2:00

8:00

1:30

11:30

12:30

1:00

4:30

7:30

3:30

9:00

5:30

6:00

6:30

10:30

11:00

3:00

7:00

2:30

5:00

8:30

12:00

10:00

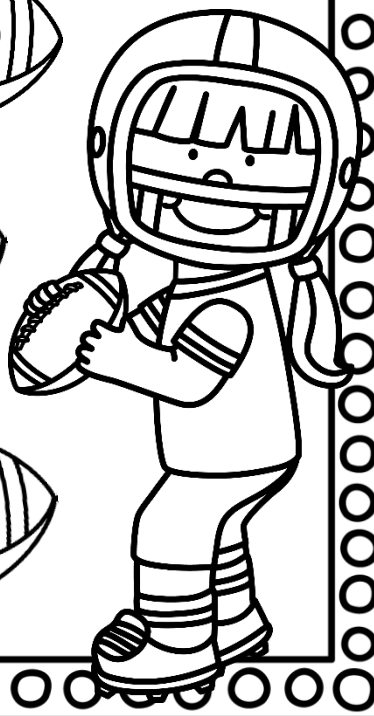

Name _____

Roll 'n Spin

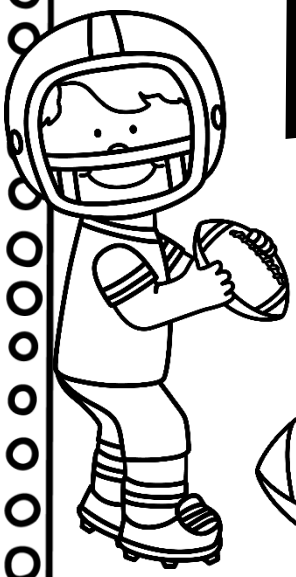

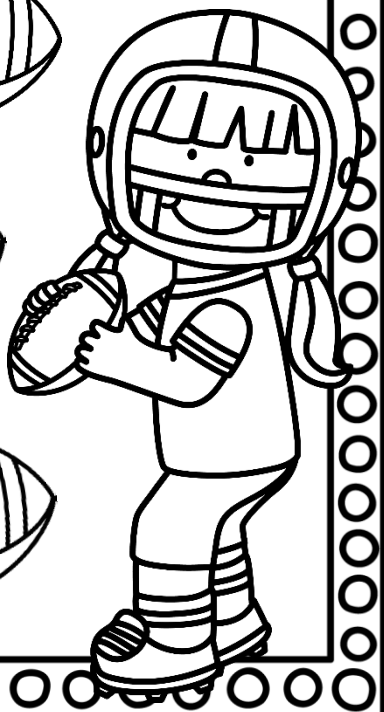

5:30 3:00 10:30

12:30 9:00 3:30

2:00 11:30 10:00

8:00 6:00 5:00

4:30 2:30 1:30

7:00 8:30 12:00

7:30 1:00 4:00

9:30 6:30 11:00

Name _____

Roll 'n Spin

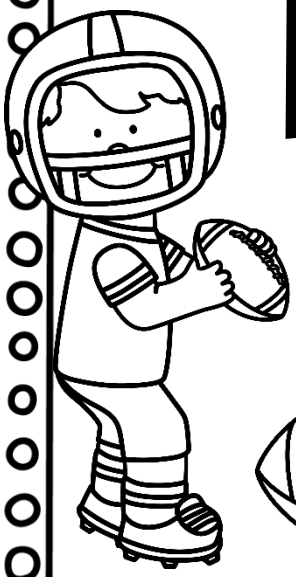

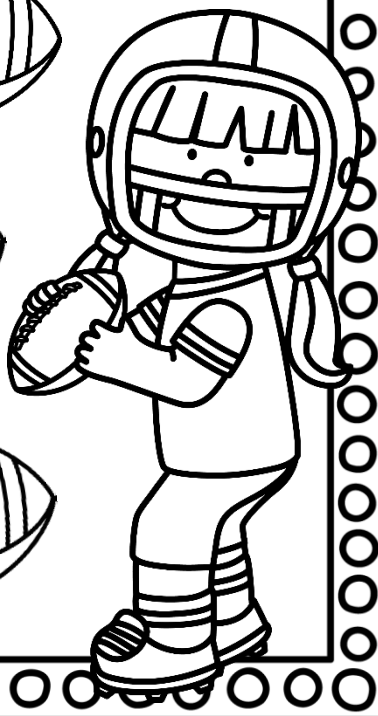

1:00 2:00 3:00

4:00 5:00 6:00

7:00 8:00 9:00

10:00 11:00 12:00

1:30 2:30 3:30

4:30 5:30 6:30

7:30 8:30 9:30

10:30 11:30 12:30

Name _____

Spinnin' Time

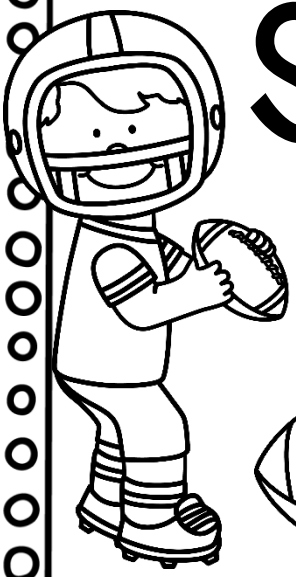

2:00

10:00

5:00

7:00

4:00

2:00

10:00

8:00

9:00

3:00

6:00

1:00

11:00

12:00

7:00

6:00

3:00

9:00

4:00

11:00

12:00

5:00

1:00

8:00

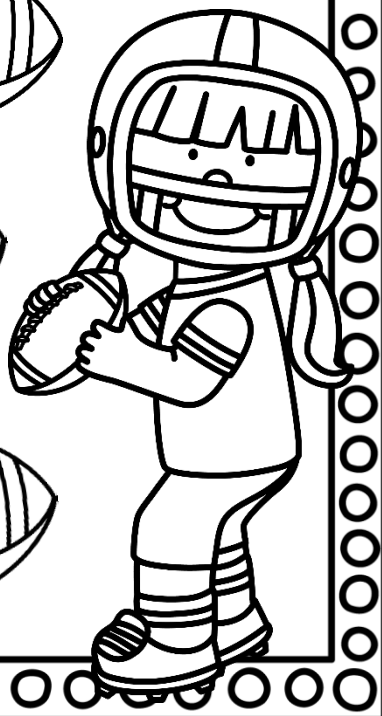

Name _____

Spinnin' Time

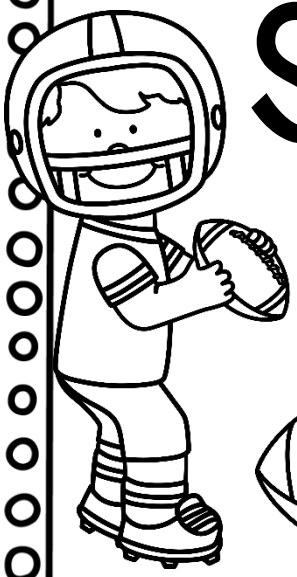

8:00 3:00 6:00

4:00 12:00 1:00

6:00 7:00 8:00

4:00 10:00 2:00

1:00 12:00 11:00

5:00 3:00 9:00

11:00 10:00 5:00

7:00 2:00 9:00

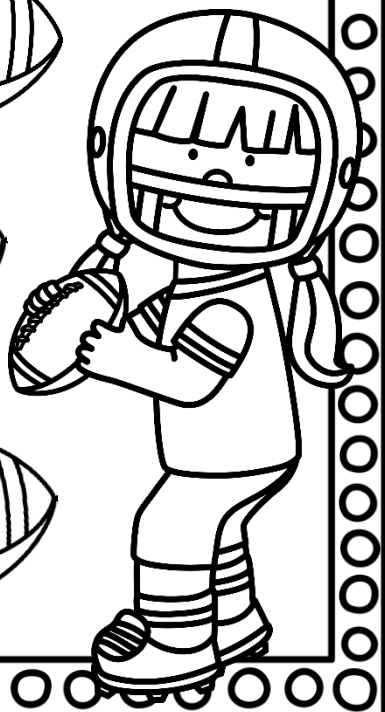

Name _____

Spinnin' Time

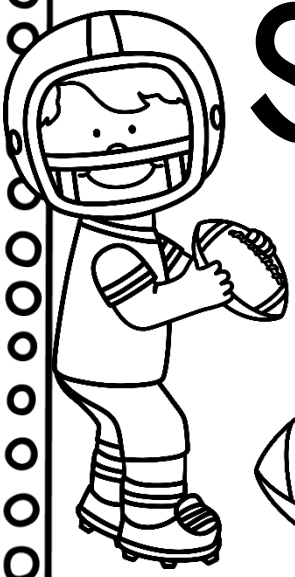

11:00

4:00

1:00

2:00

7:00

10:00

8:00

10:00

5:00

3:00

4:00

8:00

11:00

12:00

9:00

2:00

5:00

6:00

7:00

1:00

9:00

6:00

12:00

10:00

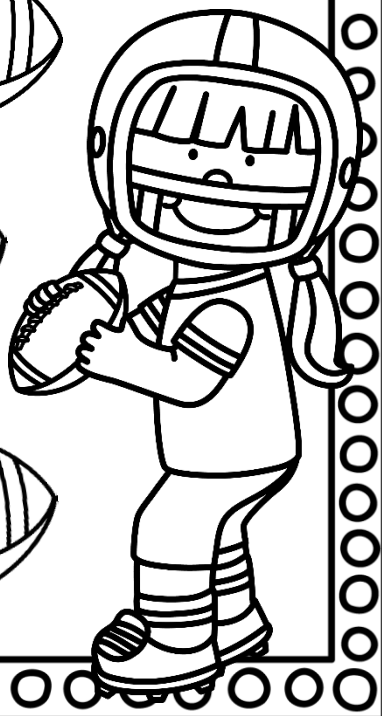

Clock Mat

Pick a time strip

3:00

Draw it on your clock

Write the time

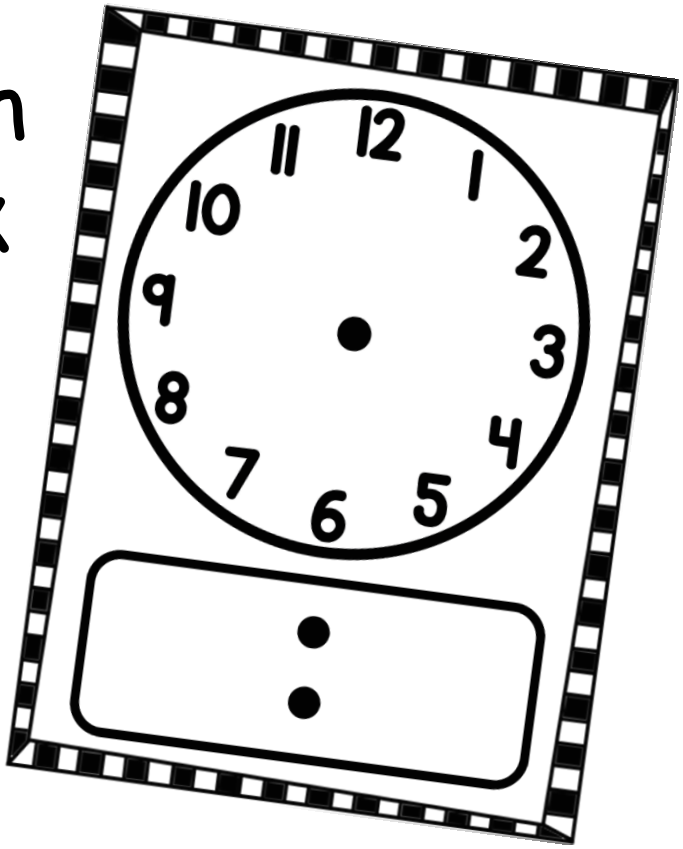

Clock Mat

Teacher Directions:

This is a simple clock mat for students to practice drawing and telling time. It is perfect for small groups or centers.

Laminate it or put it in a sheet protector so that students can write on it with a dry erase marker.

For small group, tell students a time and have them draw it on the clock. Then, have them write it in digital form below.

For more of a center activity, have students choose a time strip and draw it on their clock then write it below or vice versa. They can work on JUST hour, half-hour, or written form or mix them for more of a challenge.

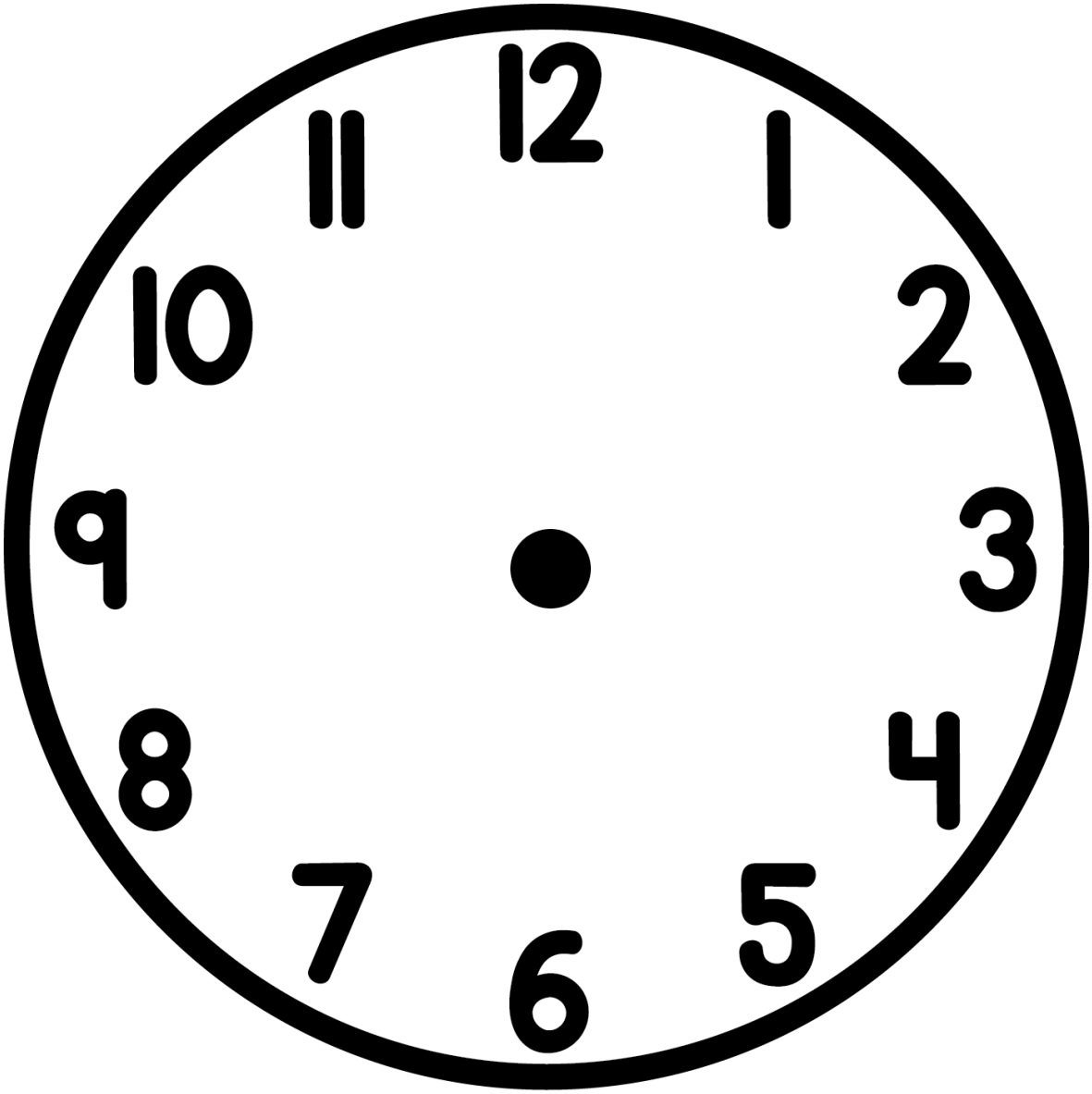
12
1
2
3
4
5
6
7
8
9
10
11

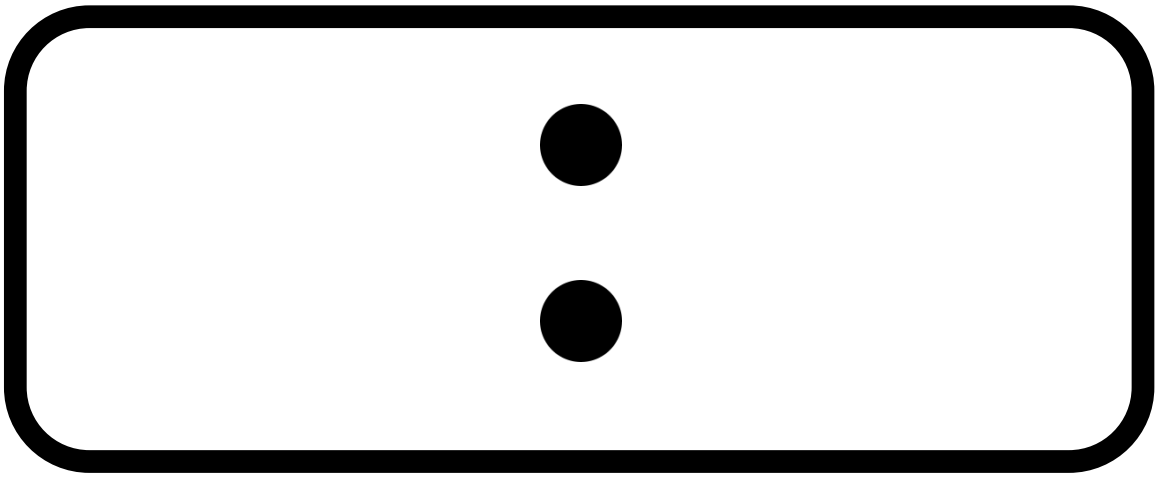

1:00	2:00
3:00	4:00
5:00	6:00
7:00	8:00
9:00	10:00
11:00	12:00

© Miss Giraffe

1:30	2:30
3:30	4:30
5:30	6:30
7:30	8:30
9:30	10:30
11:30	12:30

© Miss Giraffe

one o'clock

two o'clock

three o'clock

four o'clock

five o'clock

six o'clock

© Miss Giraffe

seven o'clock

eight o'clock

nine o'clock

ten o'clock

eleven o'clock

twelve o'clock

© Miss Giraffe

one thirty

two thirty

three thirty

four thirty

five thirty

six thirty

© Miss Giraffe

seven thirty

eight thirty

nine thirty

ten thirty

eleven thirty

twelve thirty

© Miss Giraffe

Match the Time

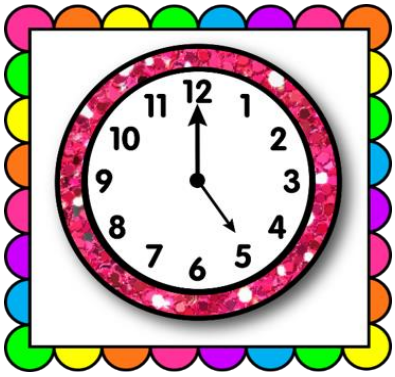

Match each clock to the digital time it shows.

5:00

Show your matches on your recording sheet by drawing the time on the clock and writing in the digital time.

Match the Time

Teacher Directions:

There are 2 different centers here:
1) Matching 12 clocks that show the time to the hour
2) Matching 12 clocks that show the time to the half hour

Students simply match the clocks to the correct time and then record it on their recording sheets by drawing the time on the blank clock and writing the time underneath.

There are 3 different levels of recording sheets – one with 12 blank clocks to use all of the cards (recommended) and 2 easier versions for students who struggle with only 6 clocks or 4 clocks. To make this activity more difficult, mix 12 of the hour / half hour clocks together for mixed practice. To make this activity even harder, mix all 24 of the clocks/cards together and copy the 12-clock recording sheet back to back to combine both centers.

1:00

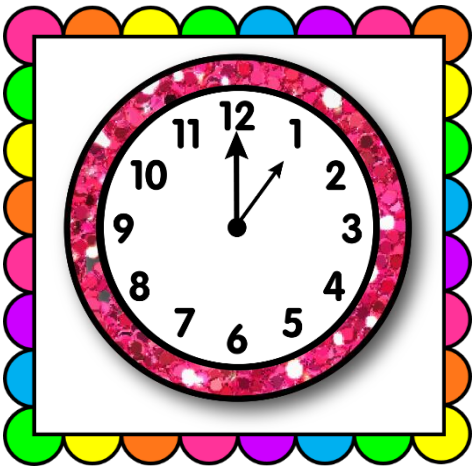

2:00

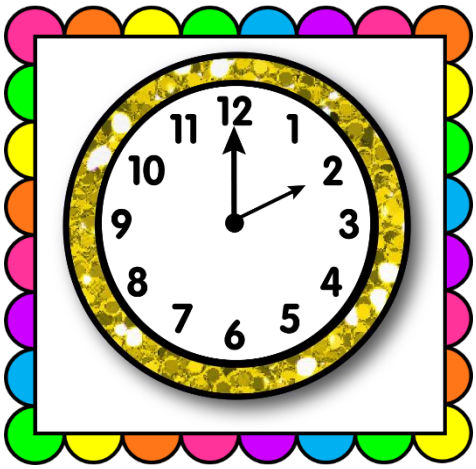

3:00

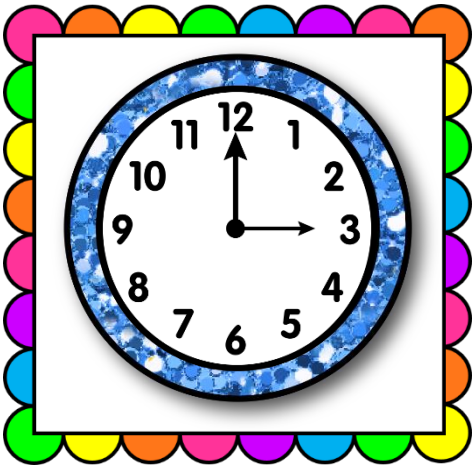

4:00

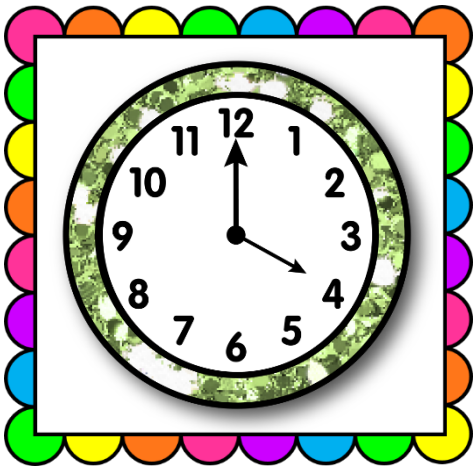

5:00

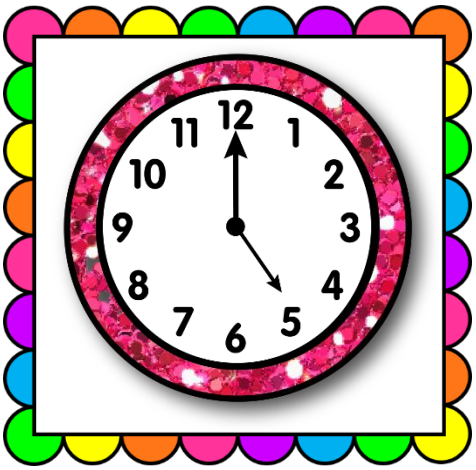

6:00

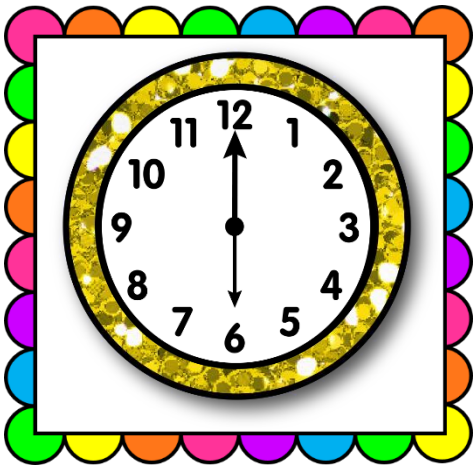

7:00

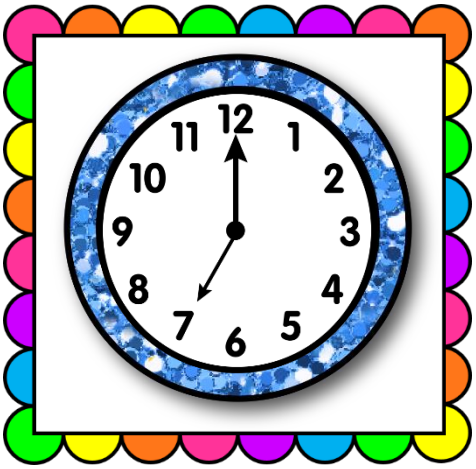

8:00

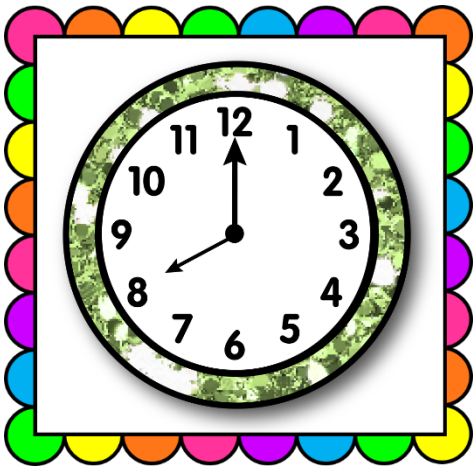

9:00

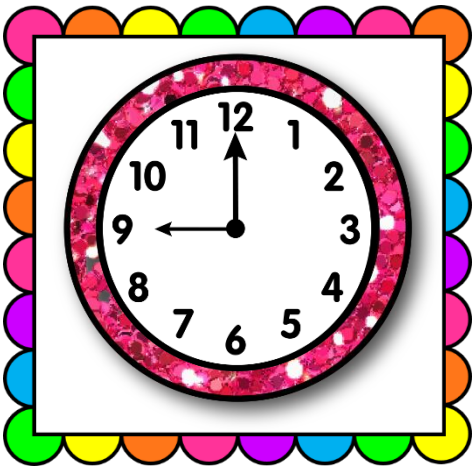

10:00

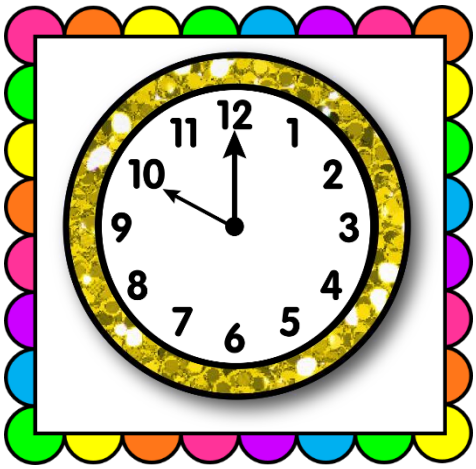

11:00

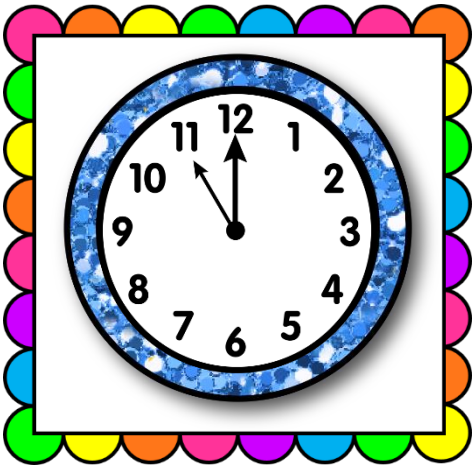

12:00

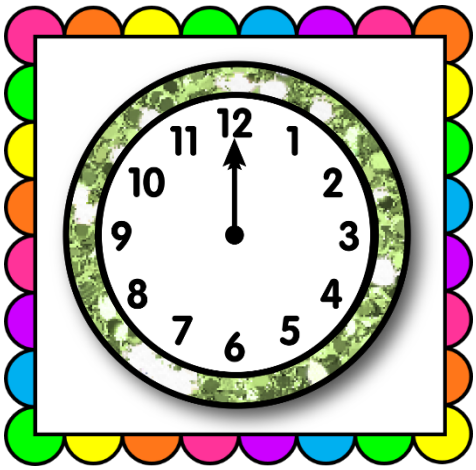

1:30

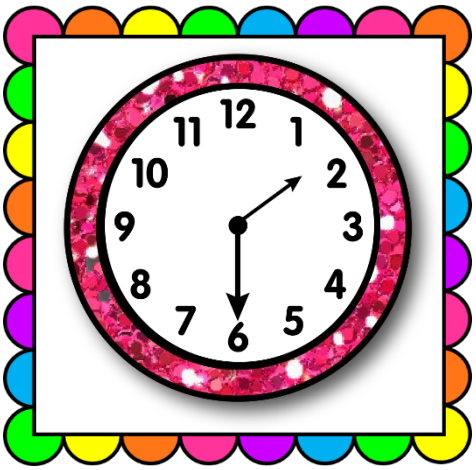

2:30

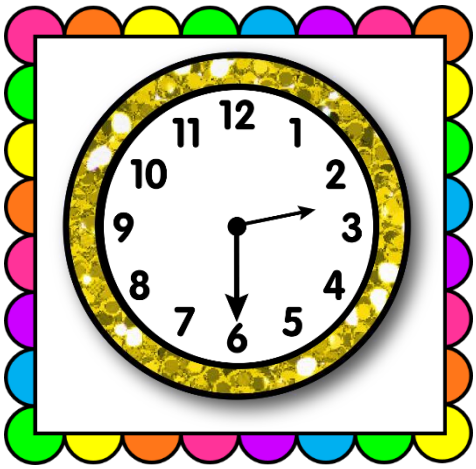

3:30

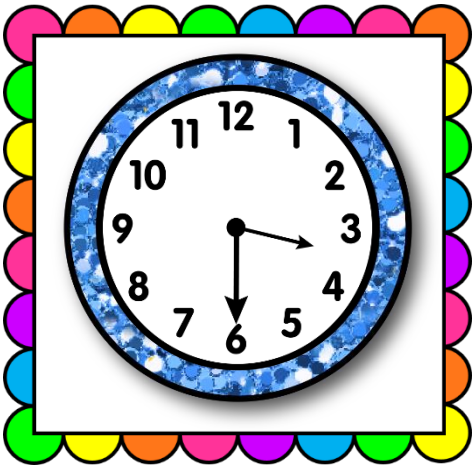

4:30

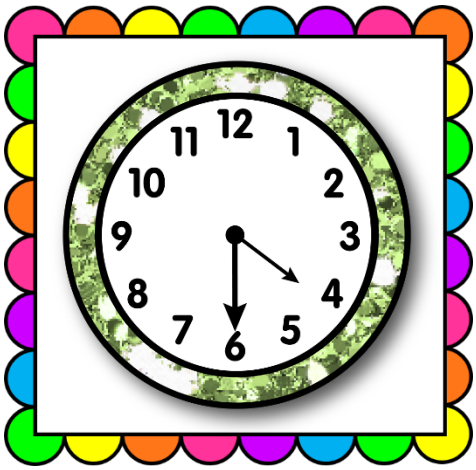

5:30

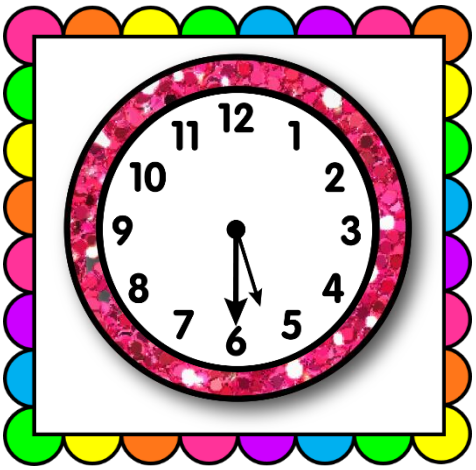

6:30

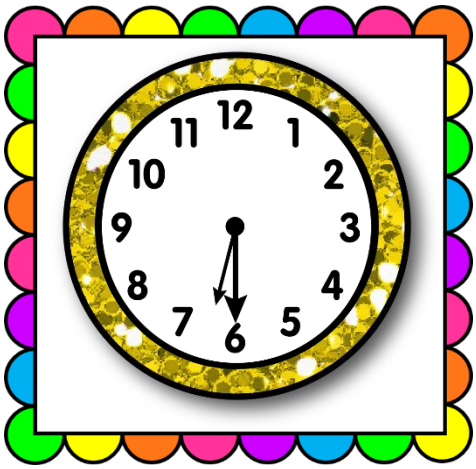

7:30

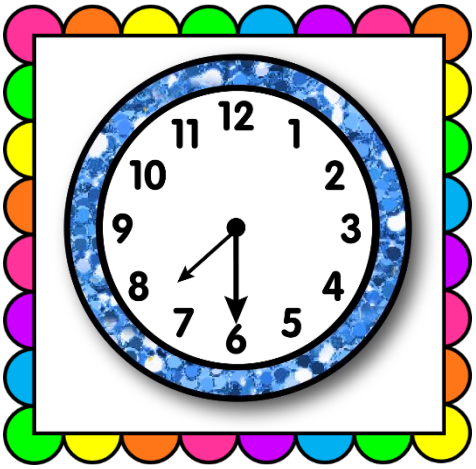

8:30

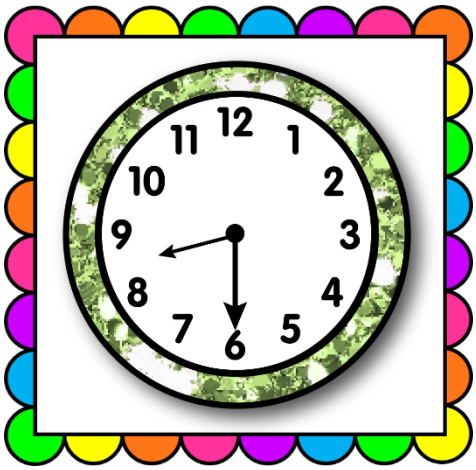

9:30

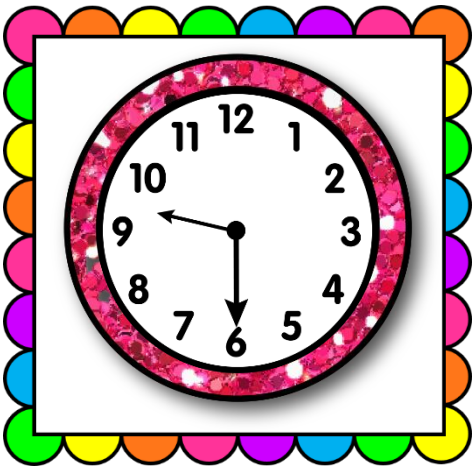

10:30

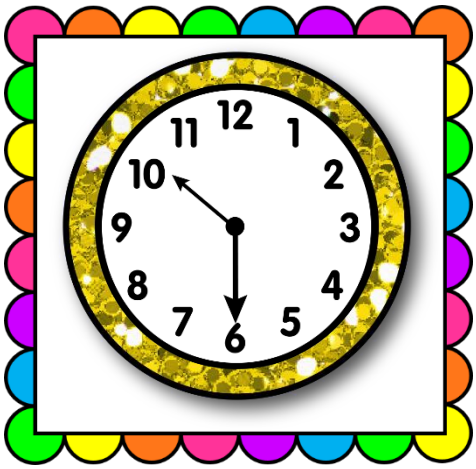

11:30

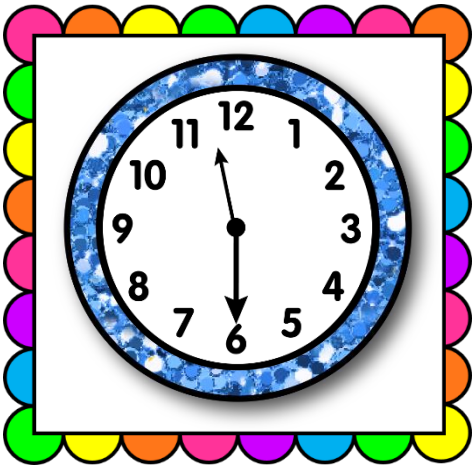

12:30

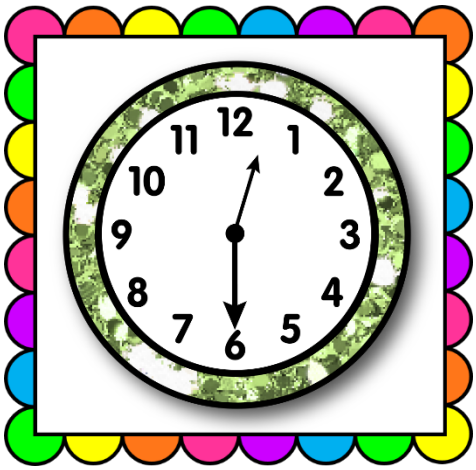

Name _____

© Miss Giraffe

Match the time

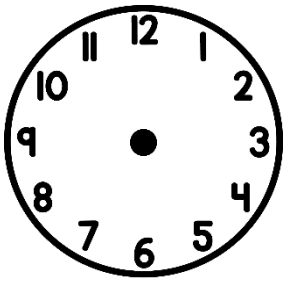

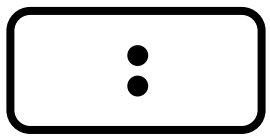

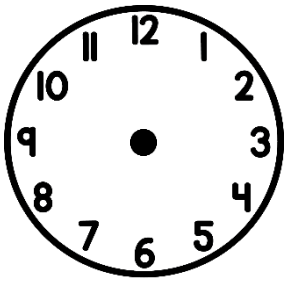

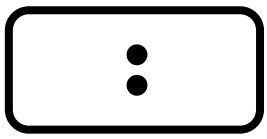

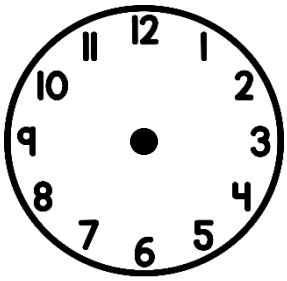

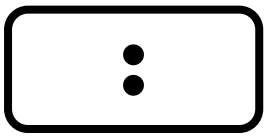

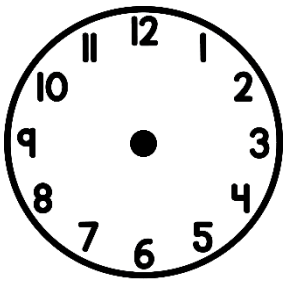

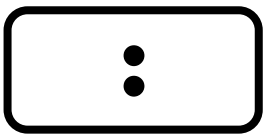

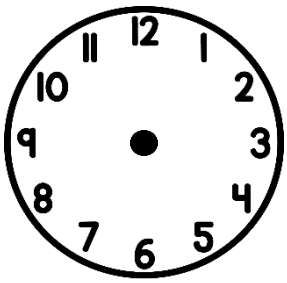

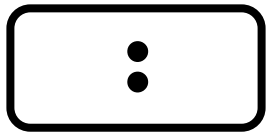

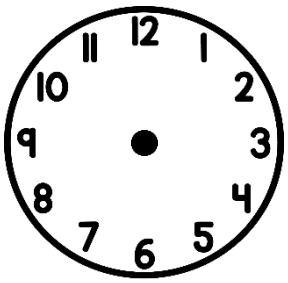

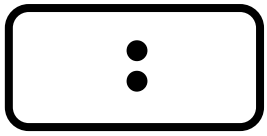

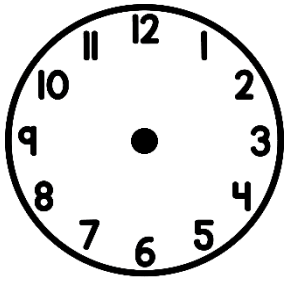

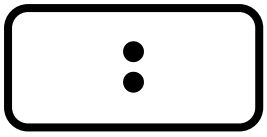

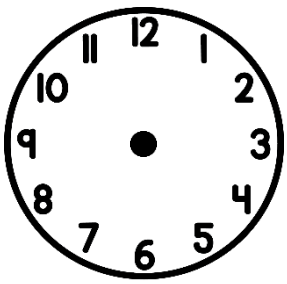

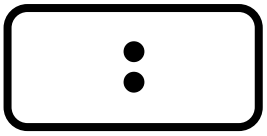

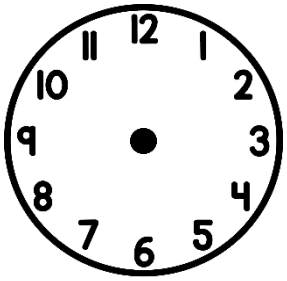

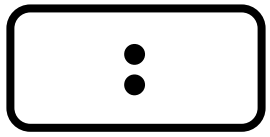

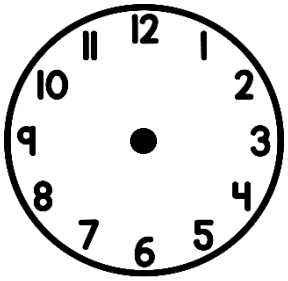

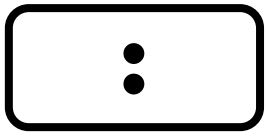

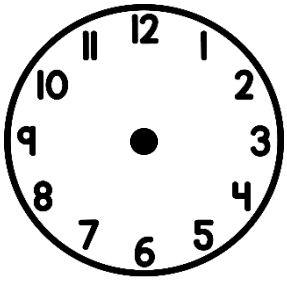

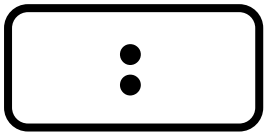

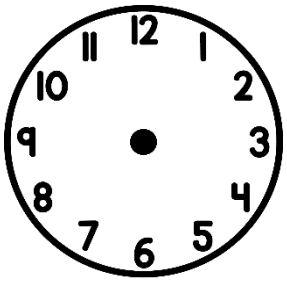

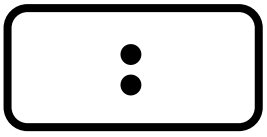

Draw your matches and write the time for each.

Name _____

© Miss Giraffe

Match the time

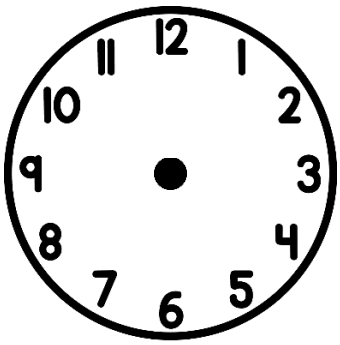

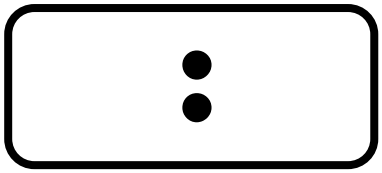

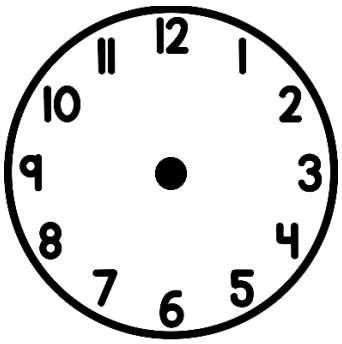

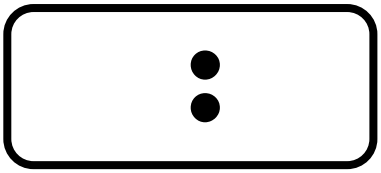

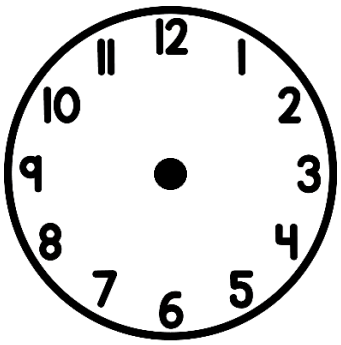

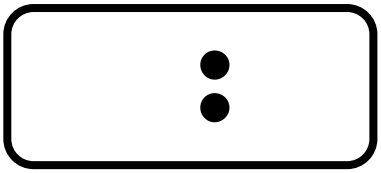

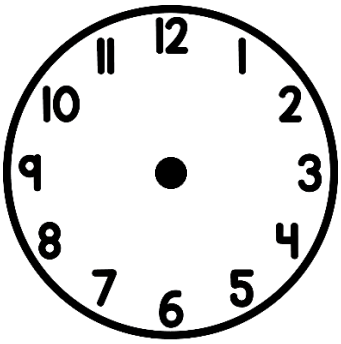

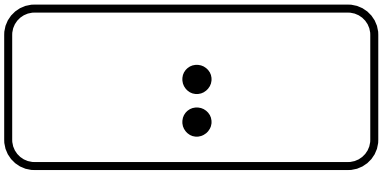

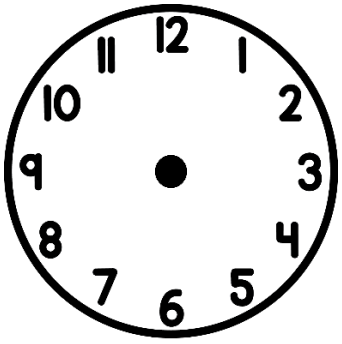

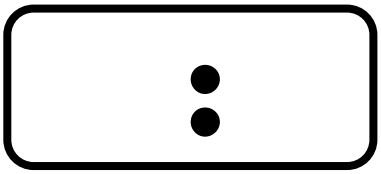

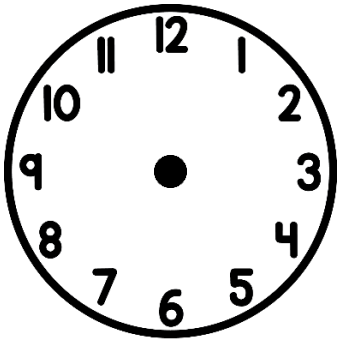

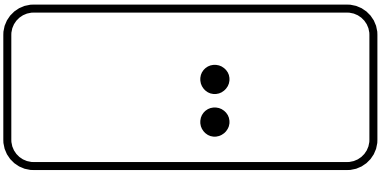

Draw your matches and write the time for each.

Name _____

© Miss Giraffe

Match the time

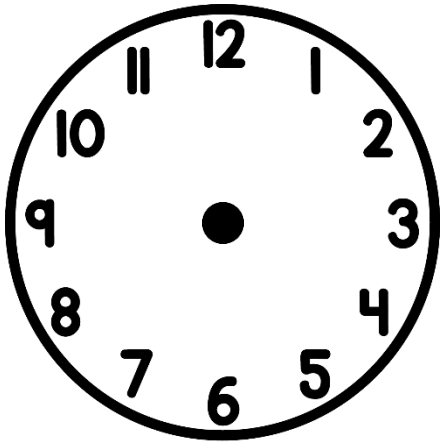

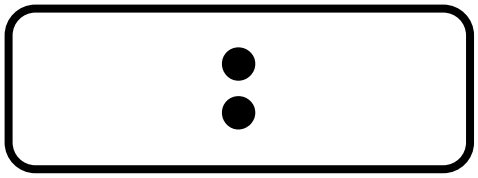

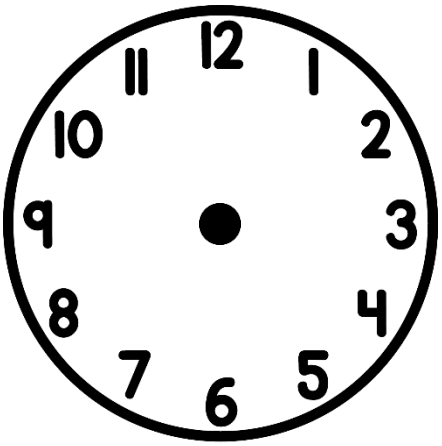

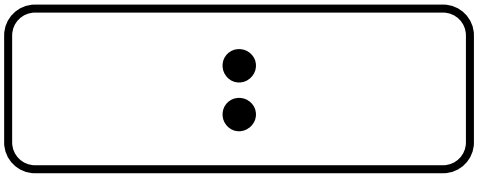

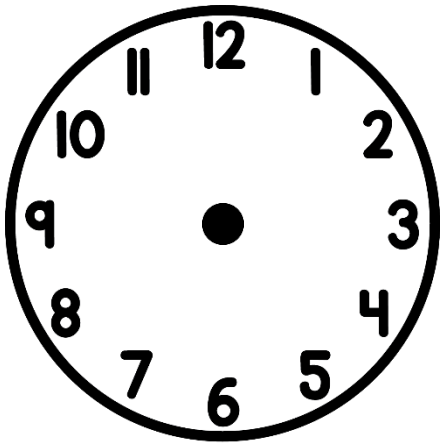

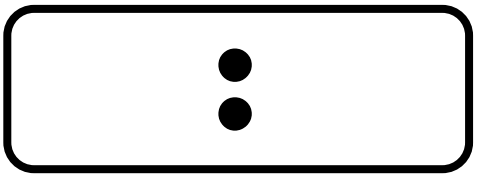

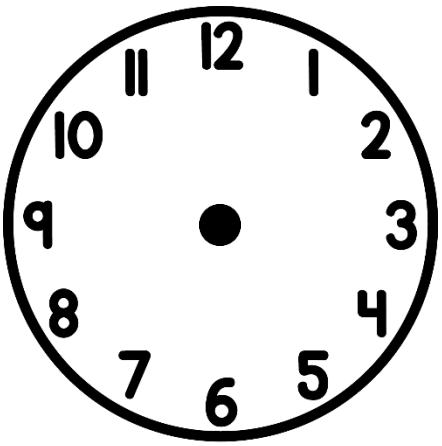

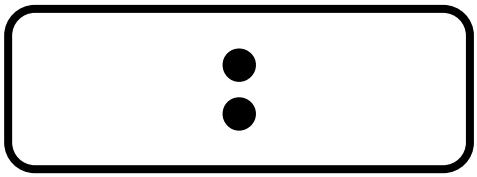

Draw your matches and write the time for each.

© Miss Giraffe

Name _____

I can Tell Time

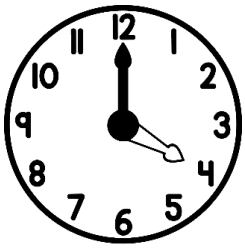

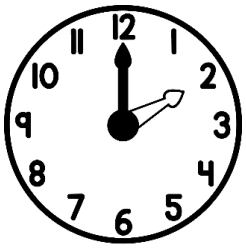

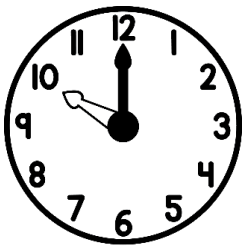

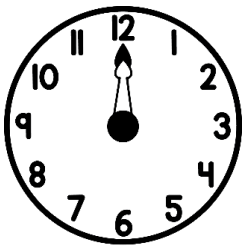

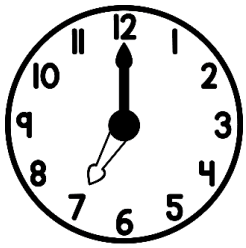

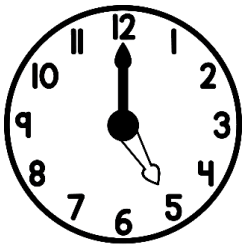

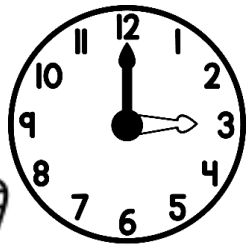

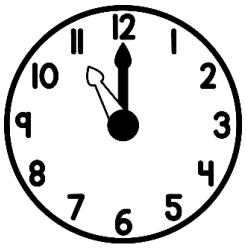

10:00	3:00	7:00	2:00
5:00	12:00	4:00	11:00

© Miss Giraffe

Name _____

I can Tell Time

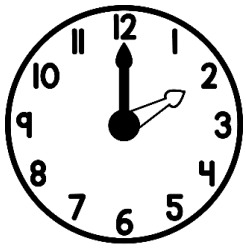

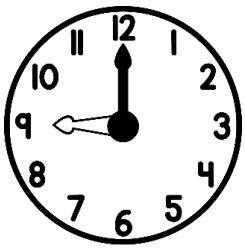

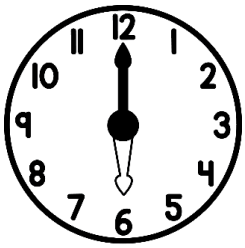

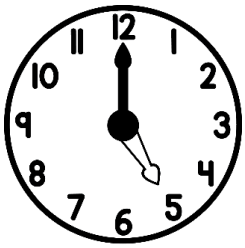

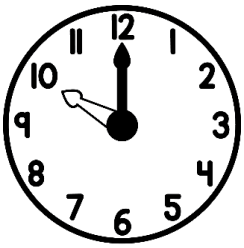

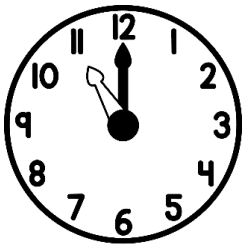

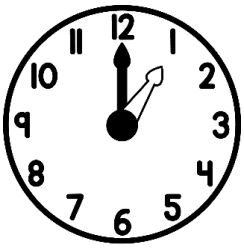

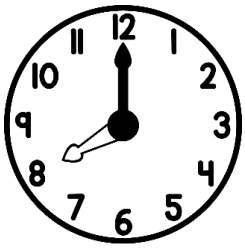

11:00	2:00	8:00	1:00
9:00	10:00	6:00	5:00

Name _____

Telling Time

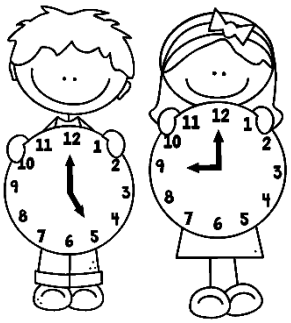

3:00	8:00	4:00	10:00

6:00	11:00	2:00	7:00

© Miss Giraffe

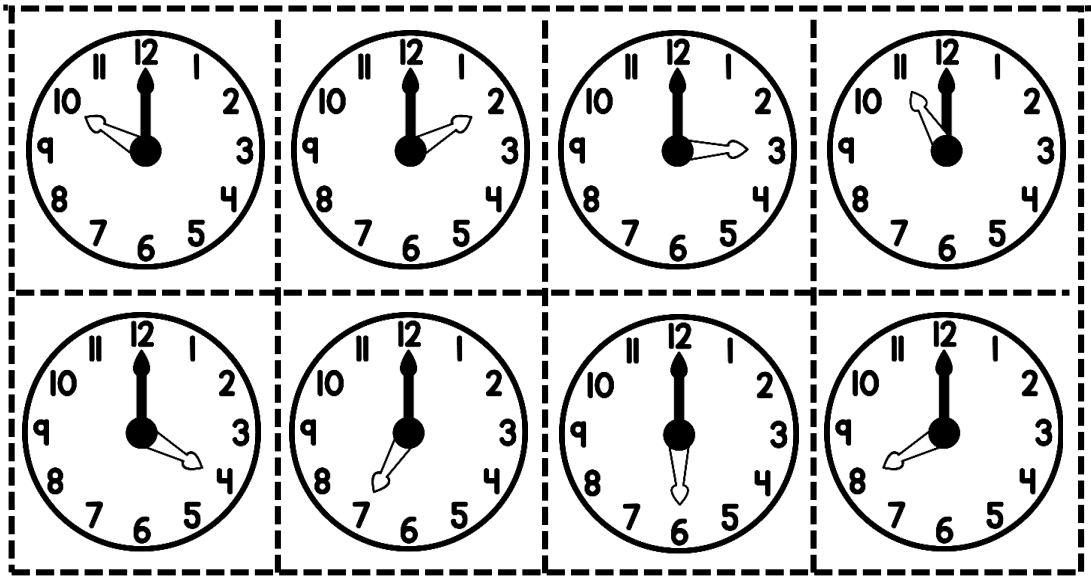

Match the clock to the correct time.

Name _____

Telling Time

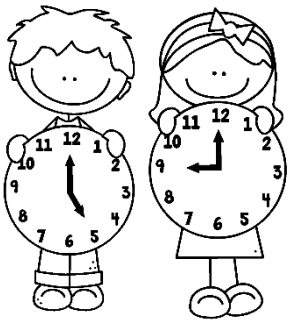

1:00	8:00	6:00	10:00

5:00	3:00	12:00	11:00

© Miss Giraffe

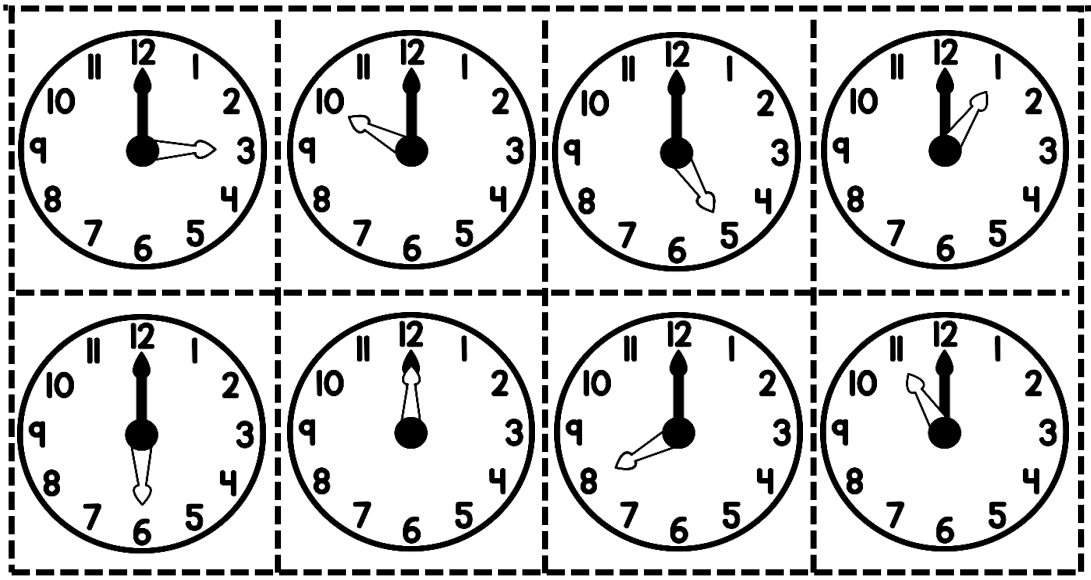

Match the clock to the correct time.

15.2

Time to the Half-Hour

I can

tell and write the time in half-hours

Students will be able to

tell and write the time in half-hours

Name _____

A

telling time

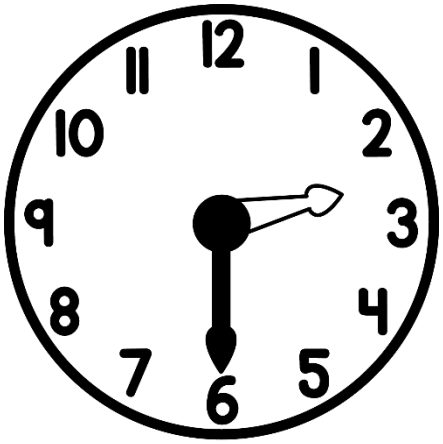

Write the time.

:

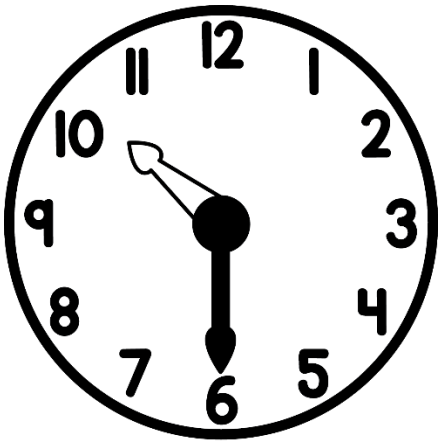

:

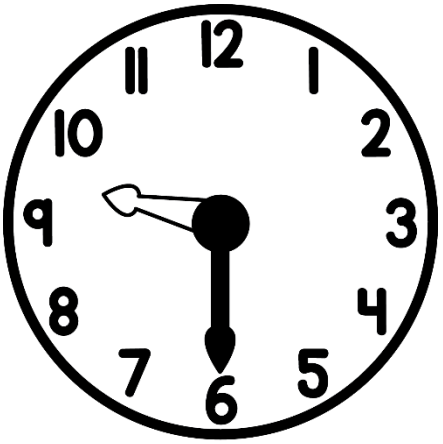

:

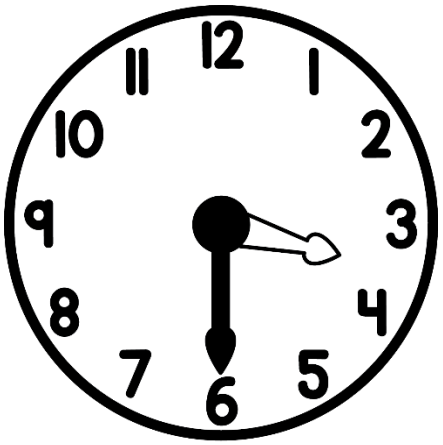

:

This was: Easy Just Right Hard
(Circle one)

© Miss Giraffe

Name _____

A

telling time

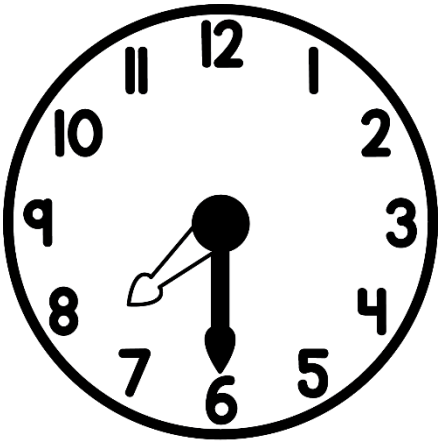

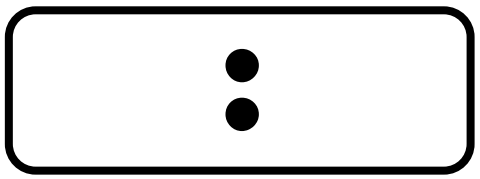

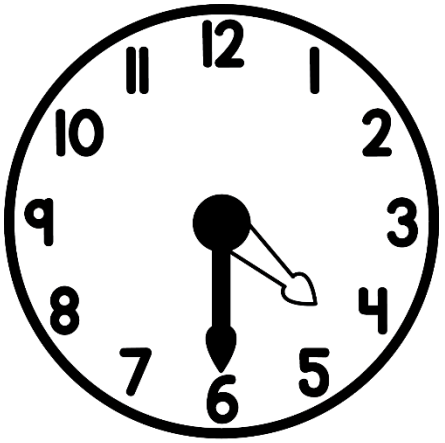

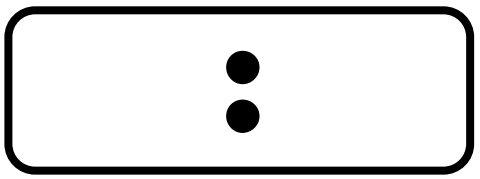

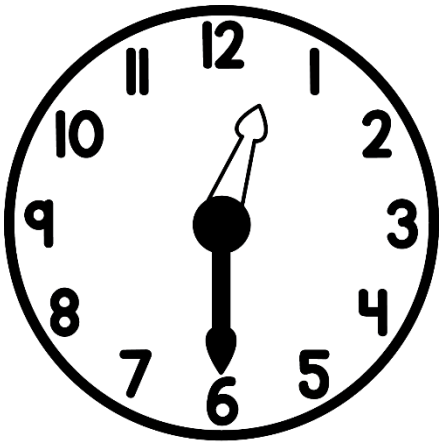

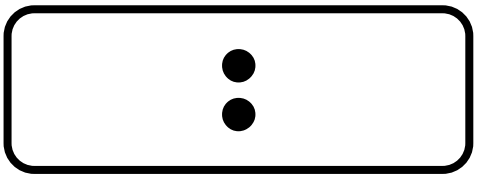

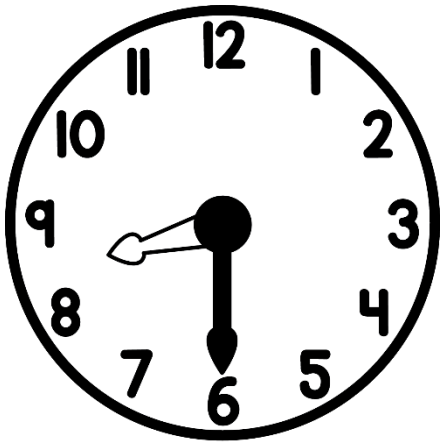

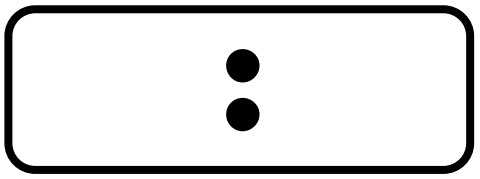

Write the time.

This was: Easy Just Right Hard
(Circle one)

© Miss Giraffe

Name _____

A

telling time

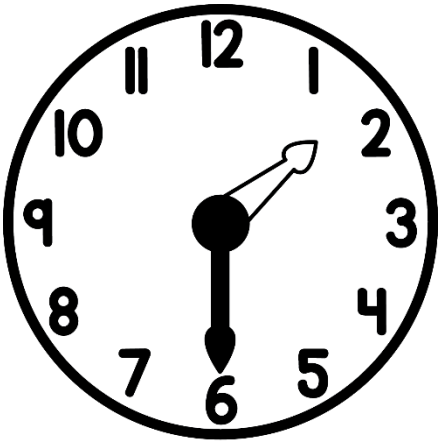

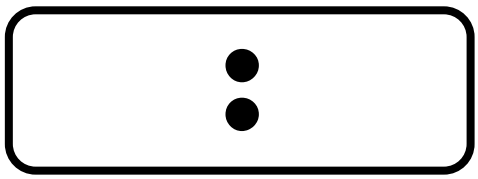

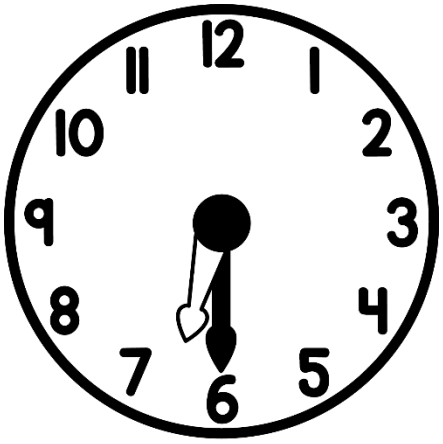

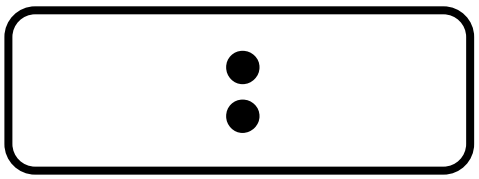

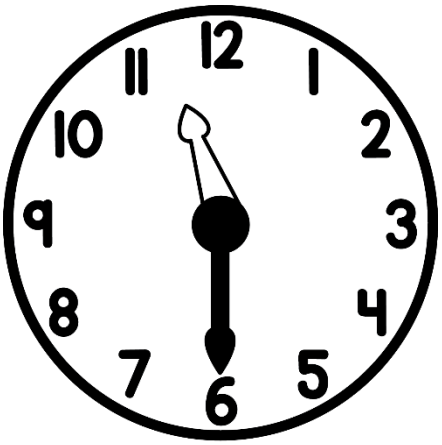

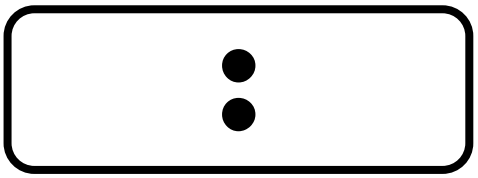

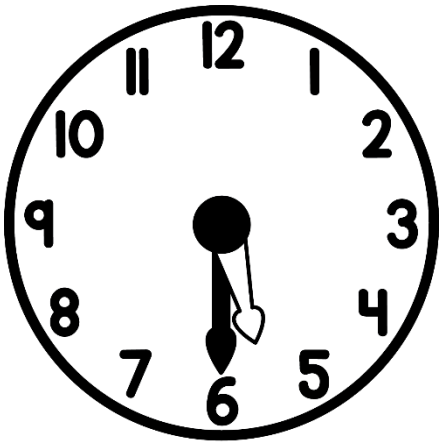

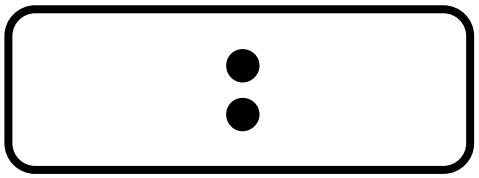

Write the time.

This was: Easy Just Right Hard
(Circle one)

© Miss Giraffe

Name _____

B

telling time

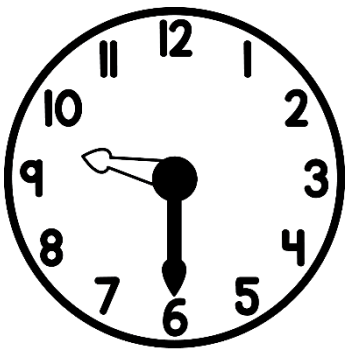

Write the time.

:

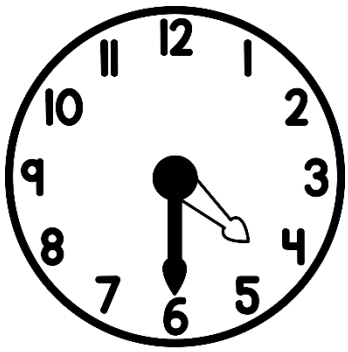

:

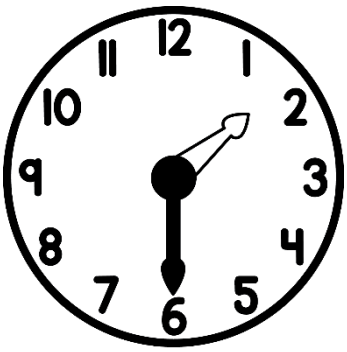

:

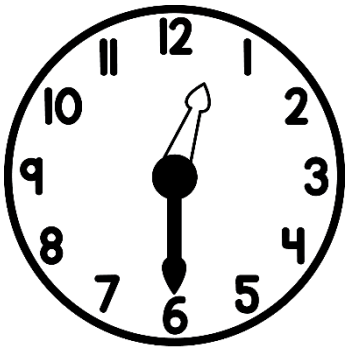

:

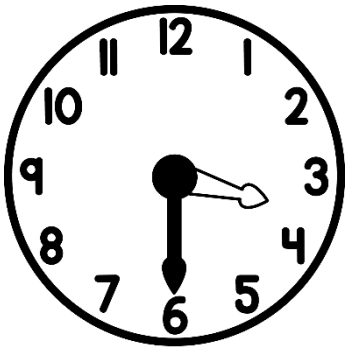

:

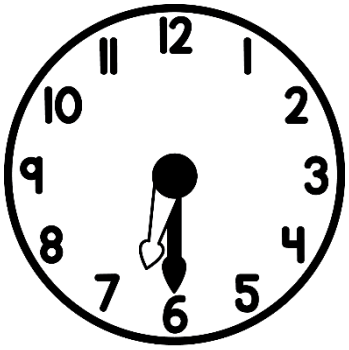

:

This was: Easy Just Right Hard
(Circle one)

© Miss Giraffe

Name _____

B

telling time

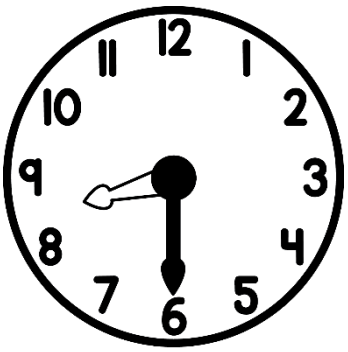

Write the time.

:

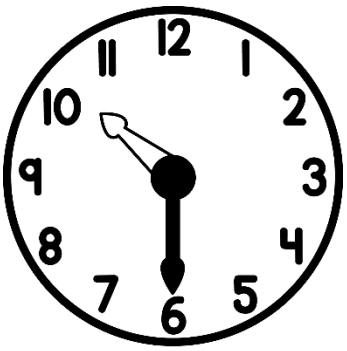

:

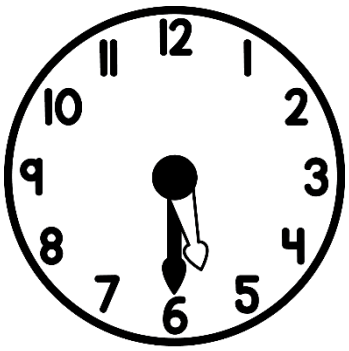

:

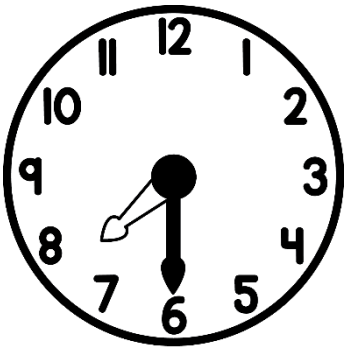

:

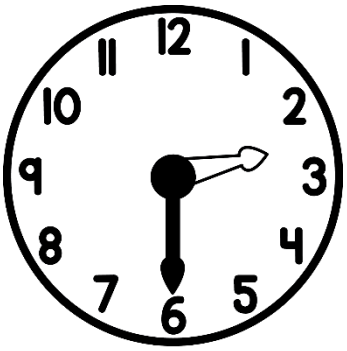

:

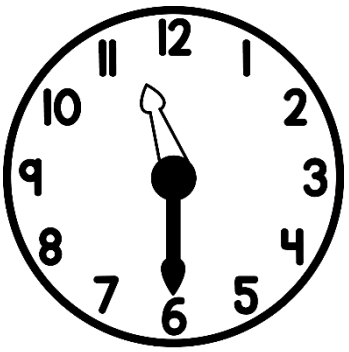

:

This was: Easy Just Right Hard
(Circle one)

© Miss Giraffe

Name _____

B

telling time

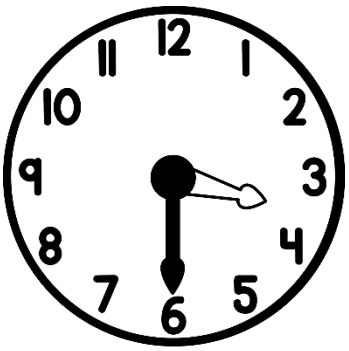

Write the time.

:

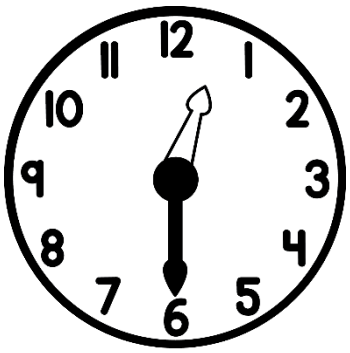

:

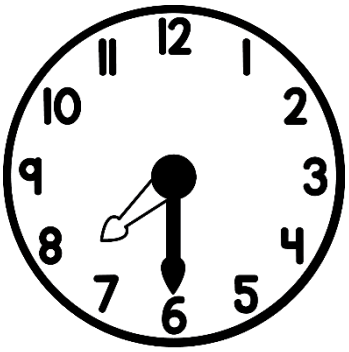

:

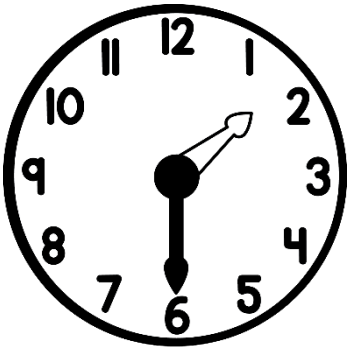

:

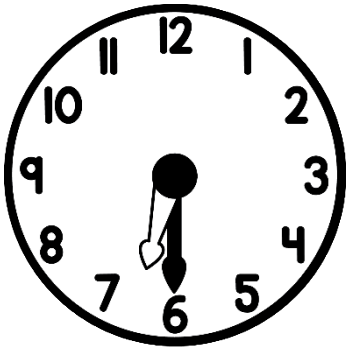

:

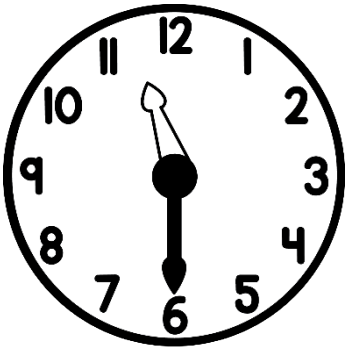

:

This was: Easy Just Right Hard
(Circle one)

© Miss Giraffe

Name _____

B

telling time

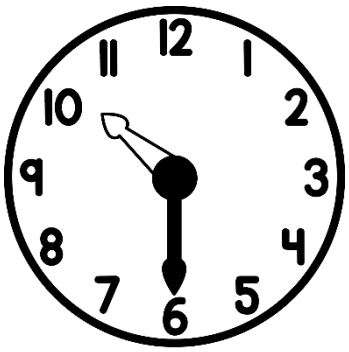

Write the time.

:

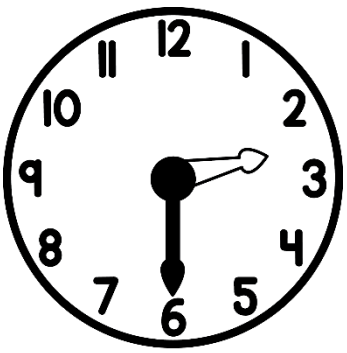

:

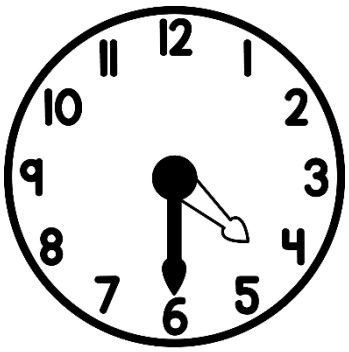

:

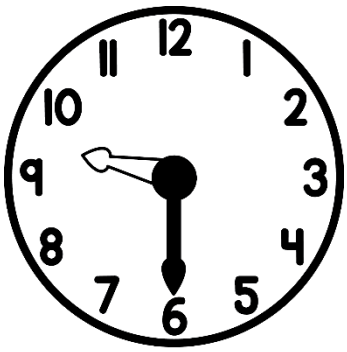

:

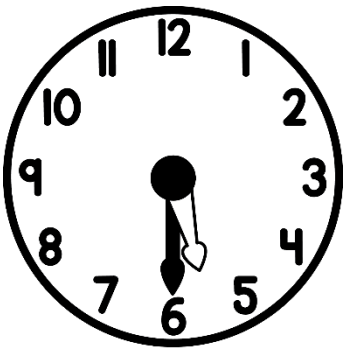

:

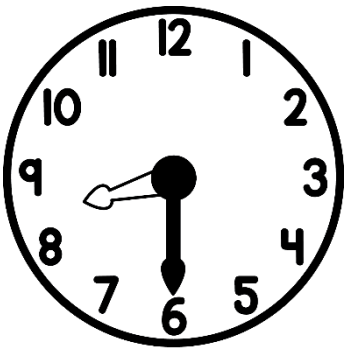

:

This was: Easy Just Right Hard
(Circle one)

© Miss Giraffe

Name _____

C

telling time

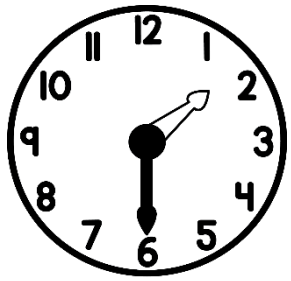

Write the time.

:

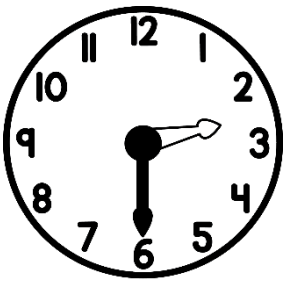

:

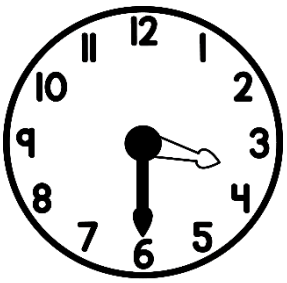

:

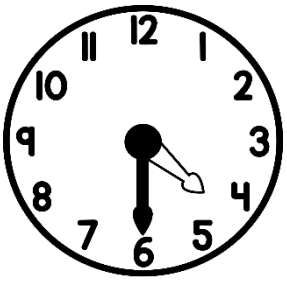

:

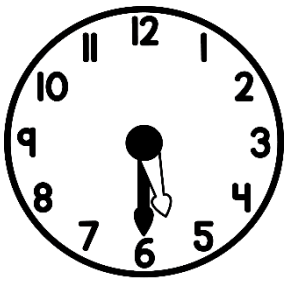

:

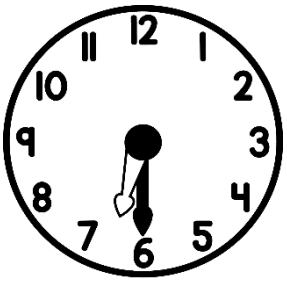

:

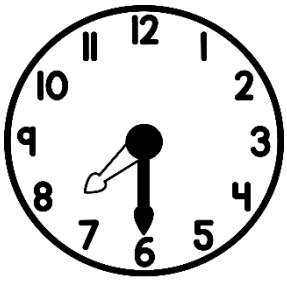

:

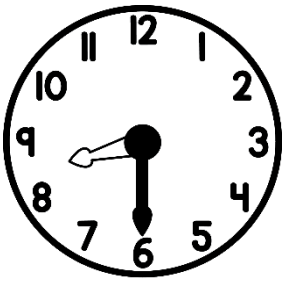

:

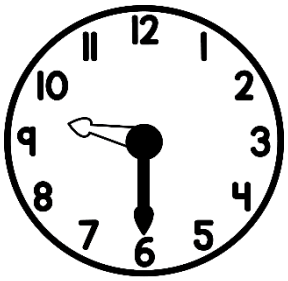

:

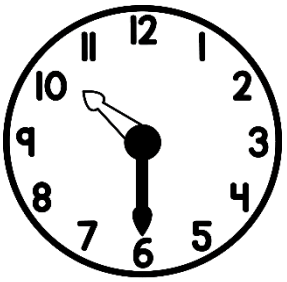

:

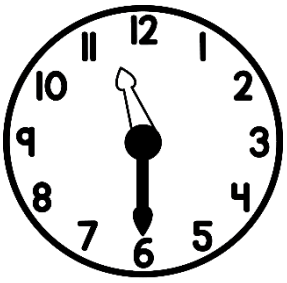

:

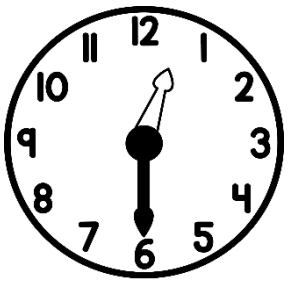

:

This was: Easy Just Right Hard
(Circle one)

© Miss Giraffe

Name _____

C

telling time

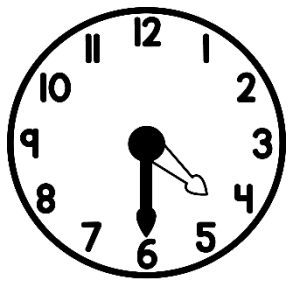

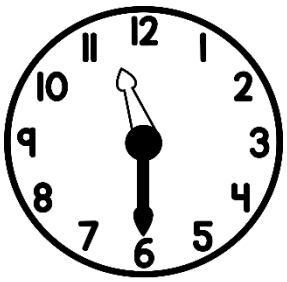

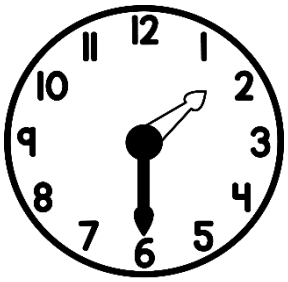

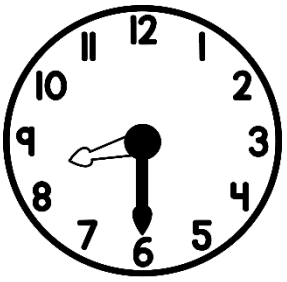

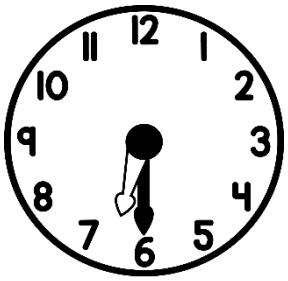

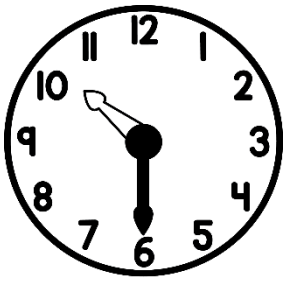

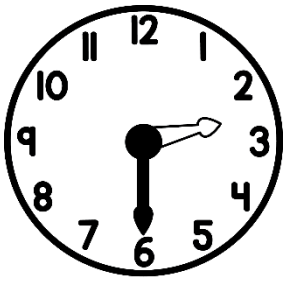

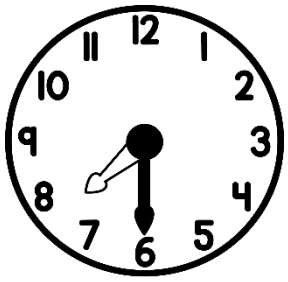

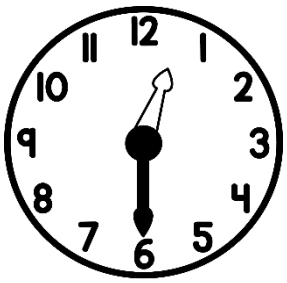

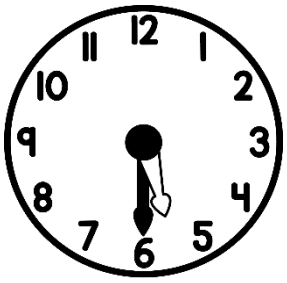

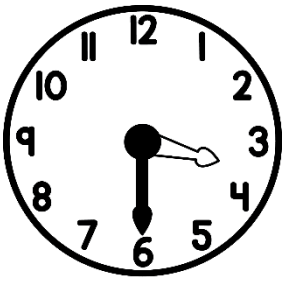

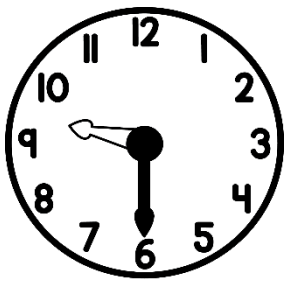

Write the time.

:

:

:

:

:

:

:

:

:

:

:

:

This was: Easy Just Right Hard
(Circle one)

© Miss Giraffe

Name _____

C

telling time

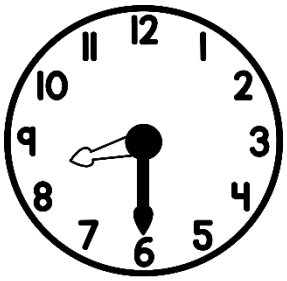

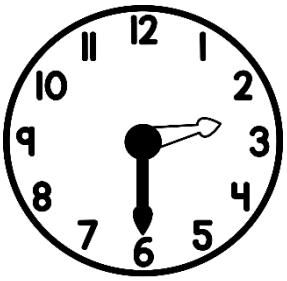

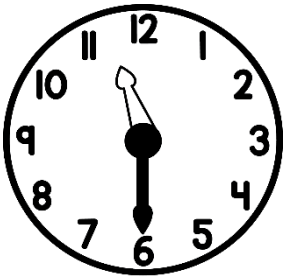

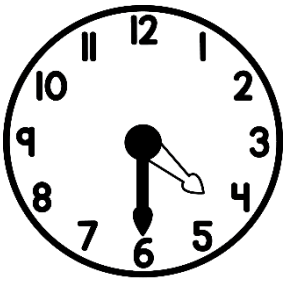

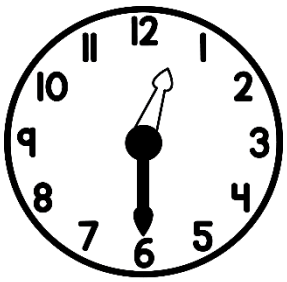

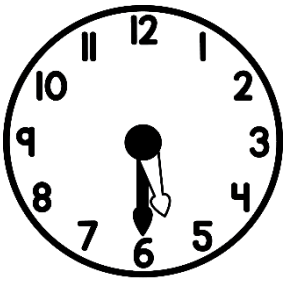

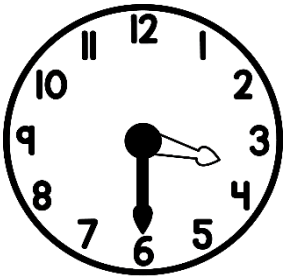

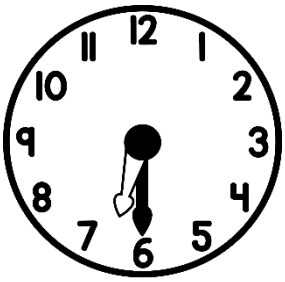

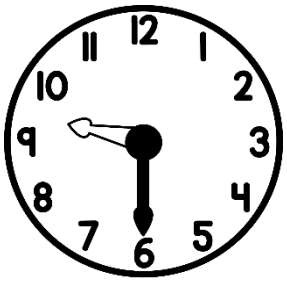

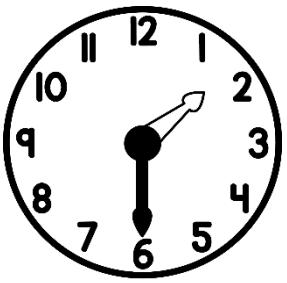

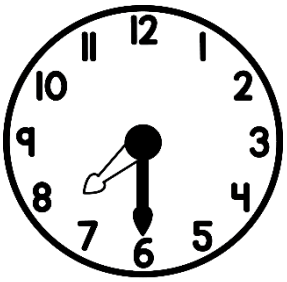

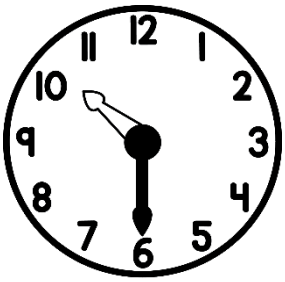

Write the time.

:

:

:

:

:

:

:

:

:

:

:

:

This was: Easy Just Right Hard
(Circle one)

© Miss Giraffe

Name _____

A

telling time

Draw hands on each clock to show the time.

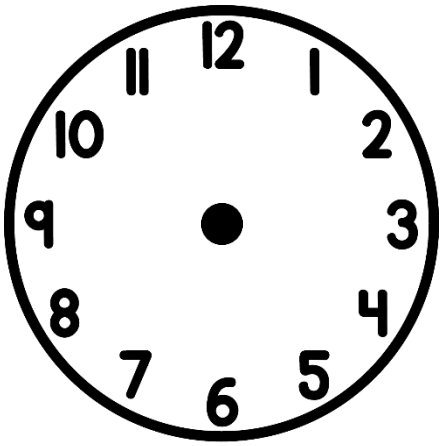

3:30

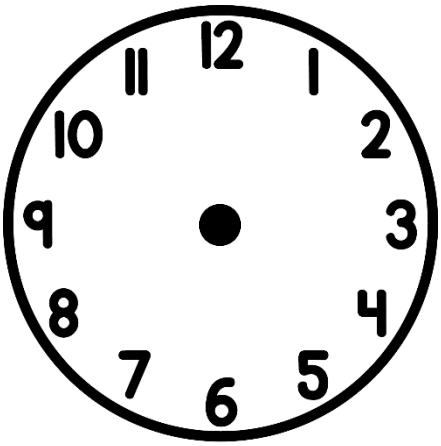

8:30

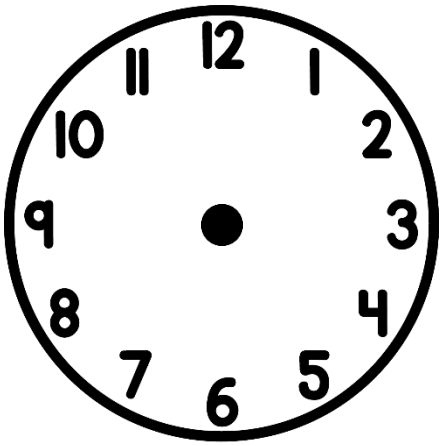

2:30

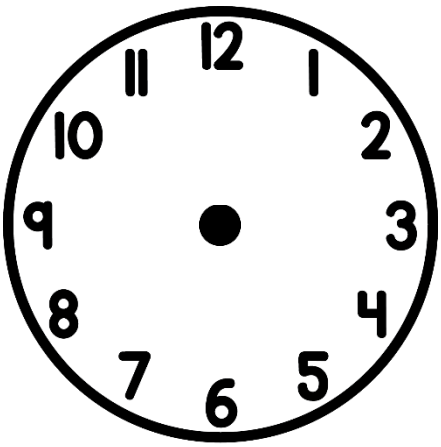

11:30

This was: Easy Just Right Hard
(Circle one)

© Miss Giraffe

Name _____

A

telling time

Draw hands on each clock to show the time.

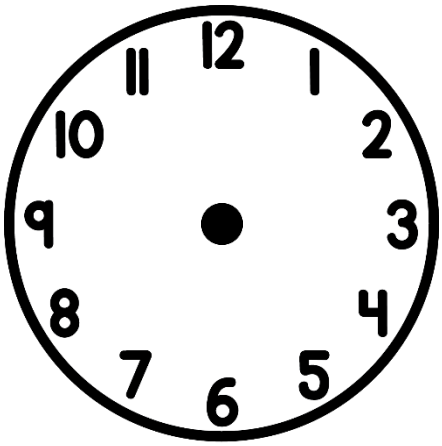

10:30

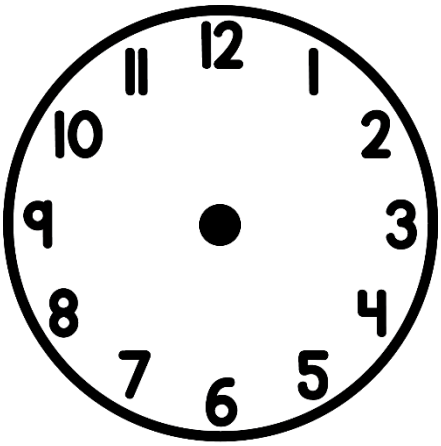

4:30

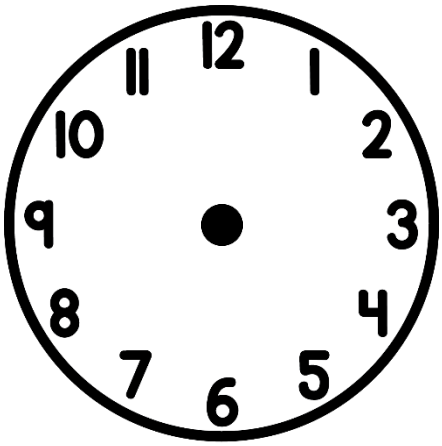

12:30

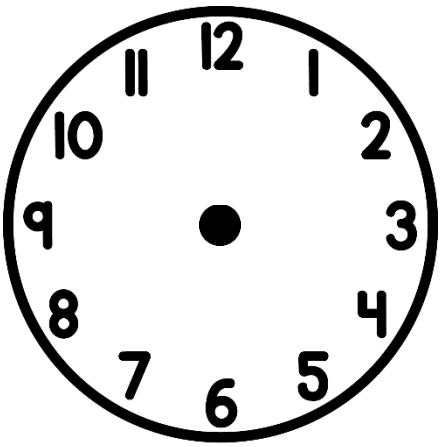

6:30

This was: Easy Just Right Hard
(Circle one)

© Miss Giraffe

Name _____

A

telling time

Draw hands on each clock to show the time.

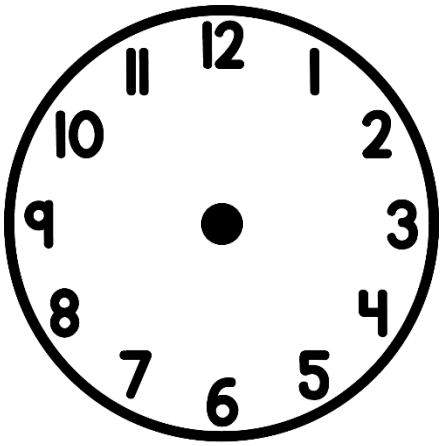

7:30

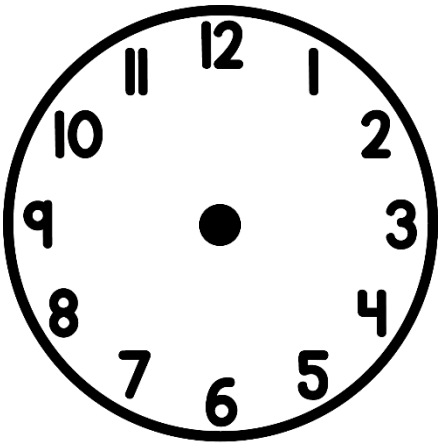

1:30

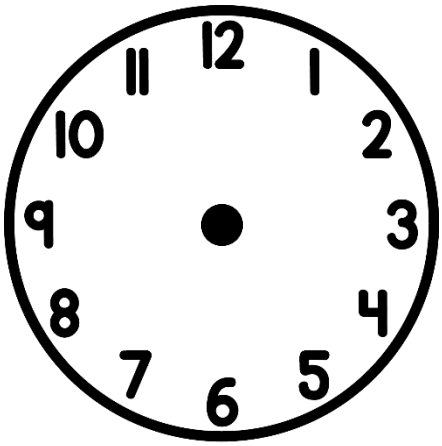

9:30

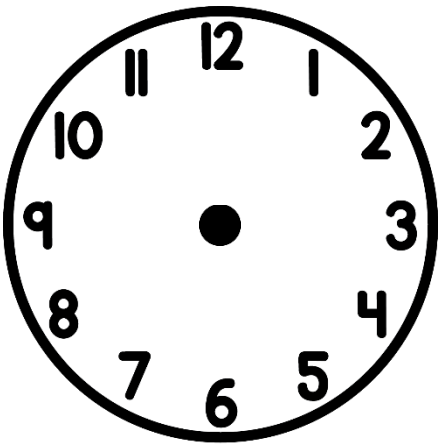

5:30

This was: Easy Just Right Hard
(Circle one)

© Miss Giraffe

Name _____

A

telling time

Draw hands on each clock to show the time.

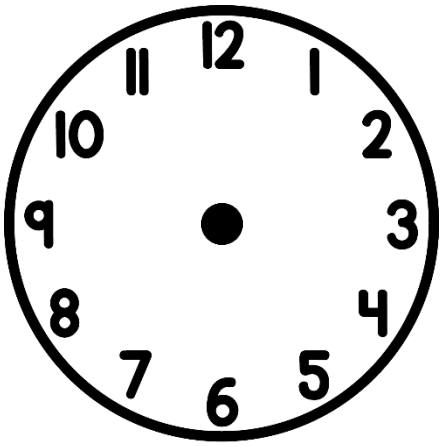

10:30

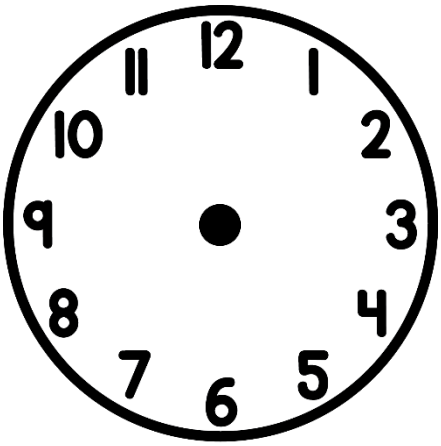

4:30

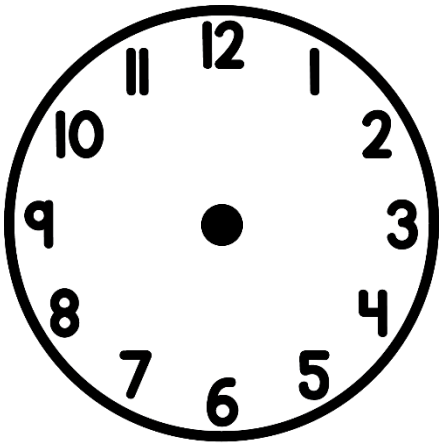

8:30

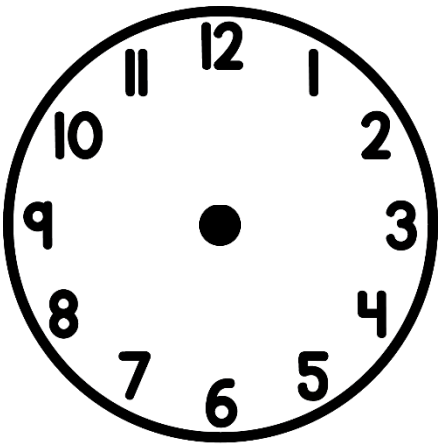

2:30

This was: Easy Just Right Hard
(Circle one)

© Miss Giraffe

Name _____

B

telling time

Draw hands on each clock to show the time.

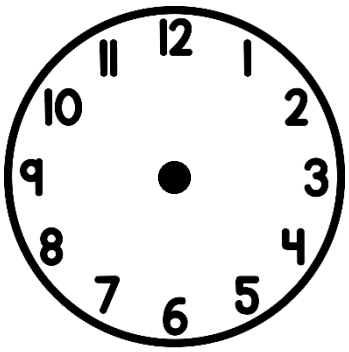

4:30

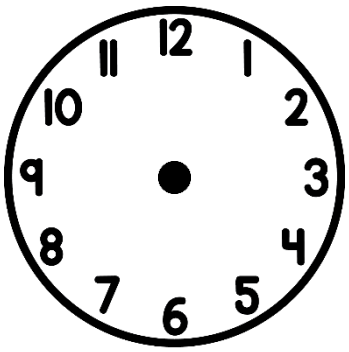

11:30

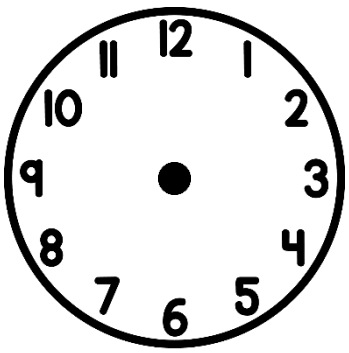

8:30

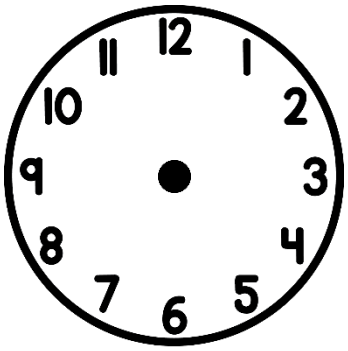

2:30

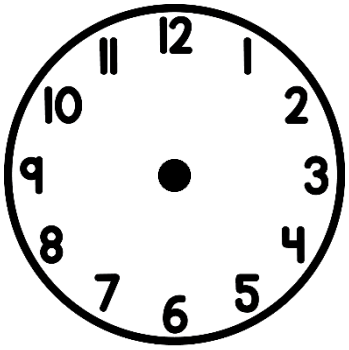

9:30

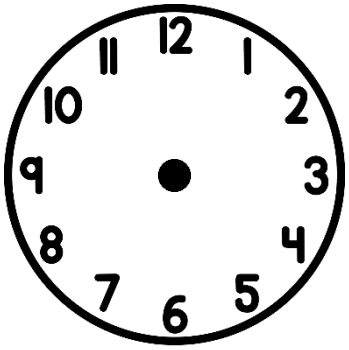

7:30

This was: Easy Just Right Hard
(Circle one)

© Miss Giraffe

Name _____

B

telling time

Draw hands on each clock to show the time.

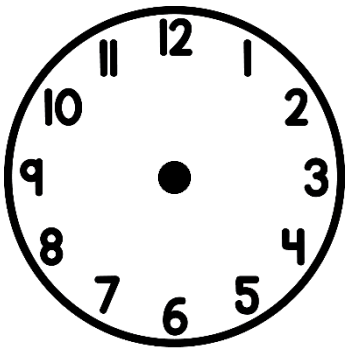

7:30

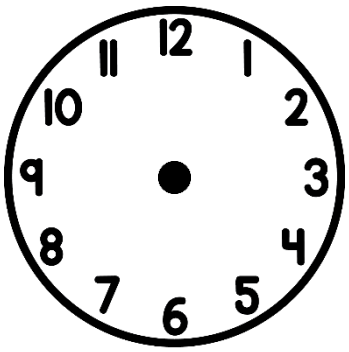

2:30

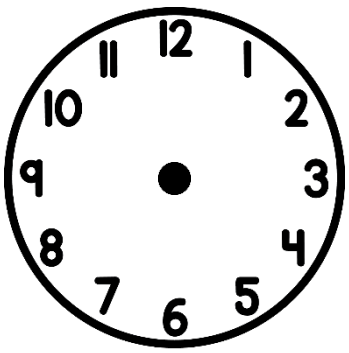

10:30

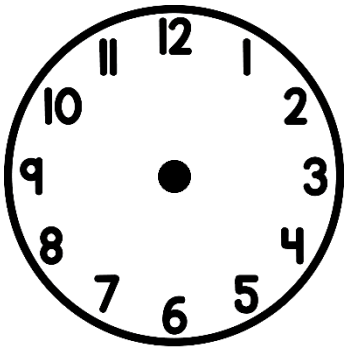

6:30

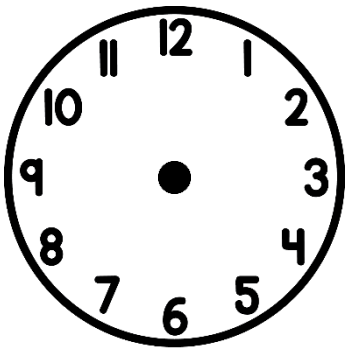

4:30

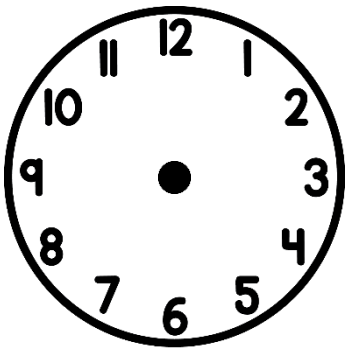

1:30

This was: Easy Just Right Hard
(Circle one)

© Miss Giraffe

Name _____

B

telling time

Draw hands on each clock to show the time.

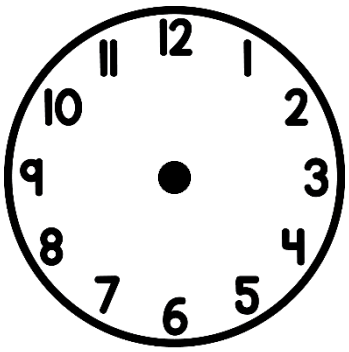

5:30

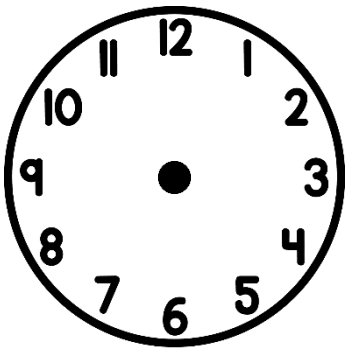

9:30

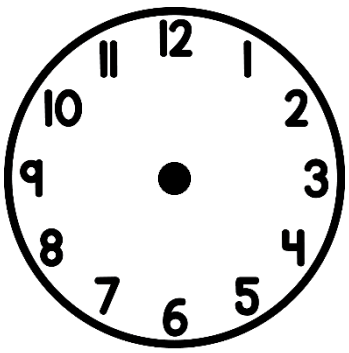

1:30

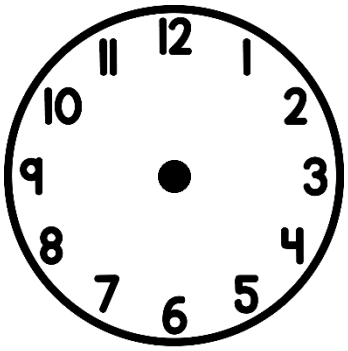

8:30

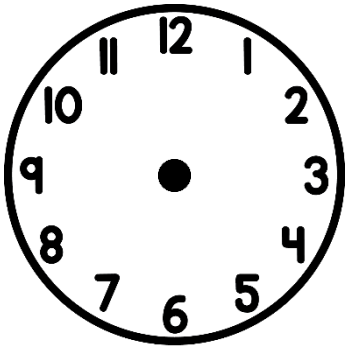

12:30

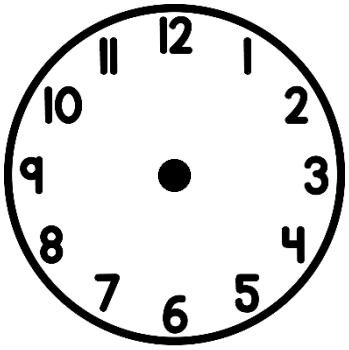

4:30

This was: Easy Just Right Hard
(Circle one)

© Miss Giraffe

Name _____

B

telling time

Draw hands on each clock to show the time.

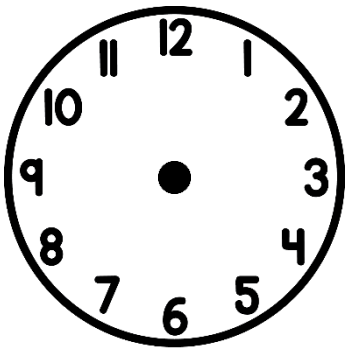

9:30

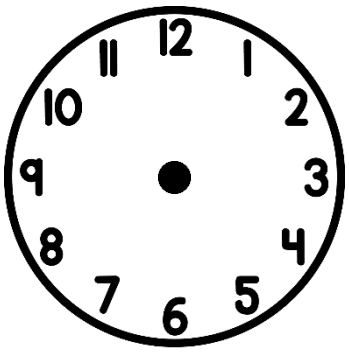

2:30

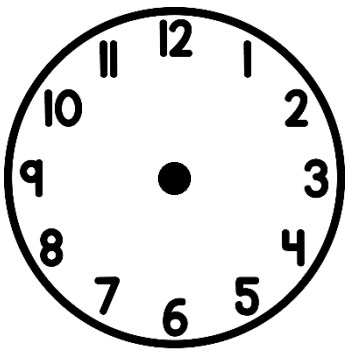

4:30

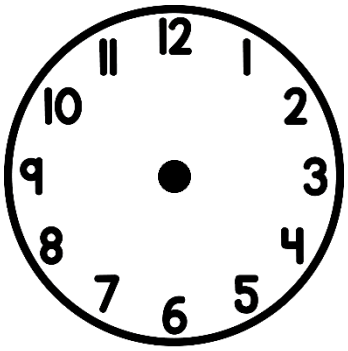

12:30

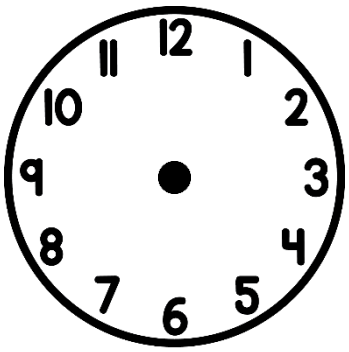

6:30

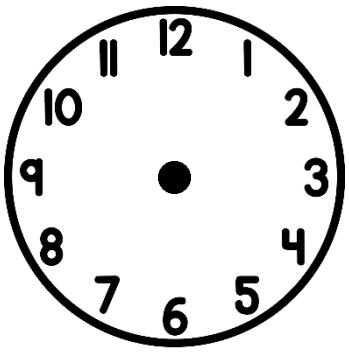

1:30

This was: Easy Just Right Hard
(Circle one)

© Miss Giraffe

Name _____

B

telling time

Draw hands on each clock to show the time.

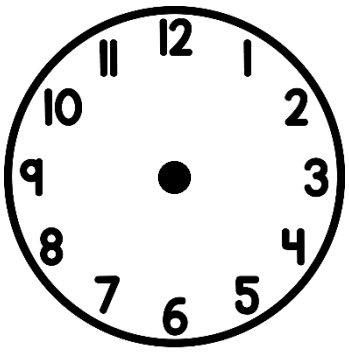

7:30

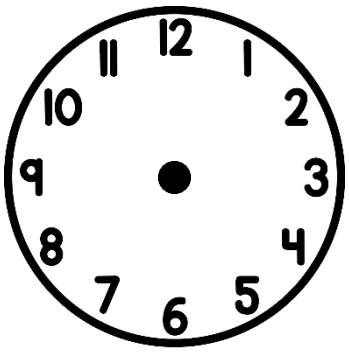

4:30

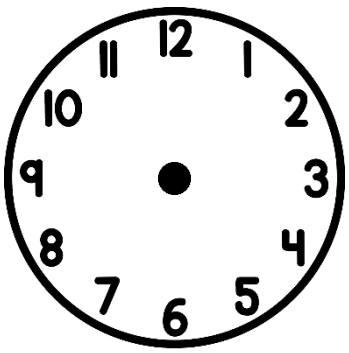

11:30

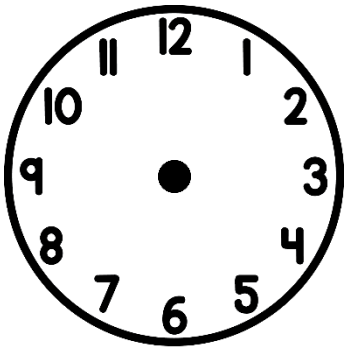

3:30

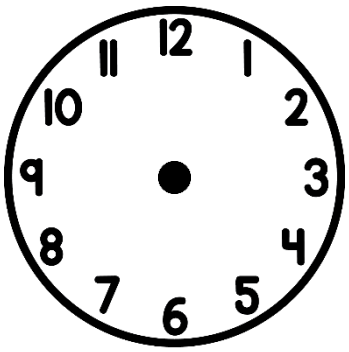

8:30

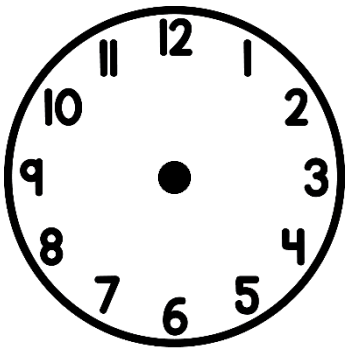

10:30

This was: Easy Just Right Hard
(Circle one)

© Miss Giraffe

Name _____

C

telling time

Draw hands on each clock to show the time.

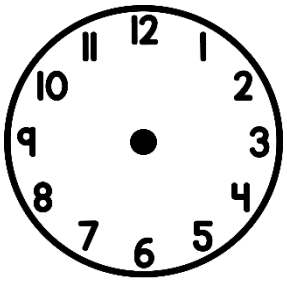

1:30

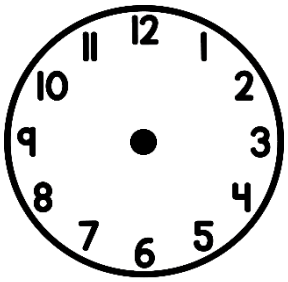

2:30

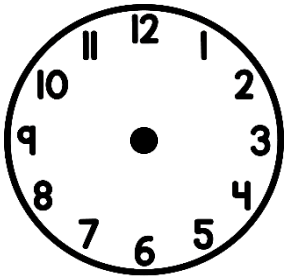

3:30

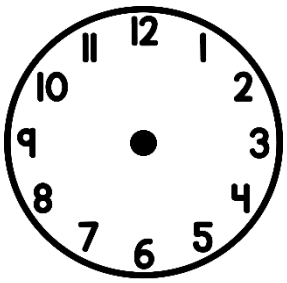

4:30

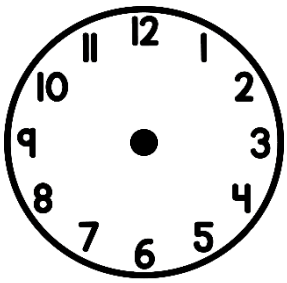

5:30

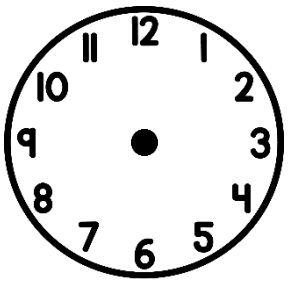

6:30

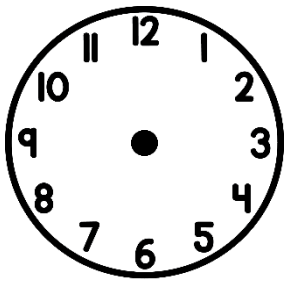

7:30

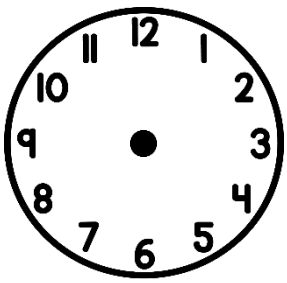

8:30

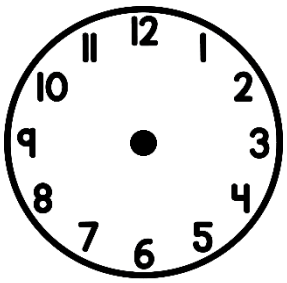

9:30

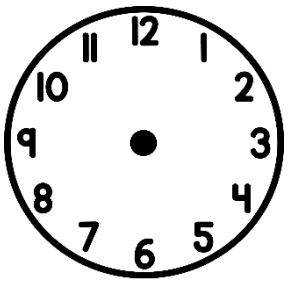

10:30

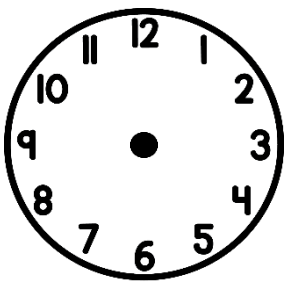

11:30

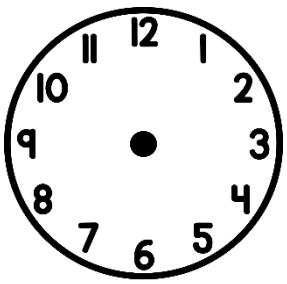

12:30

This was: Easy Just Right Hard
(Circle one)

© Miss Giraffe

Name _____

C

telling time

Draw hands on each clock to show the time.

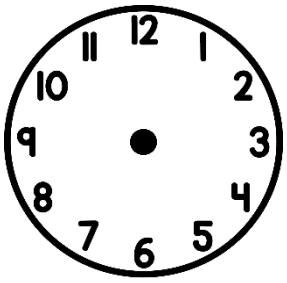

6:30

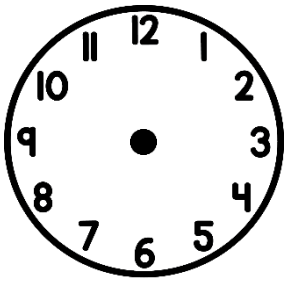

2:30

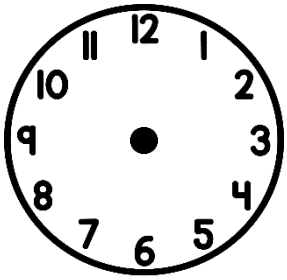

10:30

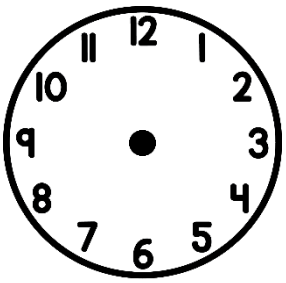

3:30

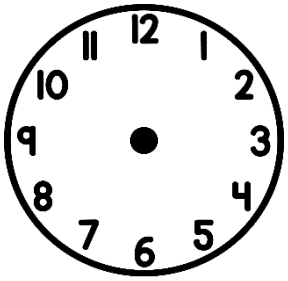

8:30

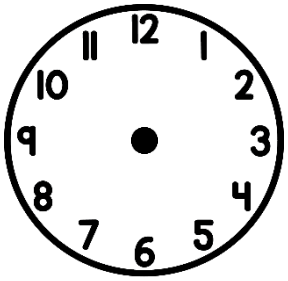

12:30

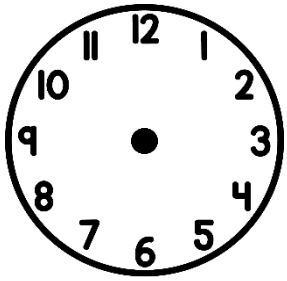

5:30

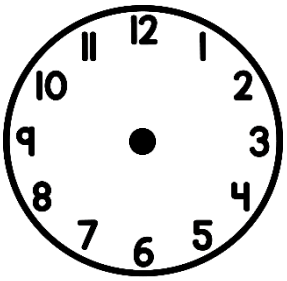

1:30

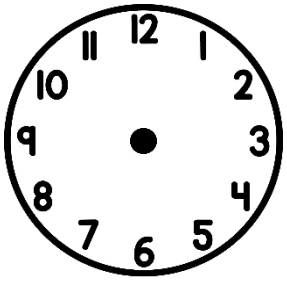

9:30

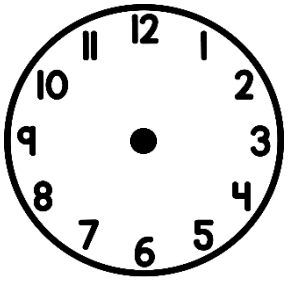

4:30

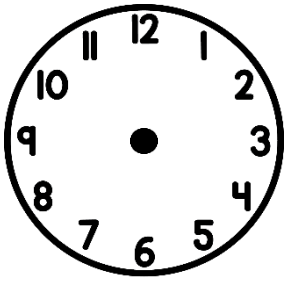

7:30

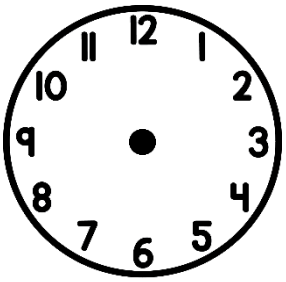

11:30

This was: Easy Just Right Hard
(Circle one)

© Miss Giraffe

Name _____

C

telling time

Draw hands on each clock to show the time.

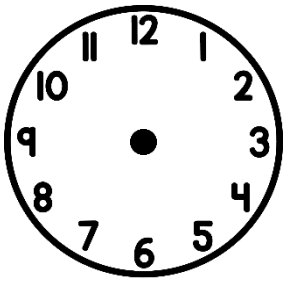

9:30

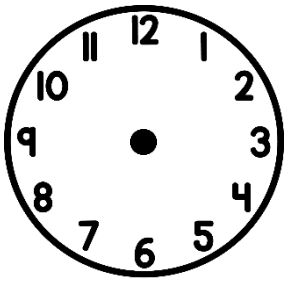

1:30

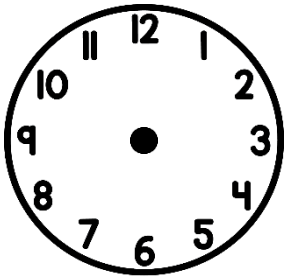

5:30

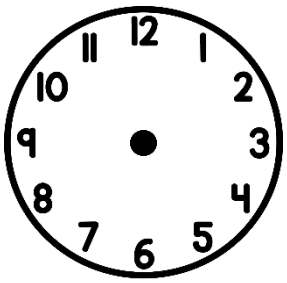

12:30

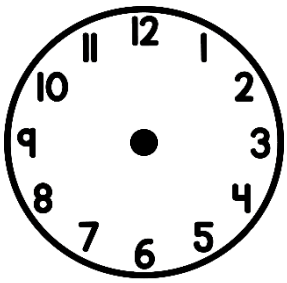

2:30

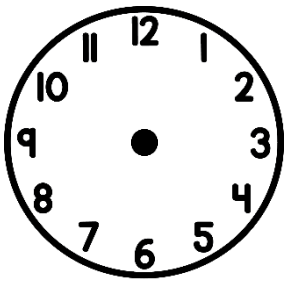

11:30

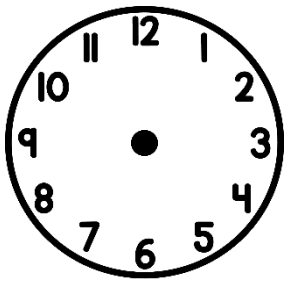

7:30

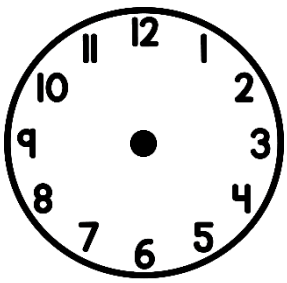

4:30

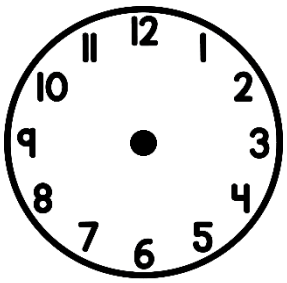

10:30

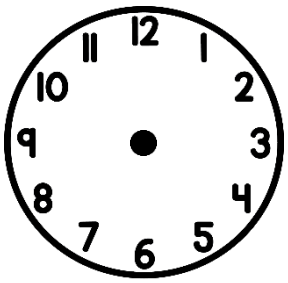

6:30

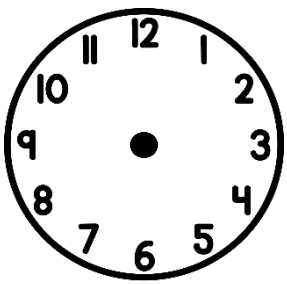

8:30

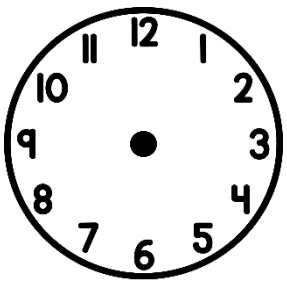

3:30

This was: Easy Just Right Hard
(Circle one)

© Miss Giraffe

Name _____

C

telling time

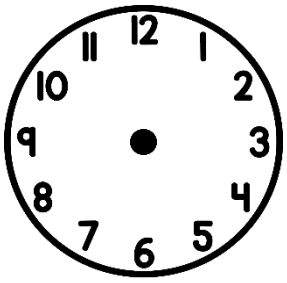

Draw hands on each clock to show the time.

4:30

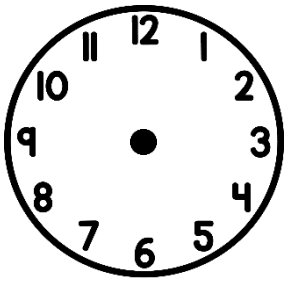

12:30

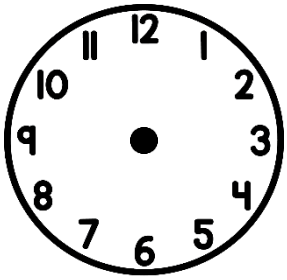

8:30

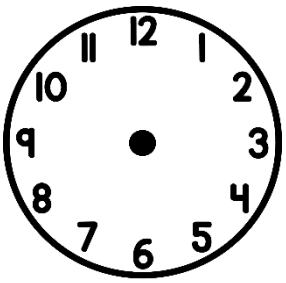

1:30

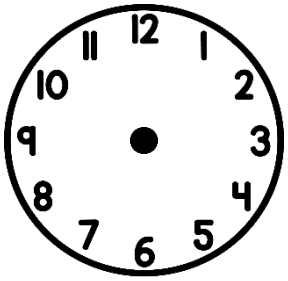

10:30

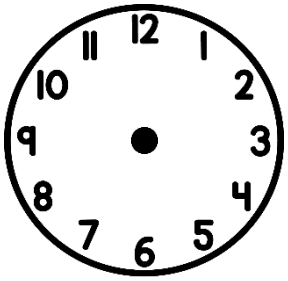

6:30

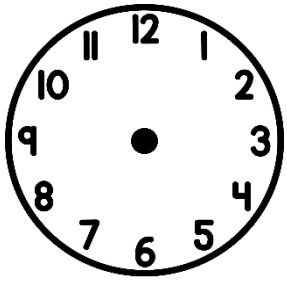

2:30

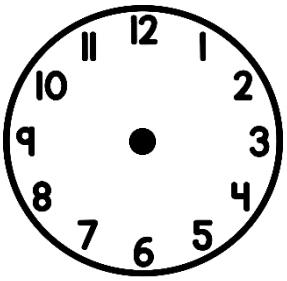

12:30

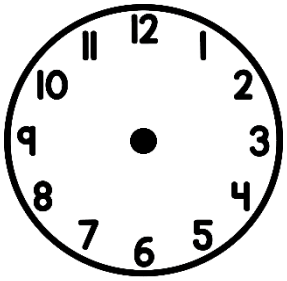

7:30

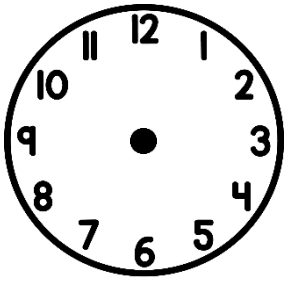

5:30

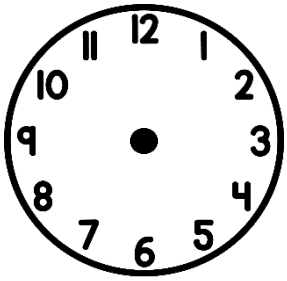

11:30

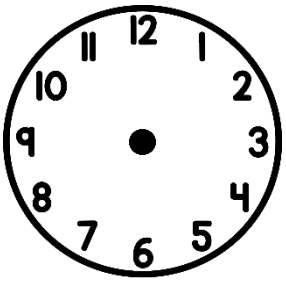

9:30

This was: Easy Just Right Hard
(Circle one)

© Miss Giraffe

Time Puzzles

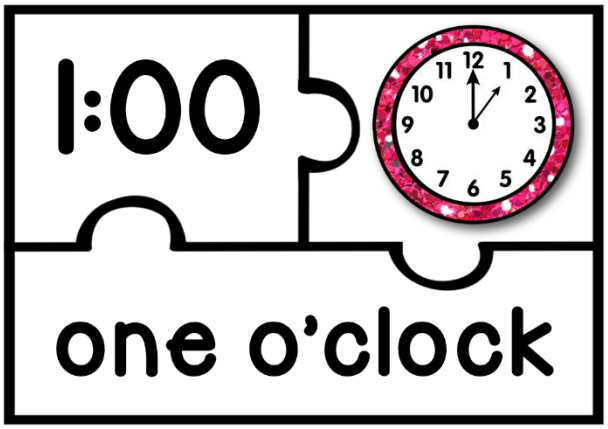

Match the three pieces of each puzzle together.

On your recording sheet:

- Draw the time on the clock
- Write the digital time
- Write the written form of the time

Time Puzzles

Teacher Directions:

I recommend laminating the puzzles before cutting them out to make them more durable.

Have students match the 3 parts of each puzzle and then copy it onto their recording sheet.

I have included a to-the-hour center and a to-the-half-hour center. You can have students do them separately or mix them up for a challenge. The recording sheet has 6 puzzles on it so I recommend copying it back to back to do 12 puzzles at a time; however, only do 6 if that's all your students can handle.

1:00

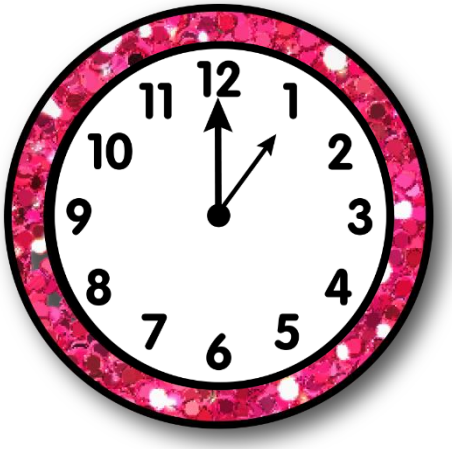

one o'clock

2:00

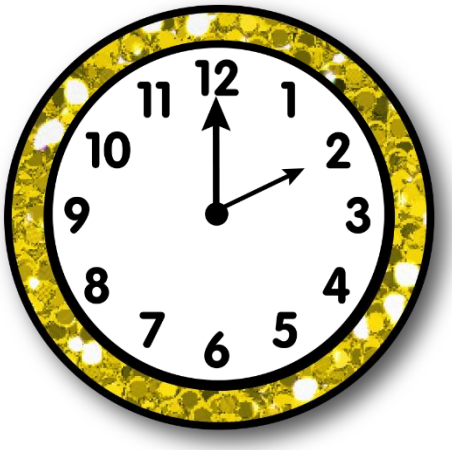

two o'clock

3:00

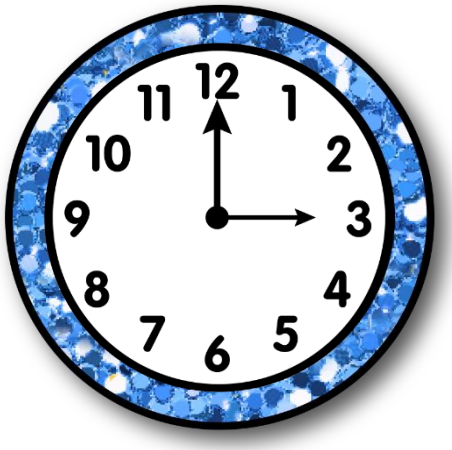

three o'clock

4:00

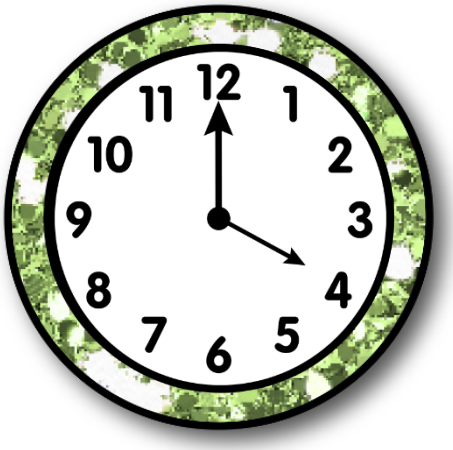

four o'clock

5:00

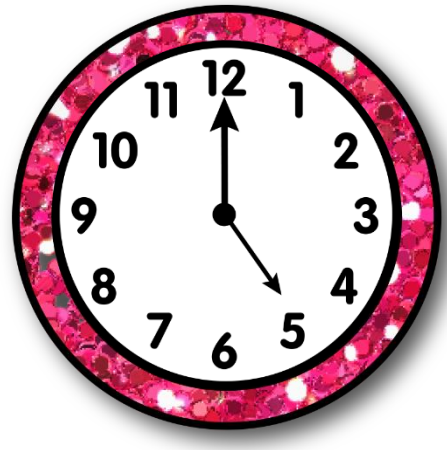

five o'clock

6:00

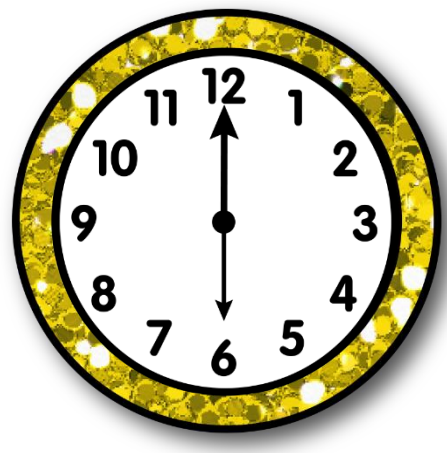

six o'clock

7:00

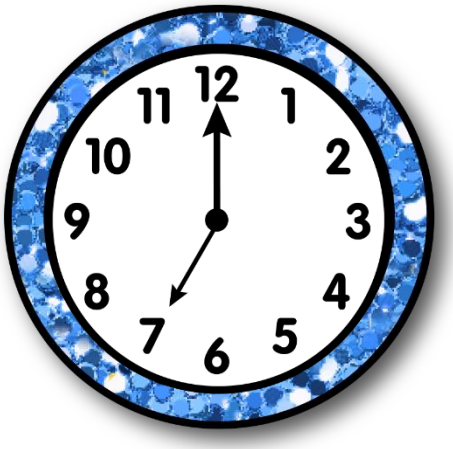

seven o'clock

8:00

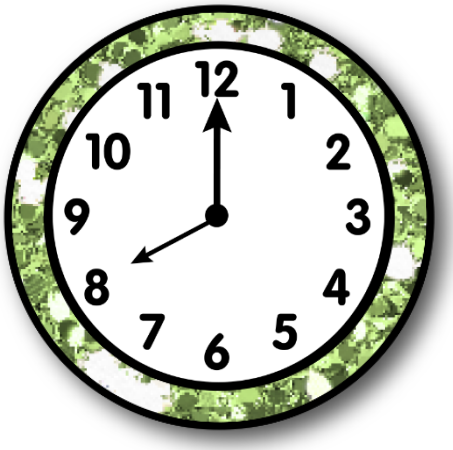

eight o'clock

9:00

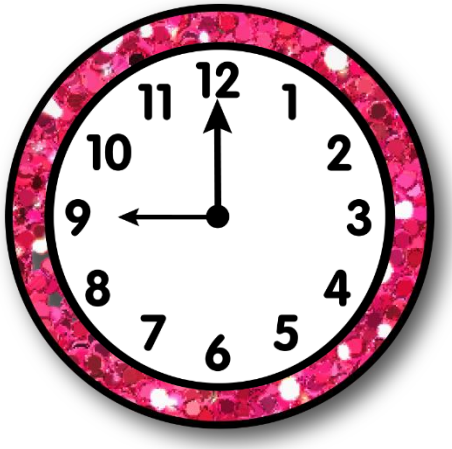

nine o'clock

10:00

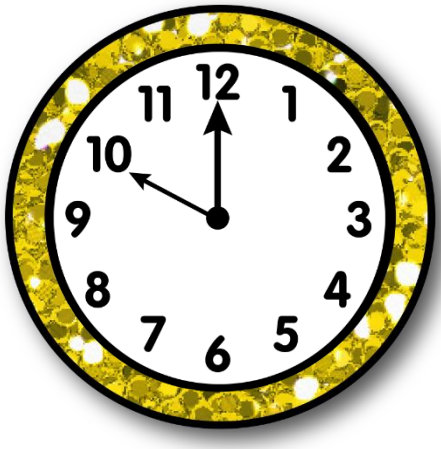

ten o'clock

11:00

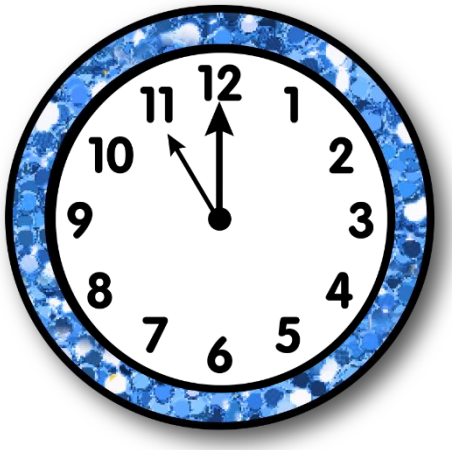

eleven o'clock

12:00

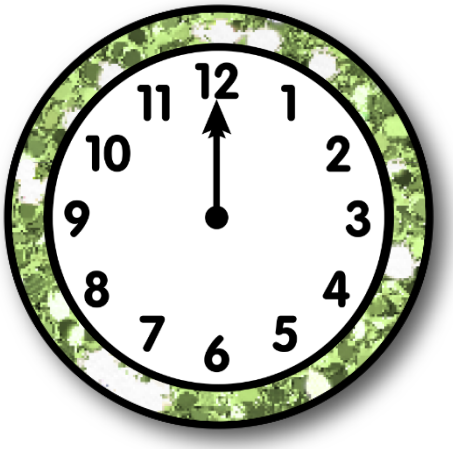

twelve o'clock

1:30

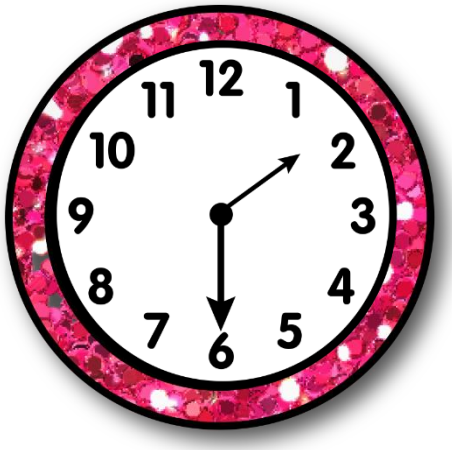

one thirty

2:30

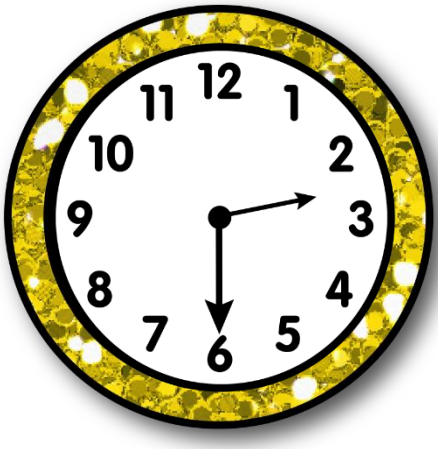

two thirty

3:30

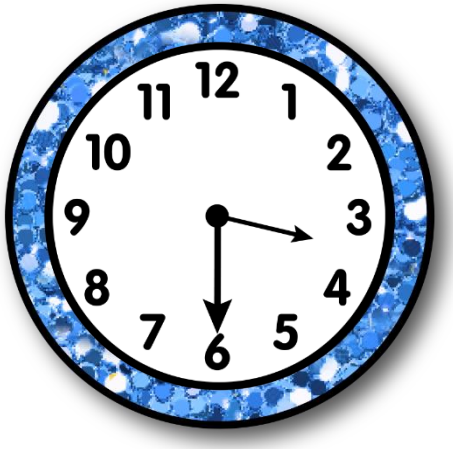

three thirty

4:30

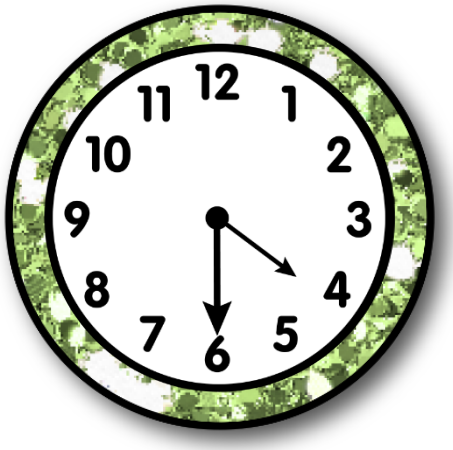

four thirty

5:30

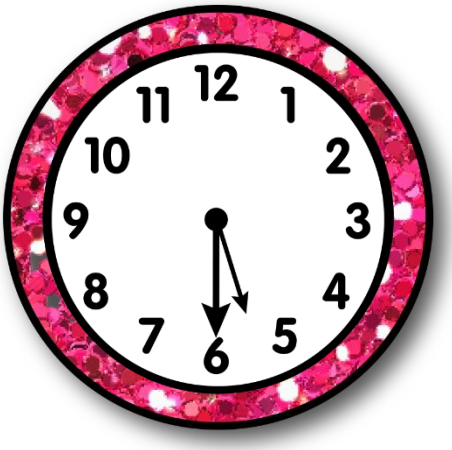

five thirty

6:30

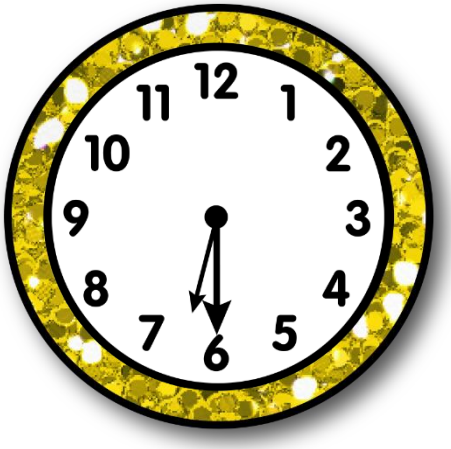

six thirty

7:30

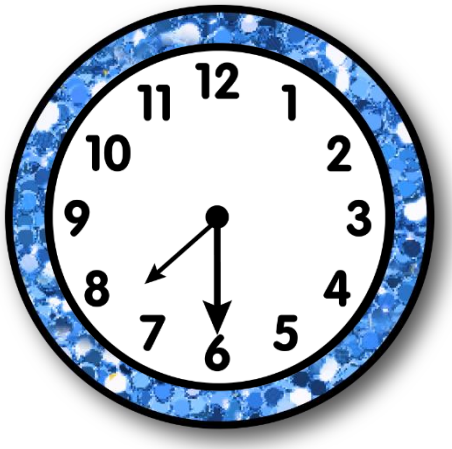

seven thirty

8:30

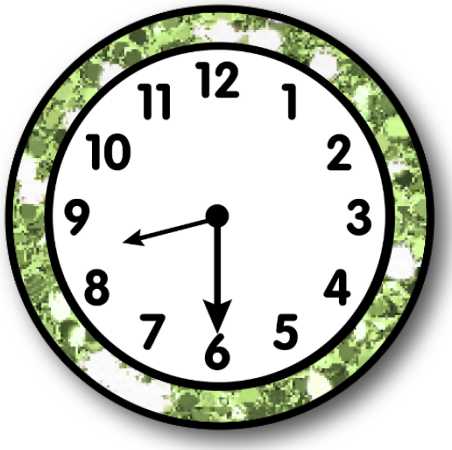

eight thirty

9:30

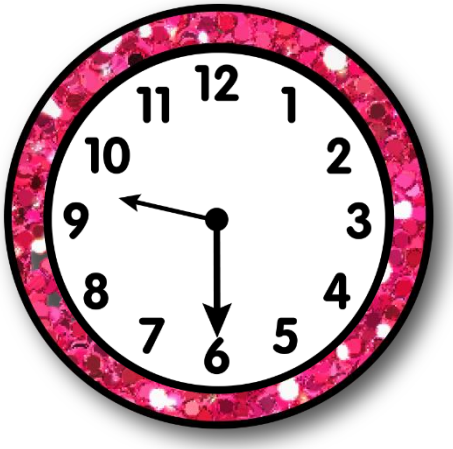

nine thirty

10:30

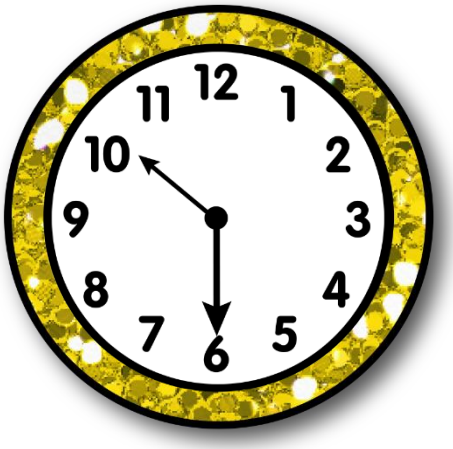

ten thirty

11:30

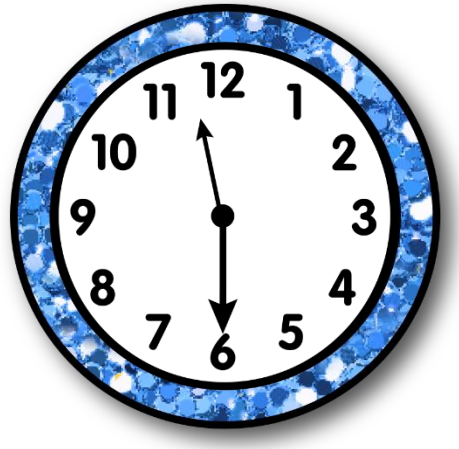

eleven thirty

12:30

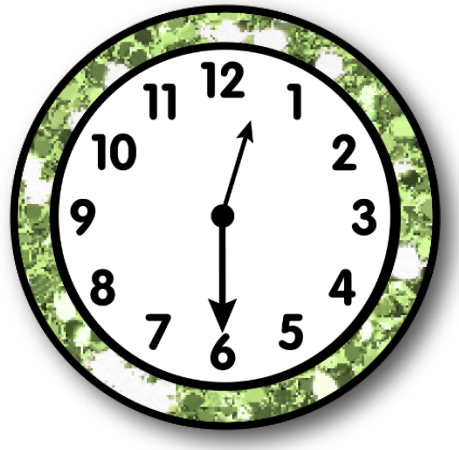

twelve thirty

Name _____

Time Puzzles

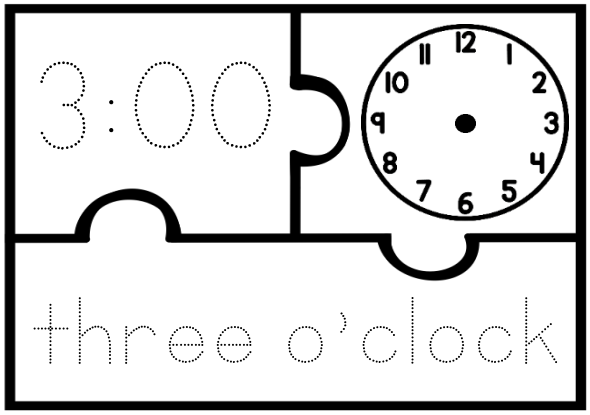

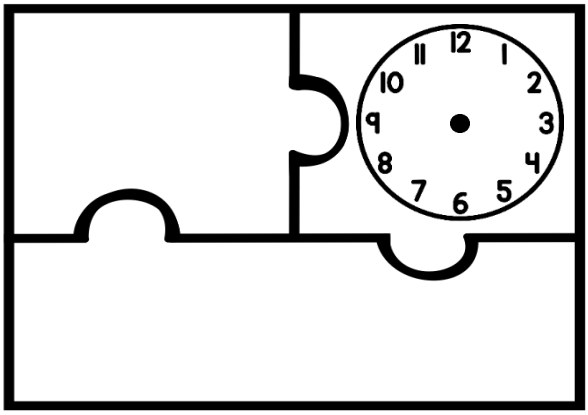

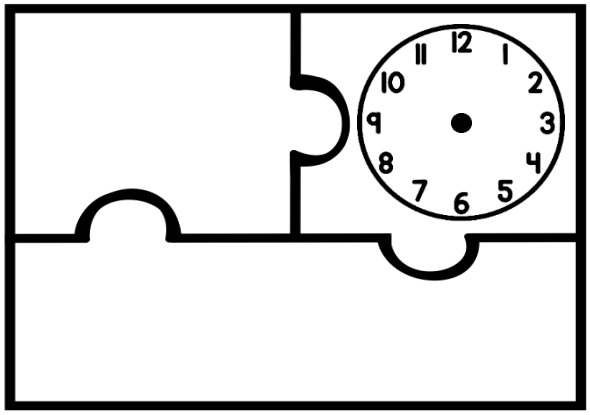

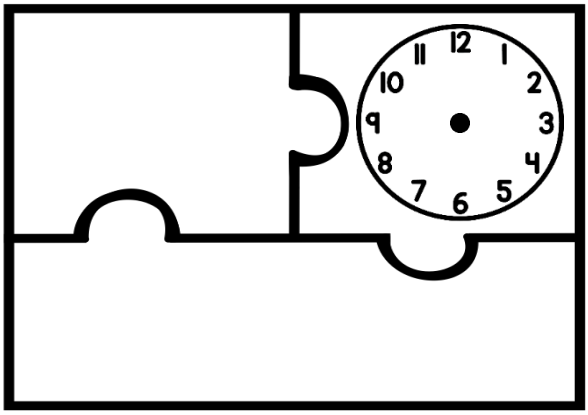

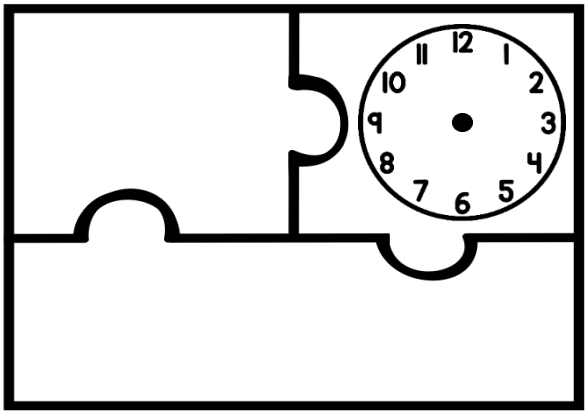

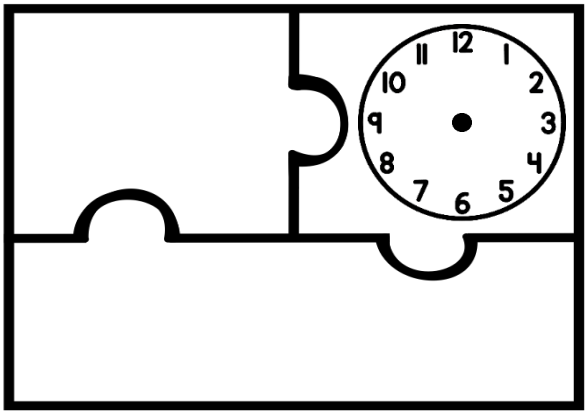

Fill in the puzzles to show your matches.

Name _____

Time Puzzles

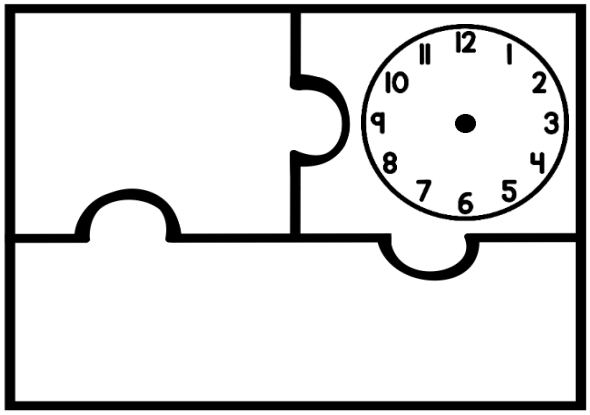

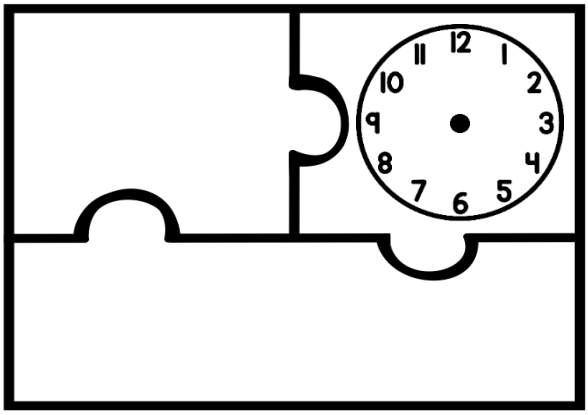

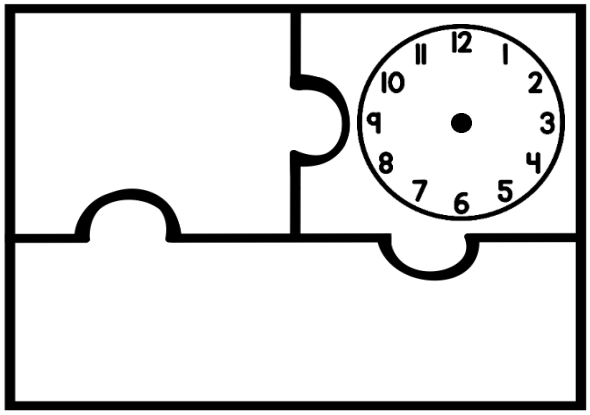

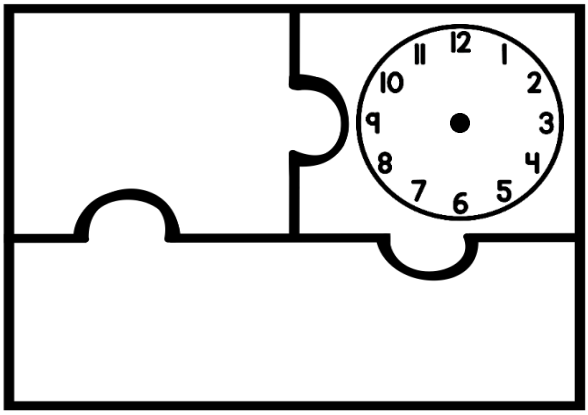

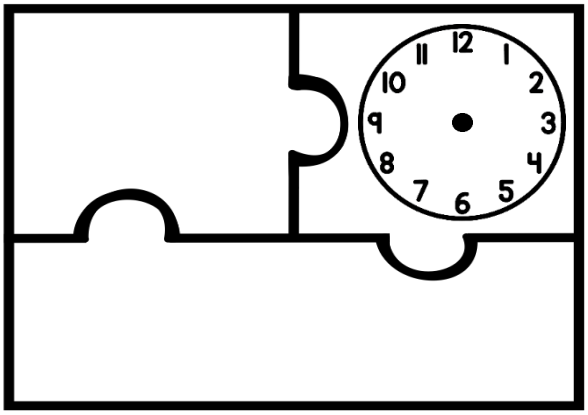

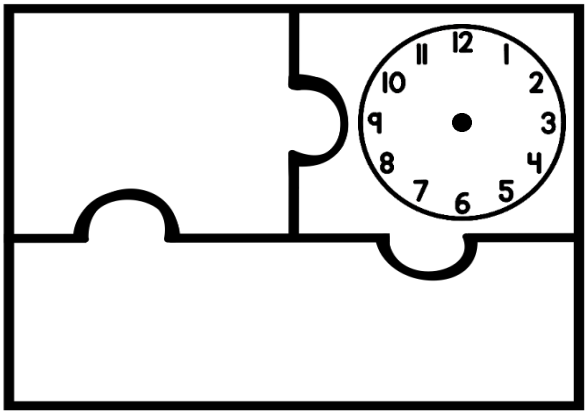

Fill in the puzzles to show your matches.

© Miss Giraffe

Name _____

I can Tell Time

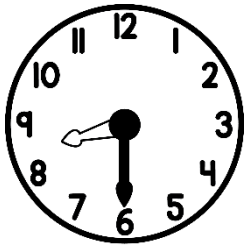

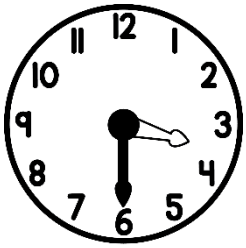

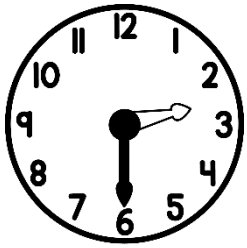

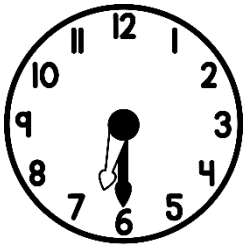

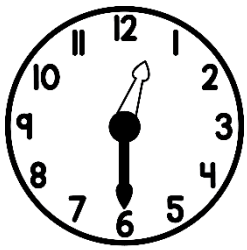

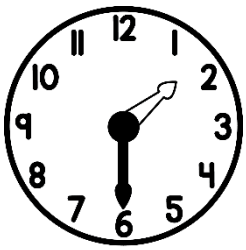

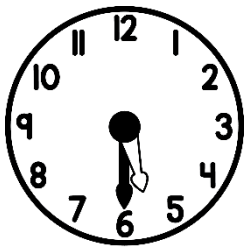

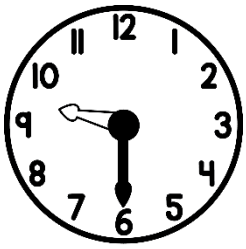

12:30	3:30	1:30	6:30
2:30	5:30	8:30	9:30

© Miss Giraffe

Name _____

I can Tell Time

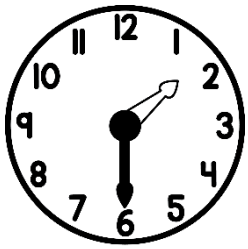

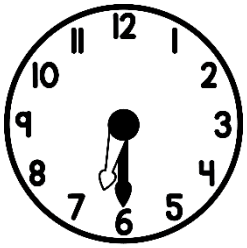

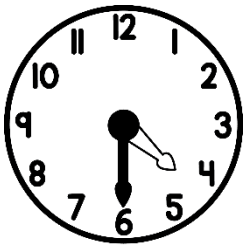

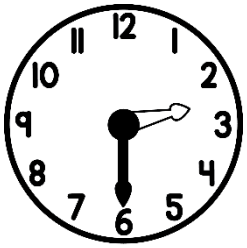

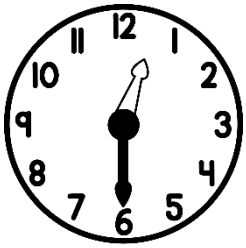

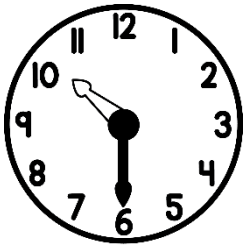

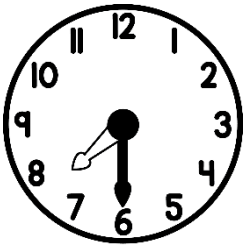

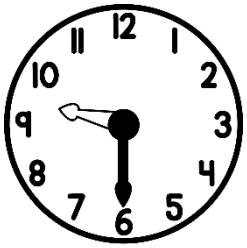

4:30	10:30	1:30	7:30
12:30	6:30	9:30	2:30

Name _____

Telling Time

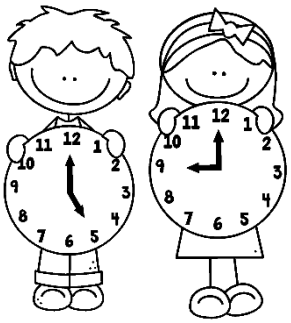

6:30	12:30	8:30	1:30

2:30	4:30	11:30	5:30

© Miss Giraffe

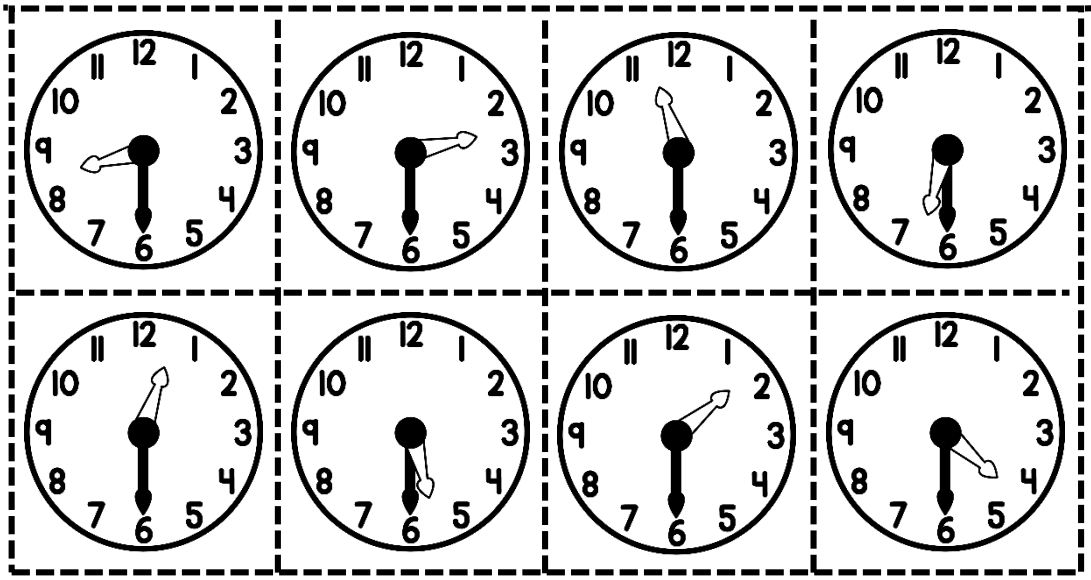

Match the clock to the correct time.

Name _____

Telling Time

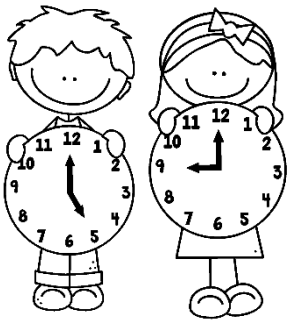

2:30	7:30	10:30	5:30

8:30	3:30	9:30	1:30

© Miss Giraffe

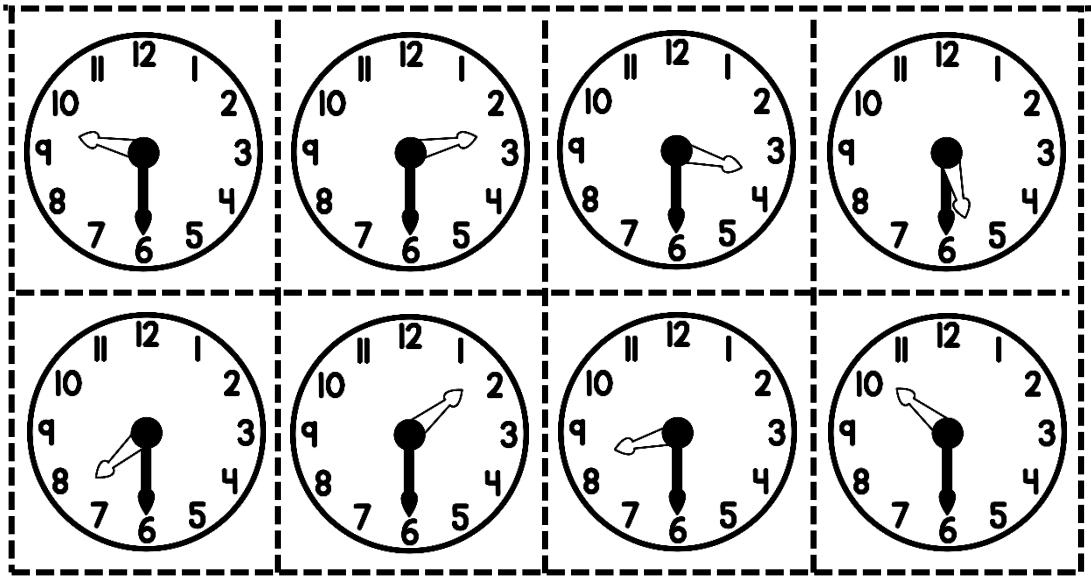

Match the clock to the correct time.

15.3

Mixed Review

I can

tell and write the time in hours and half-hours

Students will be able to

tell and write the time in hours and half-hours

Name _____

A

telling time

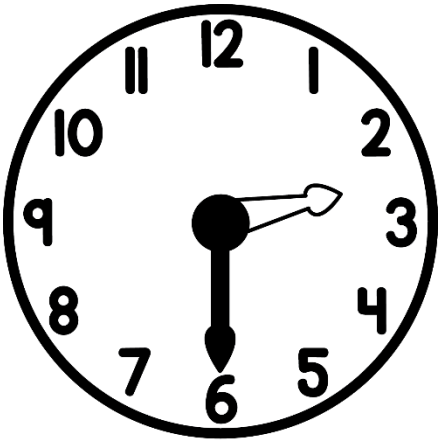

Write the time.

:

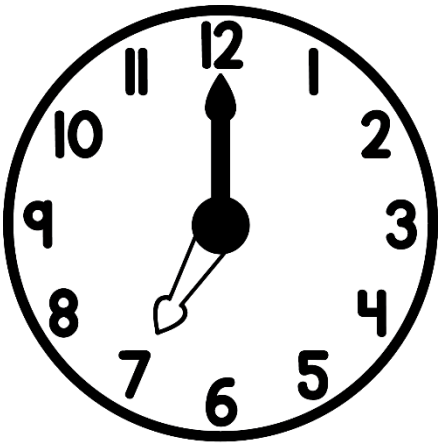

:

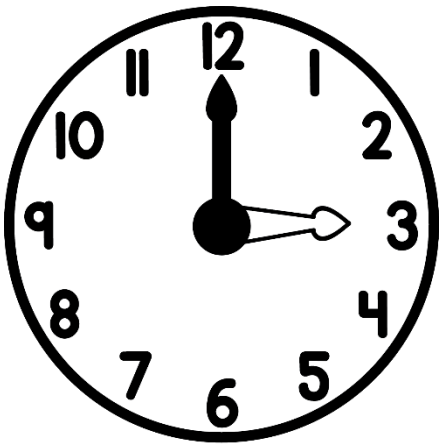

:

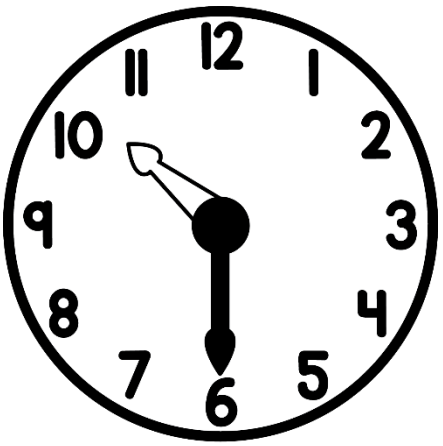

:

This was: Easy Just Right Hard
(Circle one)

© Miss Giraffe

Name _____

A

telling time

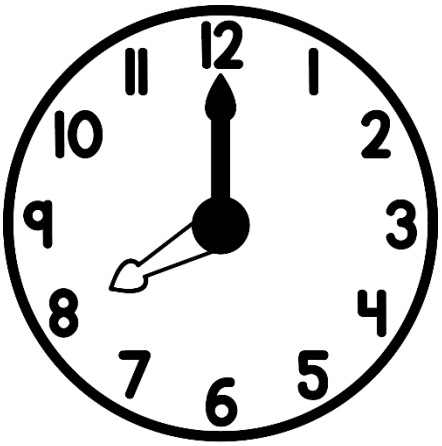

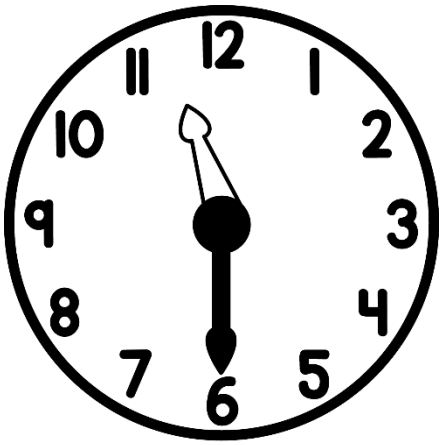

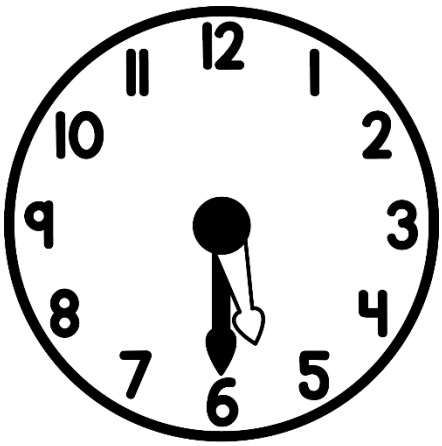

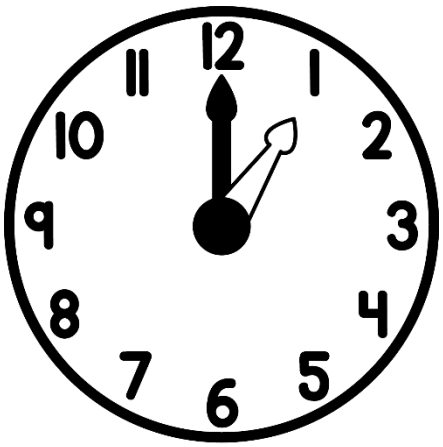

Write the time.

:

:

:

:

This was: Easy Just Right Hard
(Circle one)

© Miss Giraffe

Name _____

A

telling time

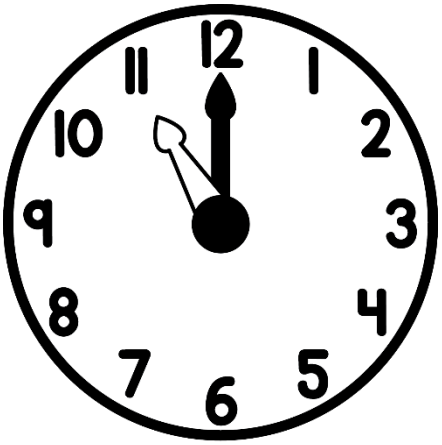

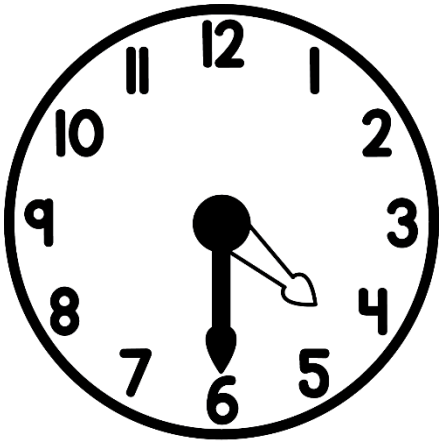

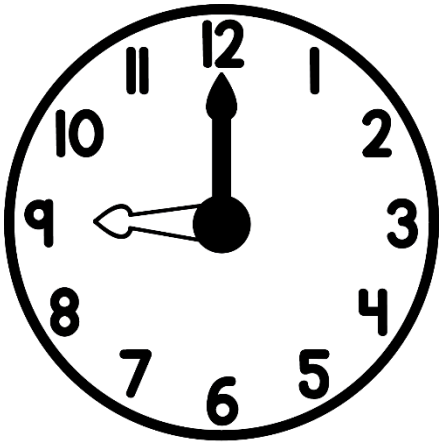

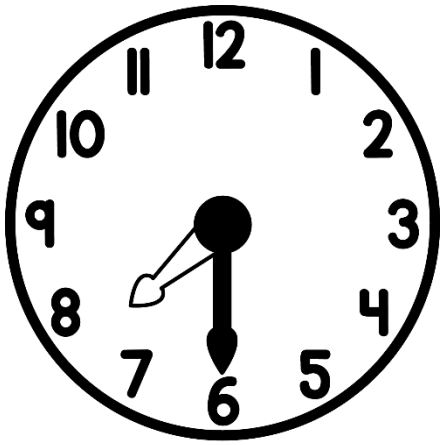

Write the time.

:

:

:

:

This was: Easy Just Right Hard
(Circle one)

© Miss Giraffe

Name _____

B

telling time

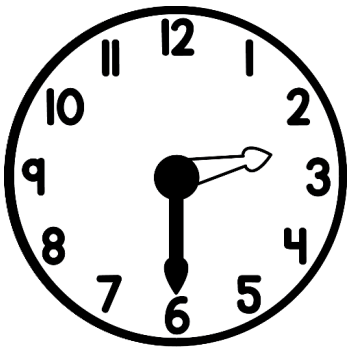

Write the time.

:

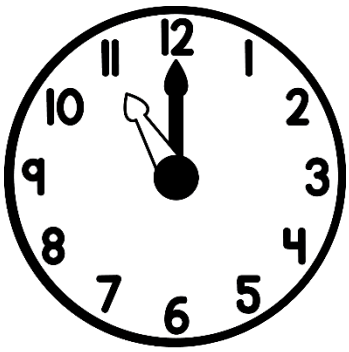

:

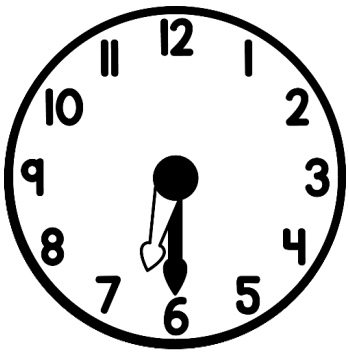

:

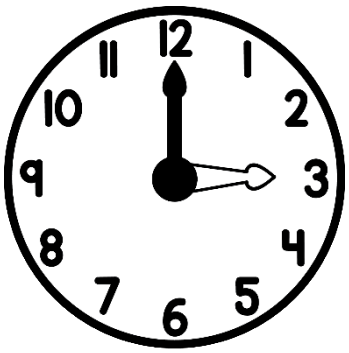

:

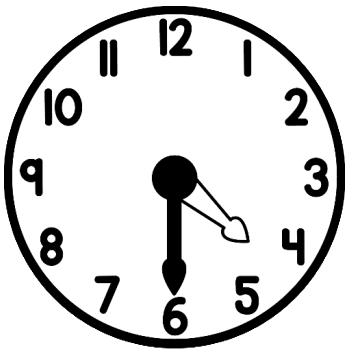

:

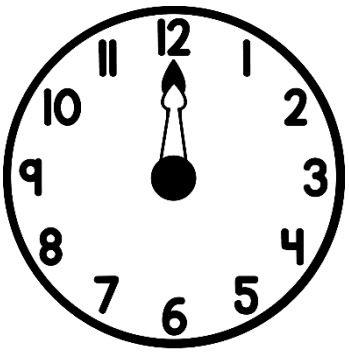

:

This was: Easy Just Right Hard
(Circle one)

© Miss Giraffe

Name _____

B

telling time

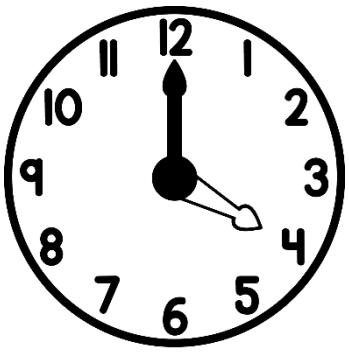

Write the time.

:

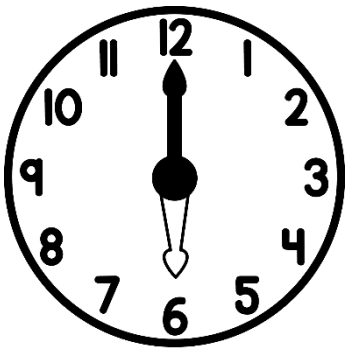

:

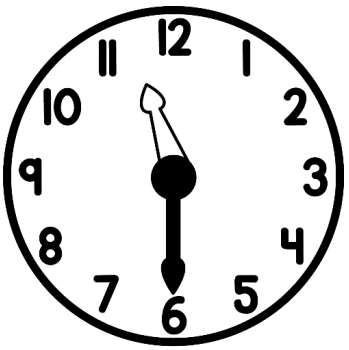

:

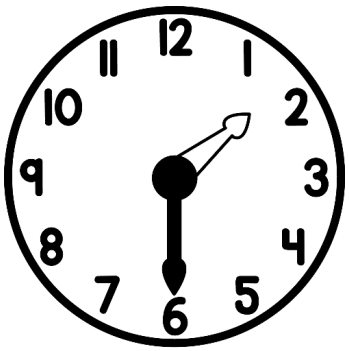

:

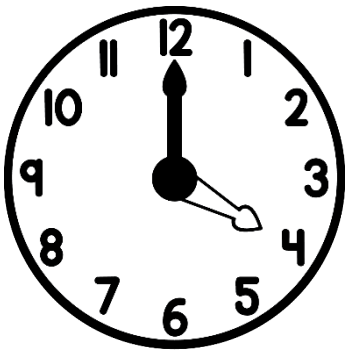

:

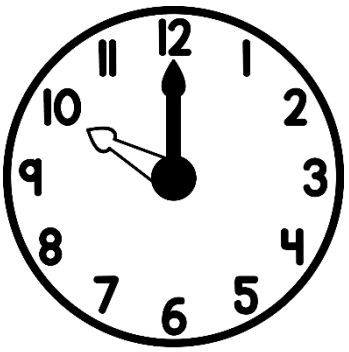

:

This was: Easy Just Right Hard
(Circle one)

© Miss Giraffe

Name _____

B

telling time

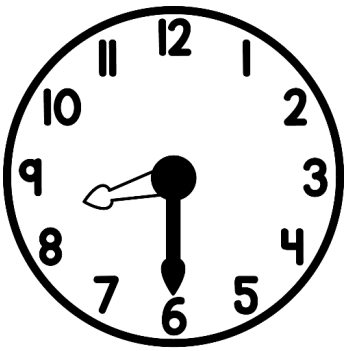

Write the time.

:

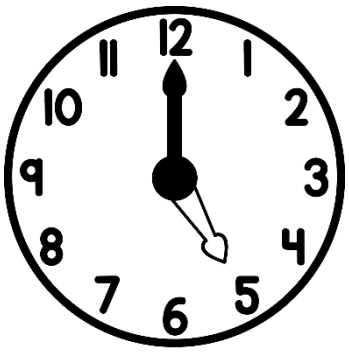

:

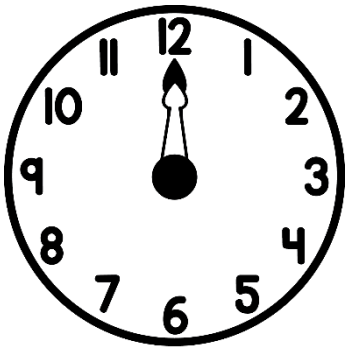

:

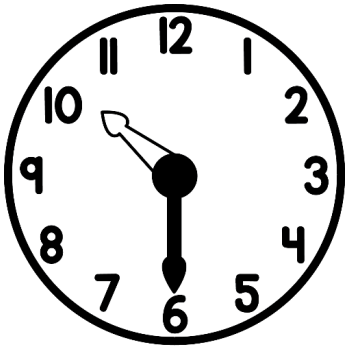

:

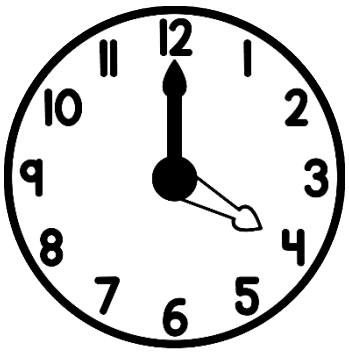

:

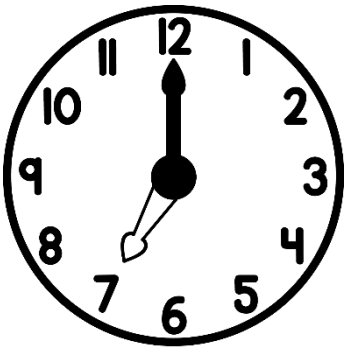

:

This was: Easy Just Right Hard
(Circle one)

© Miss Giraffe

Name _____

B

telling time

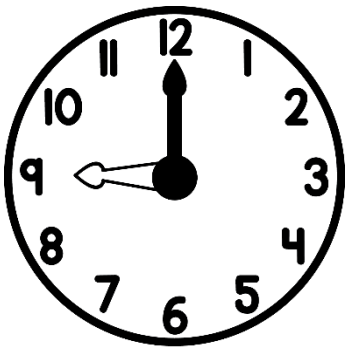

Write the time.

:

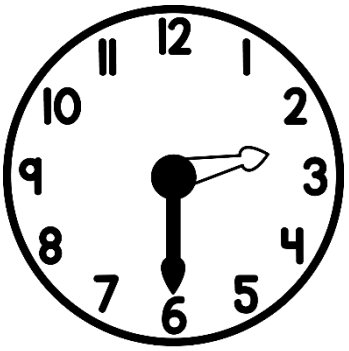

:

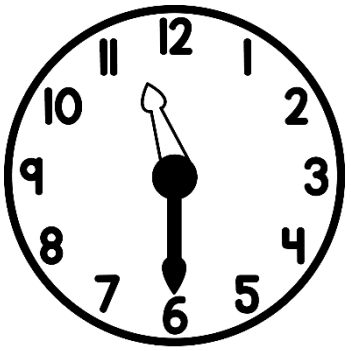

:

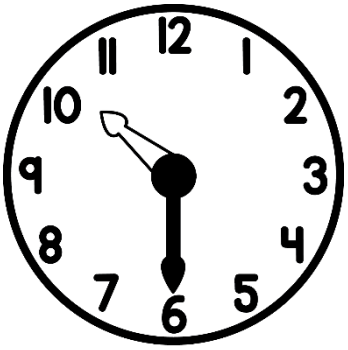

:

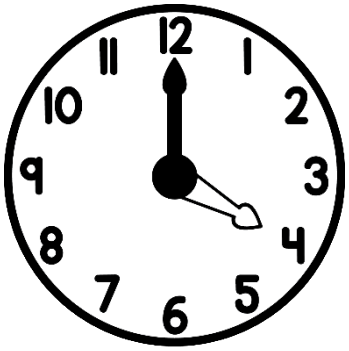

:

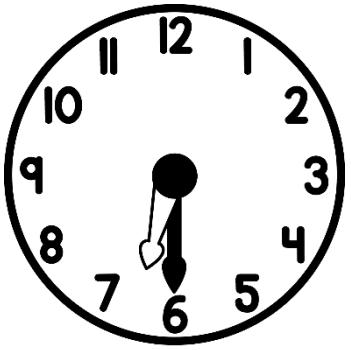

:

This was: Easy Just Right Hard
(Circle one)

© Miss Giraffe

Name _____

C

telling time

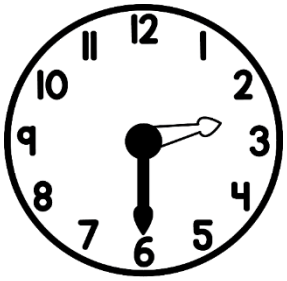

Write the time.

:

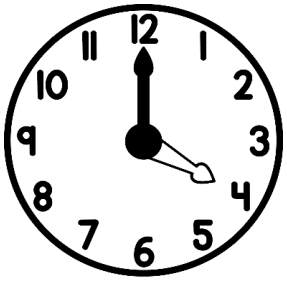

:

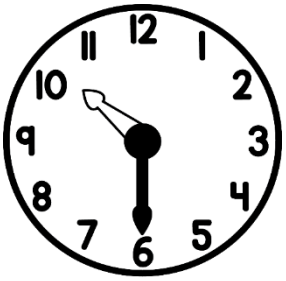

:

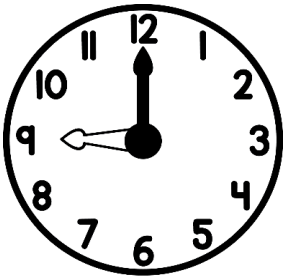

:

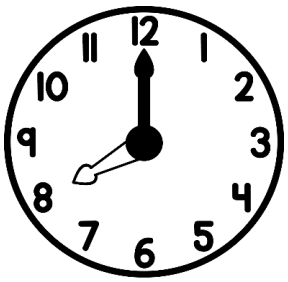

:

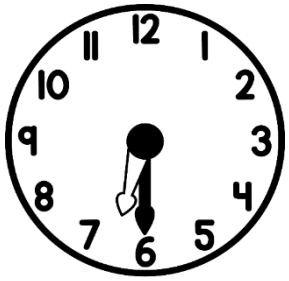

:

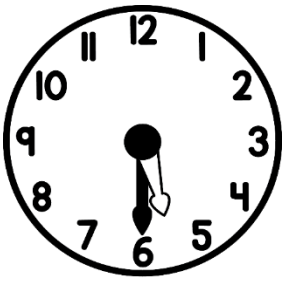

:

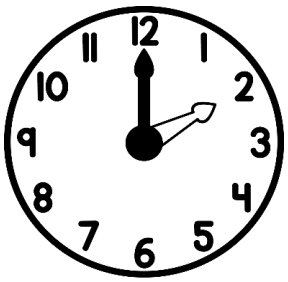

:

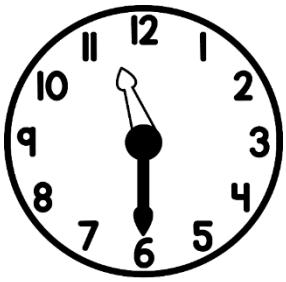

:

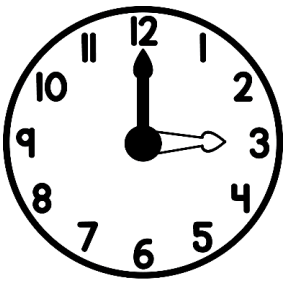

:

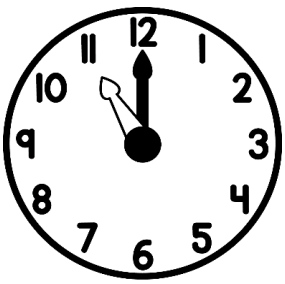

:

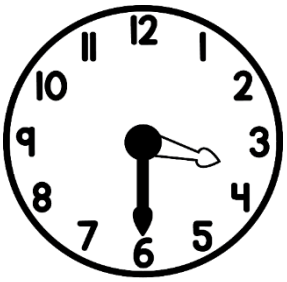

:

This was: Easy Just Right Hard
(Circle one)

© Miss Giraffe

Name _____

C

telling time

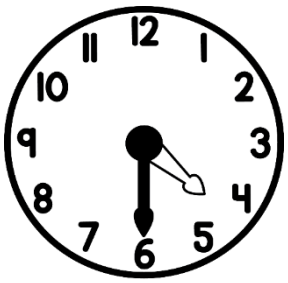

Write the time.

:

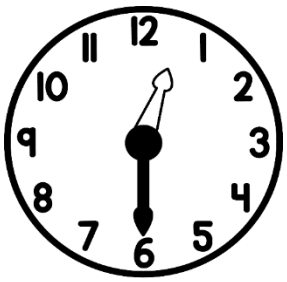

:

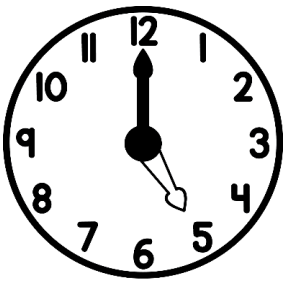

:

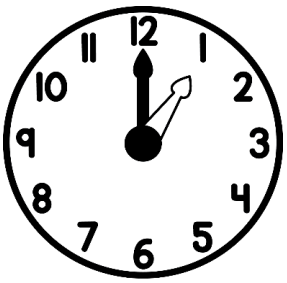

:

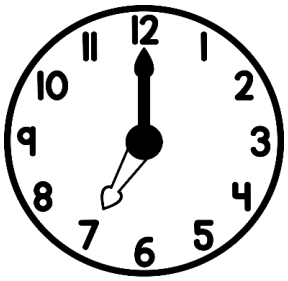

:

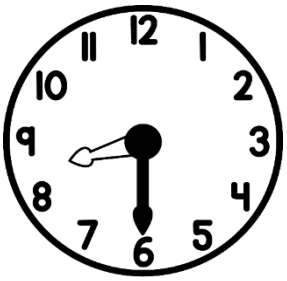

:

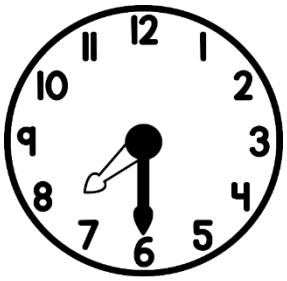

:

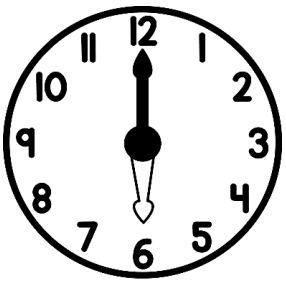

:

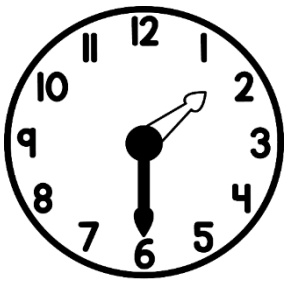

:

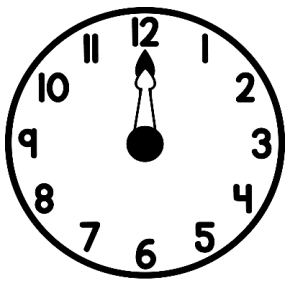

:

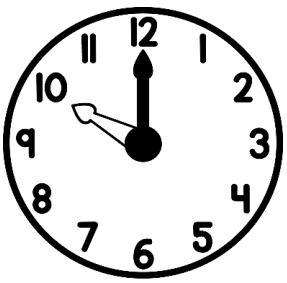

:

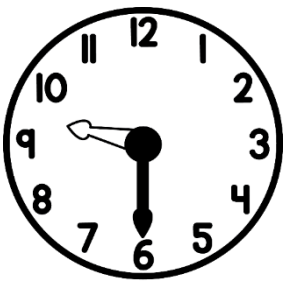

:

This was: Easy Just Right Hard
(Circle one)

© Miss Giraffe

Name _____

C

telling time

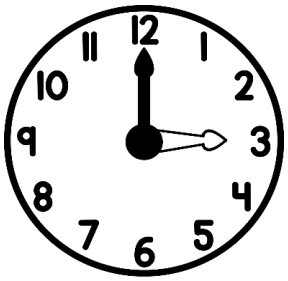

Write the time.

:

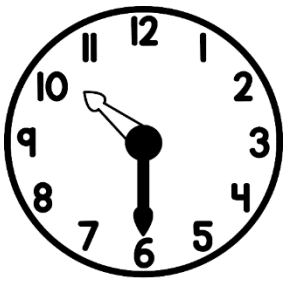

:

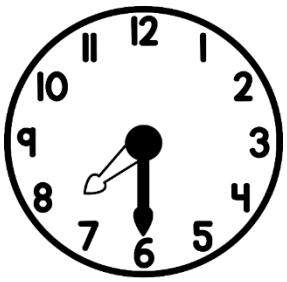

:

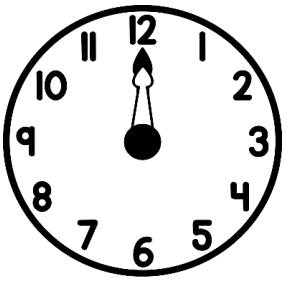

:

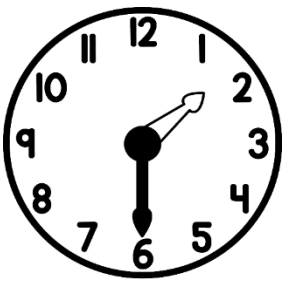

:

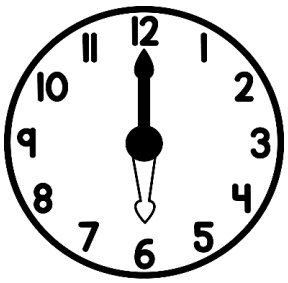

:

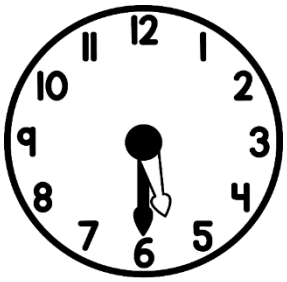

:

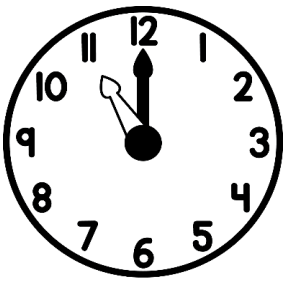

:

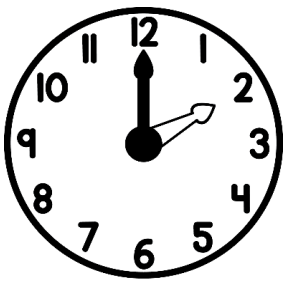

:

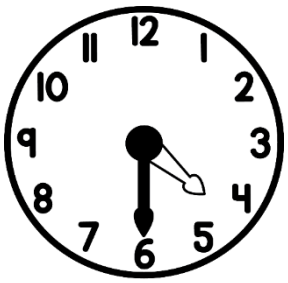

:

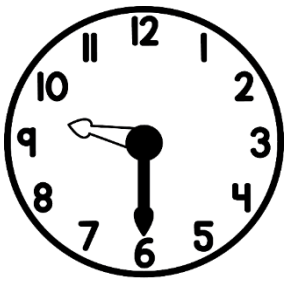

:

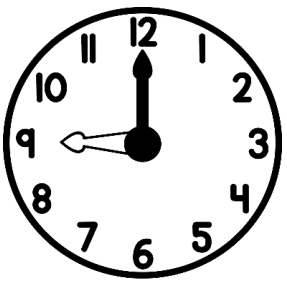

:

This was: Easy Just Right Hard
(Circle one)

© Miss Giraffe

Name _____

A

telling time

Draw hands on each clock to show the time.

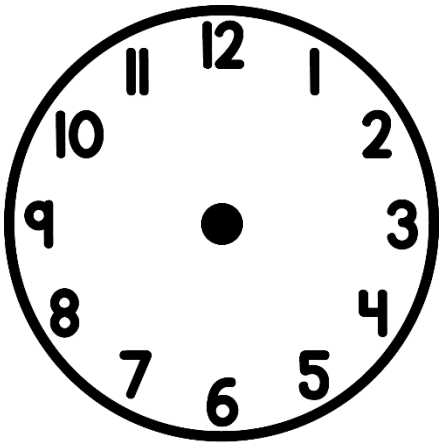

12:30

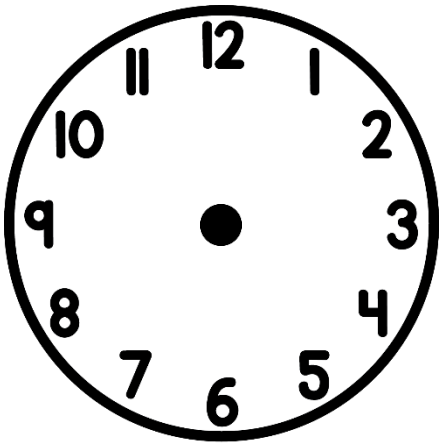

4:00

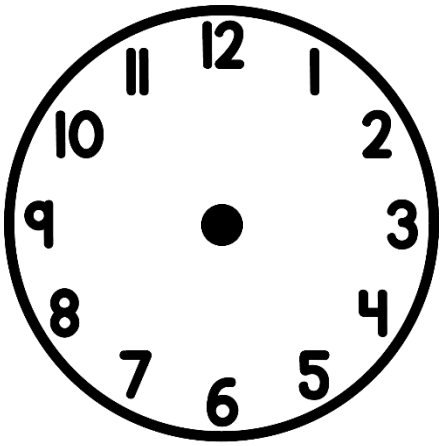

7:00

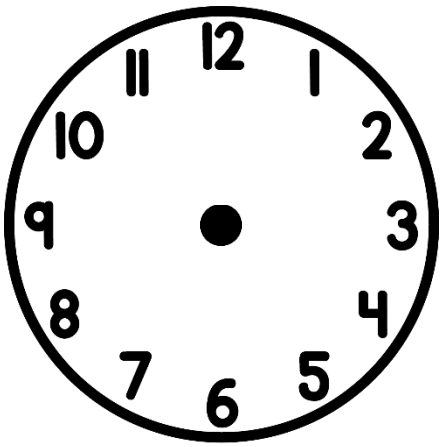

5:30

This was: Easy Just Right Hard
(Circle one)

© Miss Giraffe

Name _____

A

telling time

Draw hands on each clock to show the time.

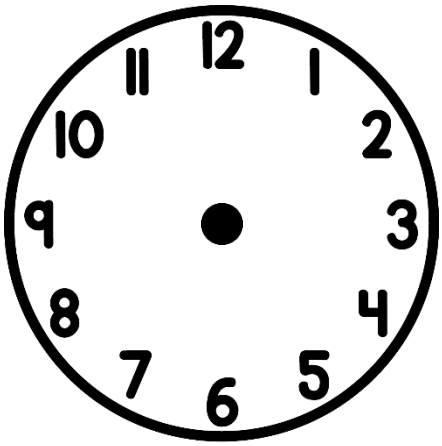

6:00

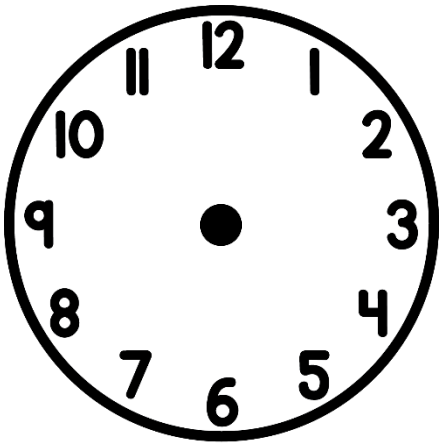

10:30

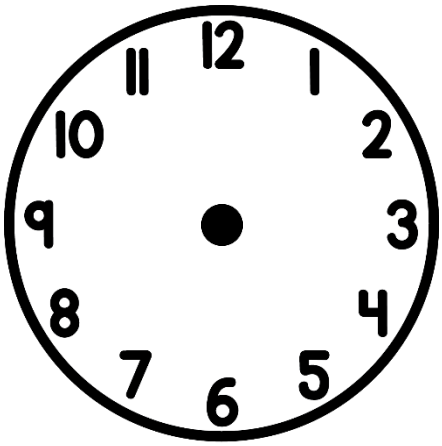

9:00

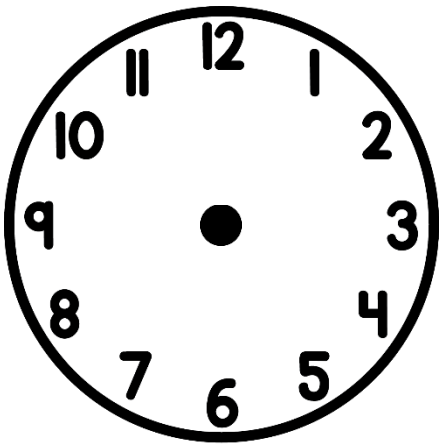

1:30

This was: Easy Just Right Hard
(Circle one)

© Miss Giraffe

Name _____

A

telling time

Draw hands on each clock to show the time.

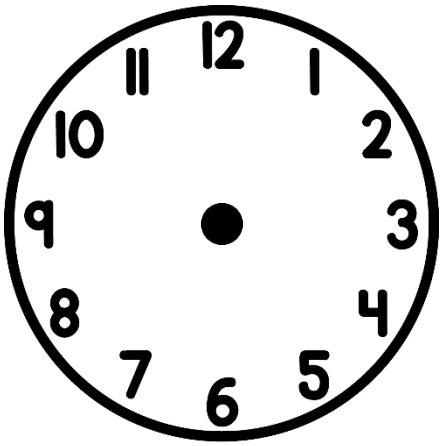

2:30

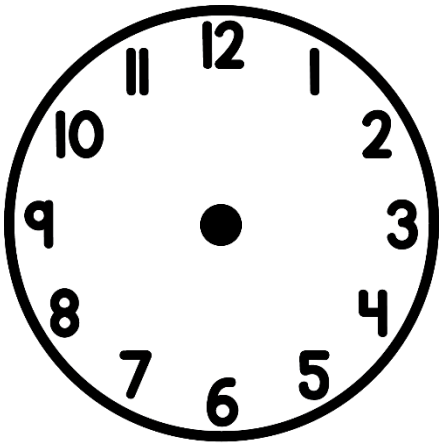

10:00

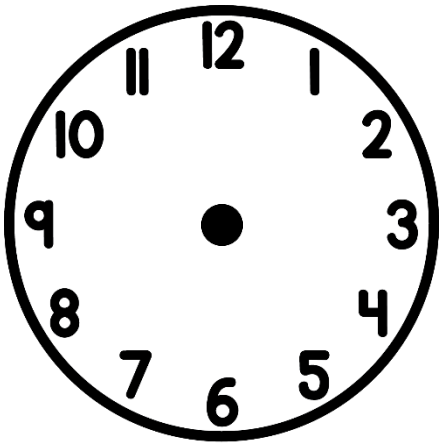

7:00

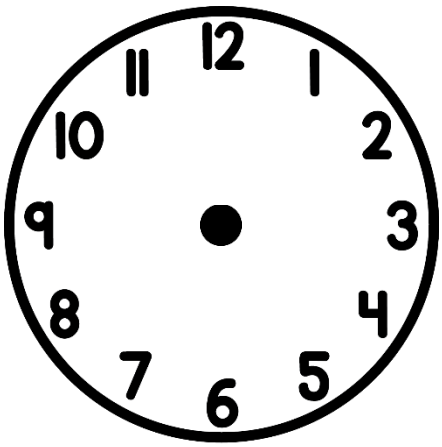

4:30

This was: Easy Just Right Hard
(Circle one)

© Miss Giraffe

Name _____

A

telling time

Draw hands on each clock to show the time.

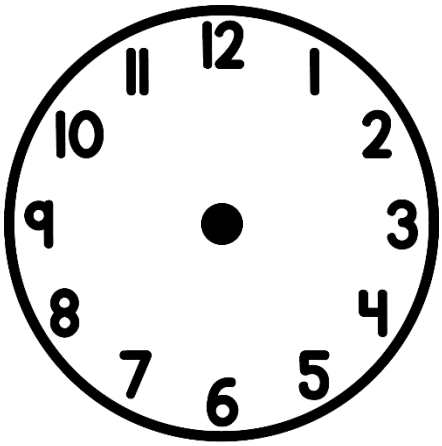

11:00

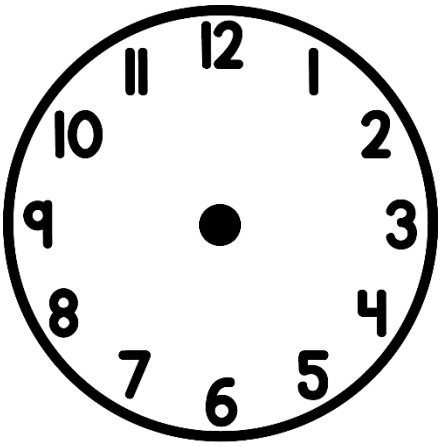

3:30

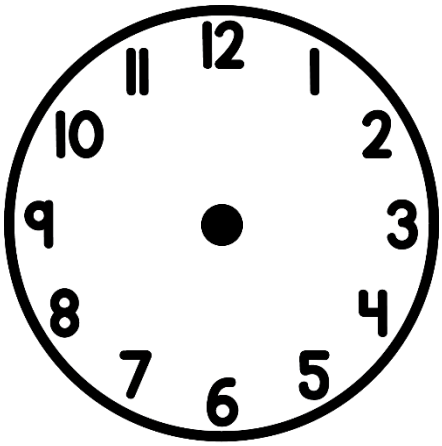

4:30

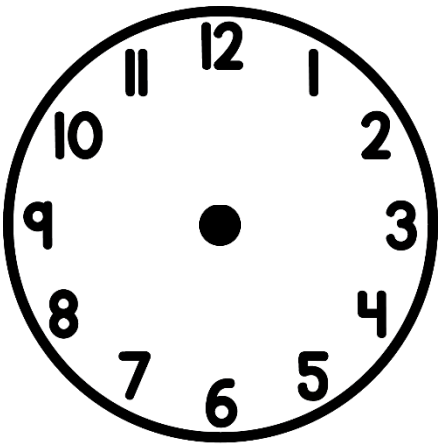

8:00

This was: Easy Just Right Hard
(Circle one)

© Miss Giraffe

Name _____

B

telling time

Draw hands on each clock to show the time.

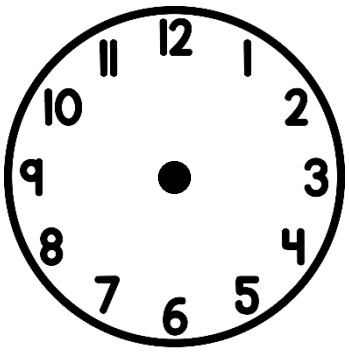

5:30

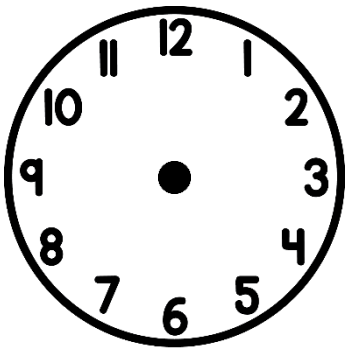

12:00

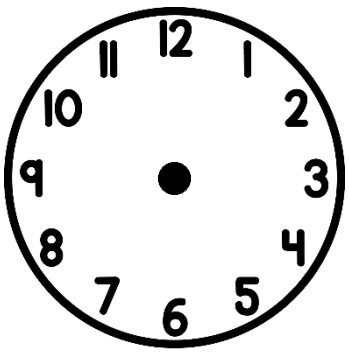

8:00

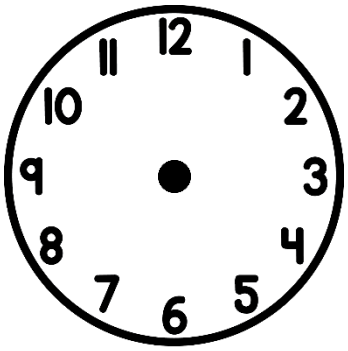

7:00

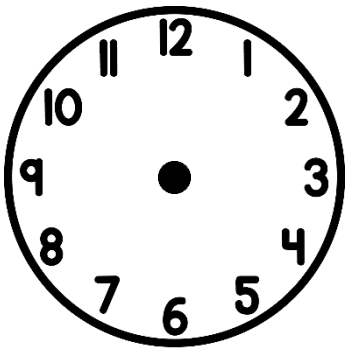

10:30

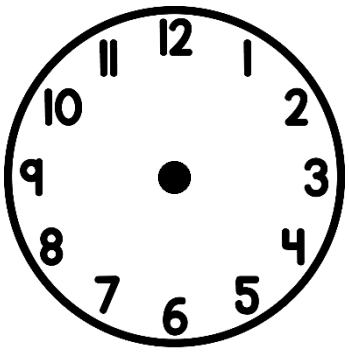

2:30

This was: Easy Just Right Hard
(Circle one)

© Miss Giraffe

Name _____

B

telling time

Draw hands on each clock to show the time.

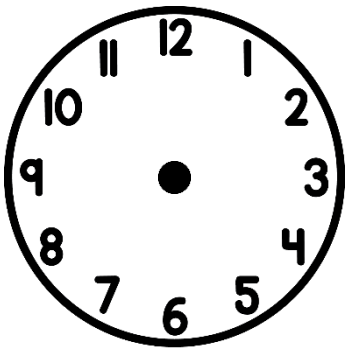

1:00

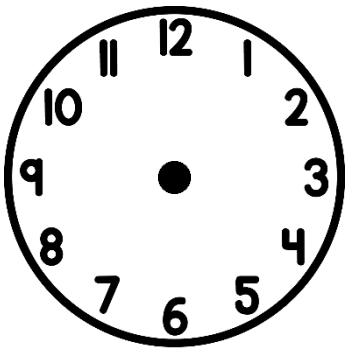

6:30

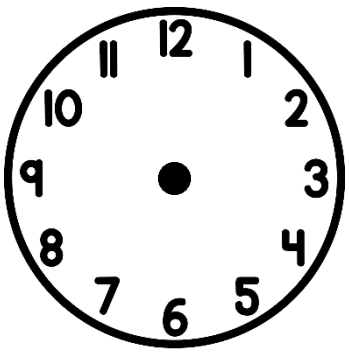

4:00

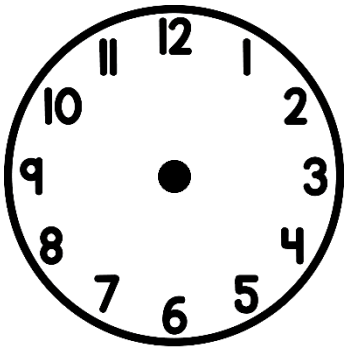

12:30

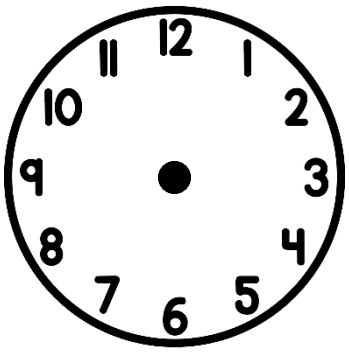

5:00

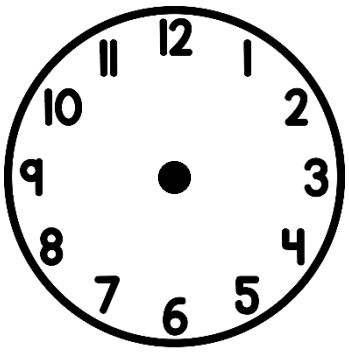

7:30

This was: Easy Just Right Hard
(Circle one)

© Miss Giraffe

Name _____

B

telling time

Draw hands on each clock to show the time.

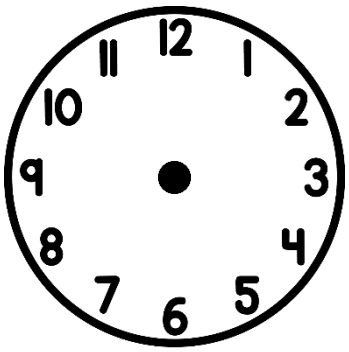

5:30

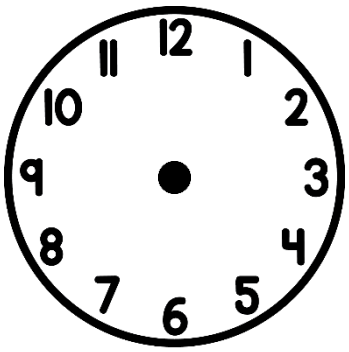

9:30

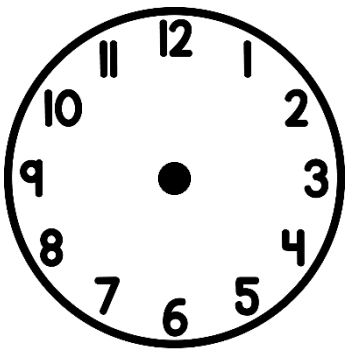

11:00

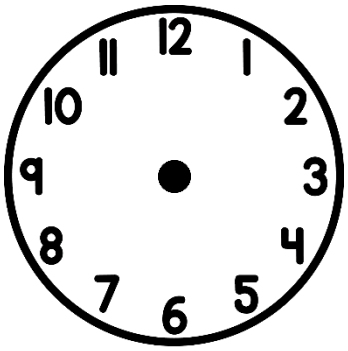

7:00

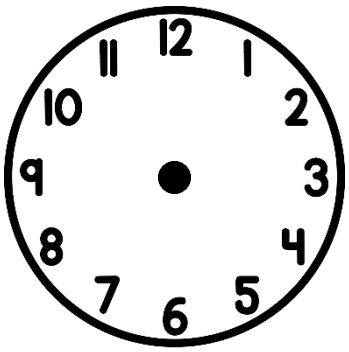

4:30

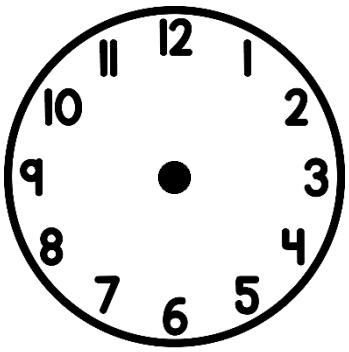

1:00

This was: Easy Just Right Hard
(Circle one)

© Miss Giraffe

Name _____

B

telling time

Draw hands on each clock to show the time.

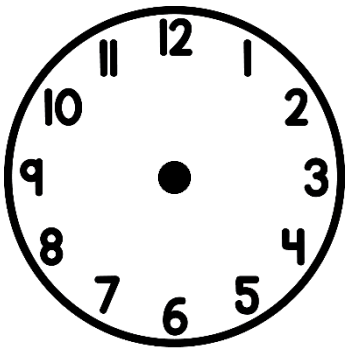

3:00

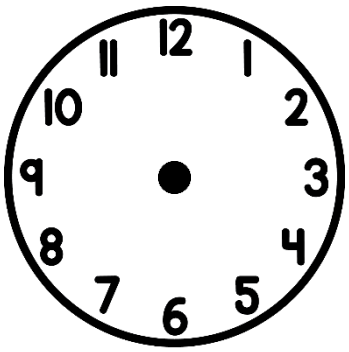

7:30

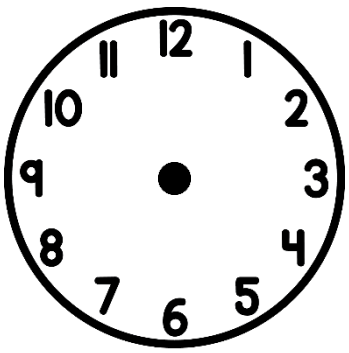

10:00

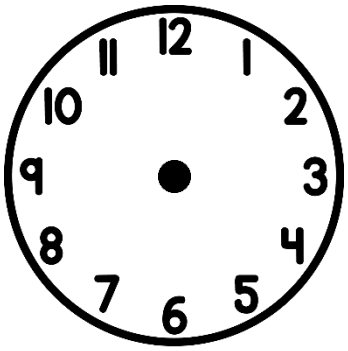

5:00

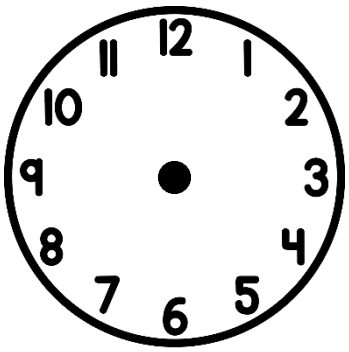

8:30

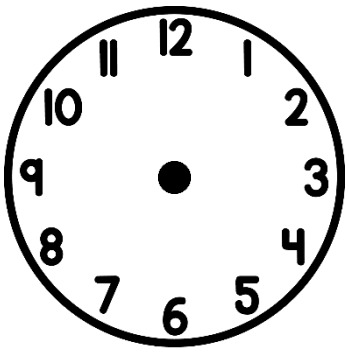

2:30

This was: Easy Just Right Hard
(Circle one)

© Miss Giraffe

Name _____

B

telling time

Draw hands on each clock to show the time.

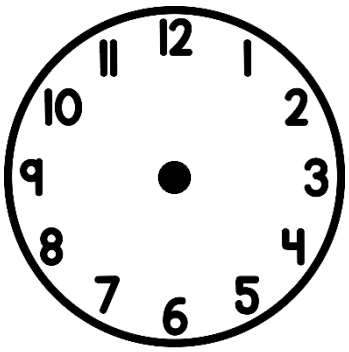

5:30

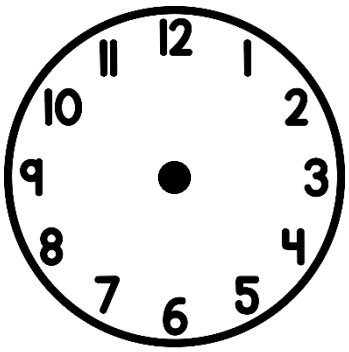

12:00

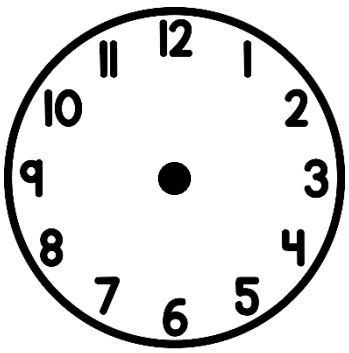

3:30

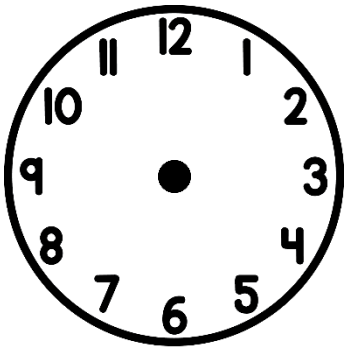

1:30

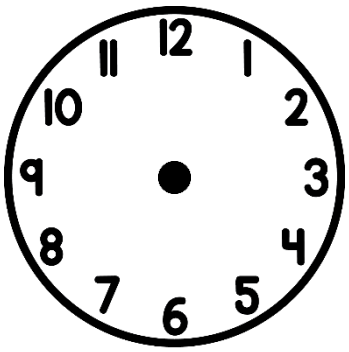

6:00

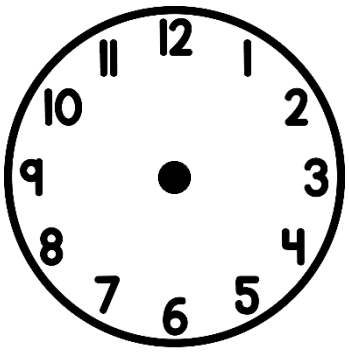

7:00

This was: Easy Just Right Hard
(Circle one)

© Miss Giraffe

Name _____

C

telling time

Draw hands on each clock to show the time.

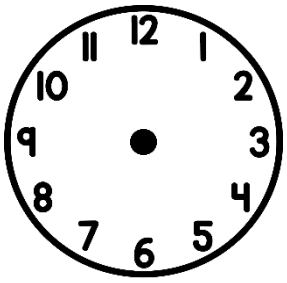

8:00

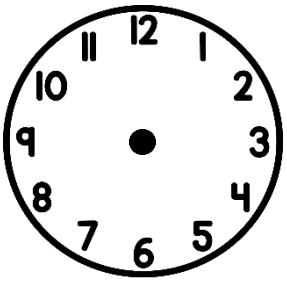

5:00

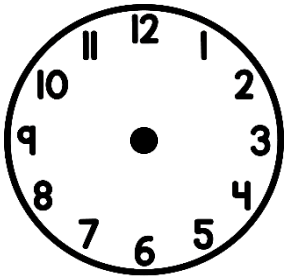

2:30

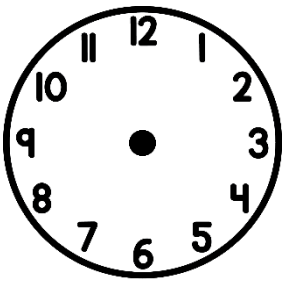

12:30

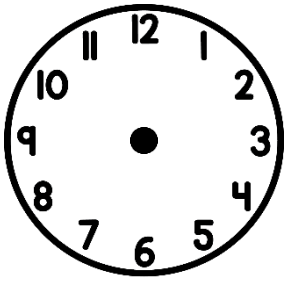

4:30

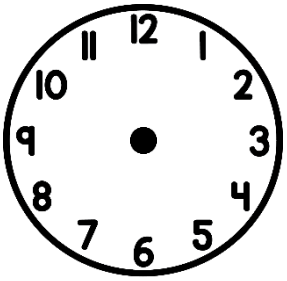

7:00

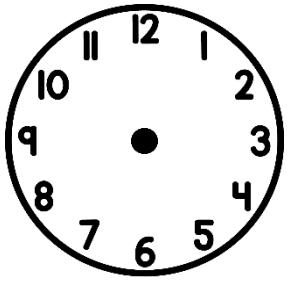

6:30

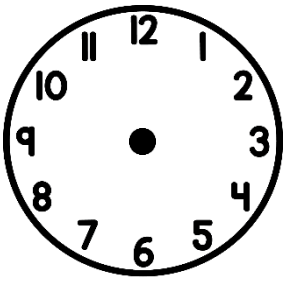

2:30

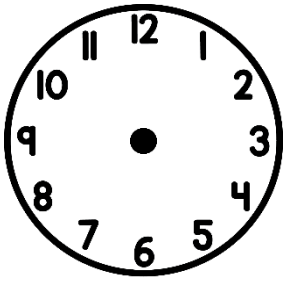

5:30

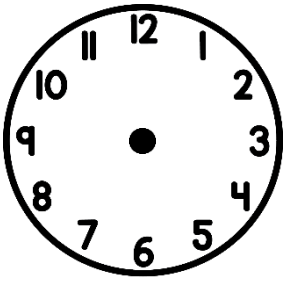

9:30

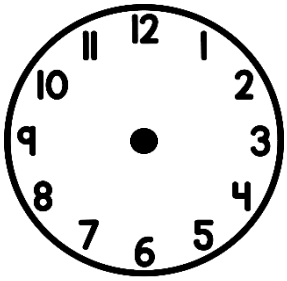

11:00

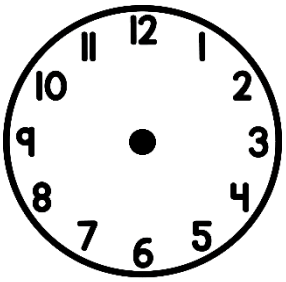

4:00

This was: Easy Just Right Hard
(Circle one)

© Miss Giraffe

Name _____

C

telling time

Draw hands on each clock to show the time.

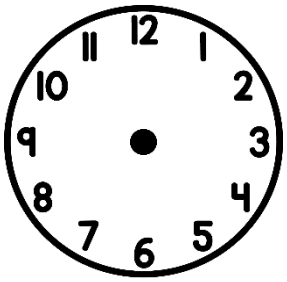

4:30

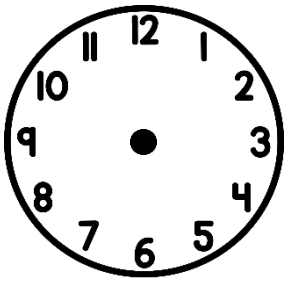

10:00

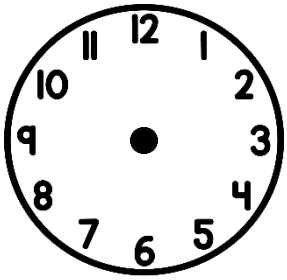

3:00

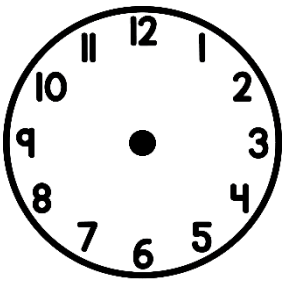

9:30

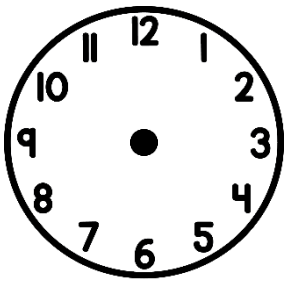

12:00

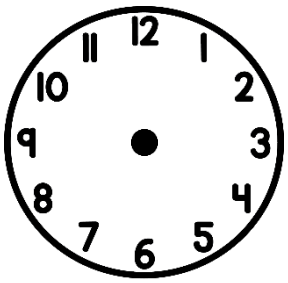

1:30

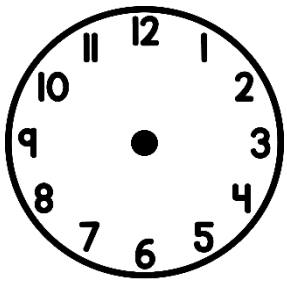

5:00

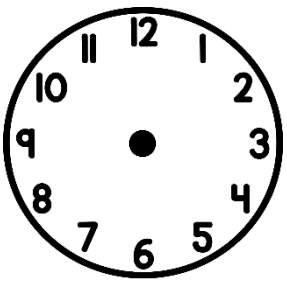

7:30

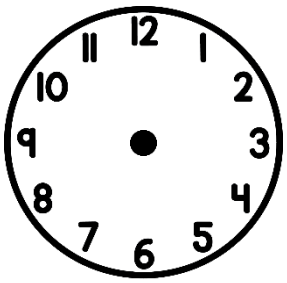

7:00

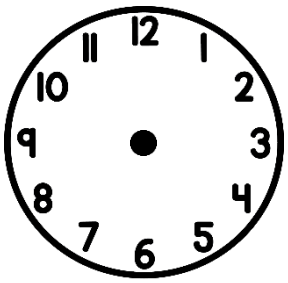

4:00

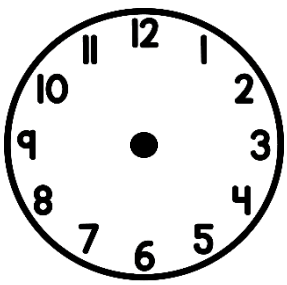

2:30

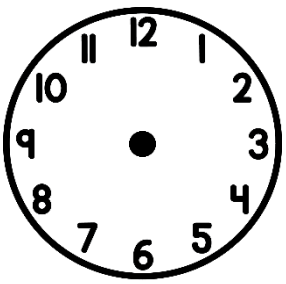

10:30

This was: Easy Just Right Hard
(Circle one)

© Miss Giraffe

Name _____

C

telling time

Draw hands on each clock to show the time.

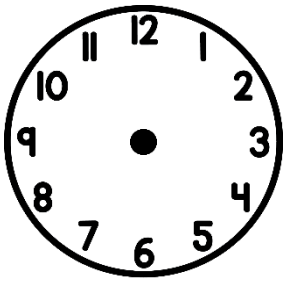

3:30

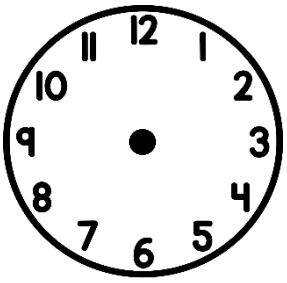

7:30

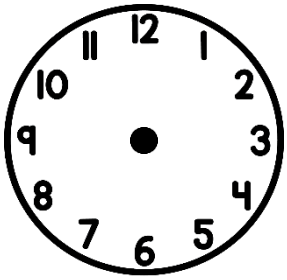

8:00

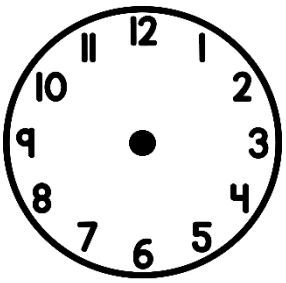

12:00

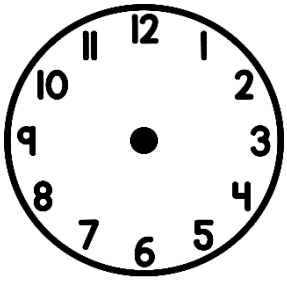

9:00

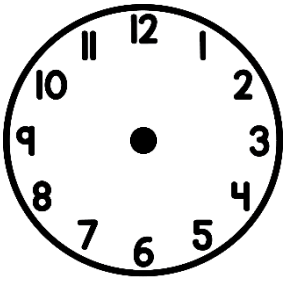

5:30

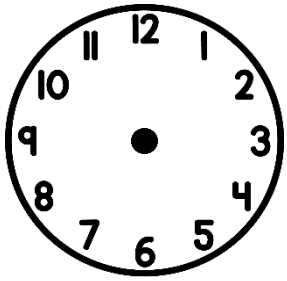

11:30

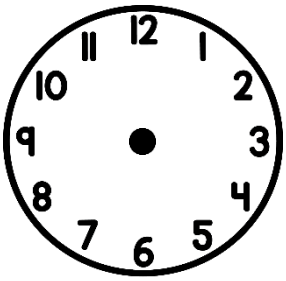

6:00

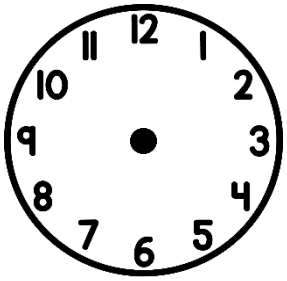

4:00

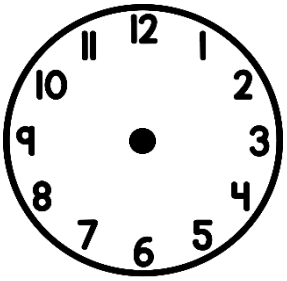

2:00

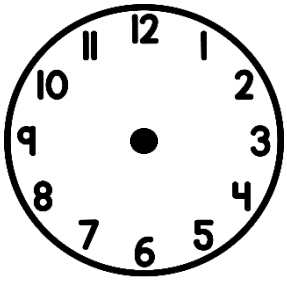

2:30

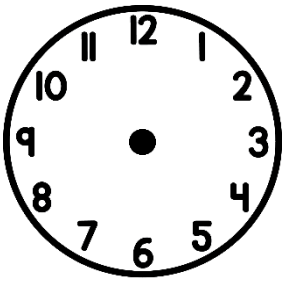

10:00

This was: Easy Just Right Hard
(Circle one)

© Miss Giraffe

Name _____

C

telling time

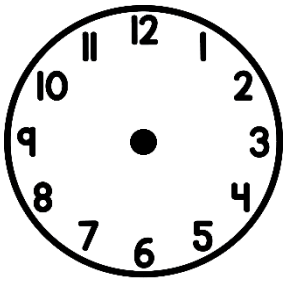

Draw hands on each clock to show the time.

5:00

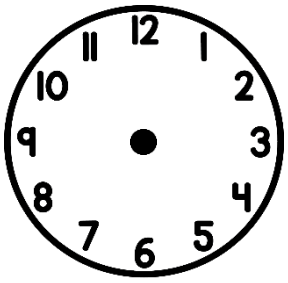

12:30

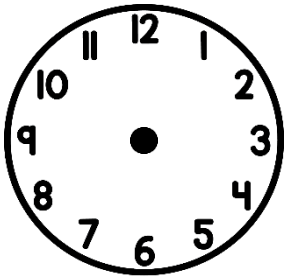

3:00

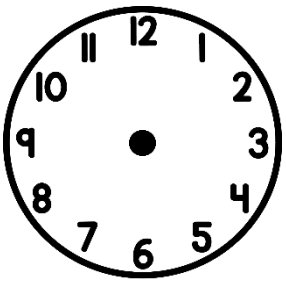

9:00

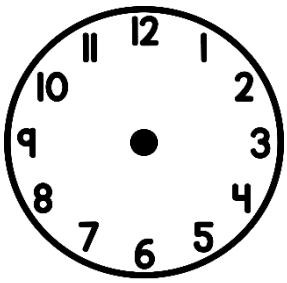

10:30

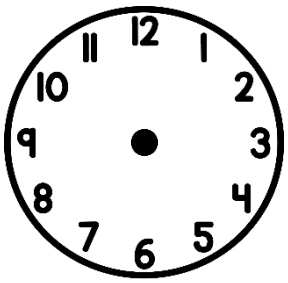

6:30

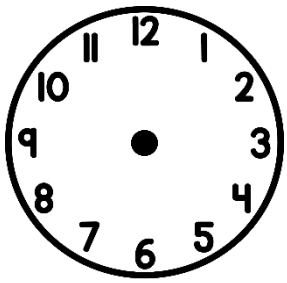

7:00

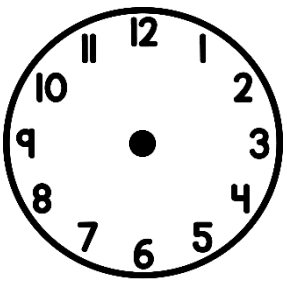

1:00

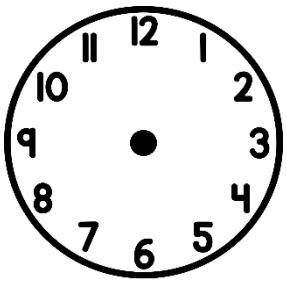

4:30

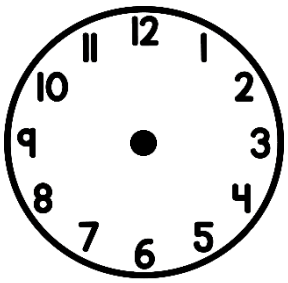

7:30

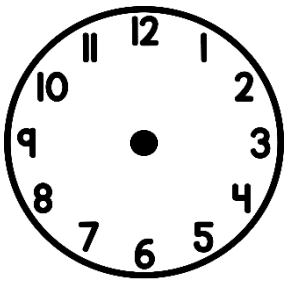

4:00

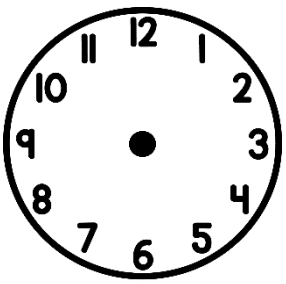

11:30

This was: Easy Just Right Hard
(Circle one)

© Miss Giraffe

Clock Kids

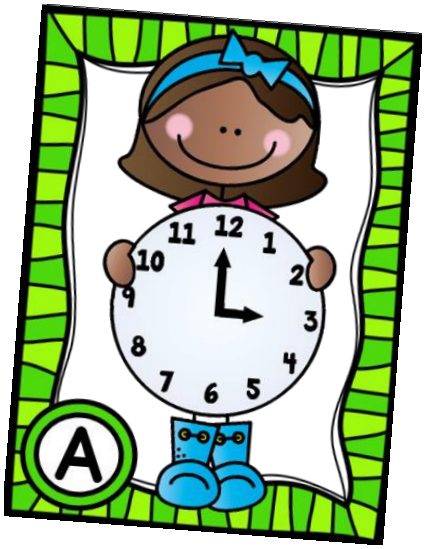

Pick a clock card

Tell what time each kid is holding

Write the time on your recording sheet next to the matching letter.

A.

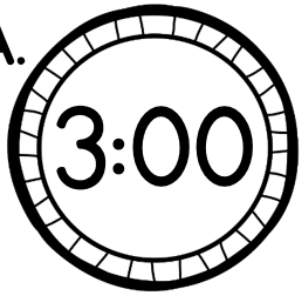

Clock Kids

Teacher Directions:

There are 2 sets of cards: telling time to the hour and telling time to the half hour. Give students cards A-L of either set and have them tell the time and write it on their recording sheet next to the letter that matches their card.

To increase the difficulty, mix the sets. To do this, just take out some of the cards of one set and replace them with cards from the other set with the same letter as the ones you took one. For example, if you start with the telling time to the hour set and take out B, D, F, H, J, L – replace those with B, D, F, H, J, and L from the telling time to the half hour cards.

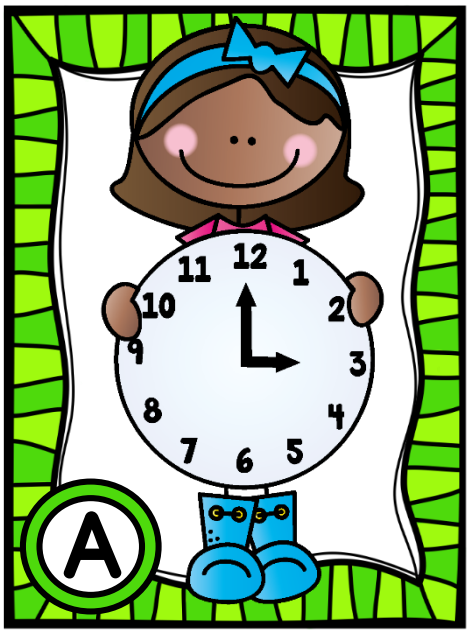
A

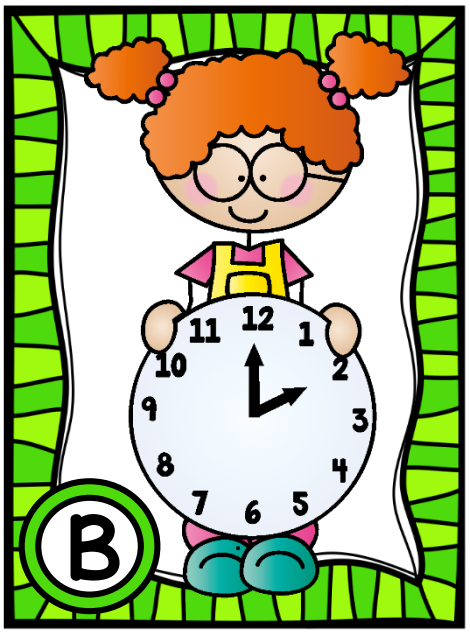
B

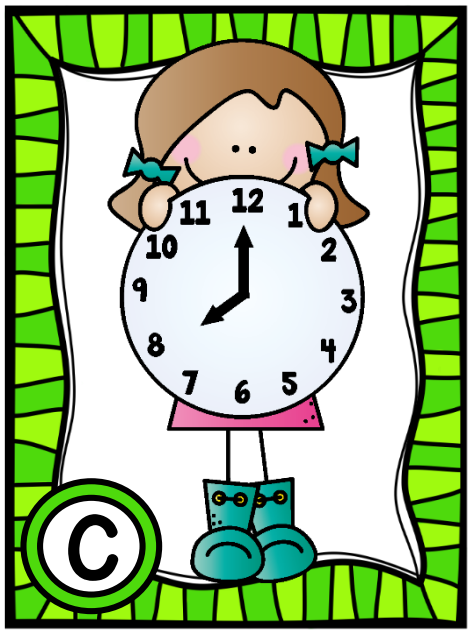
C

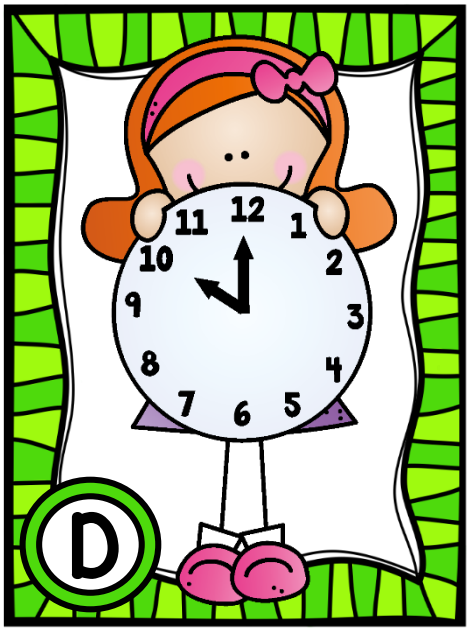
D

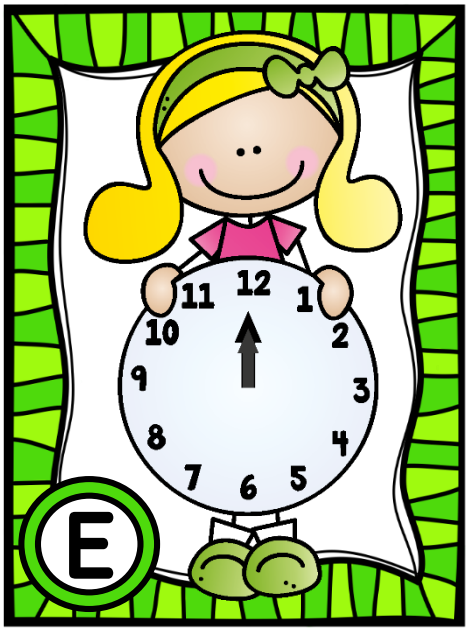
E

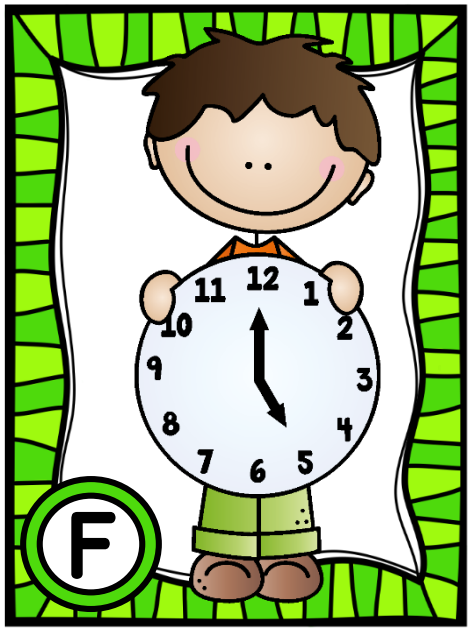
F

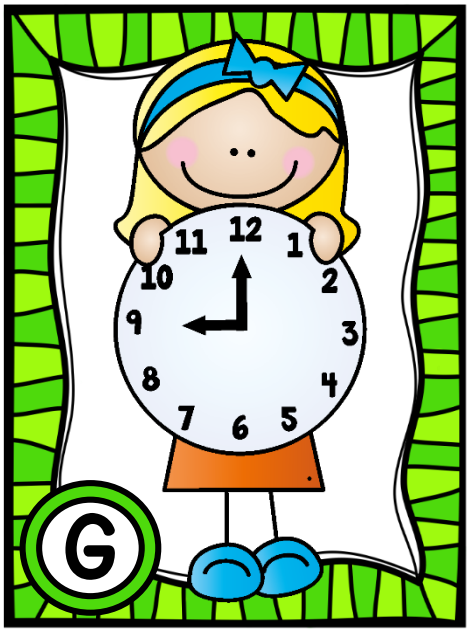
G

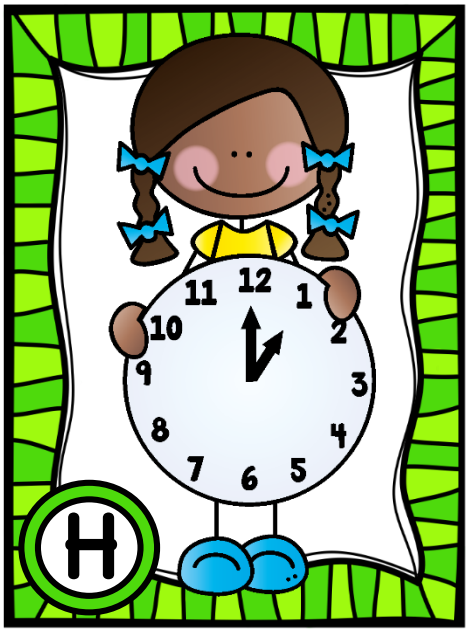
H

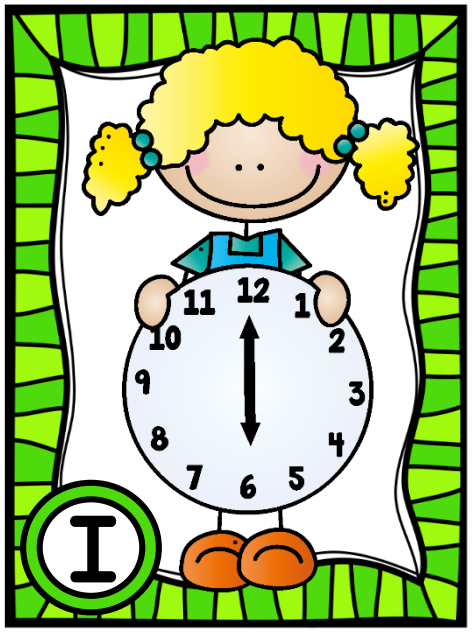
I

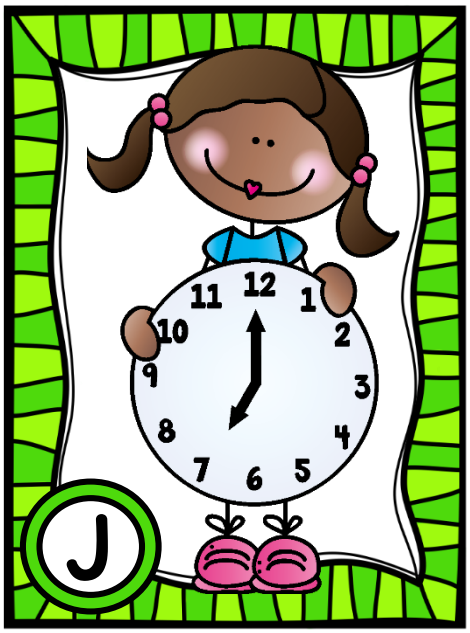
J

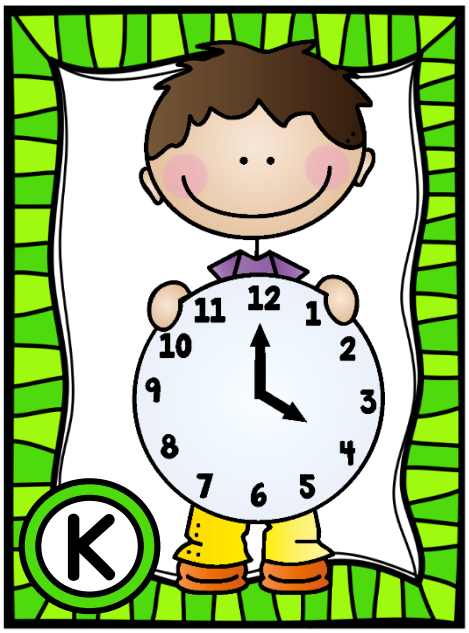
K

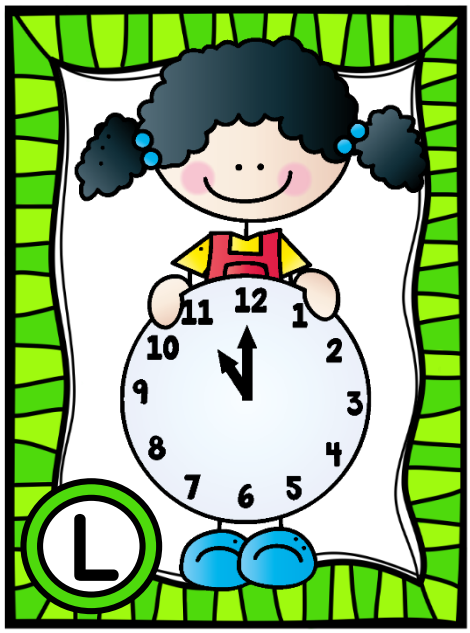
L

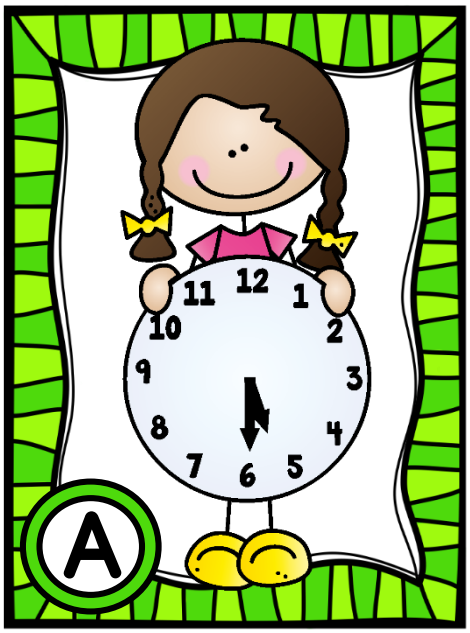
A

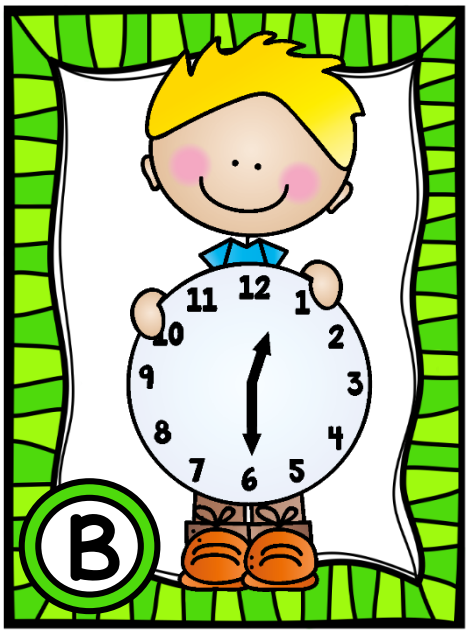
B

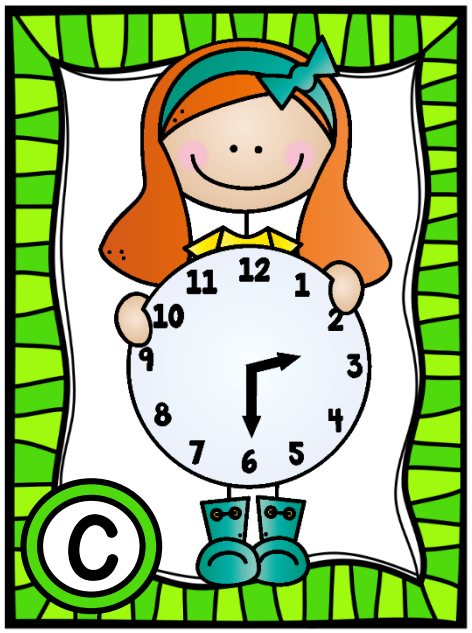
C

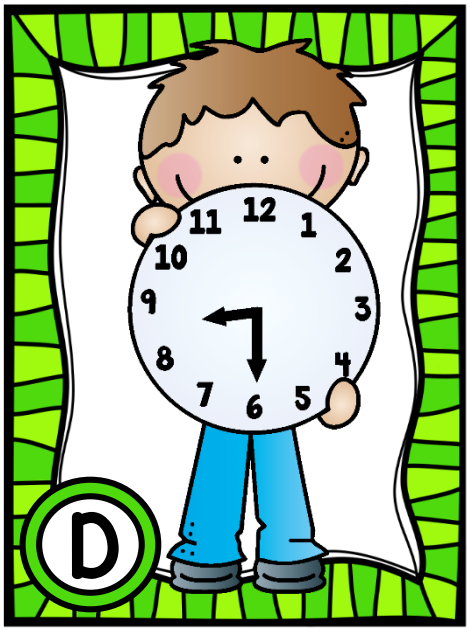
D

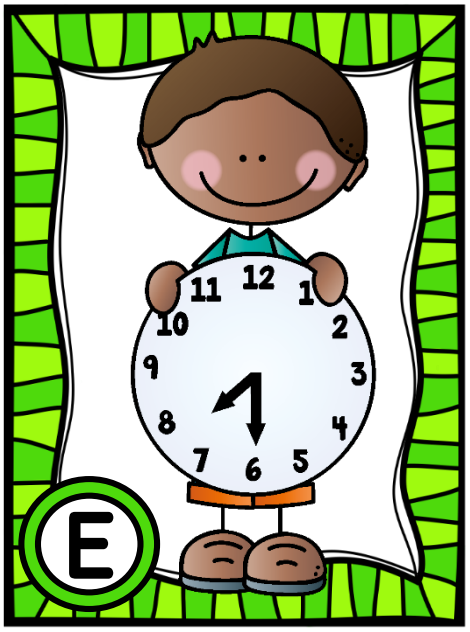
E

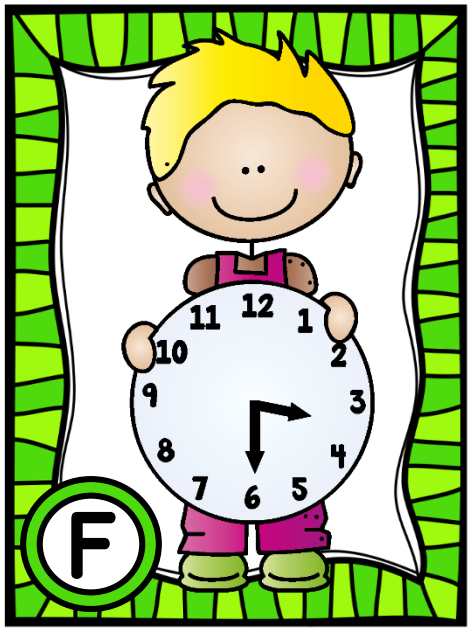
F

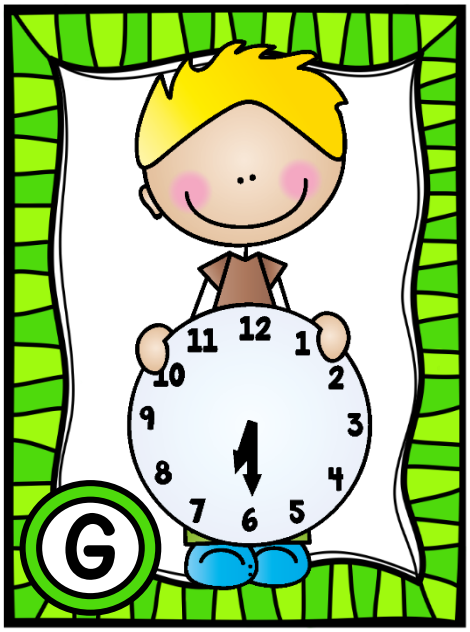
G

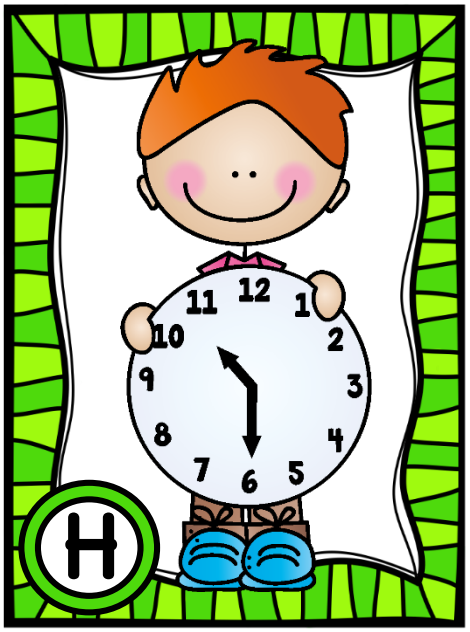
H

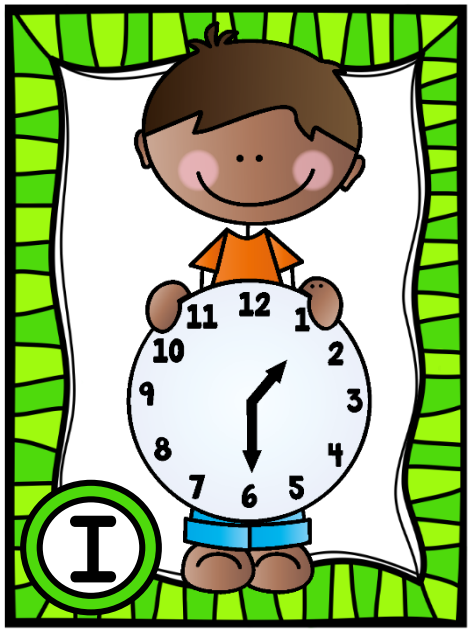
I

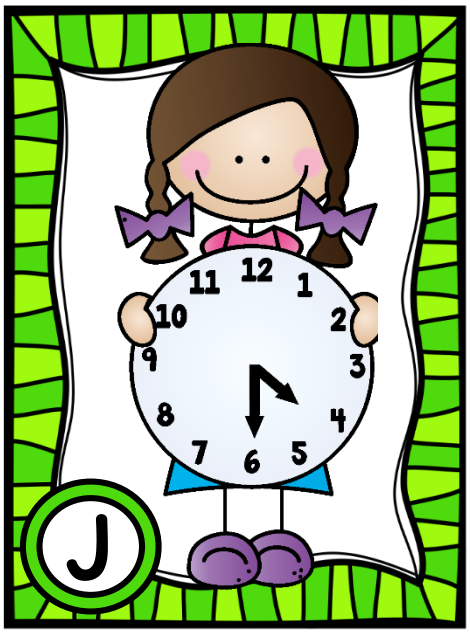
J

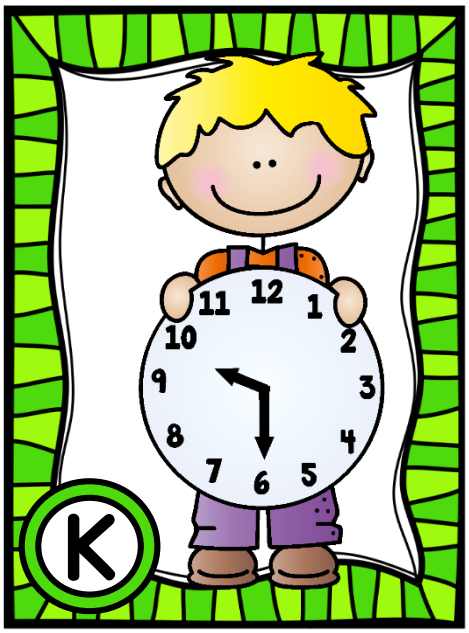
K

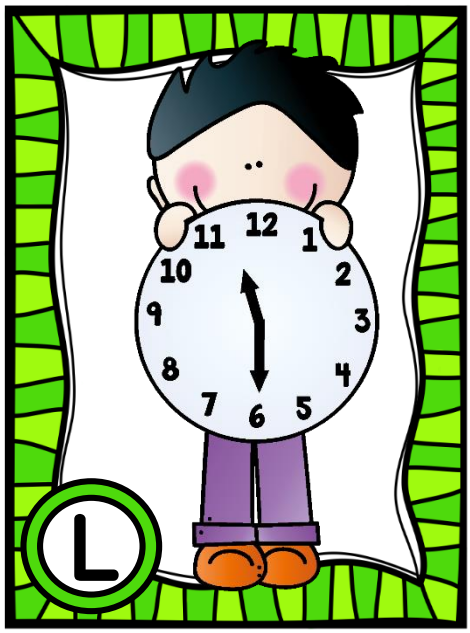
L

Name _____

Telling Time

Write the time for each clock card.

A. 3:00

B.

C.

D.

E.

F.

G.

H.

I.

J.

K.

L.

Name _____

Telling Time

Write the time for each clock card.

A.

B.

C.

D.

E.

F.

G.

H.

I.

J.

K.

L.

© Miss Giraffe

Name _____

I can Tell Time

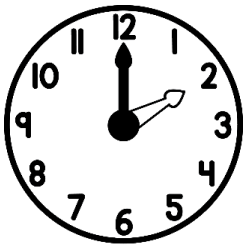

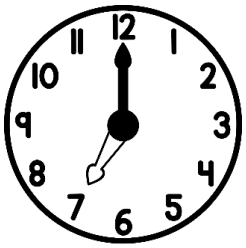

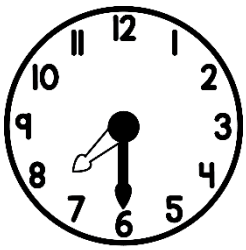

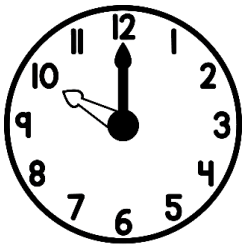

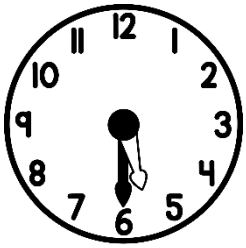

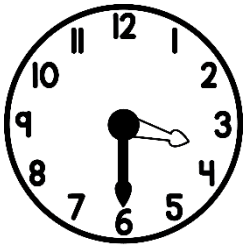

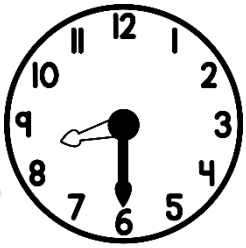

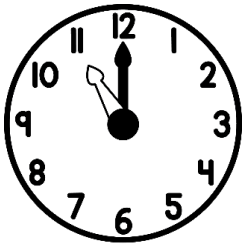

5:30	7:00	8:30	10:00
7:30	3:30	2:00	11:00

© Miss Giraffe

Name _____

I can Tell Time

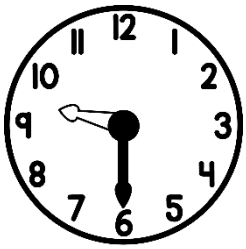

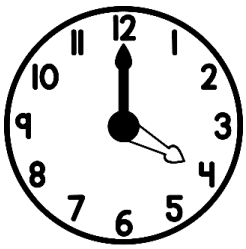

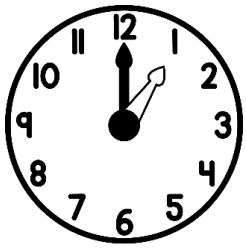

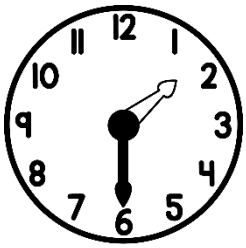

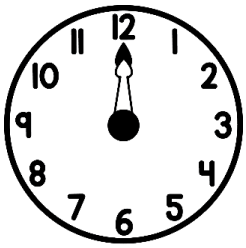

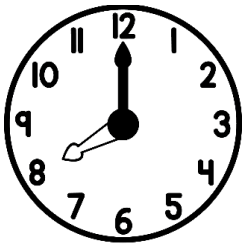

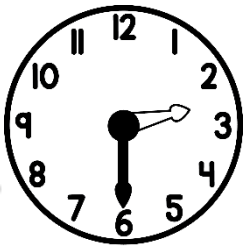

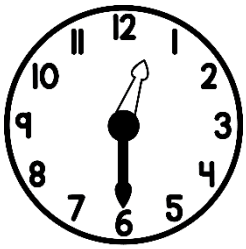

4:00	12:00	2:30	1:00
1:30	8:00	9:30	12:30

Name _____

Telling Time

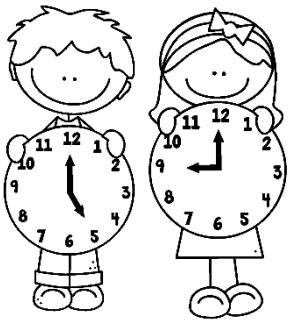

5:00	1:30	8:30	2:00

10:00	11:00	3:30	6:30

© Miss Giraffe

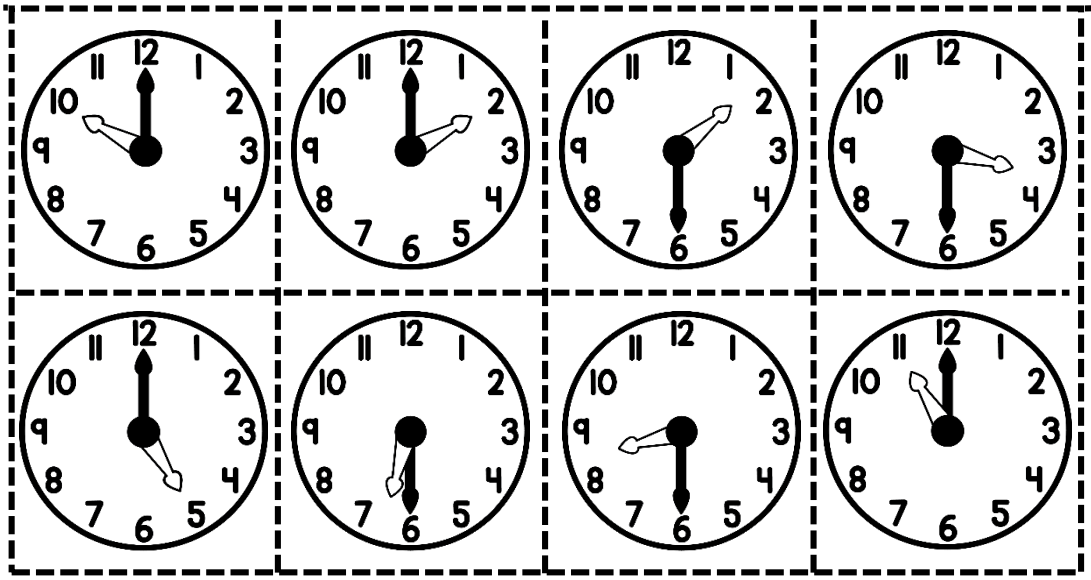

Match the clock to the correct time.

Name _____

Telling Time

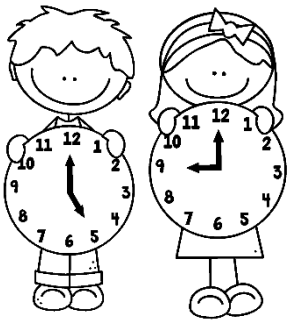

3:00	9:30	6:00	5:30

4:30	8:00	12:30	7:00

© Miss Giraffe

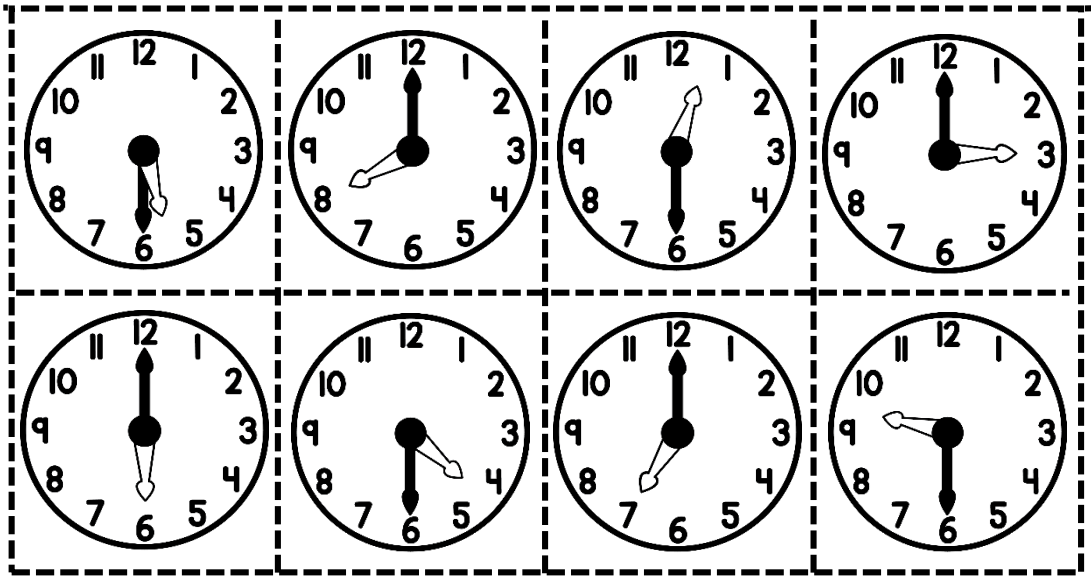

Match the clock to the correct time.

15.4

Concept of Time

I can

put events in chronological order

Students will be able to

put events in chronological order

I can

estimate how long an activity would take

Students will be able to

estimate how long an activity will take in units of time

I can

classify events as a.m. or p.m. activities

Students will be able to

classify events as A.M. or P.m. activities

Name _____

B

concept of time

Circle how long it takes to do each activity.

1. I ride my bike to school.

   1 second 1 hour

2. I wave to a friend.

   1 second 1 hour

3. I sneeze.

   1 second 1 hour

4. I do my homework.

   1 second 1 hour

5. I take a nap.

   1 second 1 hour

6. I slide down the slide.

   1 second 1 hour

This was: Easy Just Right Hard
(Circle one)

© Miss Giraffe

Name _____

A

concept of time

Circle how long it takes to do each activity.

1.

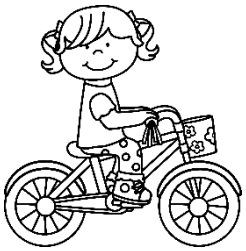

I ride my bike to school.

1 second 1 hour

2.

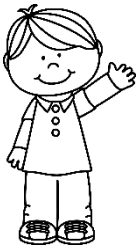

I wave to a friend.

1 second 1 hour

3.

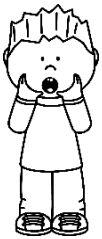

I sneeze.

1 second 1 hour

4.

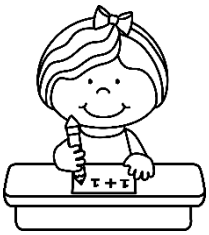

I do my homework.

1 second 1 hour

5.

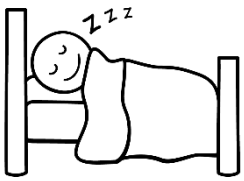

I take a nap.

1 second 1 hour

6.

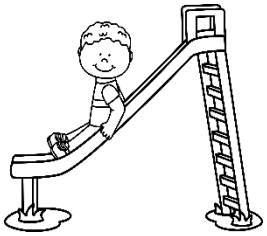

I slide down the slide.

1 second 1 hour

This was: Easy Just Right Hard
(Circle one)

© Miss Giraffe

Name _____

C

concept of time

Circle how long it takes to do each activity.

1. I wash my hands.

   1 minute 30 minutes

2. I watch a T.V. show.

   1 minute 30 minutes

3. I play at recess.

   1 minute 30 minutes

4. I do the dishes.

   1 minute 30 minutes

5. I brush my teeth.

   1 minute 30 minutes

6. I tie my shoes.

   1 minute 30 minutes

This was: Easy Just Right Hard
(Circle one)

© Miss Giraffe

Name _____

B

concept of time

Circle A.M. or P.M. for each activity.

1. I wake up for school.

   A.M. P.M.

2. I put on my pajamas.

   A.M. P.M.

3. I eat dinner.

   A.M. P.M.

4. I eat breakfast.

   A.M. P.M.

5. I look up at the stars.

   A.M. P.M.

6. I do my homework.

   A.M. P.M.

This was: Easy Just Right Hard
(Circle one)

© Miss Giraffe

Name _____

What can you Do in...

one second

Name _____

What can you Do in...

one minute

Name _____

What can you Do in...

five minutes

Name _____

What can you Do in...

thirty minutes

Name _____

What can you Do in...

one hour

It Takes A...

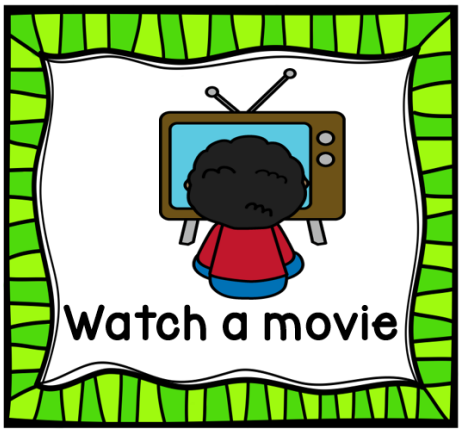

Figure out about how long the activity would take

Look at each activity card:

Write the activity "Watch a Movie" under the right time on your recording sheet

It Takes A...

Teacher Directions:

This center is great for a large pocket chart if you have one.

Have students sort each activity under about how long it will take. Of course they're not exact measurements of how long the activity would take but tell students to sort based on *about* how long they'd take. I recommend acting some actions out as an example before having them do the center independently. For example, act out brushing your teeth for 1 second and say, "Would that clean your teeth?" or explain how an hour is like 2 T.V. shows and ask if they'd brush your teeth that loooong? Act a little silly! They'll love it!

I recommend having students sort 2 periods of time (minute vs. hour) at a time but you can throw all 3 at the same time as well for more of a challenge. I included a recording sheet for all possibilities. Have students simply write the activities under the correct column or even make up their own!

1 Hour

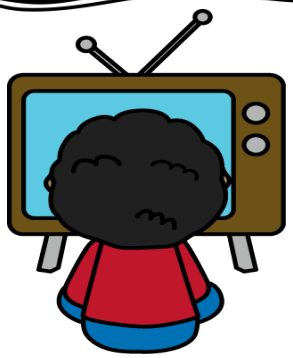

Watch a movie

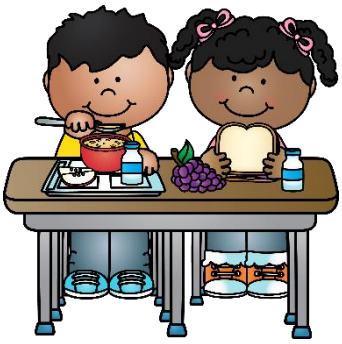

Eat a meal

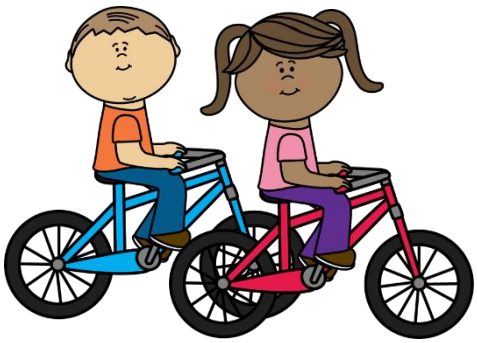

Go on a bike ride

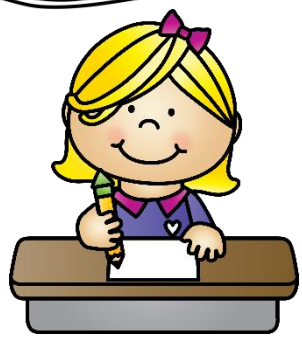

Do homework

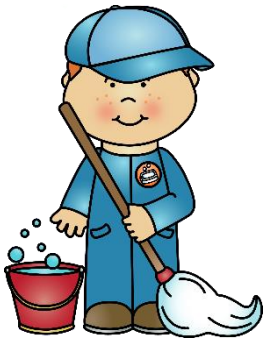

Mop the floor

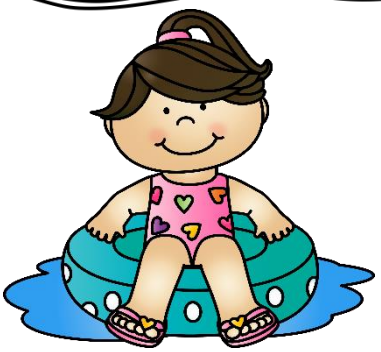

Go swimming

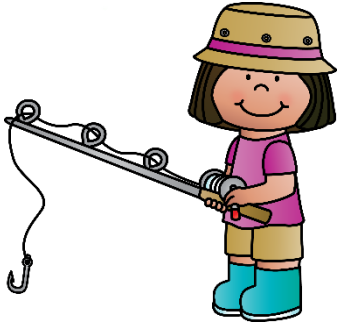

Go fishing

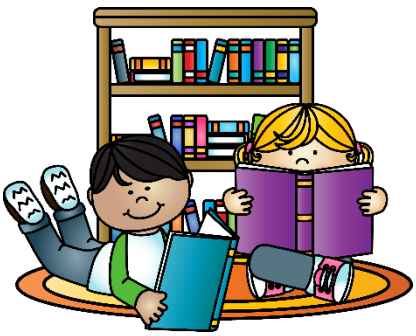

Go to a library

1 Minute

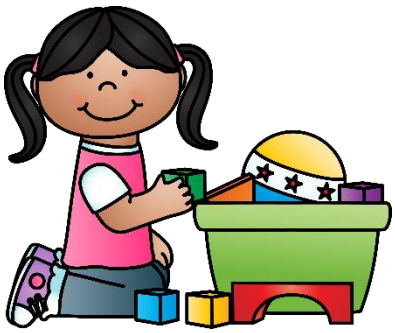

Clean up toys

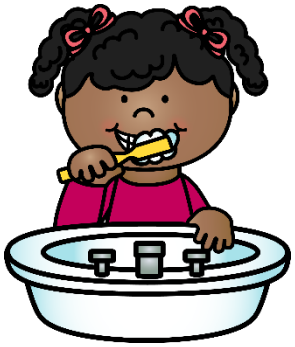

Brush teeth

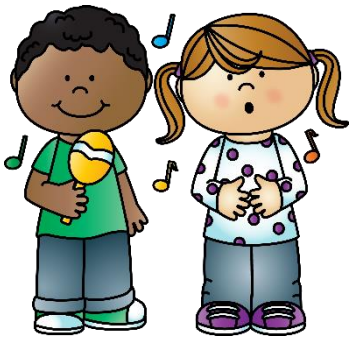

Sing a song

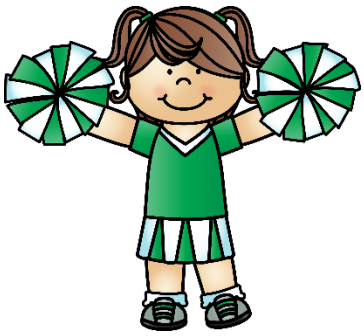

Do a cheer

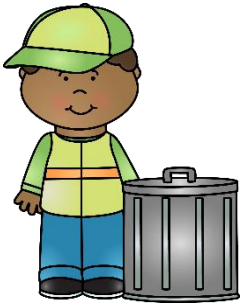

Take out the trash

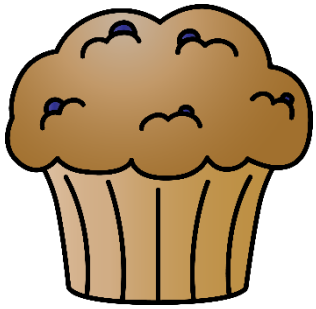

Eat a muffin

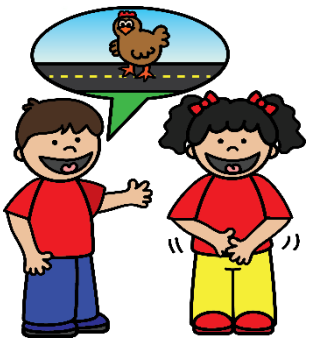

Tell a joke

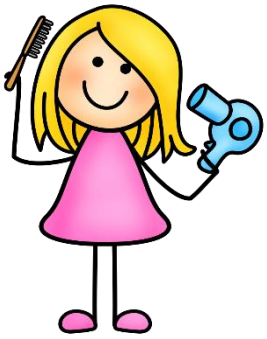

Brush hair

1 Second

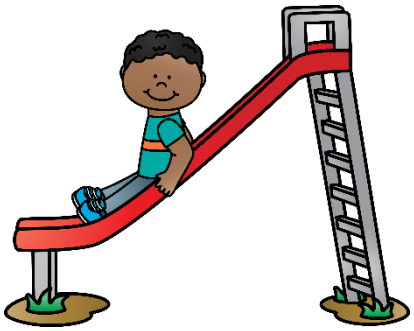

Slide down

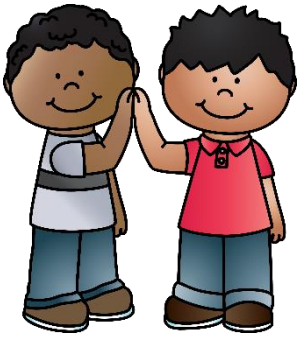

High five

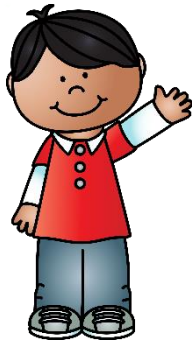

Wave hello

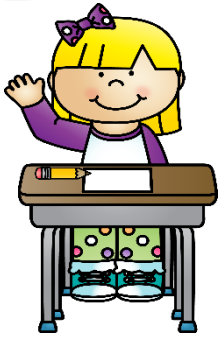

Raise hand

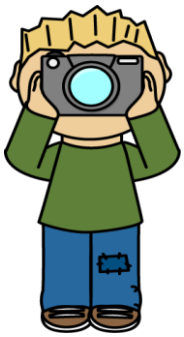

Take a picture

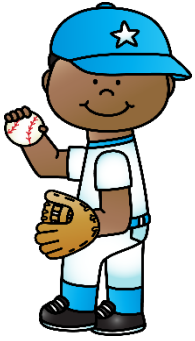

Throw a ball

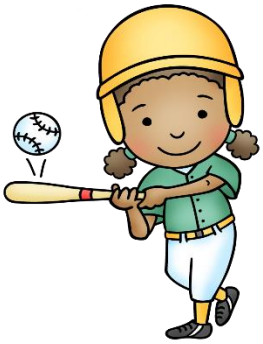

Hit a ball

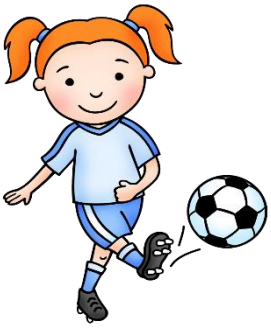

Kick a ball

Name _____

It Takes a...

Sort and write the activities by how long they take.

Second	Minute	Hour

Name _____

It Takes a...

Sort and write the activities by how long they take.

Second	Hour

Name _____

It Takes a...

Sort and write the activities by how long they take.

Minute	Hour

Name _____

It Takes a...

Sort and write the activities by how long they take.

Minute	Second

A.M. or P.M.

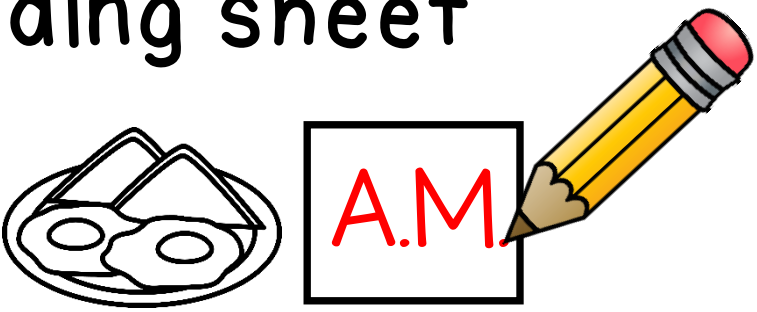

Look at each activity

Figure out if it is something you would usually do in the A.M. (morning) or P.M. (night)

Write A.M. or P.M. next to each picture on your recording sheet

A.M. or P.M.

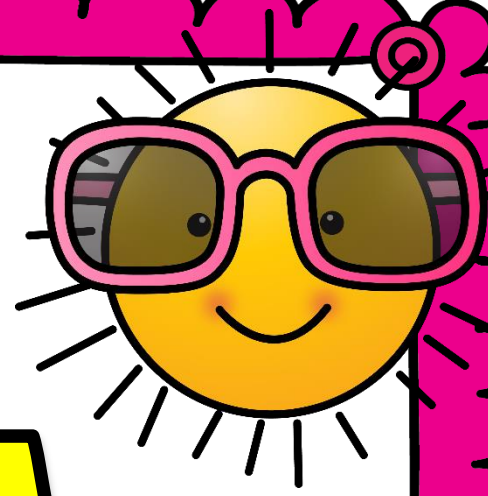

Teacher Directions:

Have students sort the activities under the correct mat (A.M. or P.M.) based on what time of day that activity is usually done.

After they sort their cards, have them match the picture on the card to the black/white version on their recording sheet and write whether they had sorted it under the A.M. mat or P.M. mat in the box next to the picture by writing "A.M." or "P.M." in the box. They can color when they're all done!

A.M.

P.M.

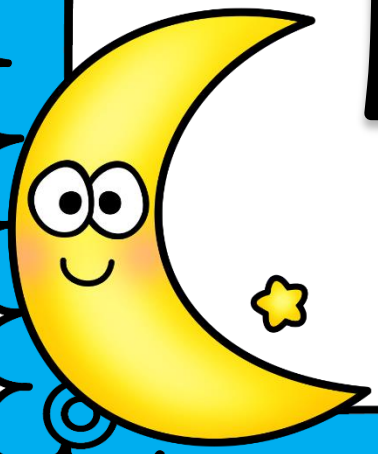

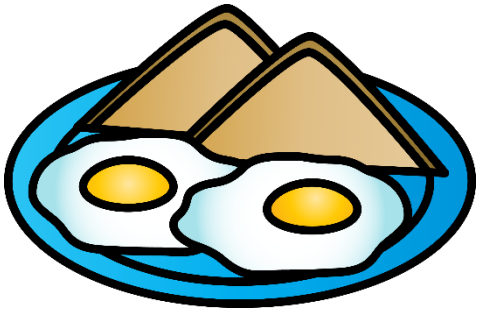

Eat breakfast

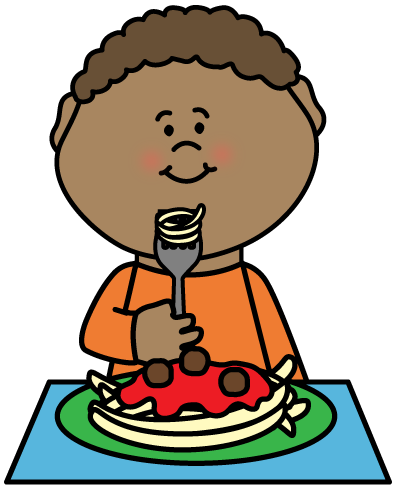

Eat dinner

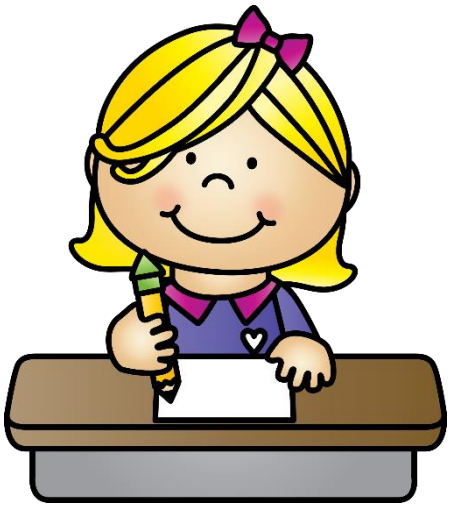

Do homework

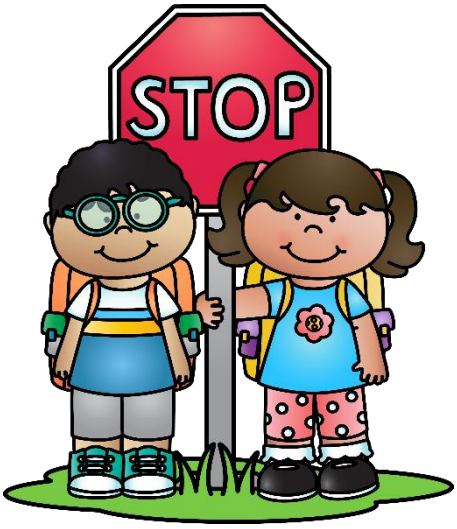

Go to school

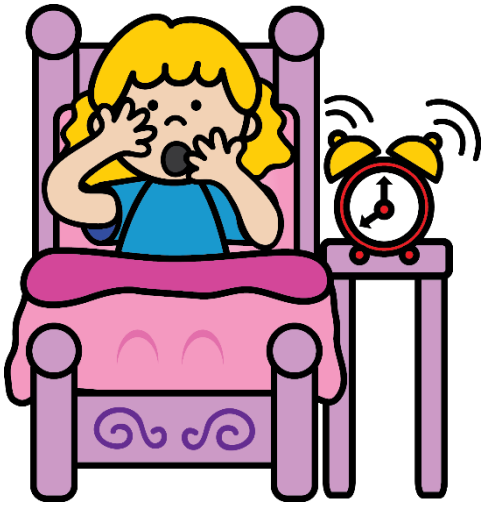

Wake up for school

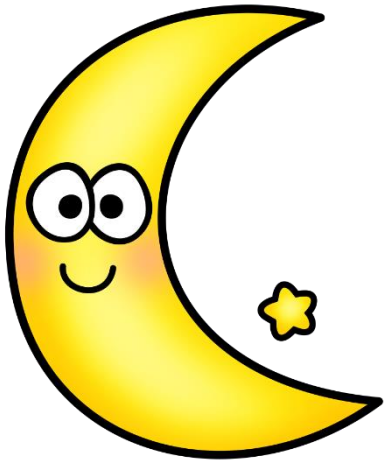

Look at the moon

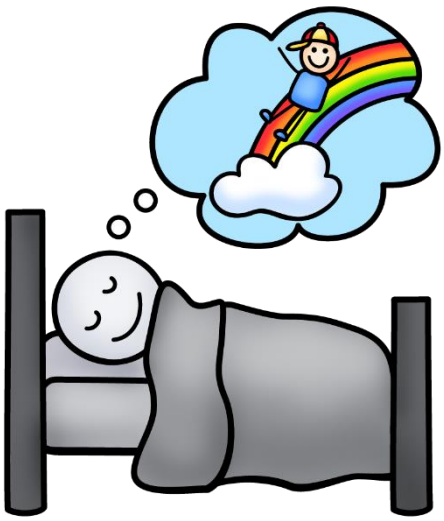

Have a dream

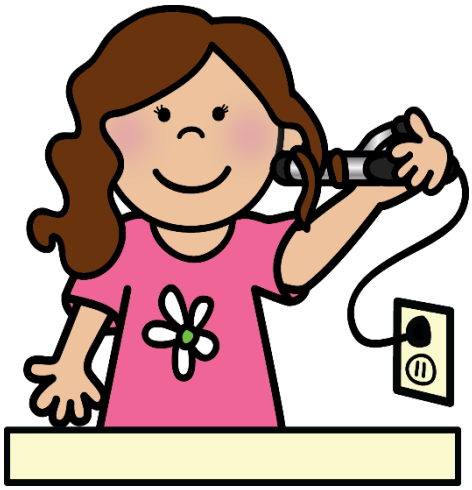

Get ready for school

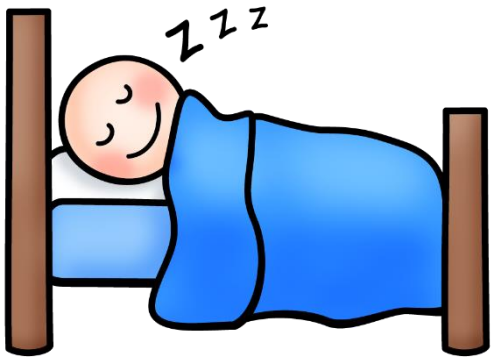

Go to bed

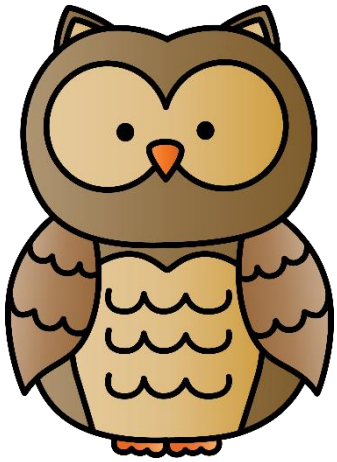

See an owl

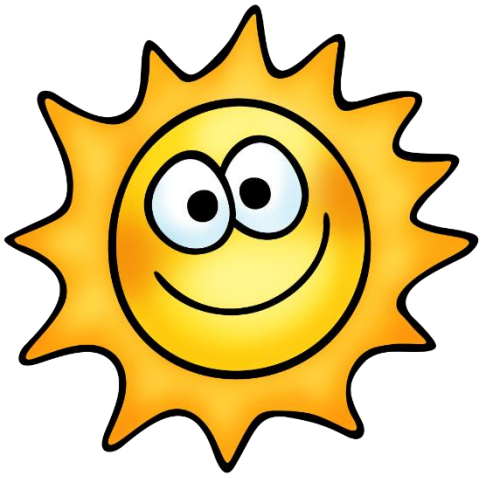

See the sun

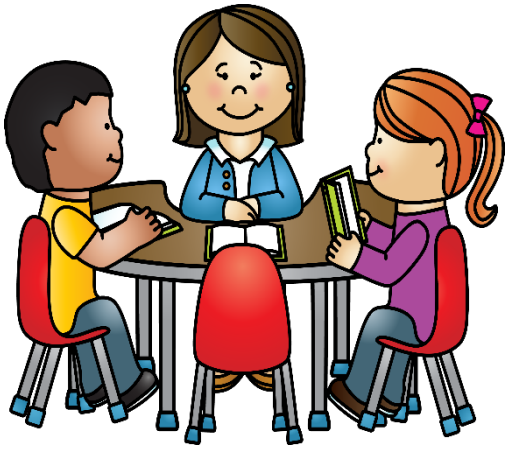

Read with teacher

Name _____

AM or PM?

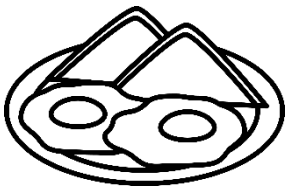

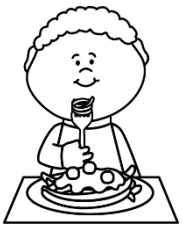

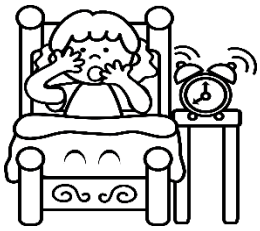

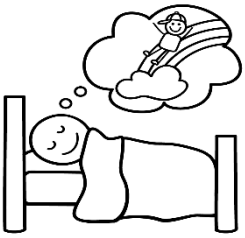

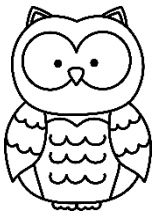

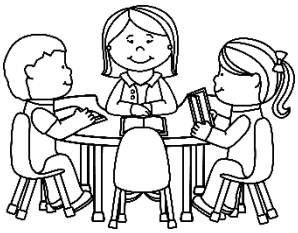

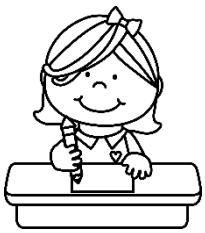

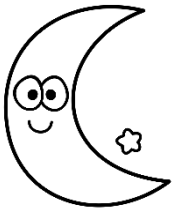

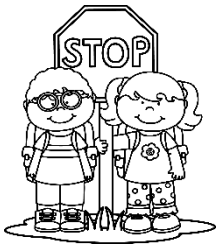

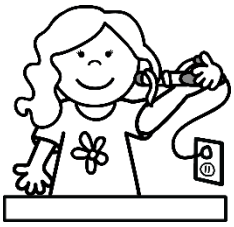

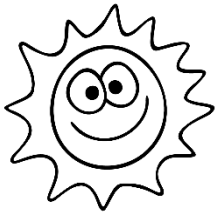

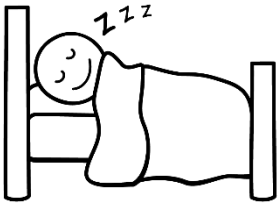

Write A.M. or P.M. in the box for each activity.

My Day as a Zookeeper

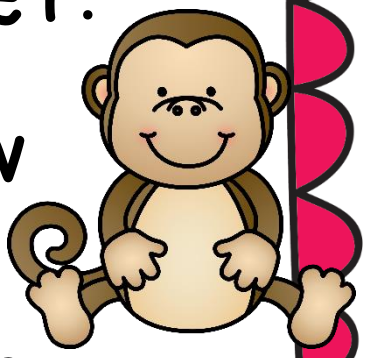

You are a zookeeper for the day!

Put your work schedule cards in order

Copy your schedule onto your recording sheet.

Make sure you draw and write the time next to what you're doing!

My Day as a Zookeeper

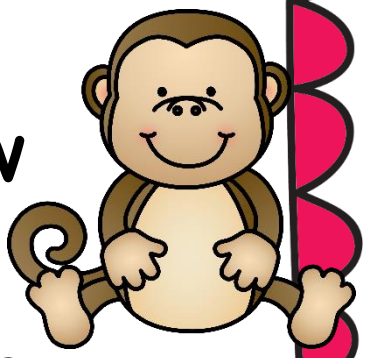

You are a zookeeper for the day!

Put your work schedule cards in order

Copy your schedule into your book.

Make sure you draw and write the time next to what you're doing!

My Day as a Zookeeper

Teacher Directions:

Have students put the schedule cards in time order to map out their day as a zookeeper.

There are a few options for how students can show their work/understanding after sorting:
*Students copy their schedule onto the "My Zookeeper Schedule" sheet (make sure you copy it double sided for each student so they can fit their entire schedule on it)
*Students make a cute little book to describe their day. They write the time they do the activity, draw it on the clock in the corner, and color the picture that shows the activity. There is also a 2nd book option where they draw their own picture instead of color in the pre-made one.

I recommend doing both activities for extra practice and because they are fun!

I also included a worksheet for students who finish early or need a challenge to complete when they are done with their books.

MY Zookeeper SCHEDULE

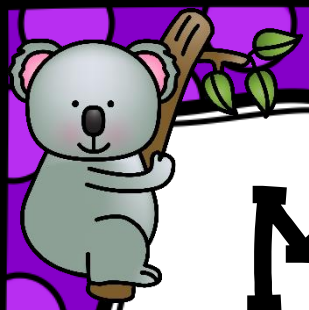

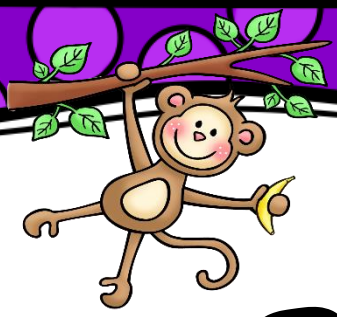

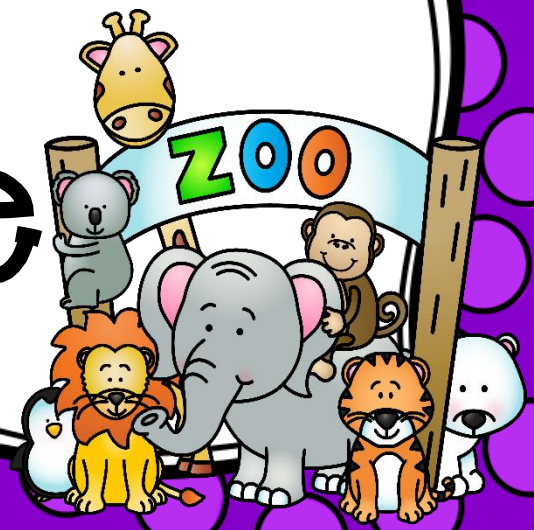

8:30 A.M.

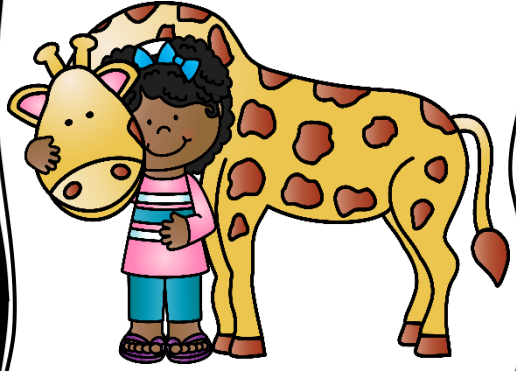

Feed the giraffes

10:30 A.M.

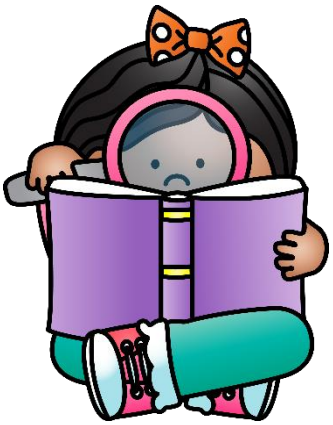

Study about the animals

8:00 A.M.

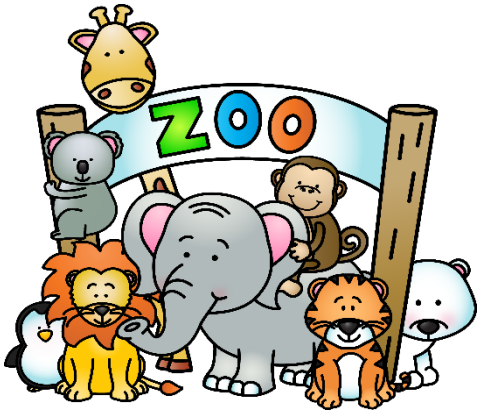

The zoo opens

1:30 P.M.

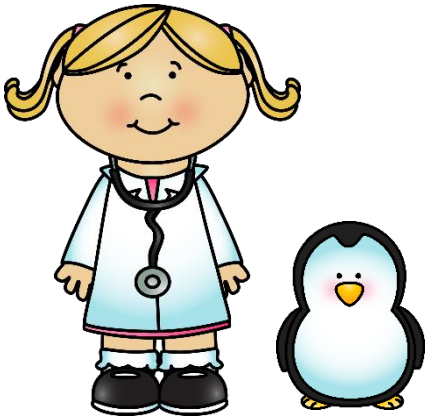

Help a sick penguin

3:30 P.M.

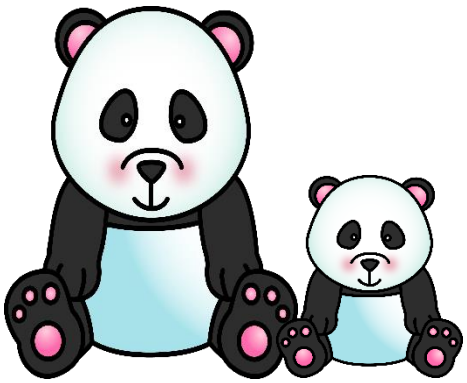

Observe the baby panda

4:00 P.M.

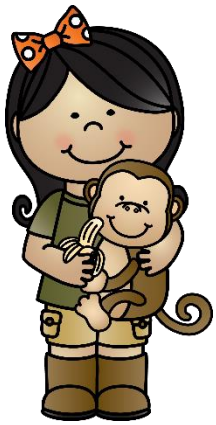

Feed the monkeys

12:00 P.M.

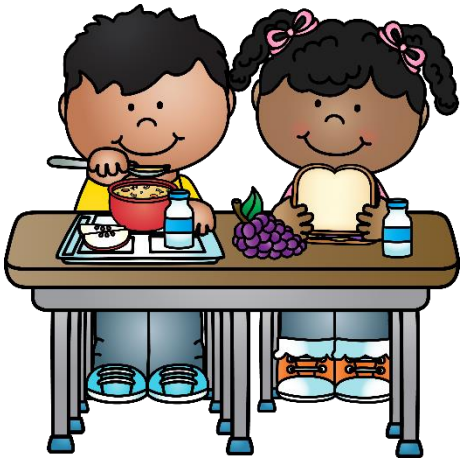

Eat lunch

1:00 P.M.

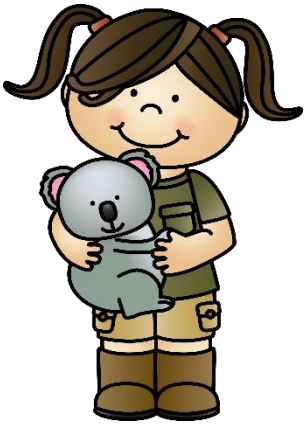

Play with baby koalas

9:00 A.M.

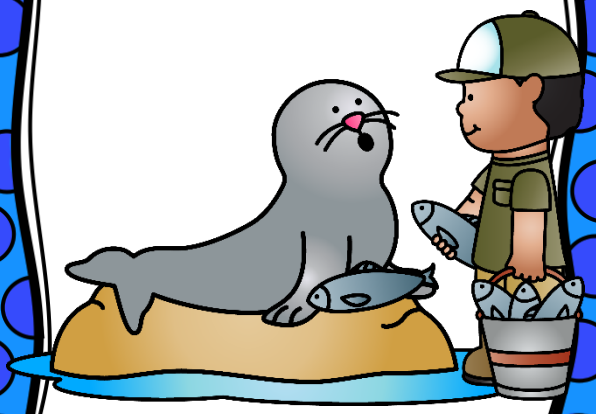

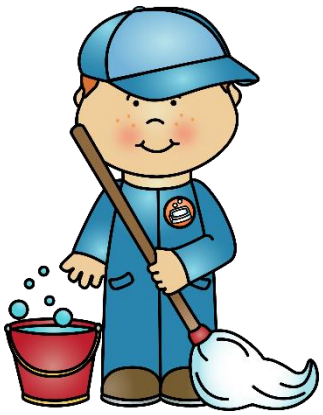

Feed the seals

2:00 P.M.

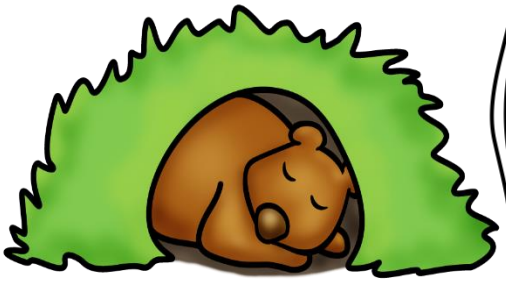

Clean up after the animals

5:00 P.M.

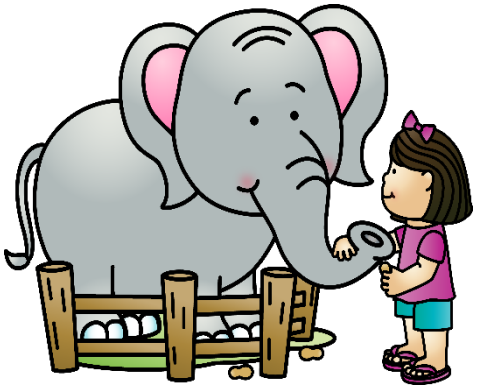

The zoo closes

10:00 A.M.

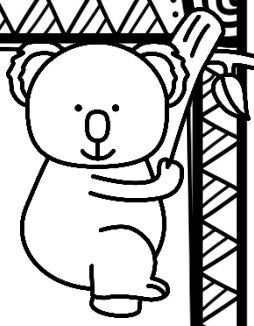

Feed the elephants

Name _____

MY Zookeeper SCHEDULE

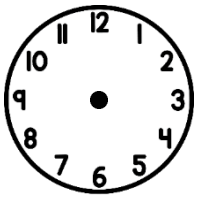

: _____

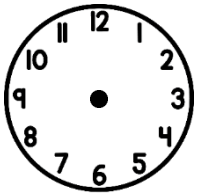

: _____

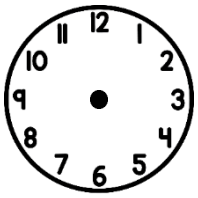

: _____

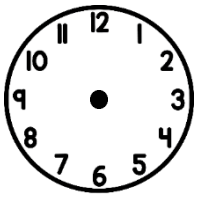

: _____

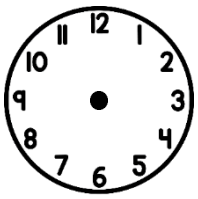

: _____

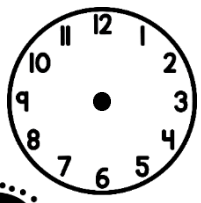

: _____

Name _____

MY ZOOKEEPING SCHEDULE

MY SCHEDULE

8:00 A.M.
The zoo opens
8:30 A.M.
Feed the giraffes
9:00 A.M.
Feed the seals
10:00 A.M.
Feed the elephants
10:30 A.M.
Study about the animals
12:00 P.M.
Eat lunch
1:00 P.M.
Play with baby koalas
1:30 P.M.
Help a sick penguin
2:00 P.M.
Clean up after the animals
3:30 P.M.
Observe the baby panda
4:00 P.M.
Feed the monkeys
5:00 P.M.
The zoo closes

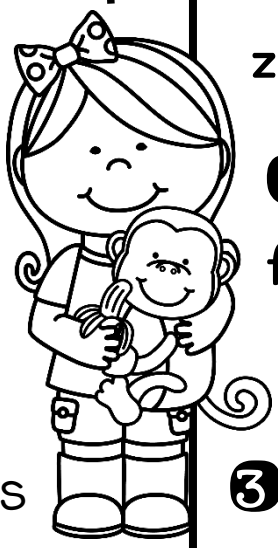

❶ What time does the zoo open? _____

❷ What animal do you feed before the seals?

_____

❸ What time do you eat lunch? _____

❹ When do you feed the monkeys? (Circle one)

Morning Afternoon

❺ When do you feed the giraffes? (Circle one)

Morning Afternoon

❻ What time do you help the sick penguin?

_____

_____ 's

Day as a

Zookeeper

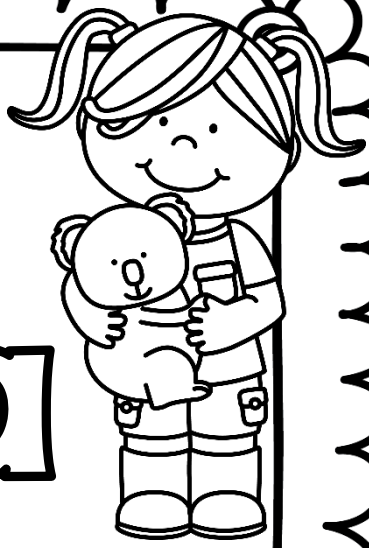

_____ 's

Day as a

Zookeeper

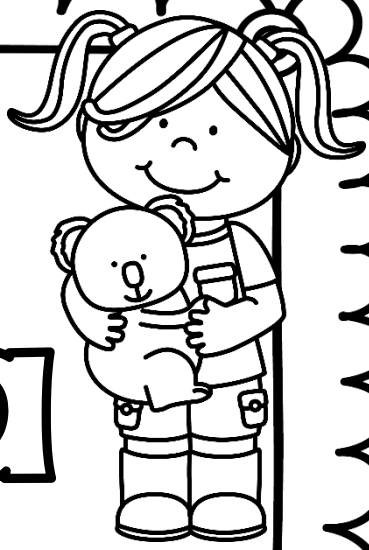

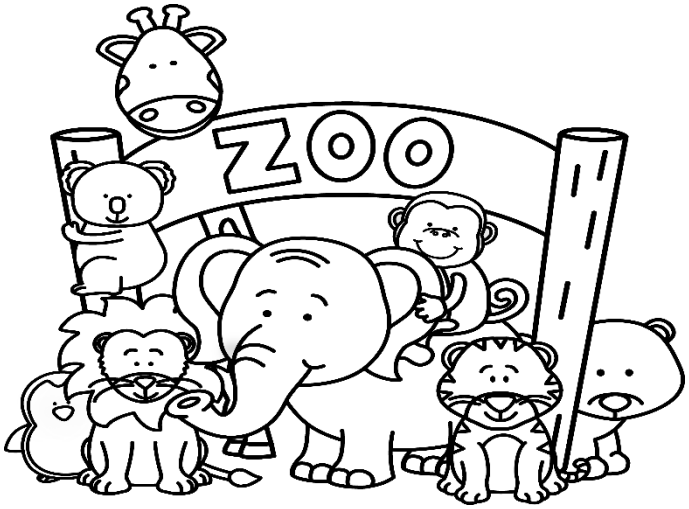

At _____, the zoo opens.

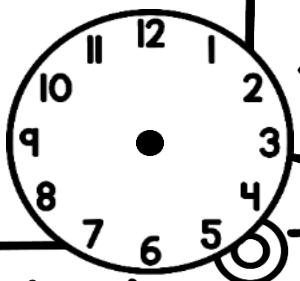

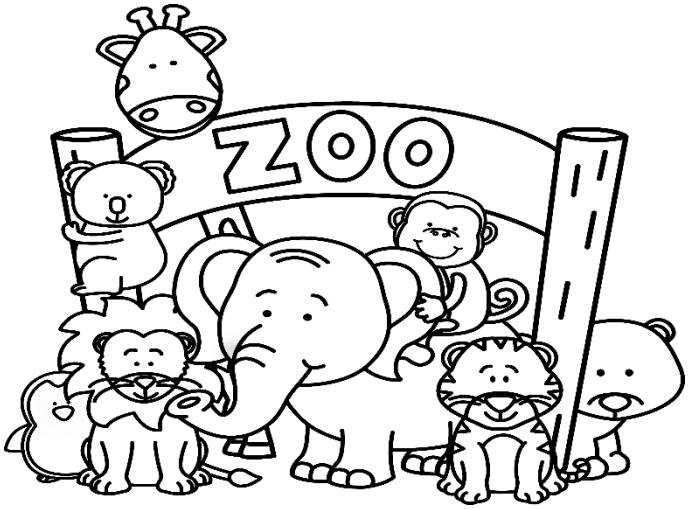

At _____, the zoo opens.

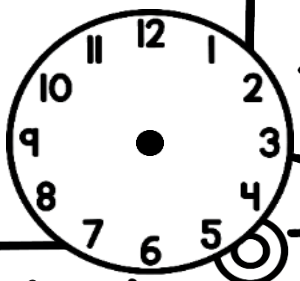

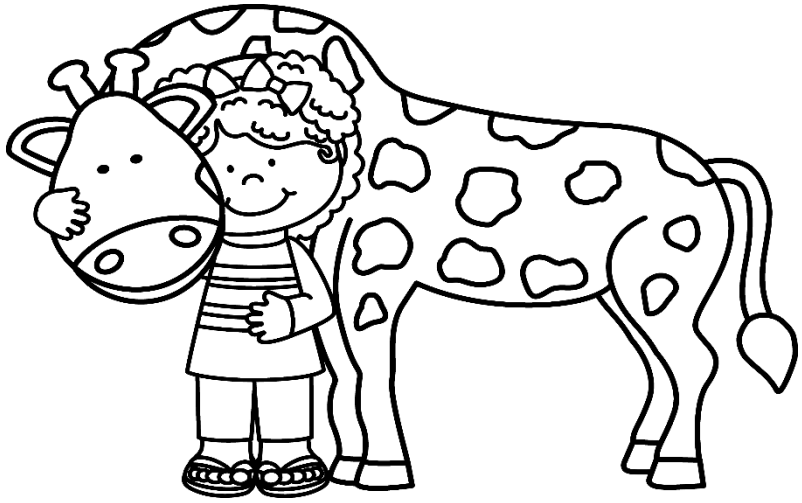

At _____, I feed the giraffes.

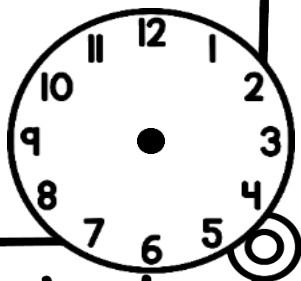

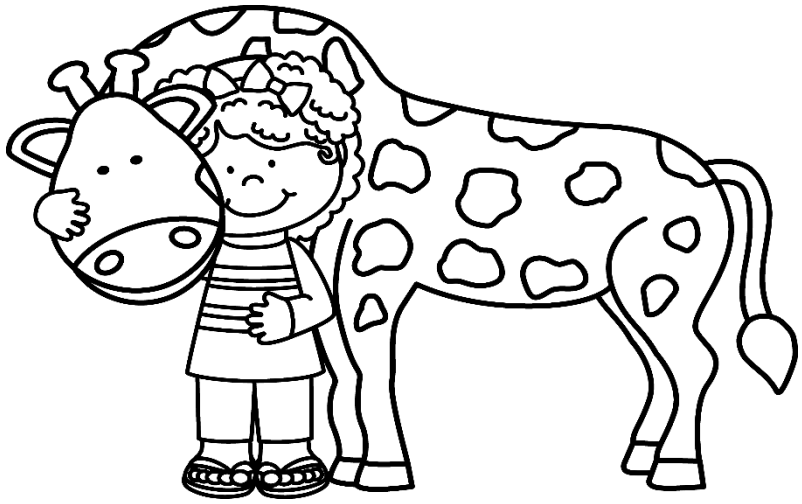

At _____, I feed the giraffes.

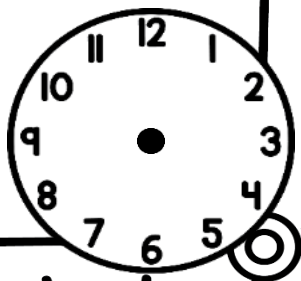

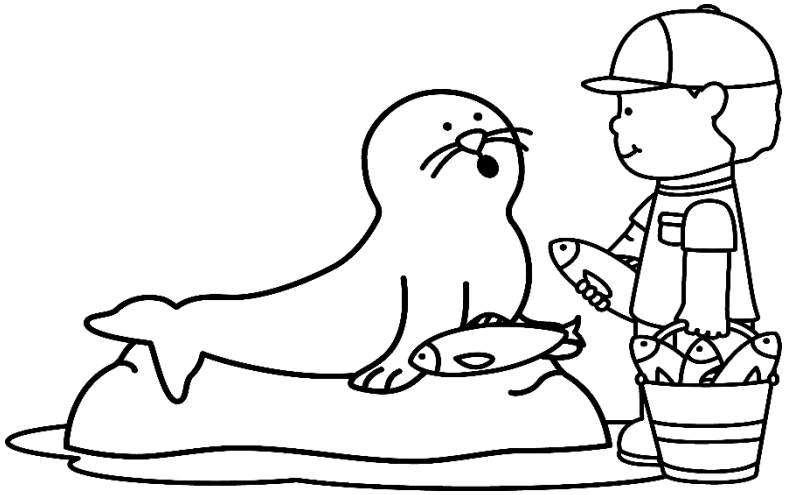

At _____, I feed the seals.

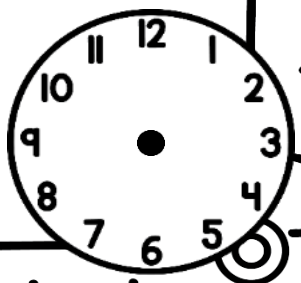

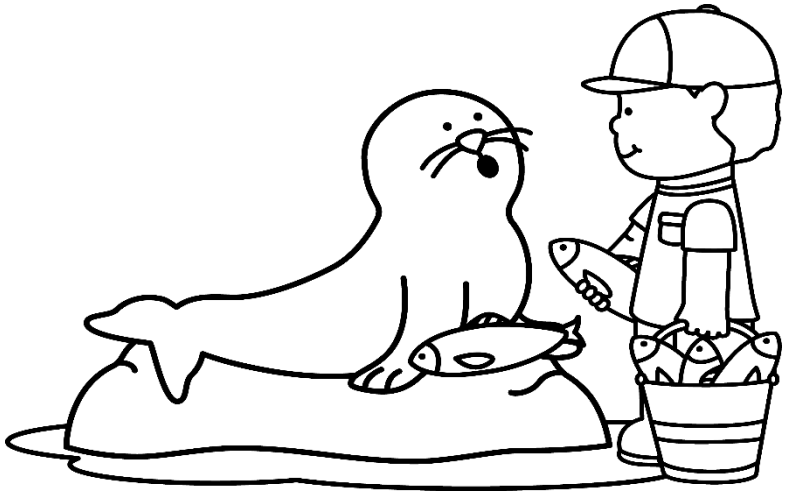

At _____, I feed the seals.

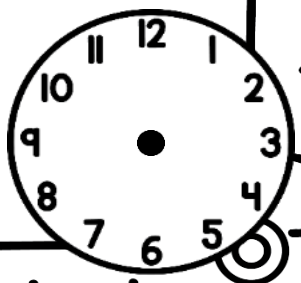

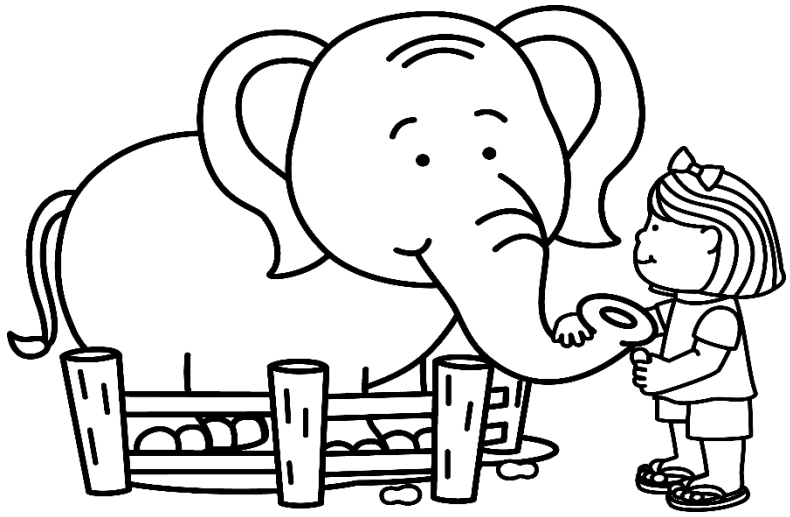

At _____, I feed the elephants.

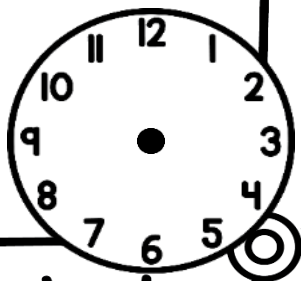

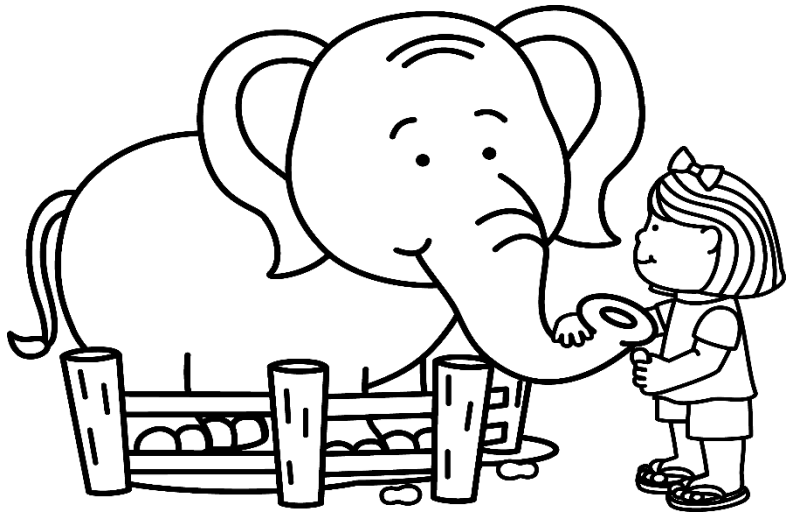

At _____, I feed the elephants.

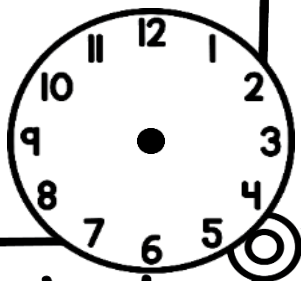

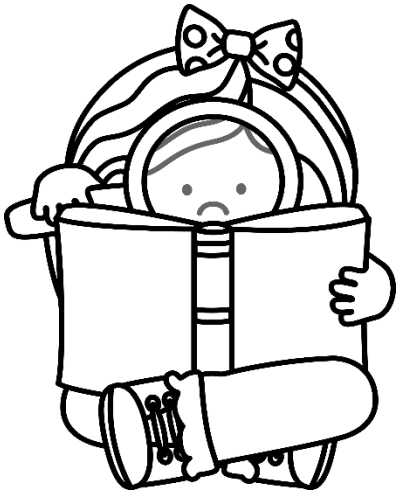

At _____, I study about the animals.

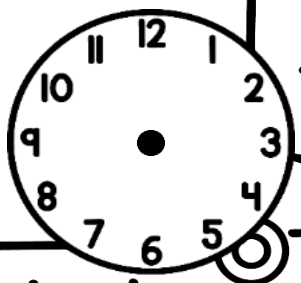

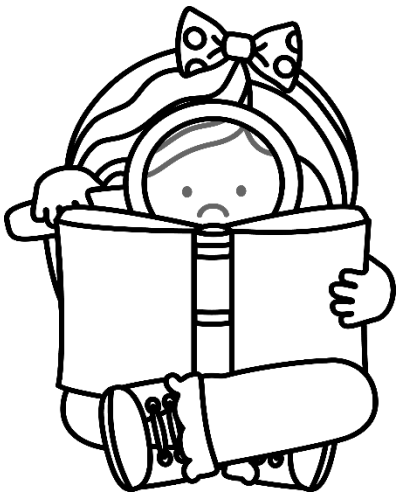

At _____, I study about the animals.

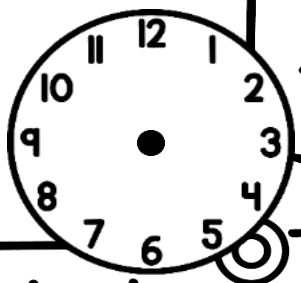

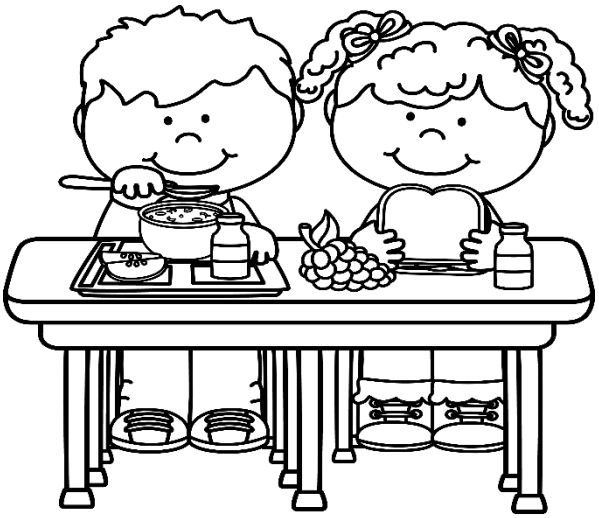

At _____, I eat my lunch.

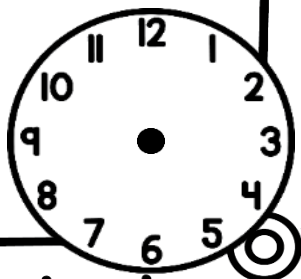

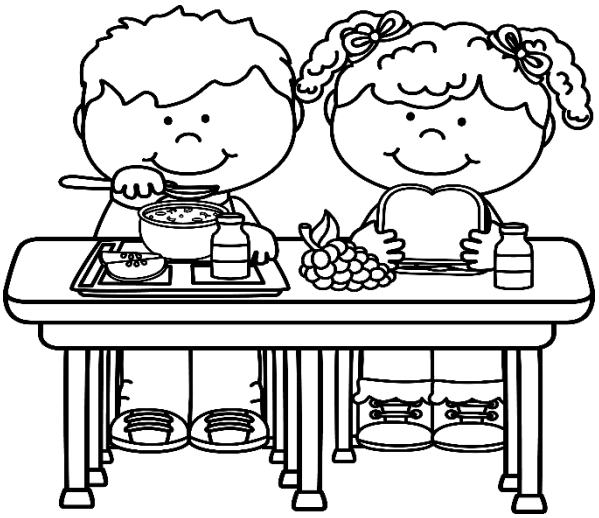

At _____, I eat my lunch.

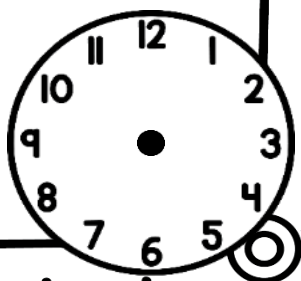

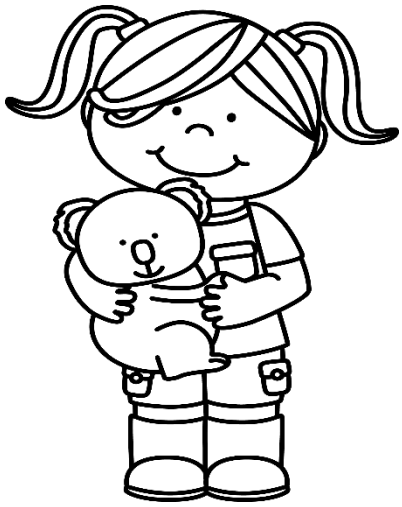

At _____, I play with baby koalas.

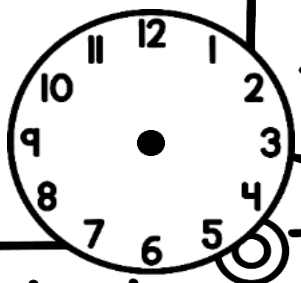

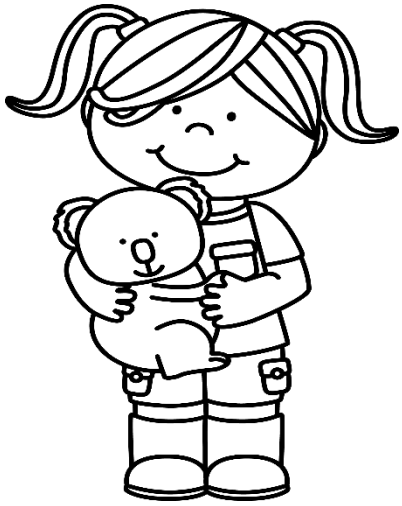

At _____, I play with baby koalas.

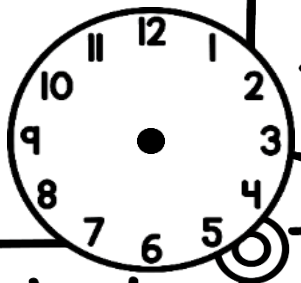

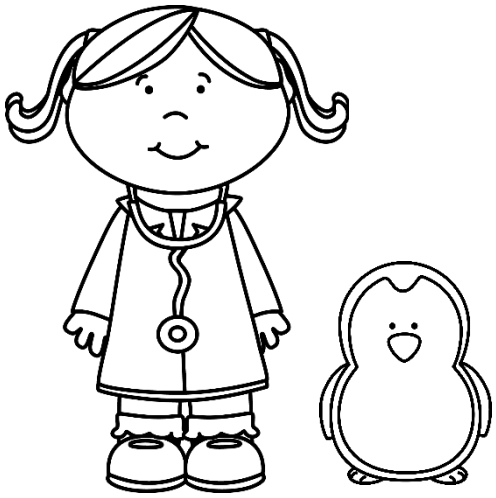

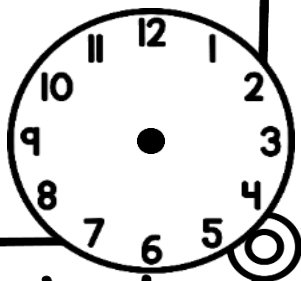

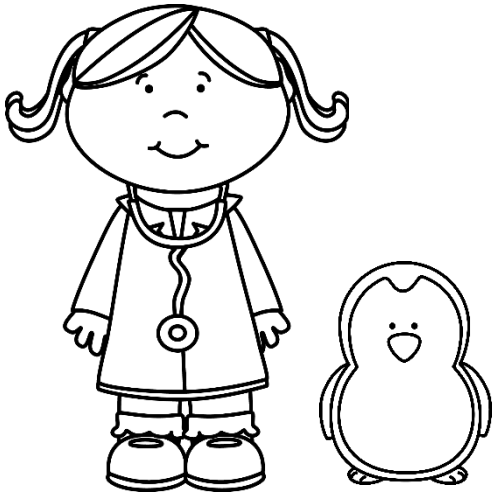

At _____, I help
a sick penguin.

At _____, I help
a sick penguin.

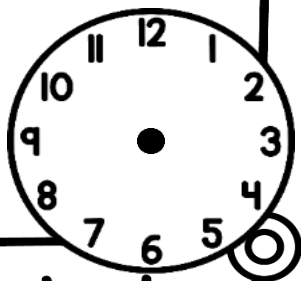

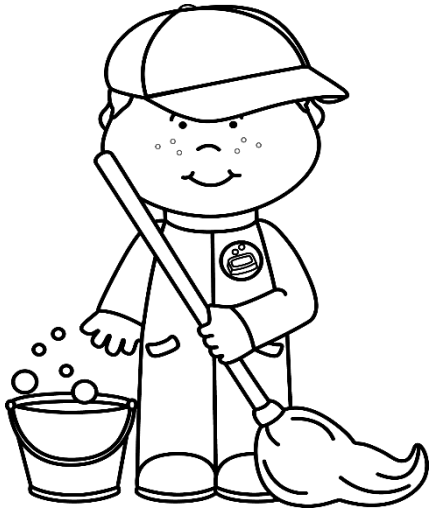

At _____, I clean up after the animals.

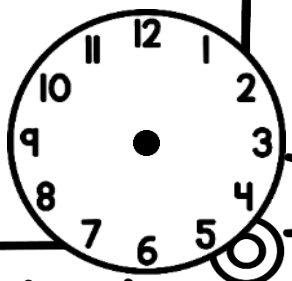

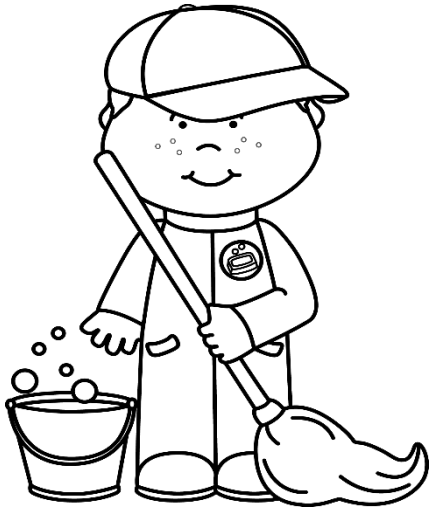

At _____, I clean up after the animals.

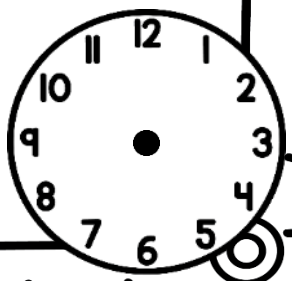

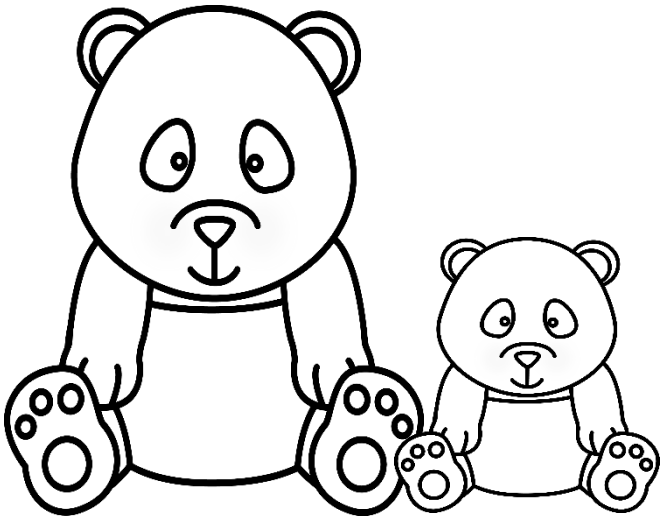

At _____, I observe the baby panda.

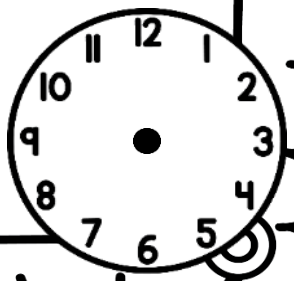

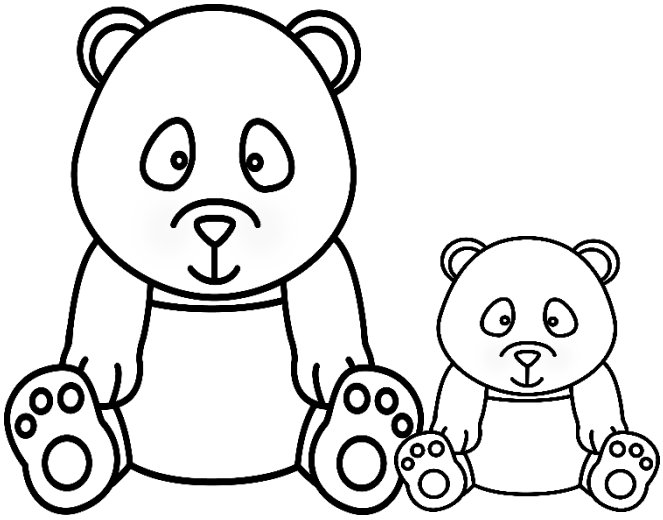

At _____, I observe the baby panda.

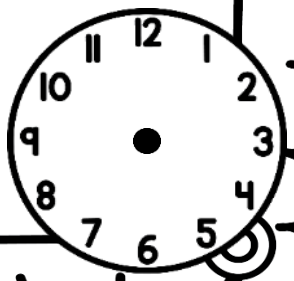

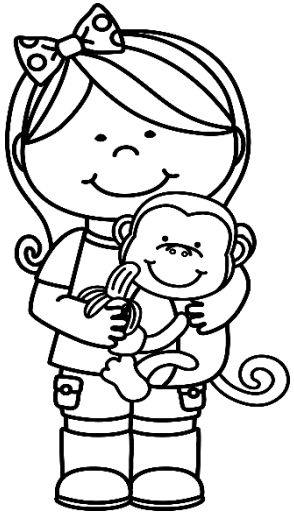

At _____, I feed the monkeys.

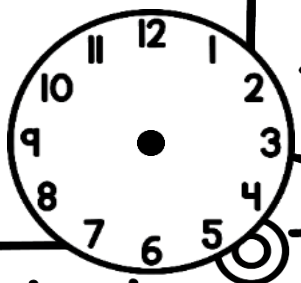

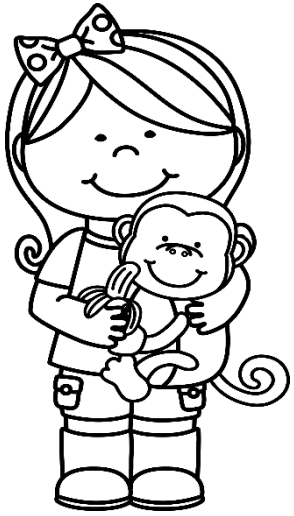

At _____, I feed the monkeys.

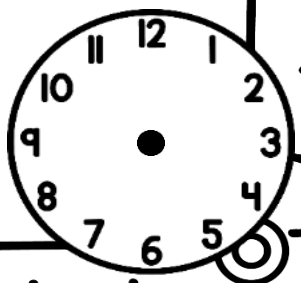

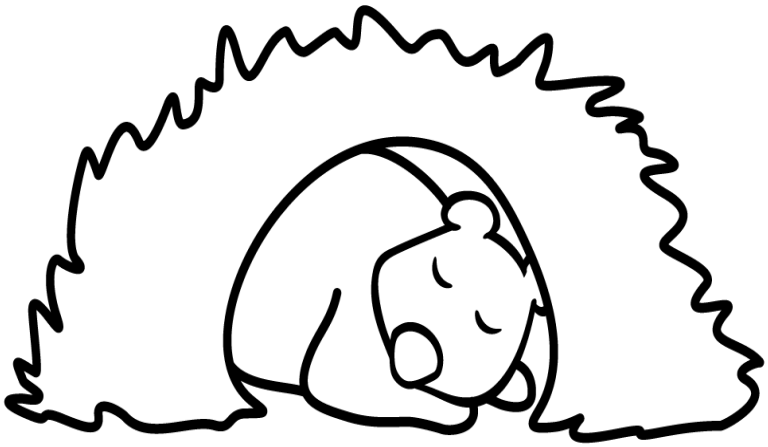

At _____, the zoo closes.

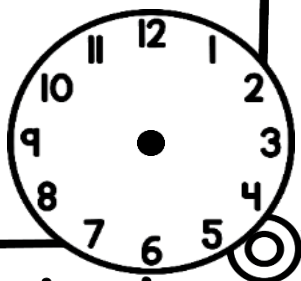

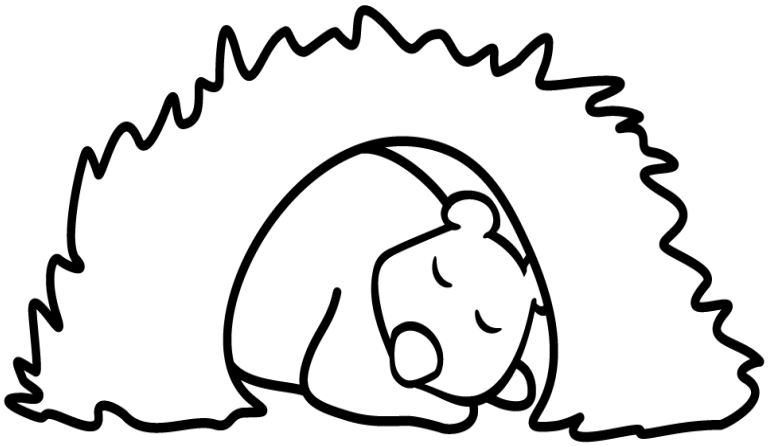

At _____, the zoo closes.

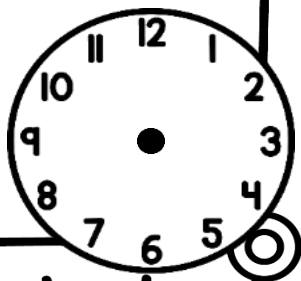

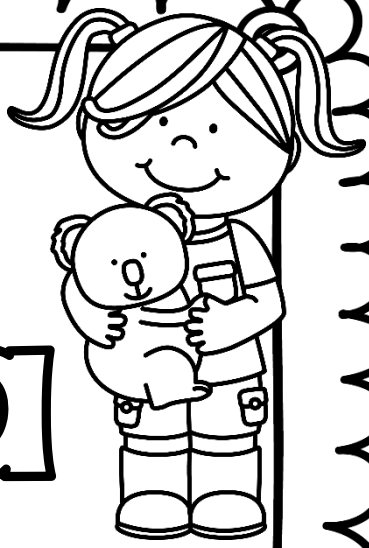

_____ 's

Day as a

Zookeeper

_____ 's

Day as a

Zookeeper

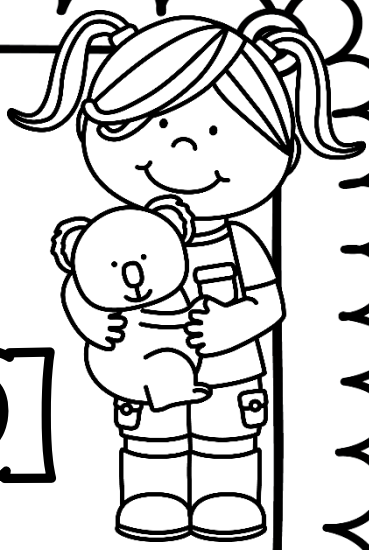

At _____, the zoo opens.

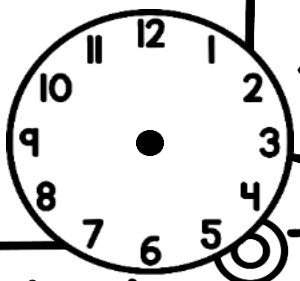

At _____, the zoo opens.

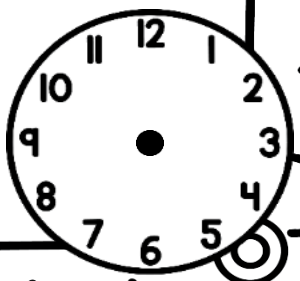

At _____, I feed the giraffes.

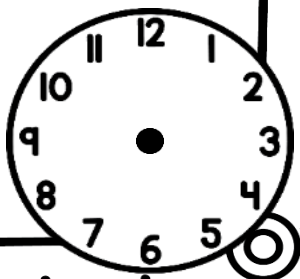

At _____, I feed the giraffes.

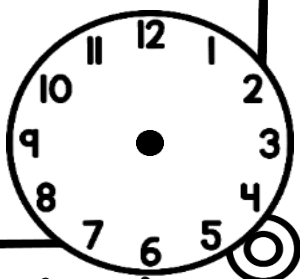

At _____, I feed the seals.

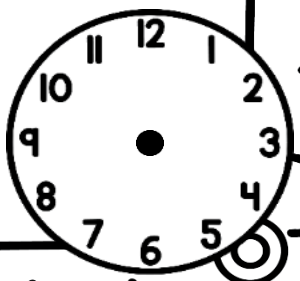

At _____, I feed the seals.

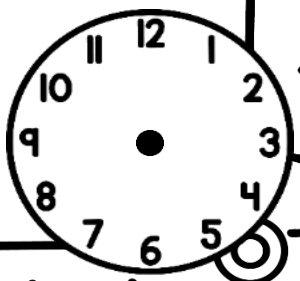

At _____, I feed the elephants.

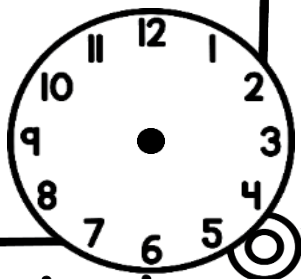

At _____, I feed the elephants.

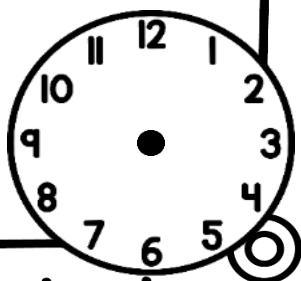

At _____, I study about the animals.

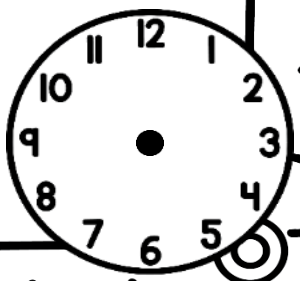

At _____, I study about the animals.

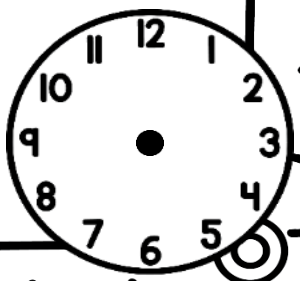

At _____, I eat my lunch.

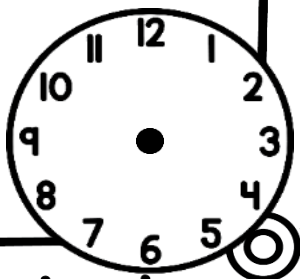

At _____, I eat my lunch.

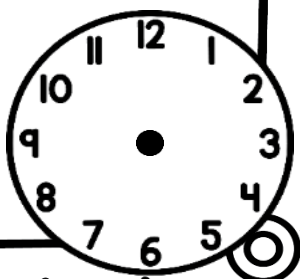

At _____, I play with baby koalas.

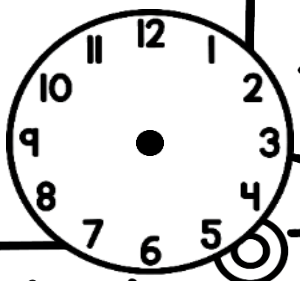

At _____, I play with baby koalas.

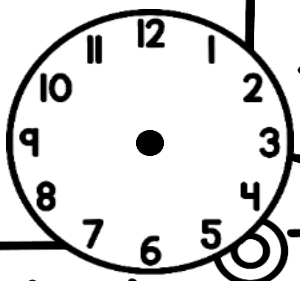

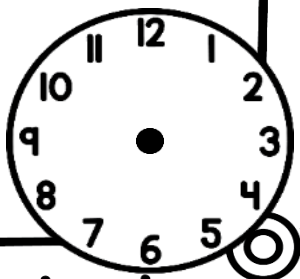

At _____, I help
a sick penguin.

At _____, I help
a sick penguin.

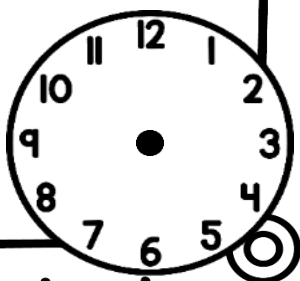

At _____, I clean up after the animals.

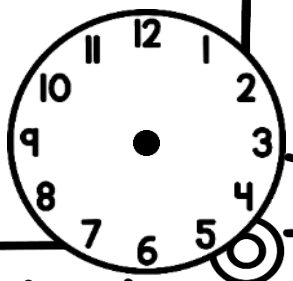

At _____, I clean up after the animals.

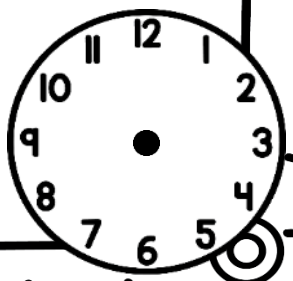

At _____, I observe the baby panda.

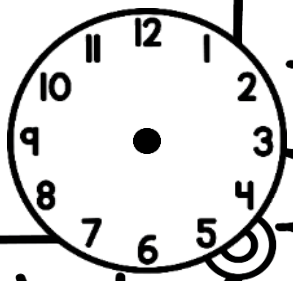

At _____, I observe the baby panda.

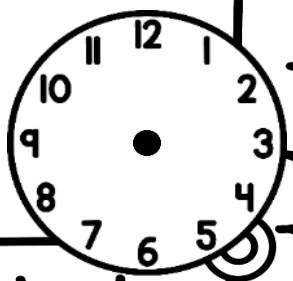

At _____, I feed the monkeys.

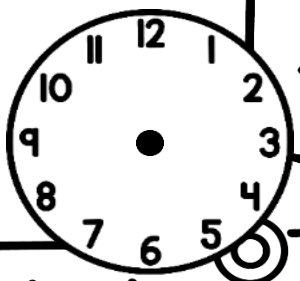

At _____, I feed the monkeys.

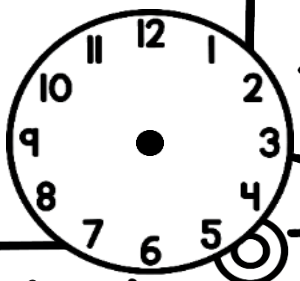

At _____, the zoo closes.

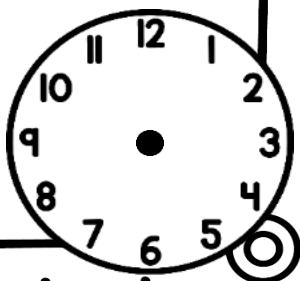

At _____, the zoo closes.

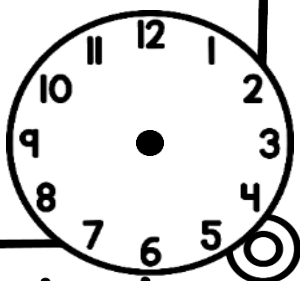

Race to Noon

Teacher Directions:

This is a simple but fun game. Give each student that is playing a small ball of clay/dough to roll like a snake to make their clock hand. It's best if they each get their own mat so their hands don't cross. Have them start with pointing their dough clock hand at midnight (12). Then, the students will take turns rolling the dice (I recommend printing it on thick paper) and moving their clock hand how the dice tells them to. The first person to go all the way around the clock back to 12 (noon) wins.

Race to Noon

Roll your dough until it is like a snake

Start at midnight (pointing at the 12)

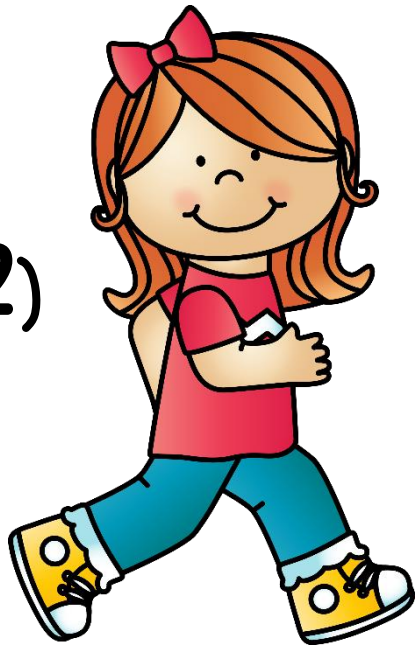

Take turns rolling the dice

Follow the directions that you roll

The first person to get to noon (back to the 12) wins!

Race to Noon

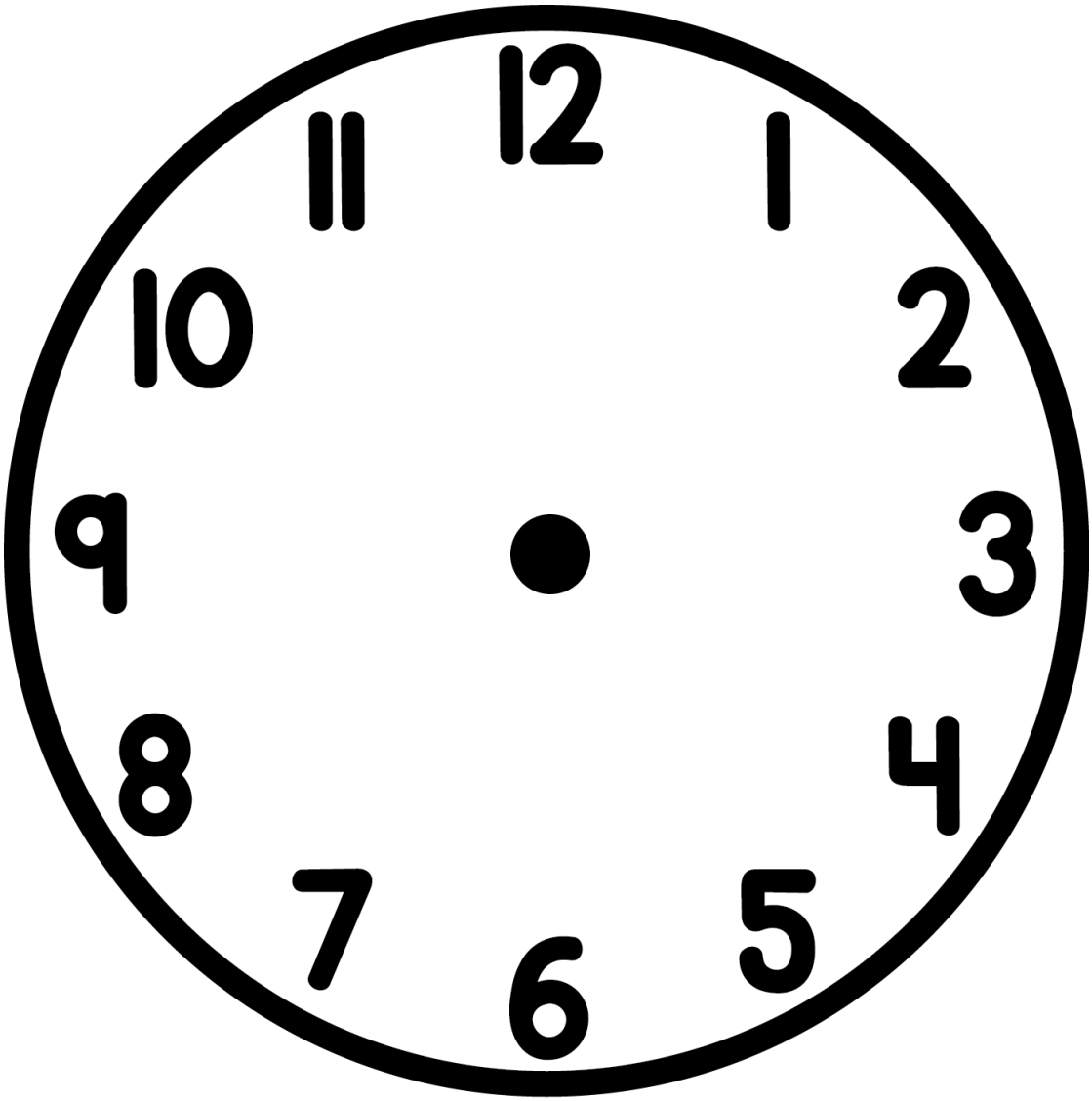

Race to Noon!

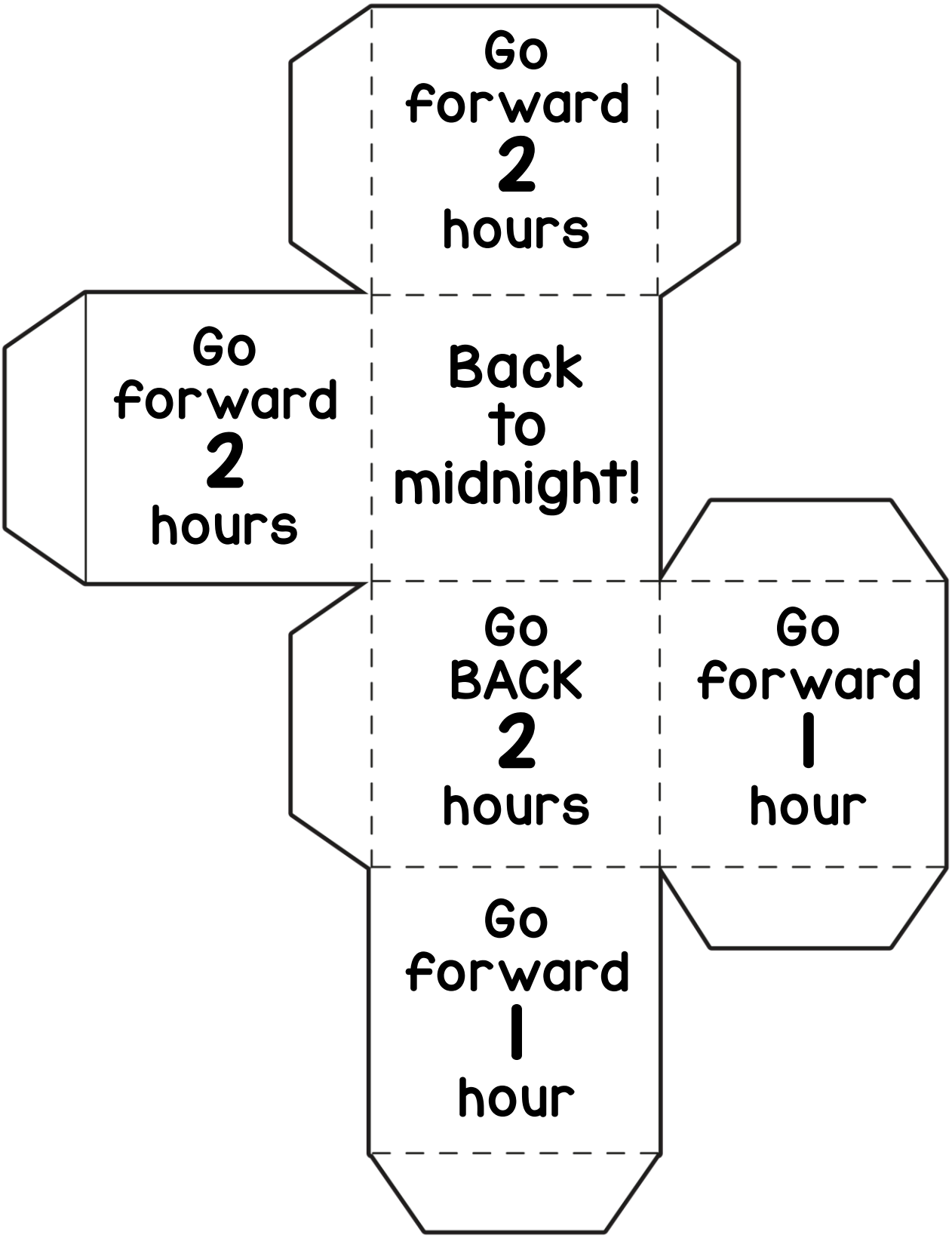
Go forward 2 hours
Go forward 2 hours
Back to midnight!
Go BACK 2 hours
Go forward 1 hour
Go forward 1 hour

Name _____

When do you...

A.M.	P.M.	BOTH

Go to bed	Shower	Eat dinner
Brush teeth	Eat breakfast	Brush hair
Get dressed	Do homework	Go to school

Name _____

How Long To...

1 MINUTE	1 HOUR

Tie shoes	Watch T.V.	Do chores
Brush teeth	Hug a friend	Brush hair
Pet a dog	Do homework	Make dinner

Name _____

© Miss Giraffe

Unit 15 test

Write the time.

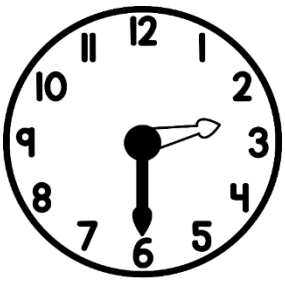
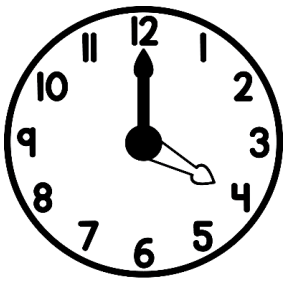
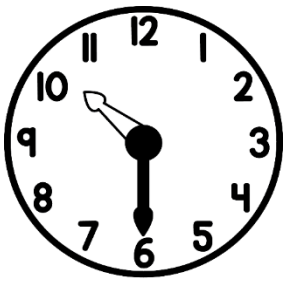
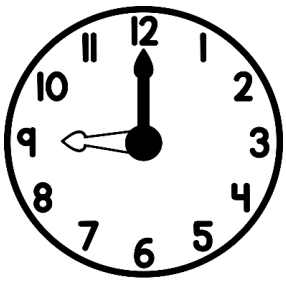

: : : :

Draw the time on each clock.

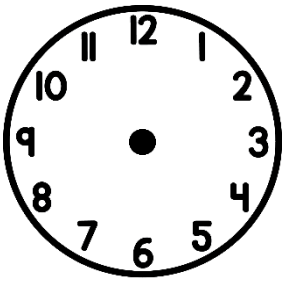
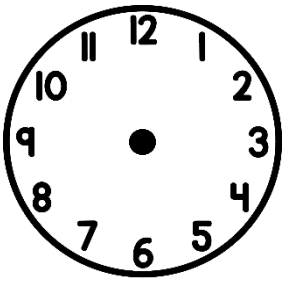
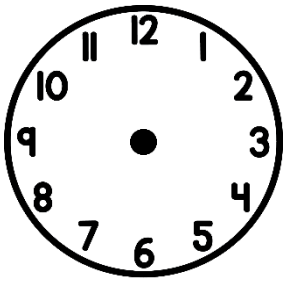
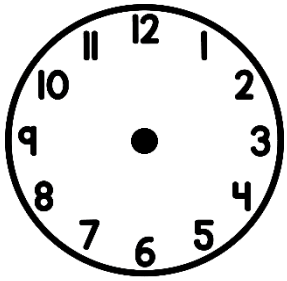

9:00	5:30	11:30	6:00

Circle the correct answer.

How long does it take to brush your teeth?

1 second 1 minute 1 hour

When do you eat breakfast?

A.M. P.M.

Name _____

© Miss Giraffe

Unit 15 test

Write the time.

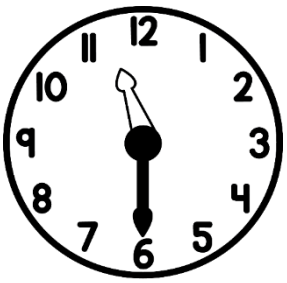
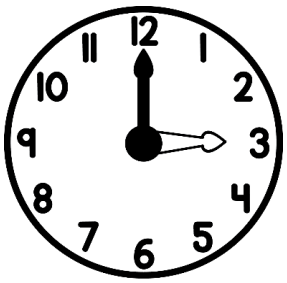
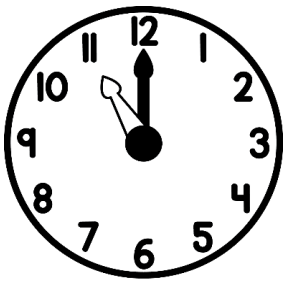
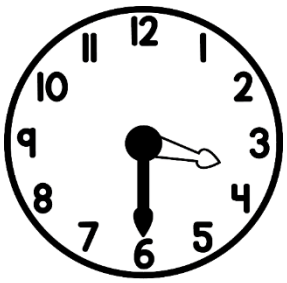

: : : :

Draw the time on each clock.

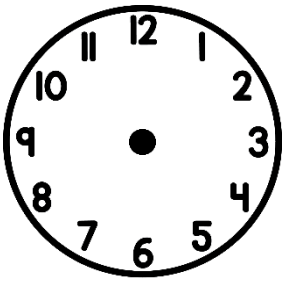
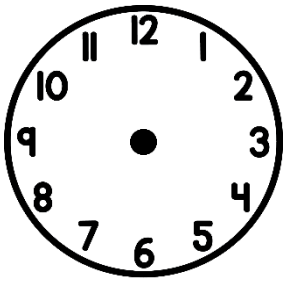
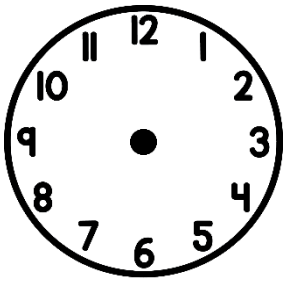
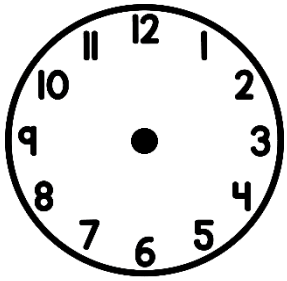

4:00	1:30	2:00	12:30

Circle the correct answer.

How long does it take to watch a movie?

1 second 1 minute 1 hour

When do you eat dinner?

A.M. P.M.

Name _____

© Miss Giraffe

Unit 15 test

Write the time.

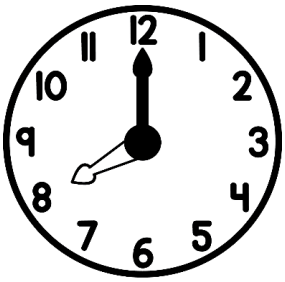

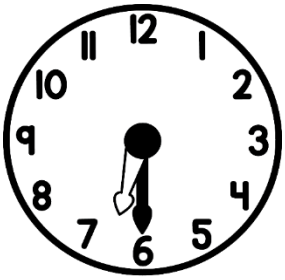

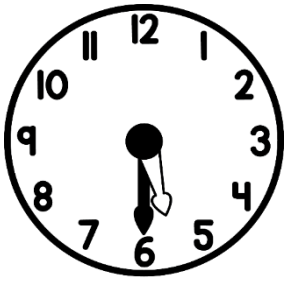

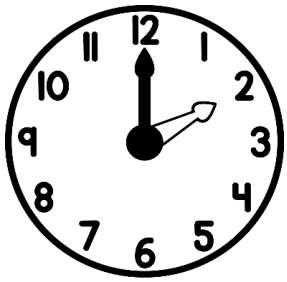

: : : :

Draw the time on each clock.

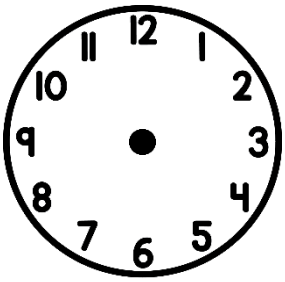

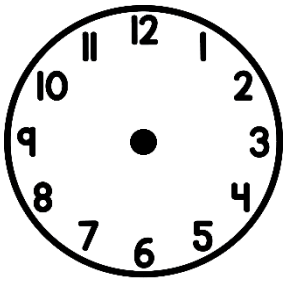

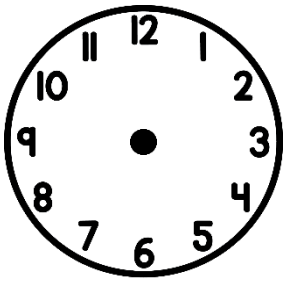

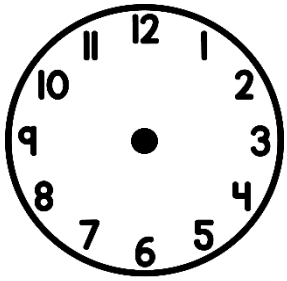

12:30	7:00	9:30	8:00

Circle the correct answer.

How long does it take to kick a ball?

1 second 1 minute 1 hour

When do you wake up for school?

A.M. P.M.

Thank You!

Thank you so much for purchasing "First Grade Math Unit 15" from Miss Giraffe!

Please take a moment to leave feedback to make my day & earn your TpT credits towards future purchases!

If you have any questions, please don't hesitate to contact me at missgiraffetpt@gmail.com

Graphics by:

Pink Cat studio - www.pinkcatstudio.com
Teacher Laura
MyCuteGraphics.com
Kimberly Geswein Fonts
Sonya DeHart Design
Kevinandamanda.com
Lovin Lit
Paula Kim Studio
Ashley Hughes
First Grade Fancy
Hello Literacy
Zip-a-dee-doo-dah Designs
Bubbly Borders and More
Creative Clips by Krista Wallden

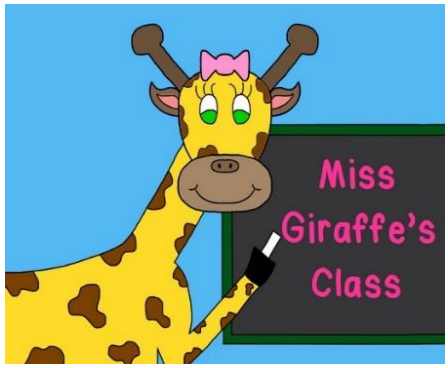

Graphics from the Pond

© Miss Giraffe